पुणा International School
Shree Swaminarayan Gurukul, Zundal

NAME_____ DATE_____

GRADE – Jr. KG WORKSHEET - Maths

Concept

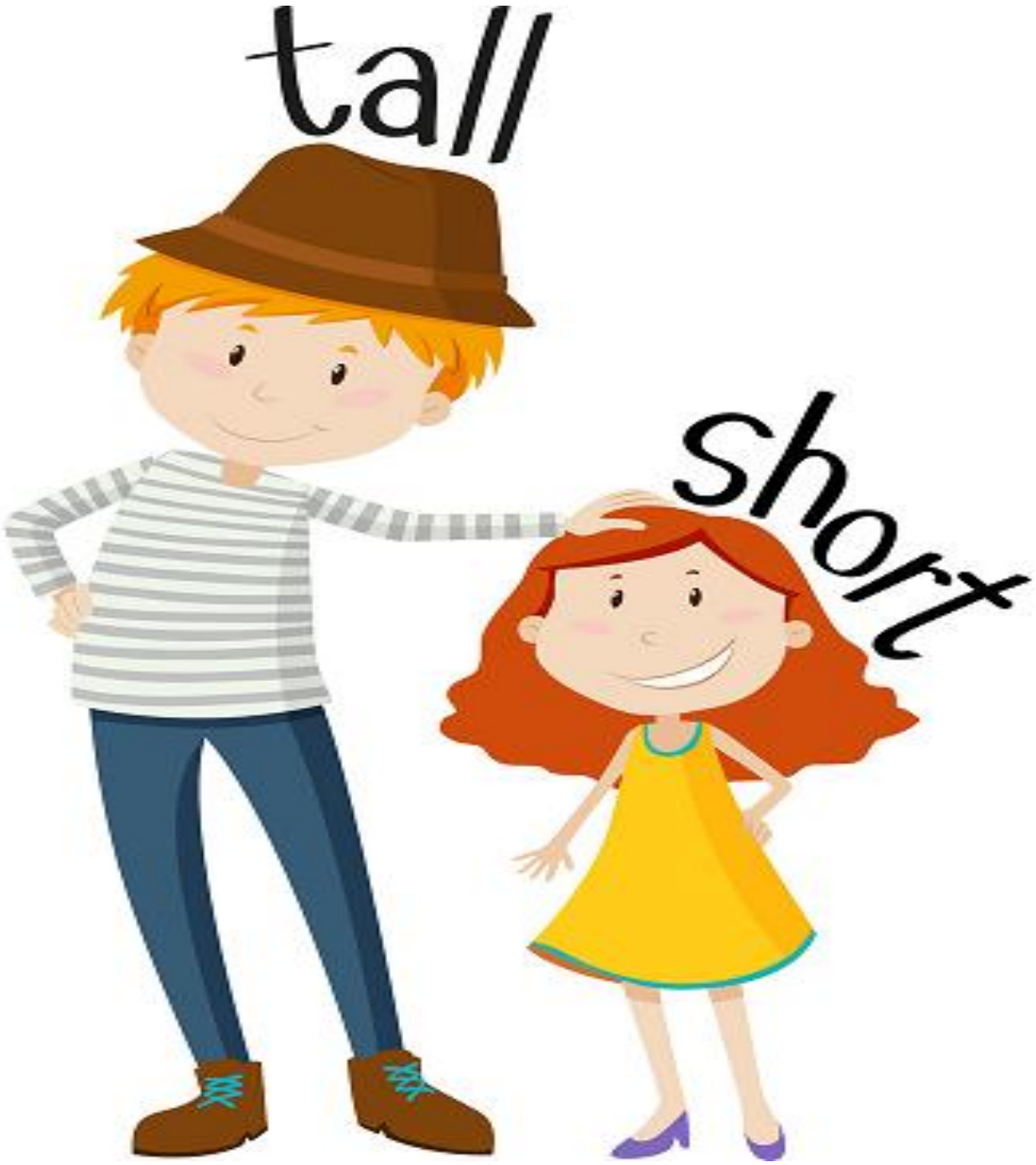

Exercise

LONG vs SHORT

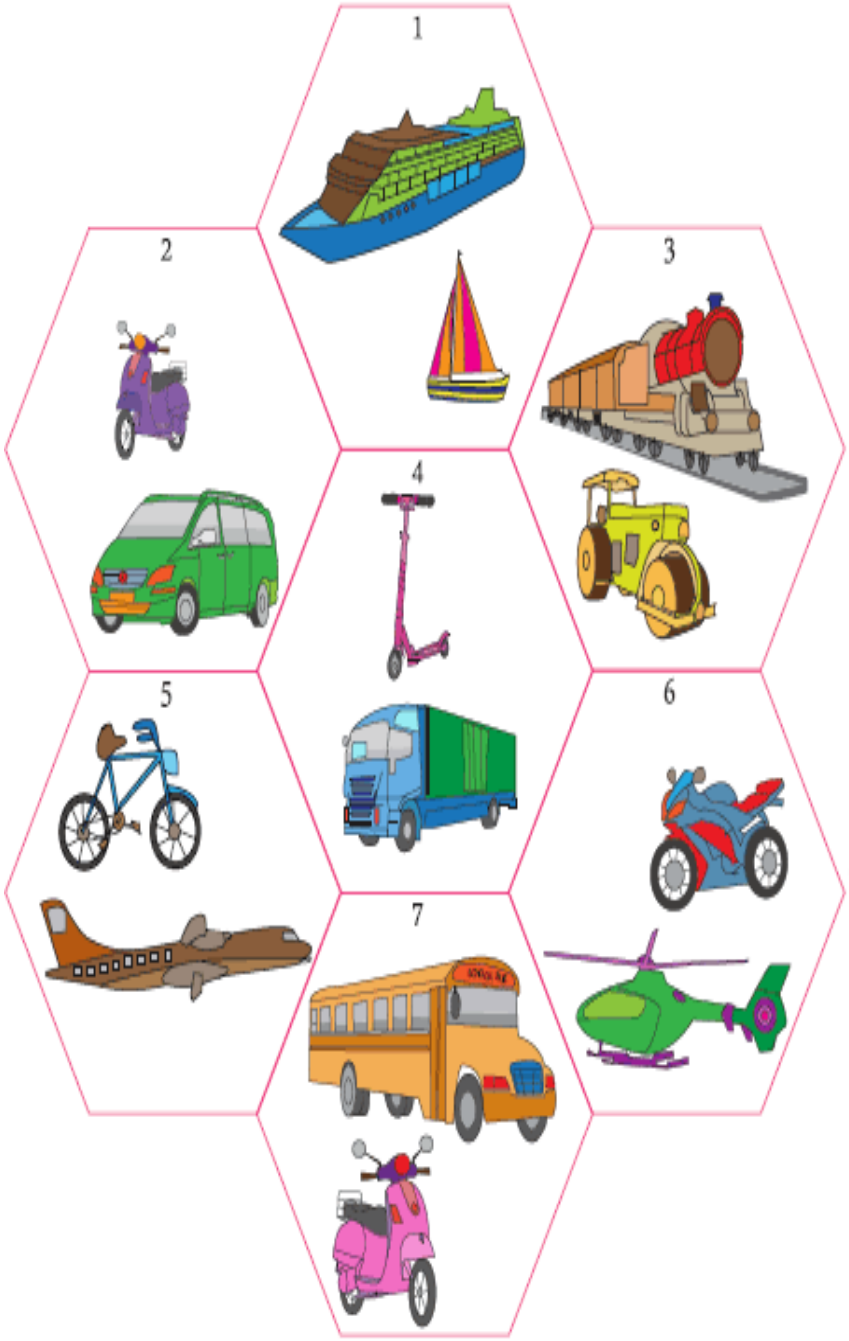

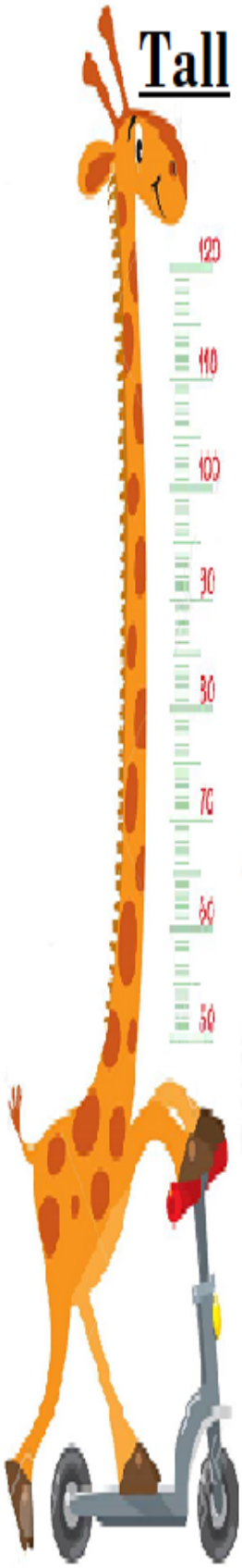

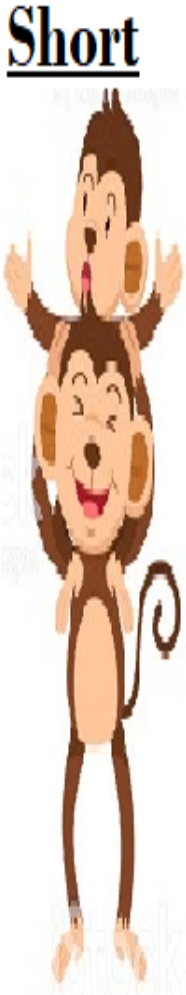

Tick the long vehicle and cross out the short vehicle in each section.

Tall or Short

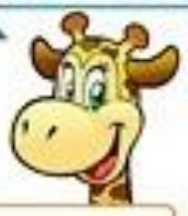

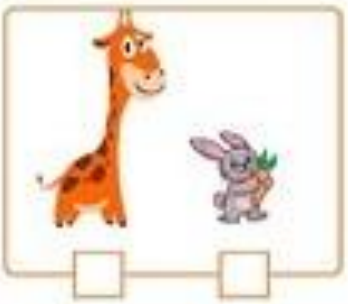

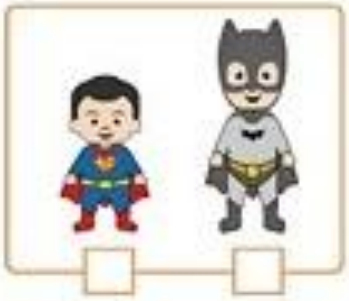

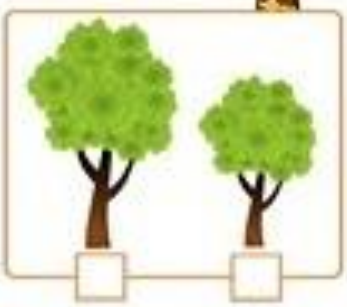

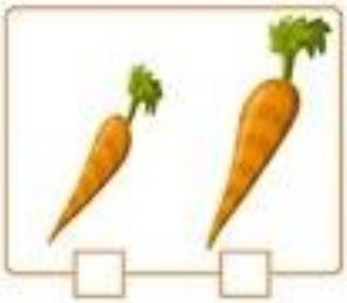

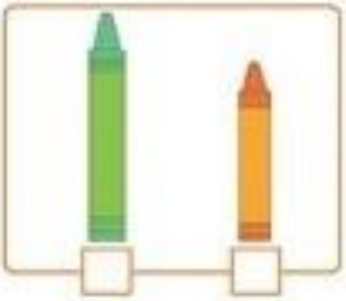

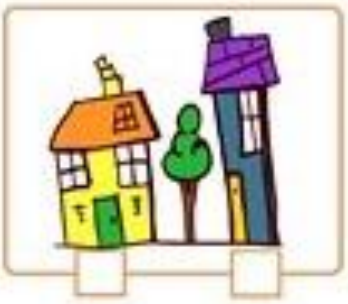

Which one is taller?

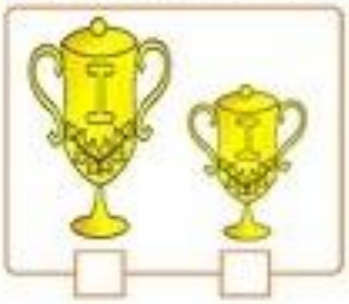

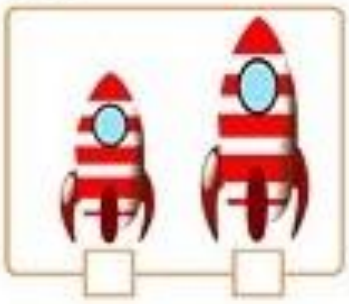

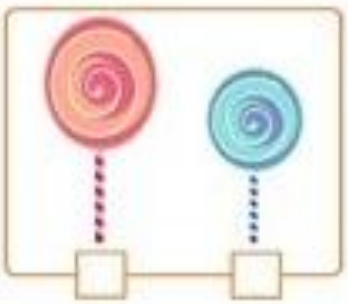

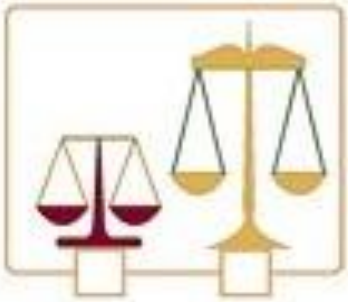

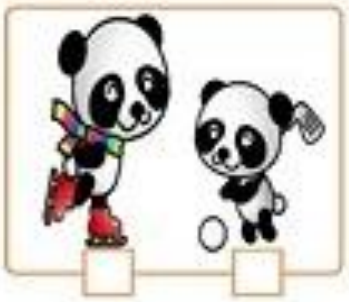

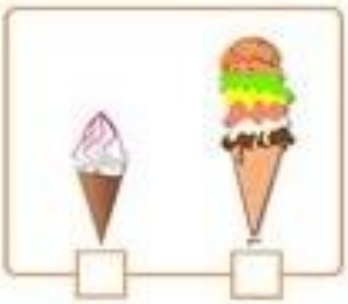

Which one is shorter?

freemathworksheet.us