पुणा International School

Shree Swaminarayan Gurukul, Zundal

Class : Senior K.G

Math

Sample Book

2020 – 21

Prepared by Shuchi Chavda

Number Names

Write the number name from 81 to 100.

81		91	
82		92	
83		93	
84		94	
85		95	
86		96	
87		97	
88		98	
89		99	
90		100	

Skip count by 2

2		6		10
12		16		20
22		26		30
32		36		40
42		46		50

Skip count by 2

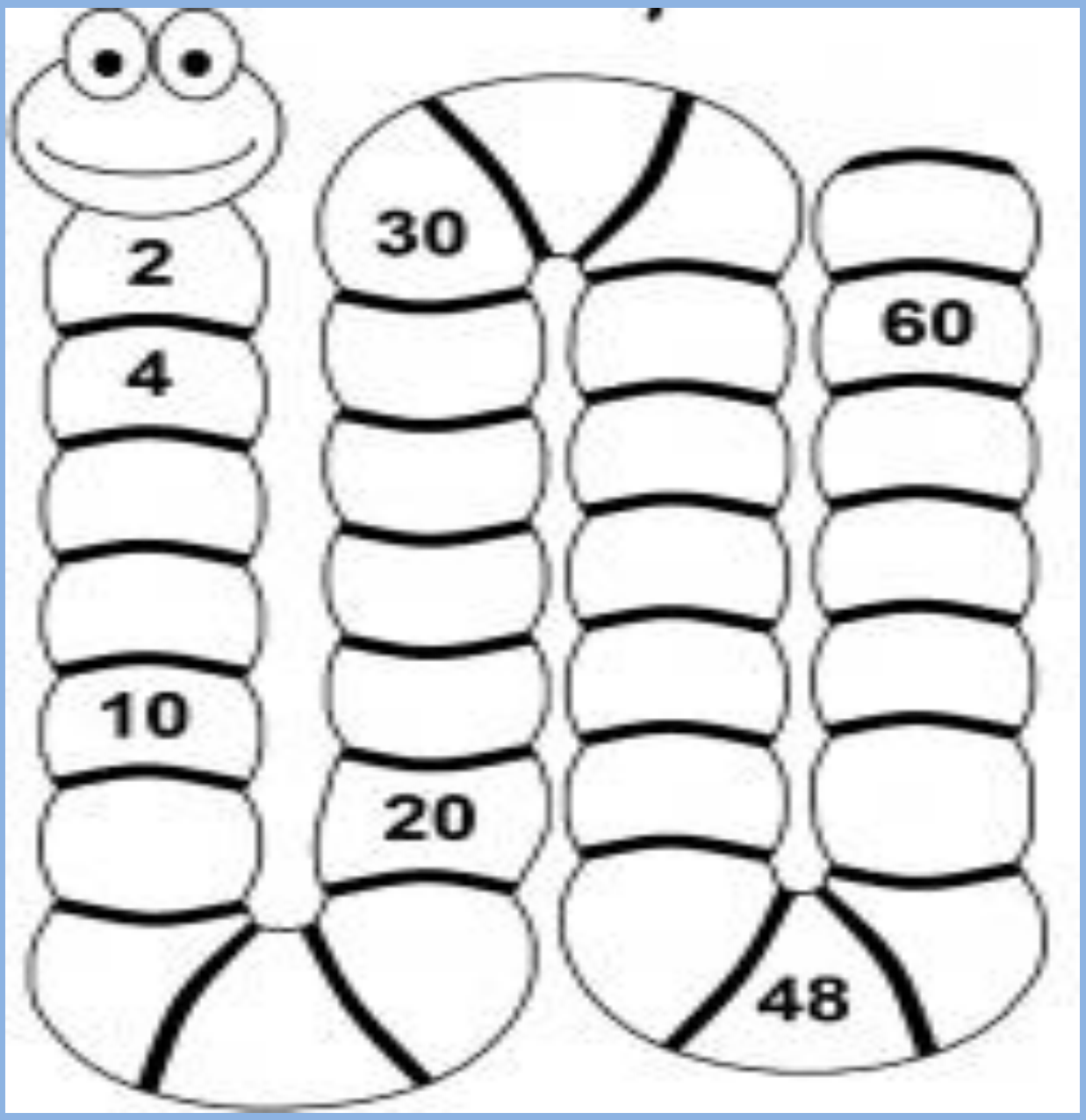

Write the shapes name

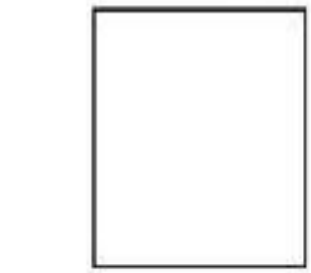

This is a _____

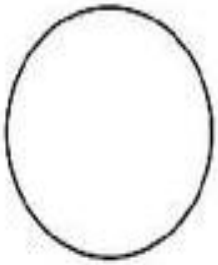

This is a _____

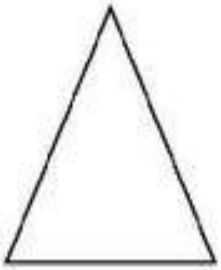

This is a _____

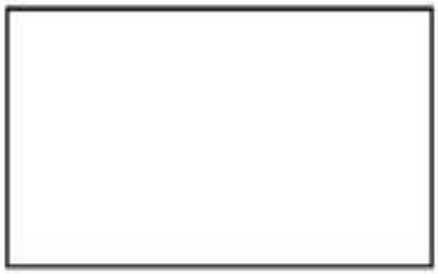

This is a _____

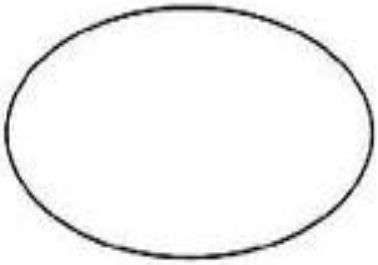

This is an _____

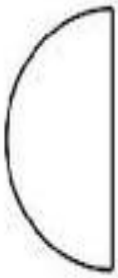

This is a _____

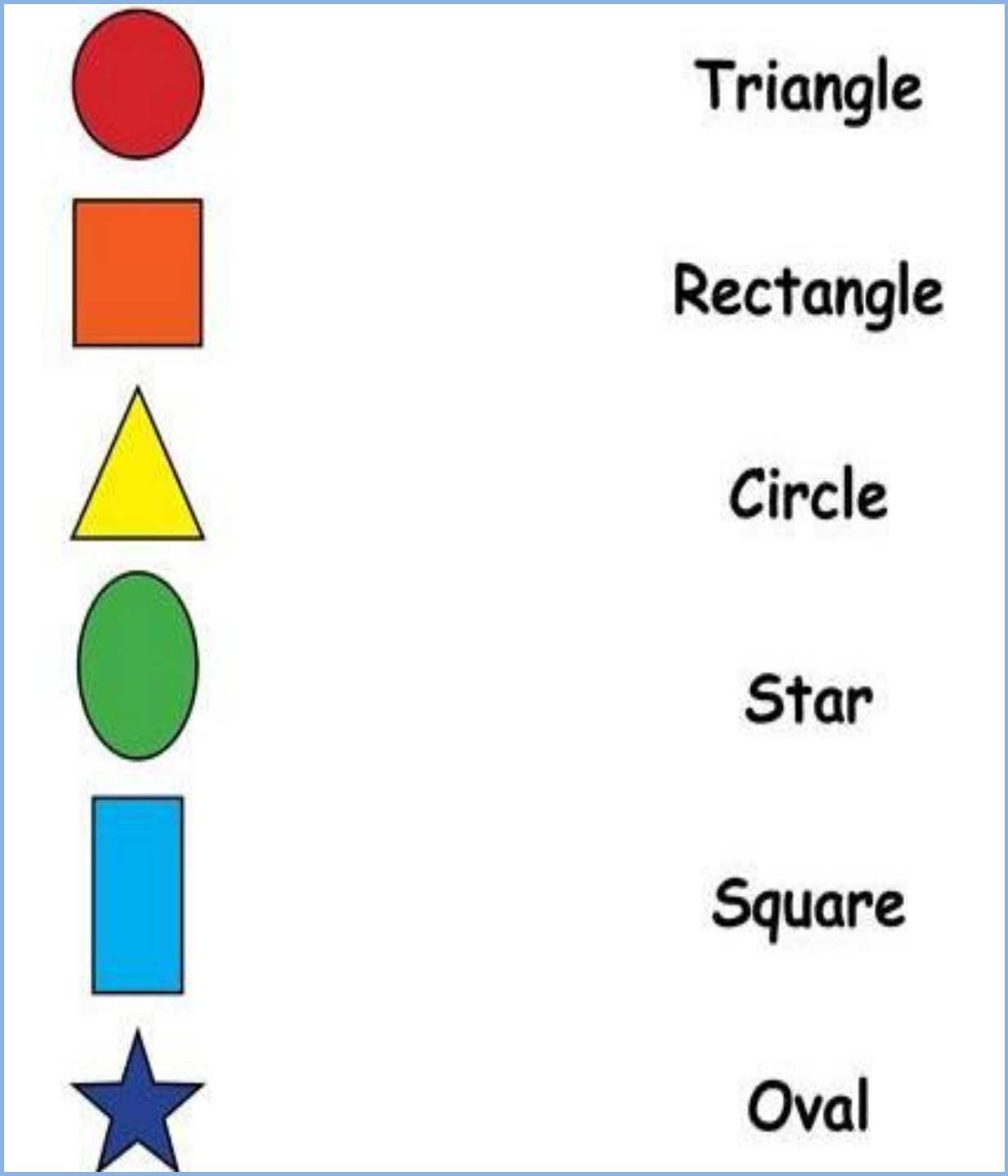

Match the shapes with its name.