पुणा International School

Shree Swaminarayan Gurukul, Zundal

ANNUAL EXAMINATION 2020-21					
Student's Name					
Date		**Grade**	**Sr.KG**	**Roll No.**	
Subject	**Math**	**Marks**	**60**	**Teacher's Sign**	

General Instruction –

Read the paper carefully and attempt all the questions.

Q.1 Write the backward counting from 50 – 1. [10 marks]

50				
				1

Q. 2

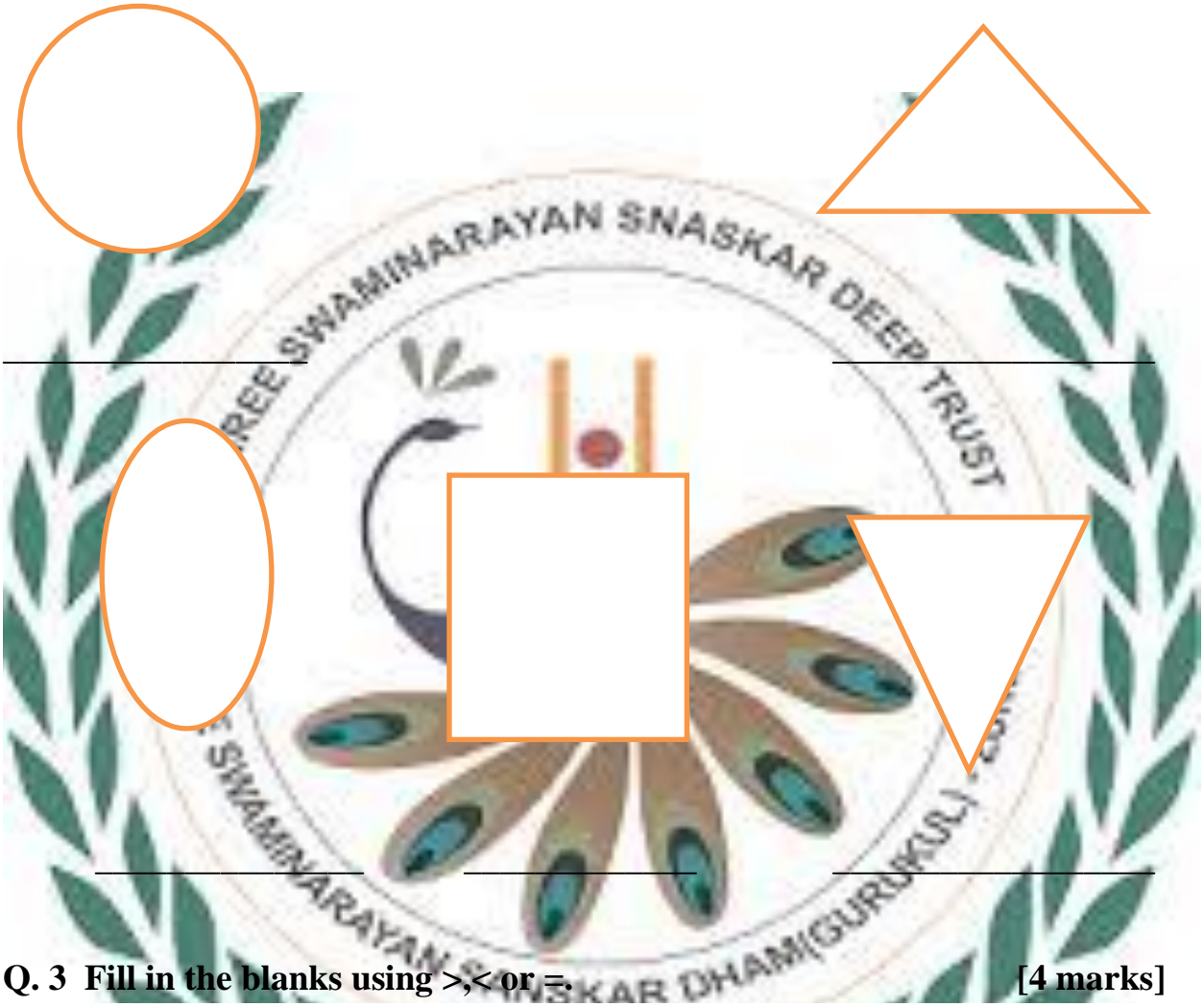

Look at the picture and write the shapes name and colour it. [10 marks]

Q. 3 Fill in the blanks using >,< or =. [4 marks]

16 _____ 14	35 _____ 60
33 _____ 37	26 _____ 30
44 _____ 50	18 _____ 32
47 _____ 36	16 _____ 10

Q. 4 Write the missing numbers 1 to 100 **[10 marks]**

1									10
11									20
21									30
31									40
41									50
51									60
61									70
71									80
81									90
91									100

Q. 5

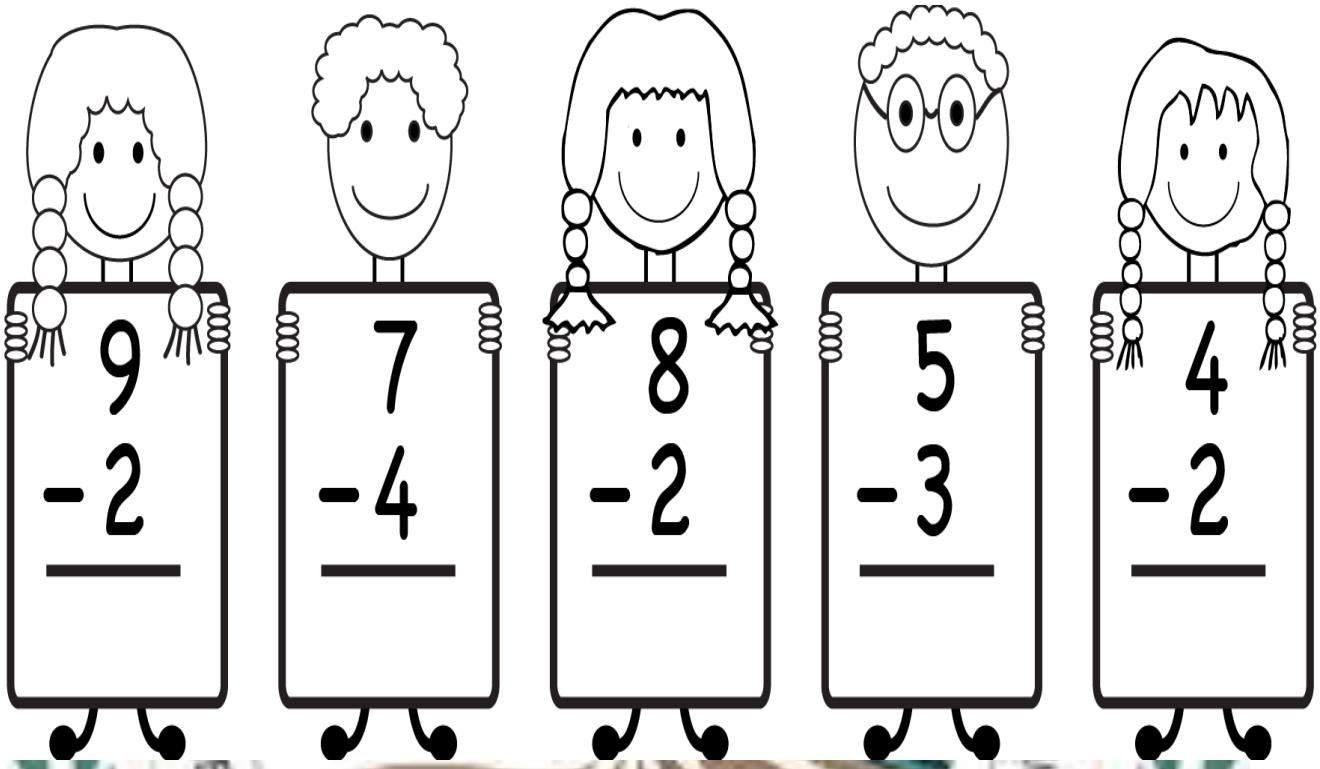

Subtraction **[5 marks]**

Q. 6 Tens and Ones **[5 marks]**

21 = ☐ tens + ☐ ones

49 = ☐ tens + ☐ ones

72 = ☐ tens + ☐ ones

86 = ☐ tens + ☐ ones

50 = ☐ tens + ☐ ones

Q. 7**Write the number names. (Any 7)** **[7 marks]**

1		17	
25		61	
38		92	
43		100	
50		5	

Q. 8 Write the before and after numbers. **[5 marks]**

	← 94 →			← 87 →	
	← 79 →			← 72 →	
	← 63 →			← 68 →	
	← 12 →			← 19 →	
	← 96 →			← 91 →	

Q. 9

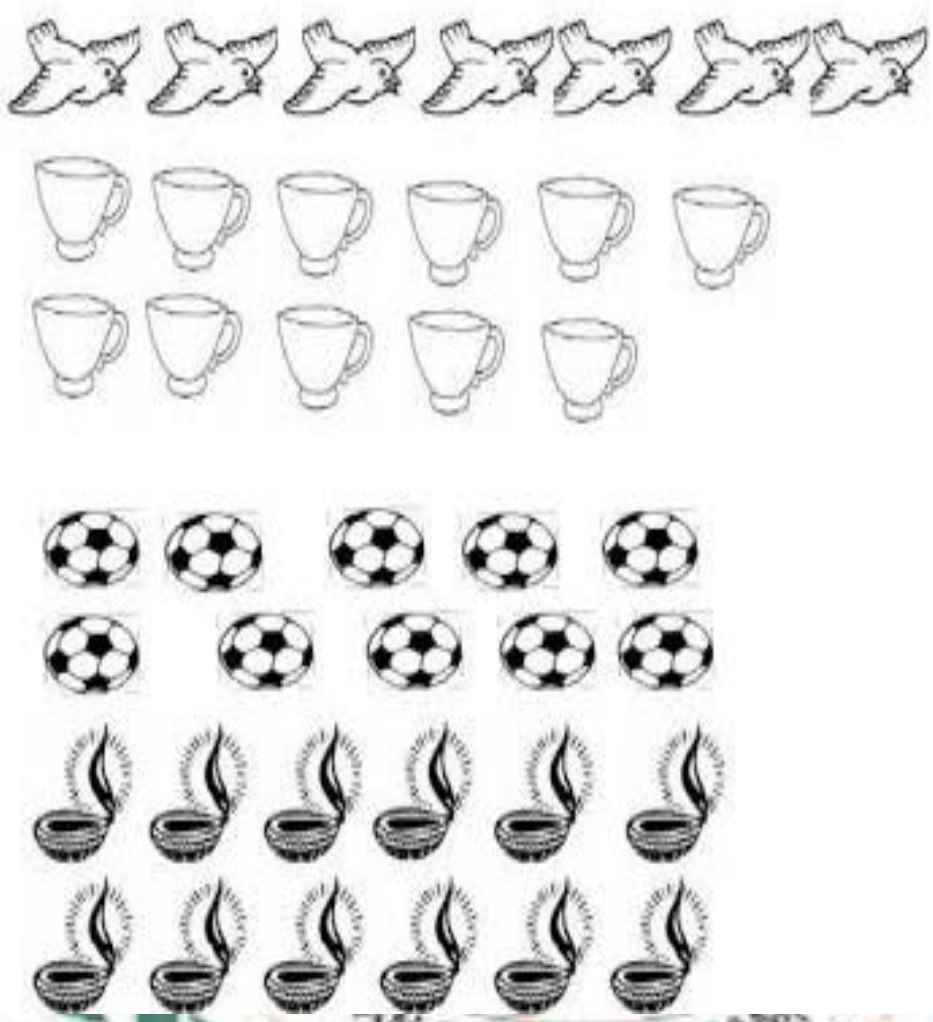

Count and write the correct number. **[4 marks]**

SANSKAR DHAM
पुणा
ZUHOAL