પુણા International School

Shree Swaminarayan Gurukul, Zundal

Name	Summative Assessment Assignment – I (2023-24)		
Grade	Sr.KG	Subject	Math

1. Write number 1 -100

1	11	21	31	41	51	61	71	81	91
2	12	22	32	42	52	62	72	82	92
3	13	23	33	43	53	63	73	83	93
4	14	24	34	44	54	64	74	84	94
5	15	25	35	45	55	65	75	85	95
6	16	26	36	46	56	66	76	86	96
7	17	27	37	47	57	67	77	87	97
8	18	28	38	48	58	68	78	88	98
9	19	29	39	49	59	69	79	89	99
10	20	30	40	50	60	70	80	90	100

2. **Write number names.**

1	**One**	**23**	**Twenty – Three**
2	**Two**	**24**	**Twenty- Four**
3	**Three**	**25**	**Twenty – Five**
4	**Four**	**26**	**Twenty- Six**
5	**Five**	**27**	**Twenty- Seven**
6	**Six**	**28**	**Twenty – Eight**
7	**Seven**	**29**	**Twenty – Nine**
8	**Eight**	**30**	**Thirty**
9	**Nine**	**31**	**Thirty – One**
10	**Ten**	**32**	**Thirty – Two**
11	**Eleven**	**33**	**Thirty – Two**
12	**Twelve**	**34**	**Thirty – Three**
13	**Thirteen**	**35**	**Thirty- Four**
14	**Fourteen**	**36**	**Thirty – Four**
15	**Fifteen**	**37**	**Thirty –Five**
16	**Sixteen**	**38**	**Thirty- Eight**
17	**Seventeen**	**39**	**Thirty – Nine**
18	**Eighteen**	**40**	**Forty**
19	**Nineteen**	**41**	**Forty- One**
20	**Twenty**	**42**	**Forty- Two**
21	**Twenty – One**	**43**	**Forty- Three**
22	**Twenty- Two**	**44**	**Forty- Four**
45	**Forty- Five**	**46**	**Forty- Six**
47	**Forty- Seven**	**48**	**Forty- Eight**

49	Forty- Nine	50	Fifty

3. **Fill in the blanks with numbers.**

eleven	11	fifteen	15	nine	9
thirty	30	thirty eight	38	twelve	12
seventeen	17	twenty nine	29	twenty three	23
twenty two	22	thirteen	13	thirty five	35
forty four	44	fifty	50	forty nine	49

4. **Write missing numbers from 1 - 100**

1	11	21	31	41	51	61	71	81	91
2	12	22	32	42	52	62	72	82	92
3	13	23	33	43	53	63	73	83	93
4	14	24	34	44	54	64	74	84	94
5	15	25	35	45	55	65	75	85	95
6	16	26	36	46	56	66	76	86	96
7	17	27	37	47	57	67	77	87	97
8	18	28	38	48	58	68	78	88	98
9	19	29	39	49	59	69	79	89	99
10	20	30	40	50	60	70	80	90	100

5.

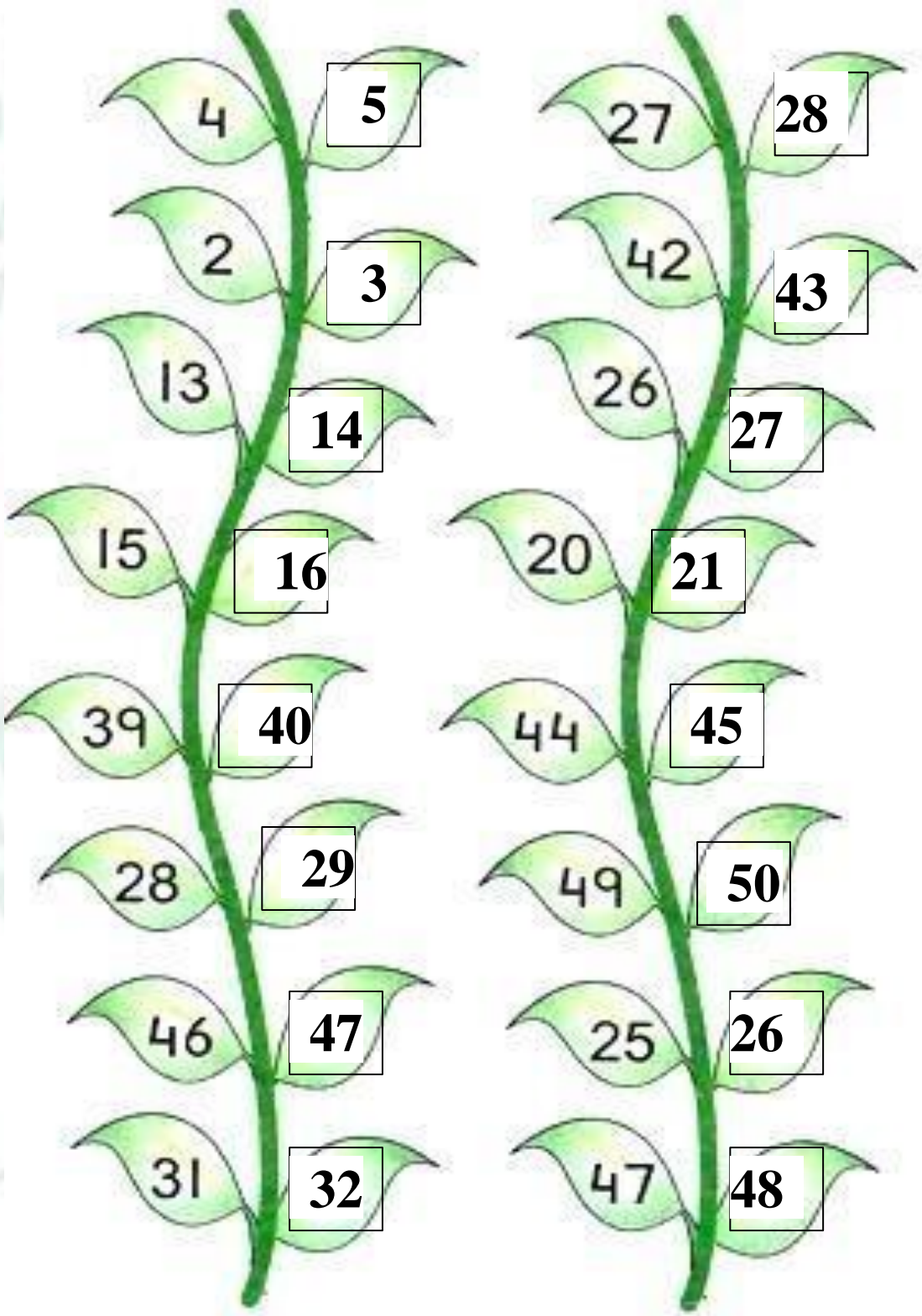

Write the after numbers.

6.

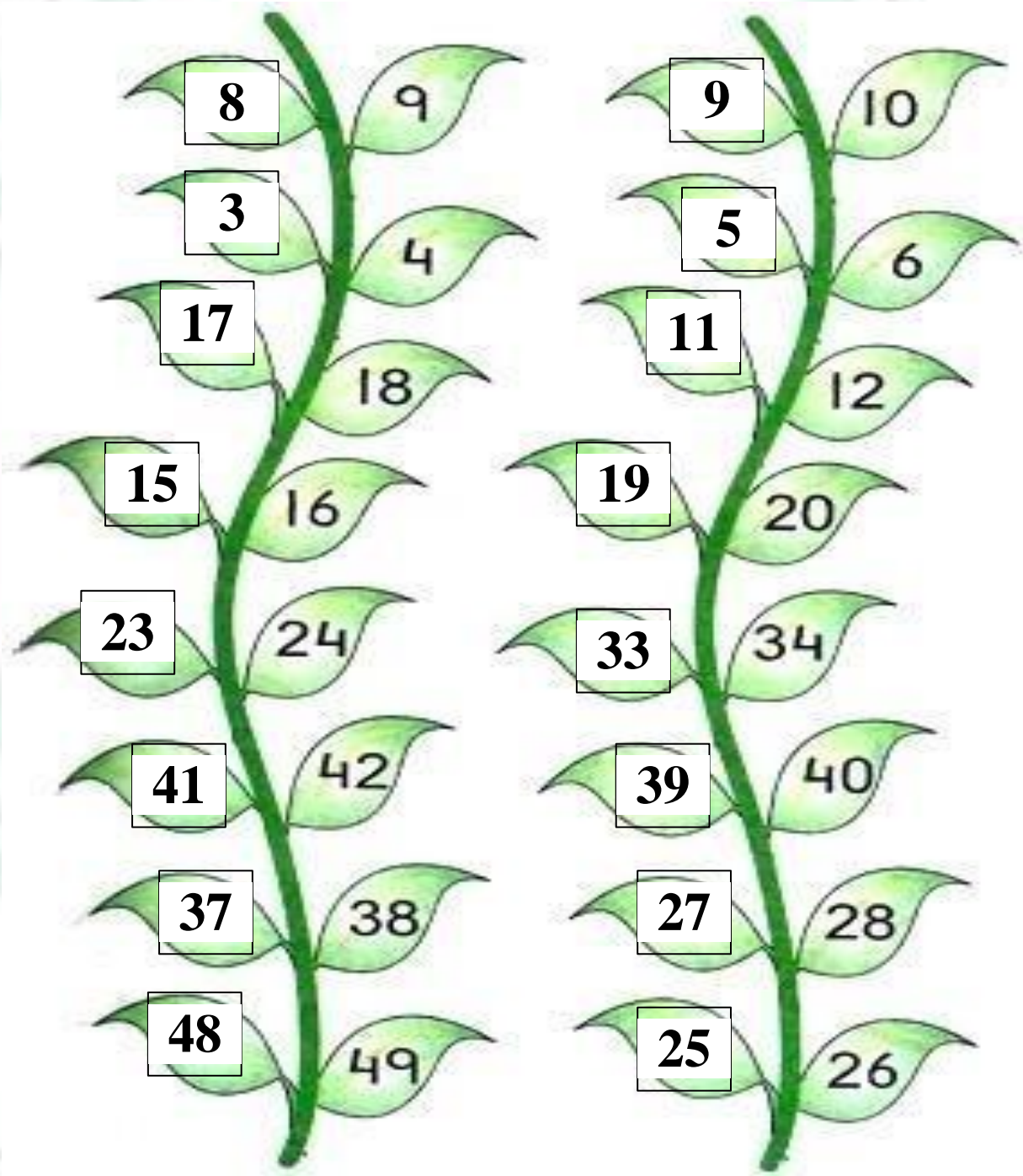

Write the before numbers.

7. Write the between numbers.

17	18	19	13	14	15
14	15	16	11	12	13
18	19	20	12	13	14
16	17	18	15	16	17
10	11	12	19	20	21

8.

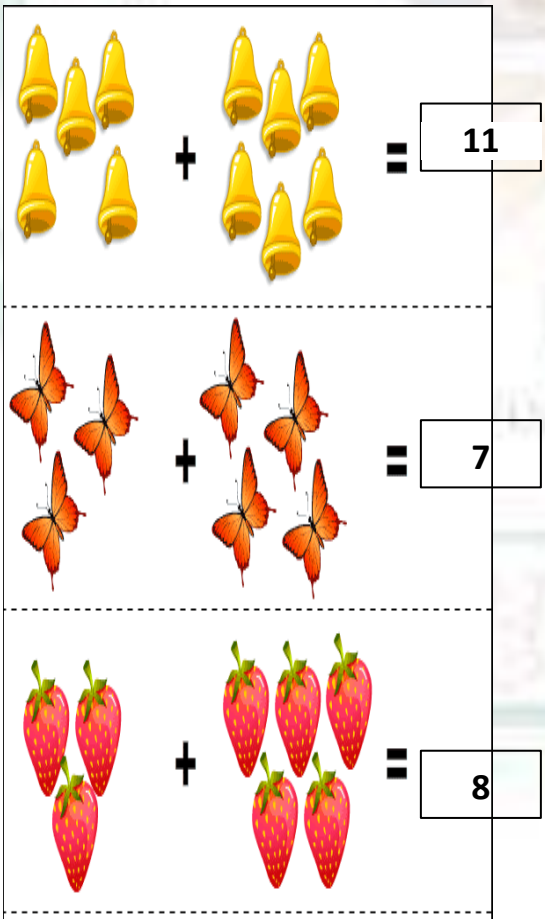

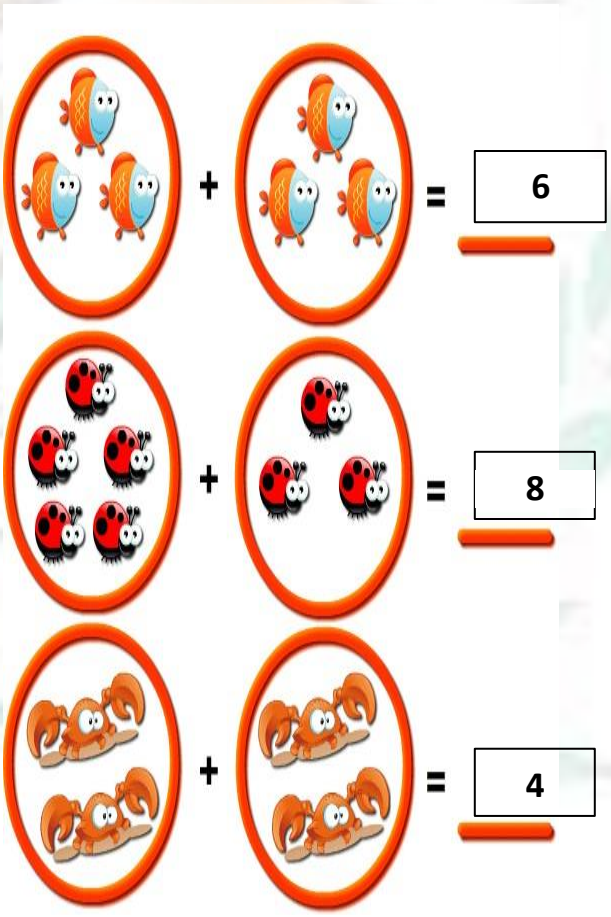

Do the addition.

3	8	7	4
+ 2	+ 2	+ 1	+ 3
5	10	8	7
3	6	4	5
+ 5	+ 2	+ 3	+5
8	8	7	10

9.

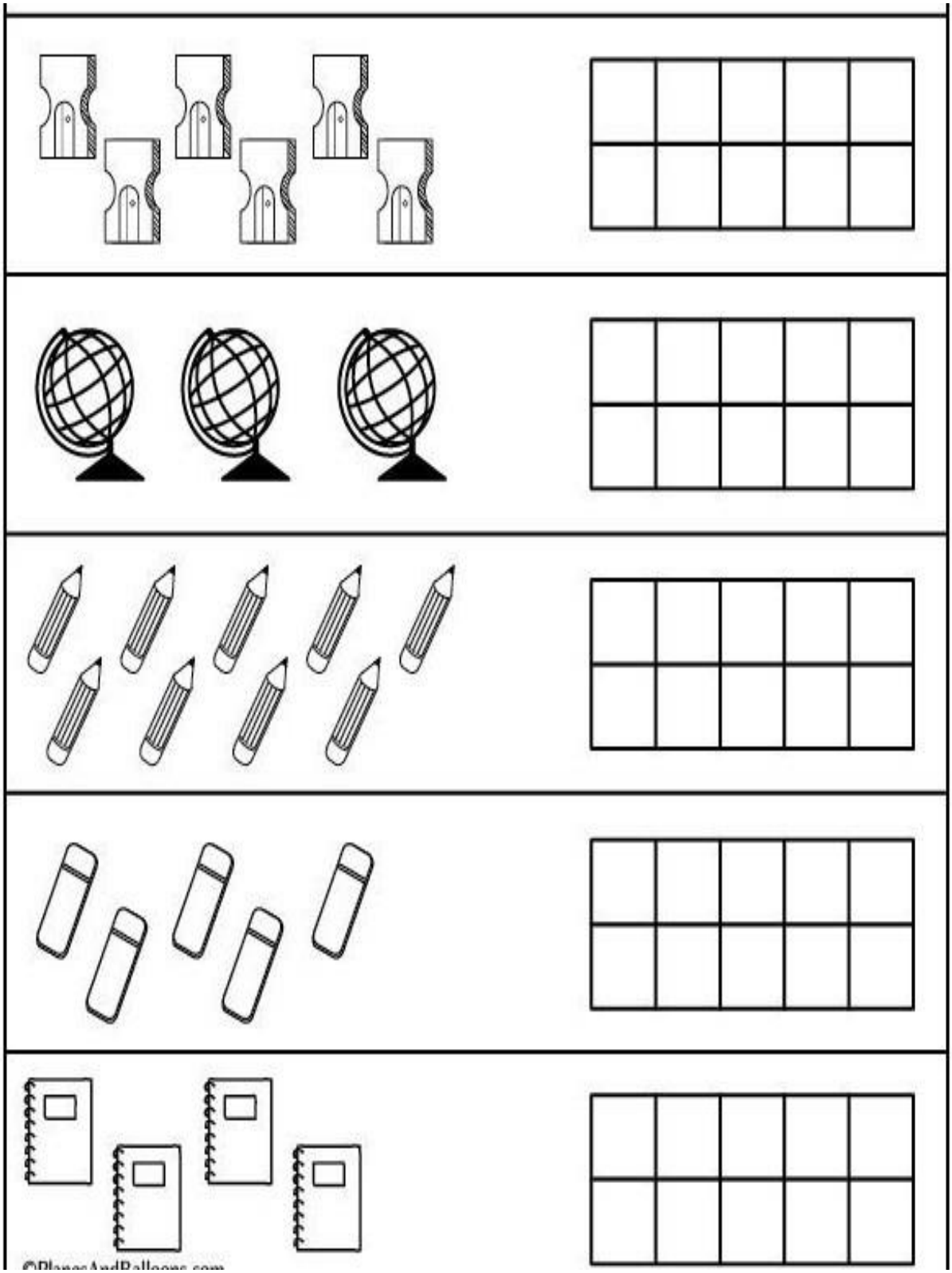

Count and colour the same number of box.

10.

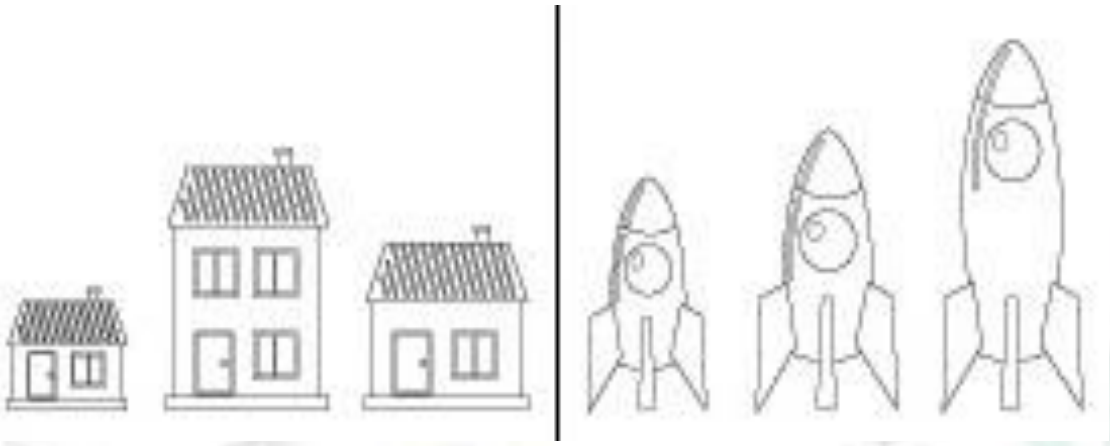

Which is tallest

11.

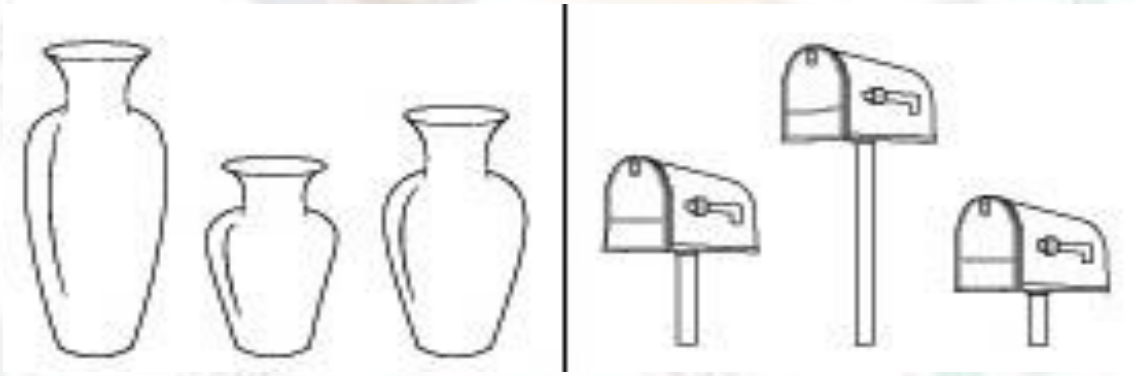

Which is smallest

12. Circle the big dog.

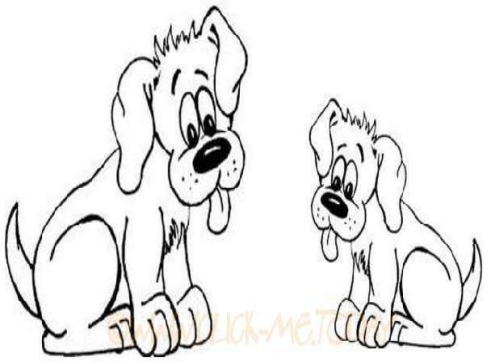

Circle the small fruit.

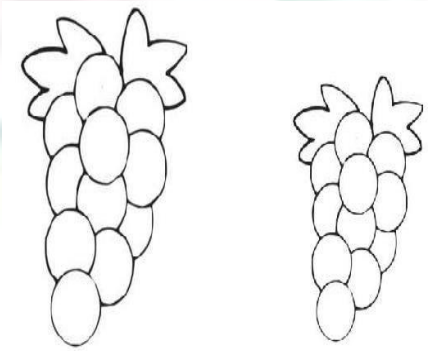

13.

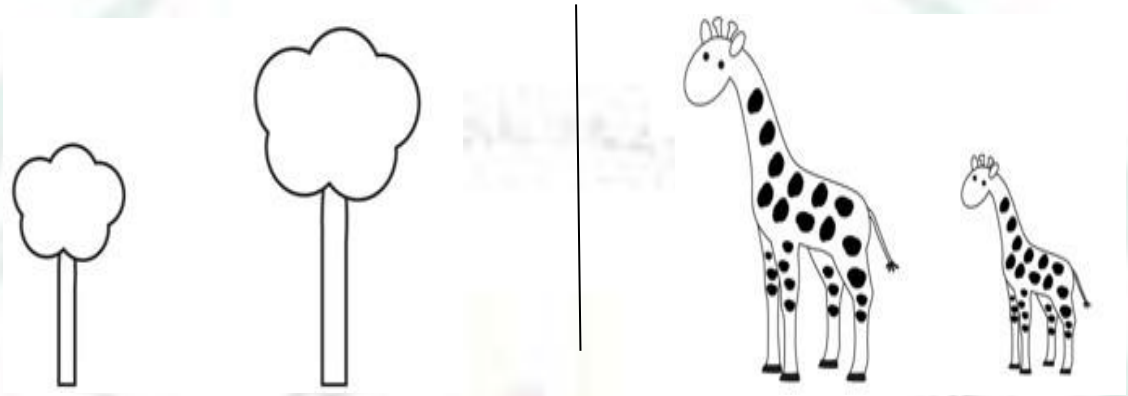

Circle the tall one. **Circle the short one.**

14.

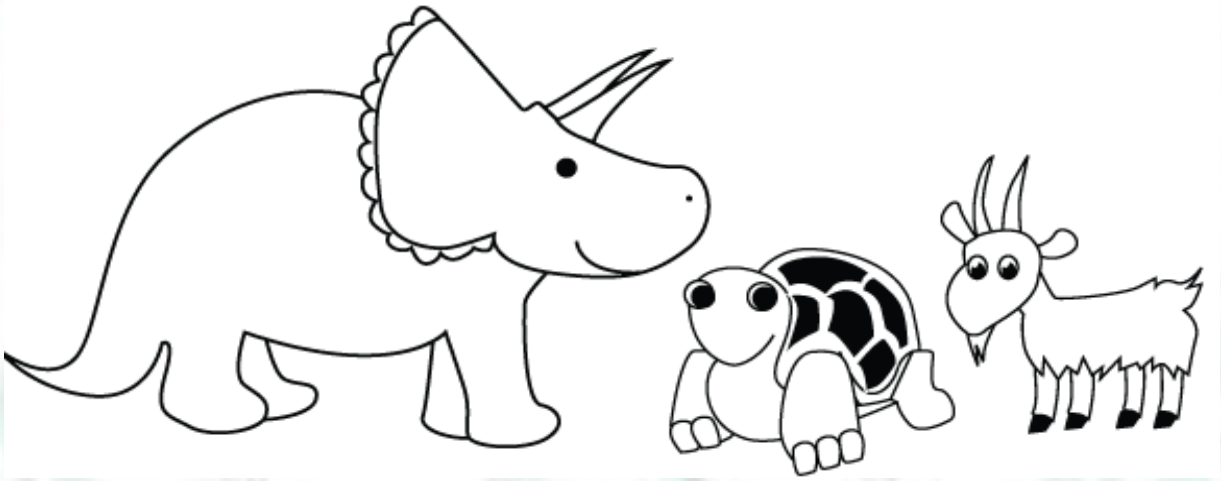

Circle the heavy one.

15. Write tables of 2 and 3.

2 x 1 = 2	3 x 1 = 3
2 x 2 = 4	3 x 2 = 6
2 x 3 = 6	3 x 3 = 9
2 x 4 = 8	3 x 4 = 12
2 x 5 = 10	3 x 5 = 15
2 x 6 = 12	3 x 6 = 18
2 x 7 = 14	3 x 7 = 21
2 x 8 = 16	3 x 8 = 24
2 x 9 = 18	3 x 9 = 27
2 x 10 = 20	3 x 10 = 30

10. Write the ordinal numbers.

1st	First	6th	Sixth
2nd	Second	7th	Seventh
3rd	Third	8th	Eighth
4th	Fourth	9th	Ninth
5th	Fifth	10th	Tenth

11. Put < ,> , =.

1)	91	>	27	9)	49	<	53
2)	83	>	65	10)	75	>	49
3)	57	<	59	11)	57	<	70
4)	69	<	72	12)	47	>	45
5)	22	>	11	13)	47	>	43
6)	36	>	25	14)	47	>	31
7)	38	>	20	15)	39	>	37
8)	36	<	53	16)	23	<	70

12.

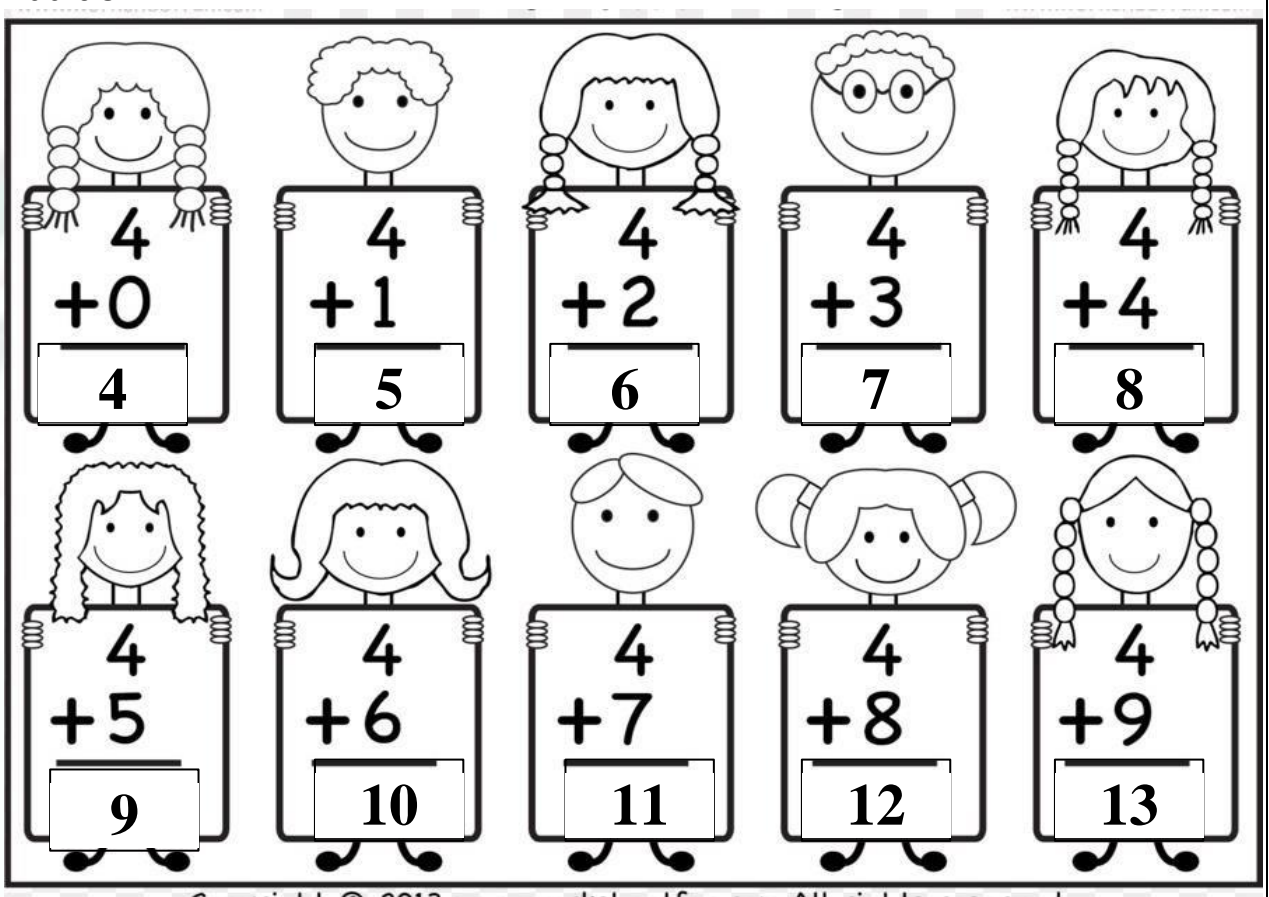

Addition

13.

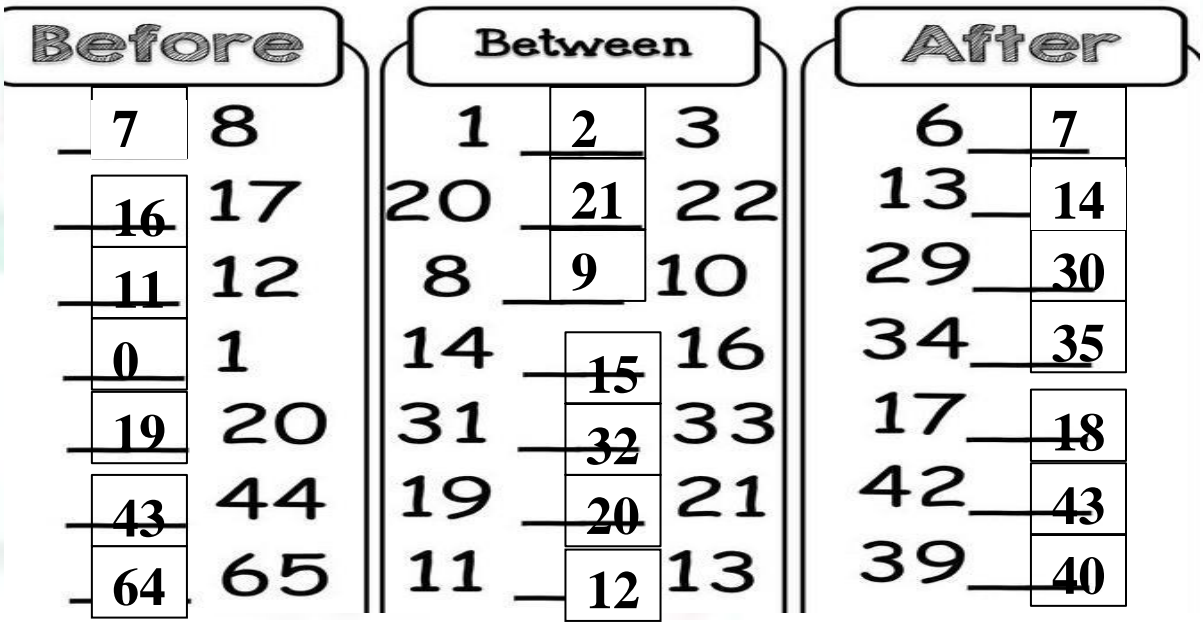

Write before, between and after.