पुणा International School

Shree Swaminarayan Gurukul, Zundal

Name			
Grade	Nursery	Subject	Math

Summative Assessment Assignment – II (2019-20)

1. Write numbers from 1 to 20

1	2	3	4	5	6	7	8	9	10
11	12	13	14	15	16	17	18	19	20

1	2	3	4	5	6	7	8	9	10
11	12	13	14	15	16	17	18	19	20

1	2	3	4	5	6	7	8	9	10
11	12	13	14	15	16	17	18	19	20

2.

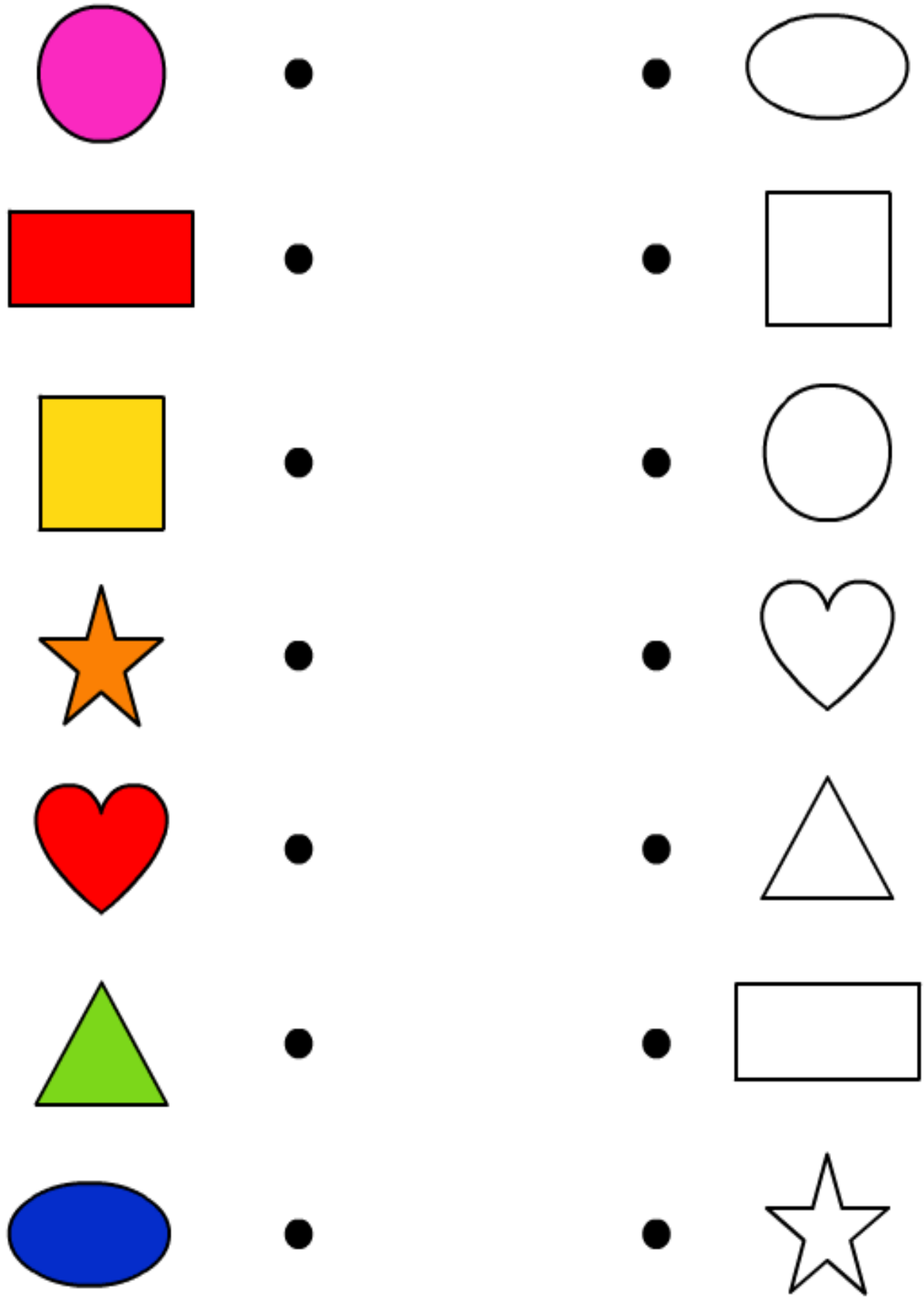

Draw a line from each shape on the left to the matching shape on the right side of the page.

3.

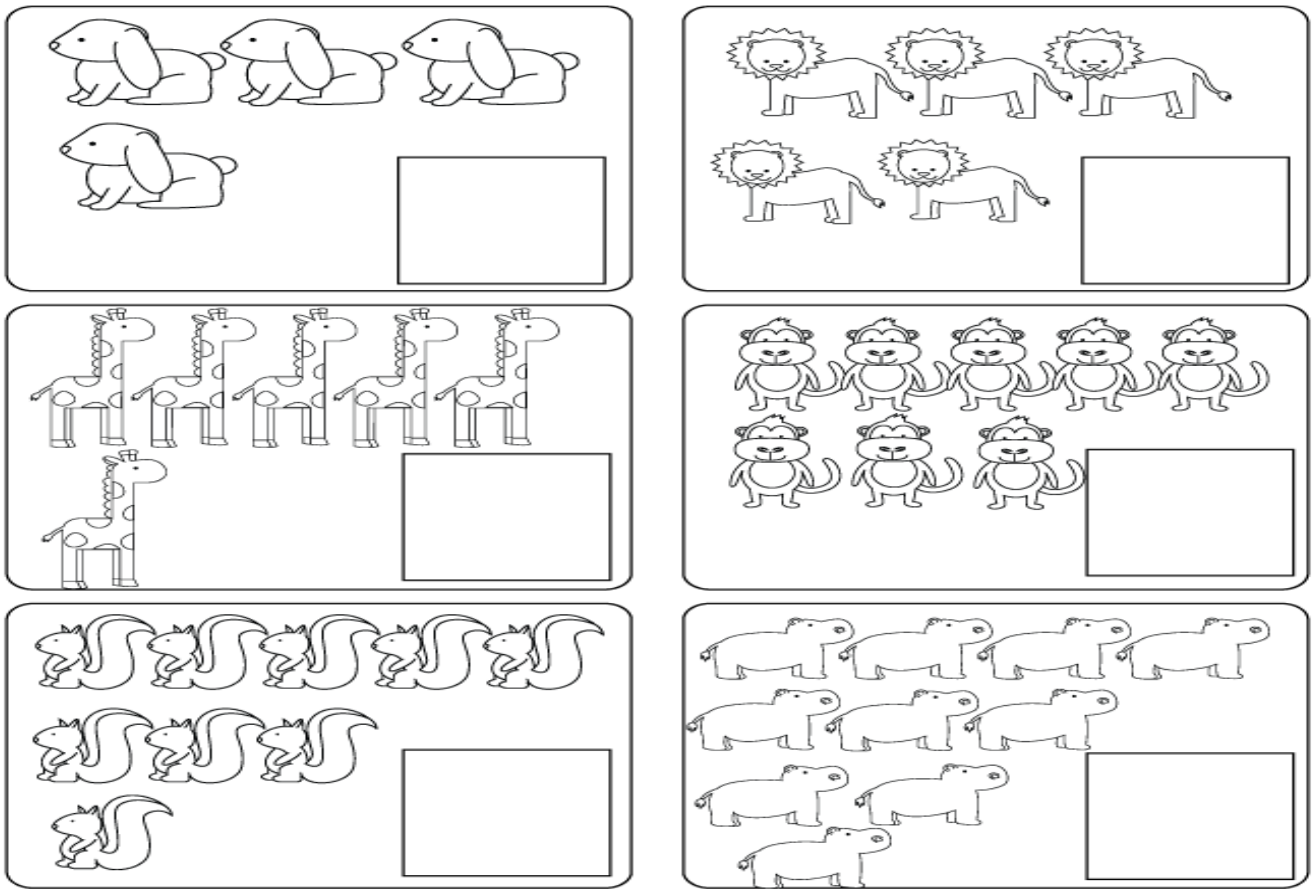

Count the number of animals in each box and write the total number inside the square box.

4.

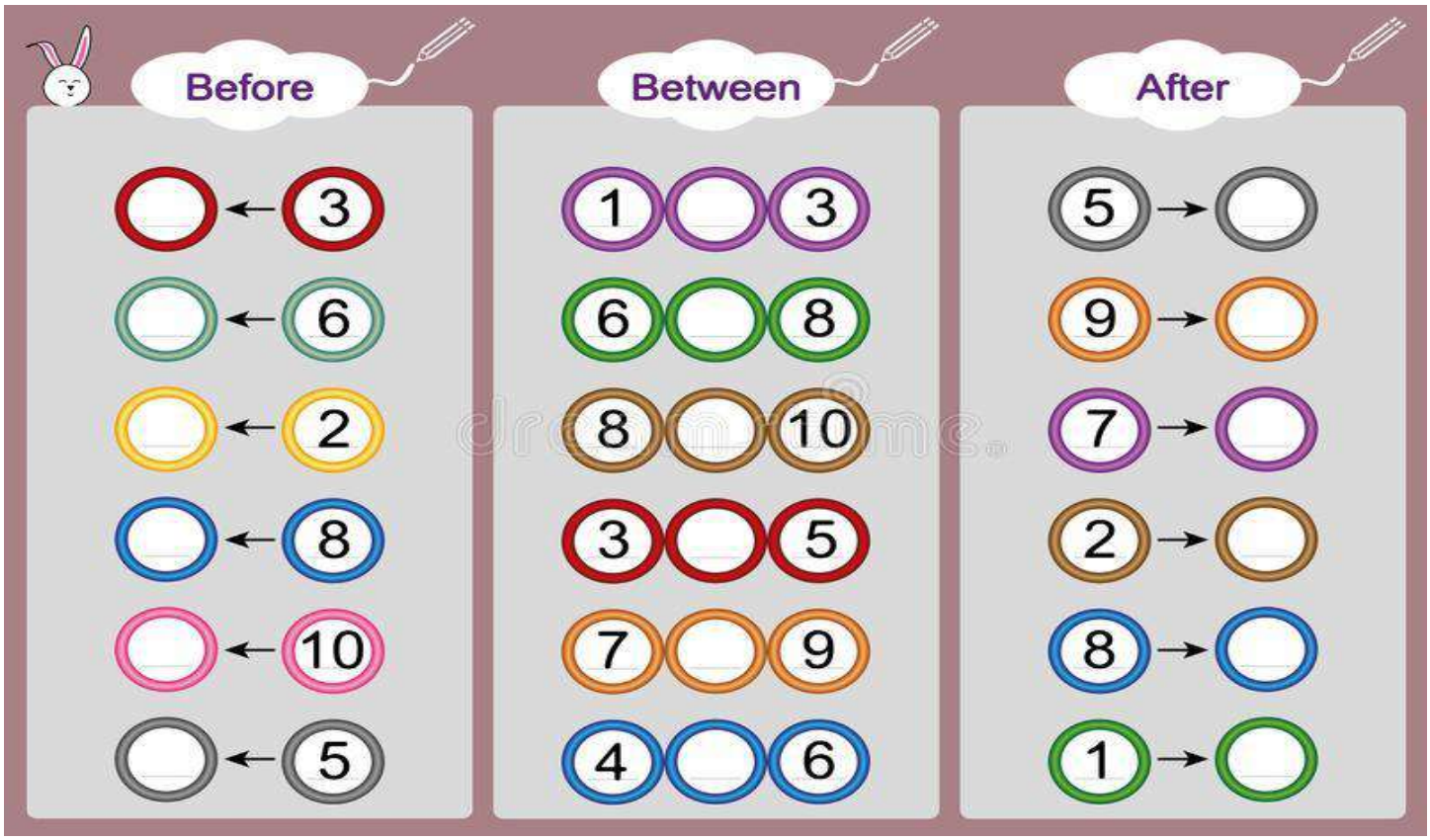

Write before, after and between.

5.

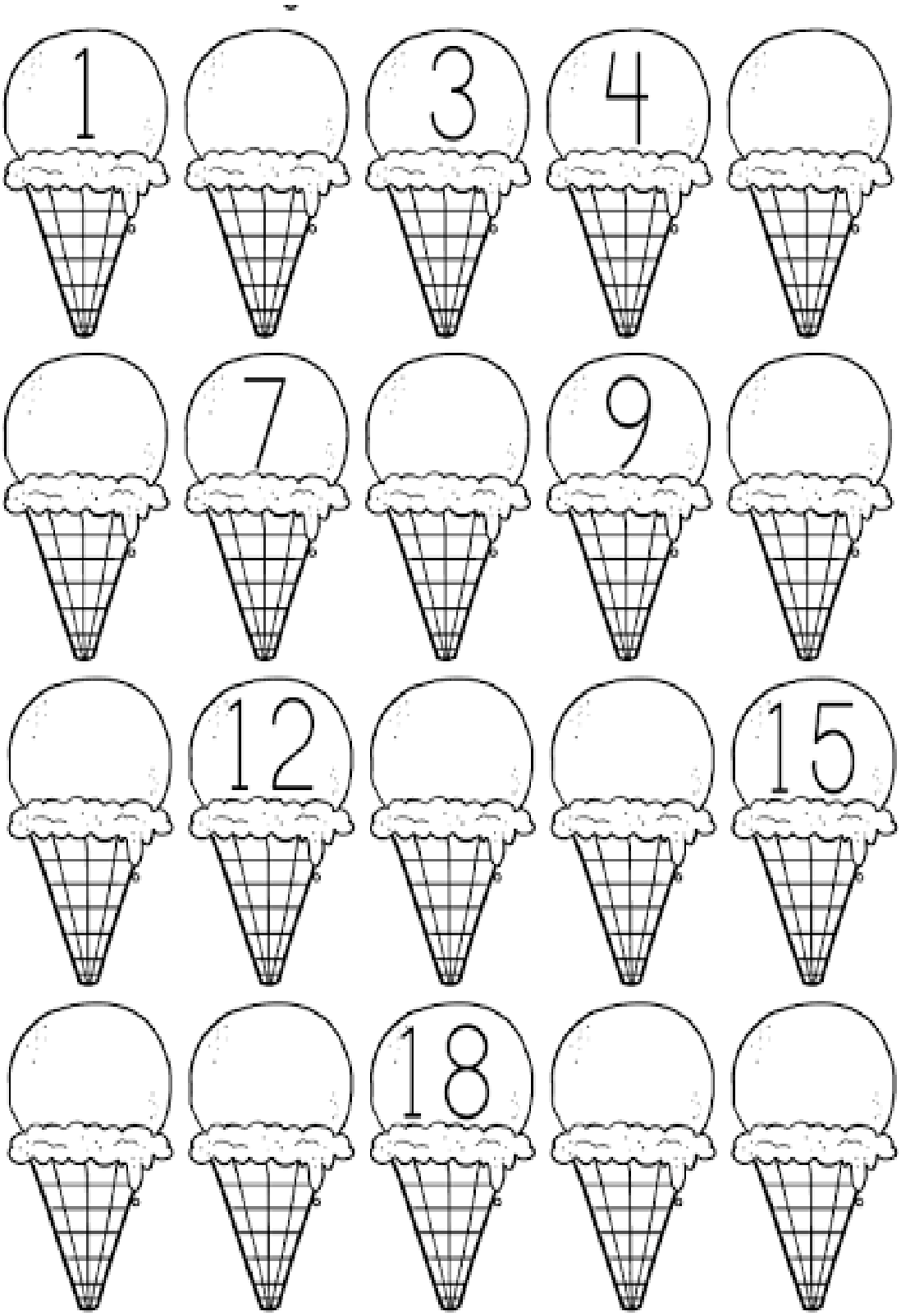

Write the missing numbers

6.

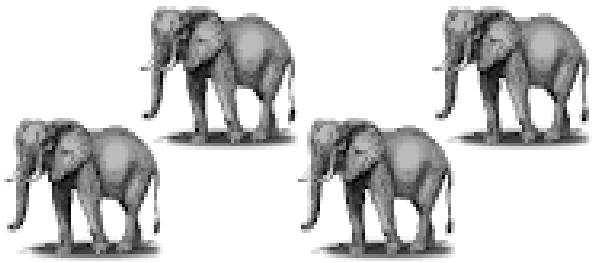

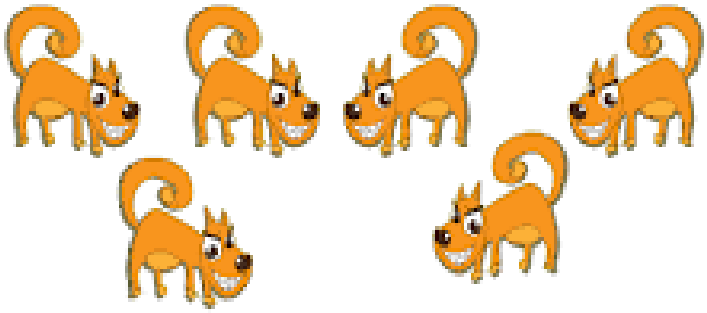

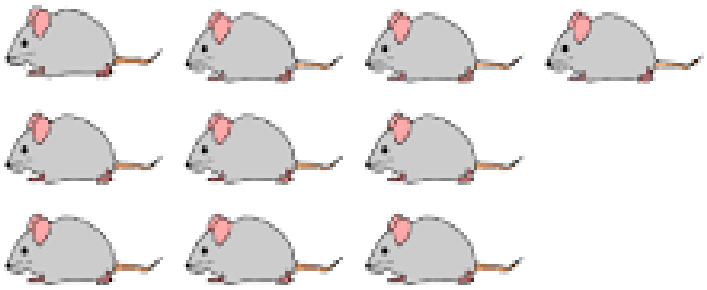

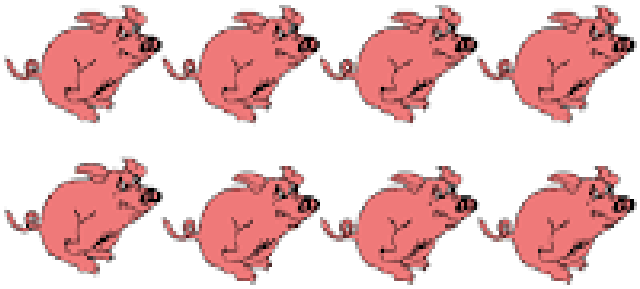

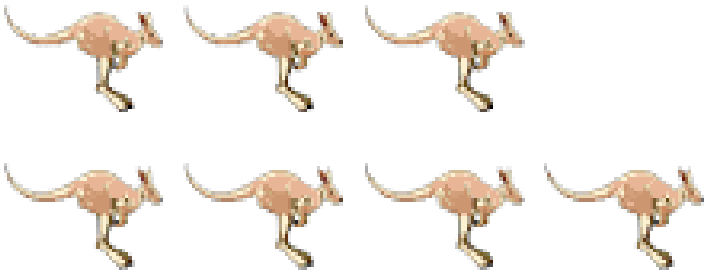

Count and match with the correct number

6

8

4

7

10

7.

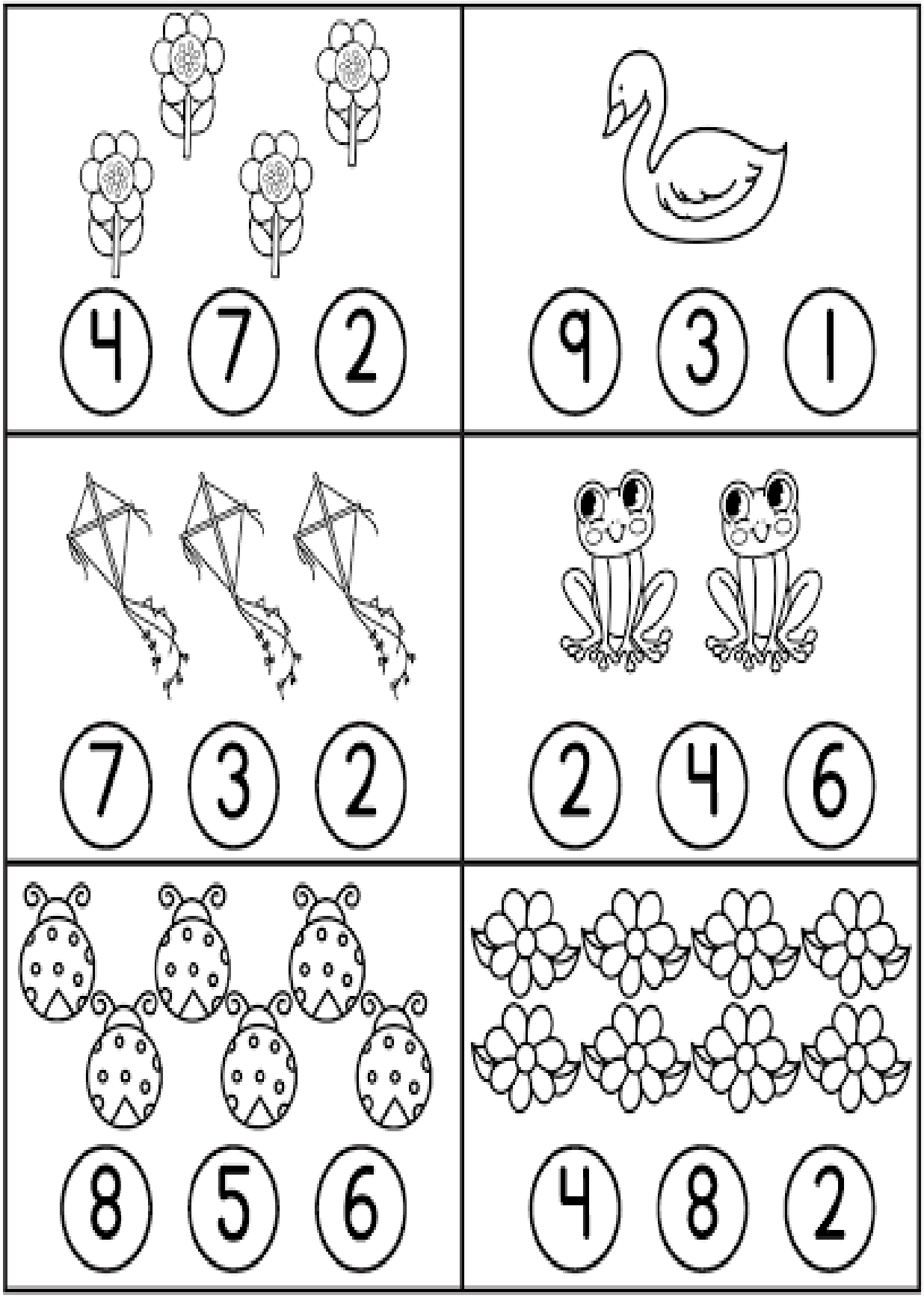

Count and colour the correct number

8.

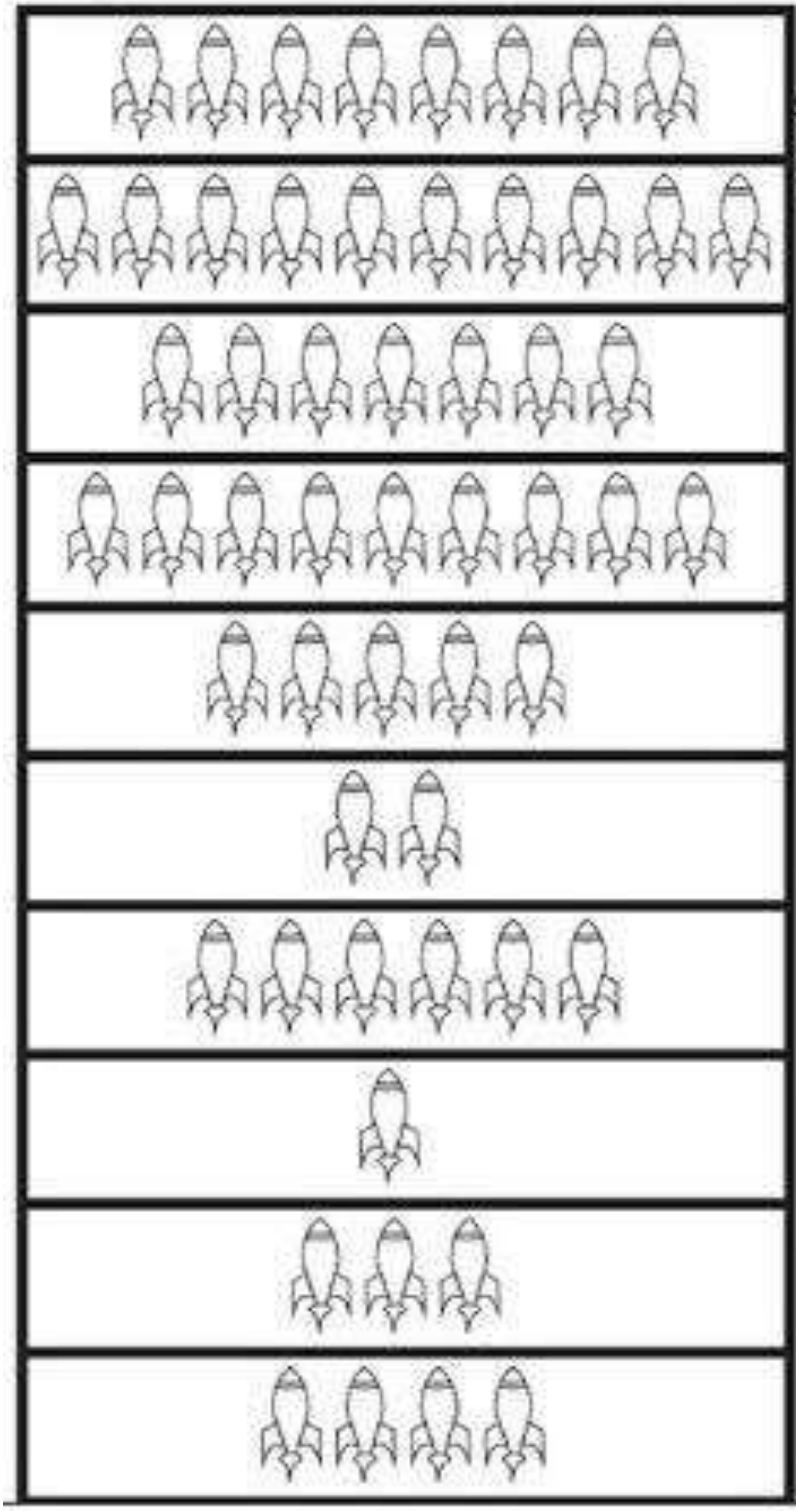

Count and match with its number name

1 one	2 two	3 three	4 four	5 five
6 six	7 seven	8 eight	9 nine	10 ten

nine

six

three

two

one

ten

seven

four

eight

five

9.

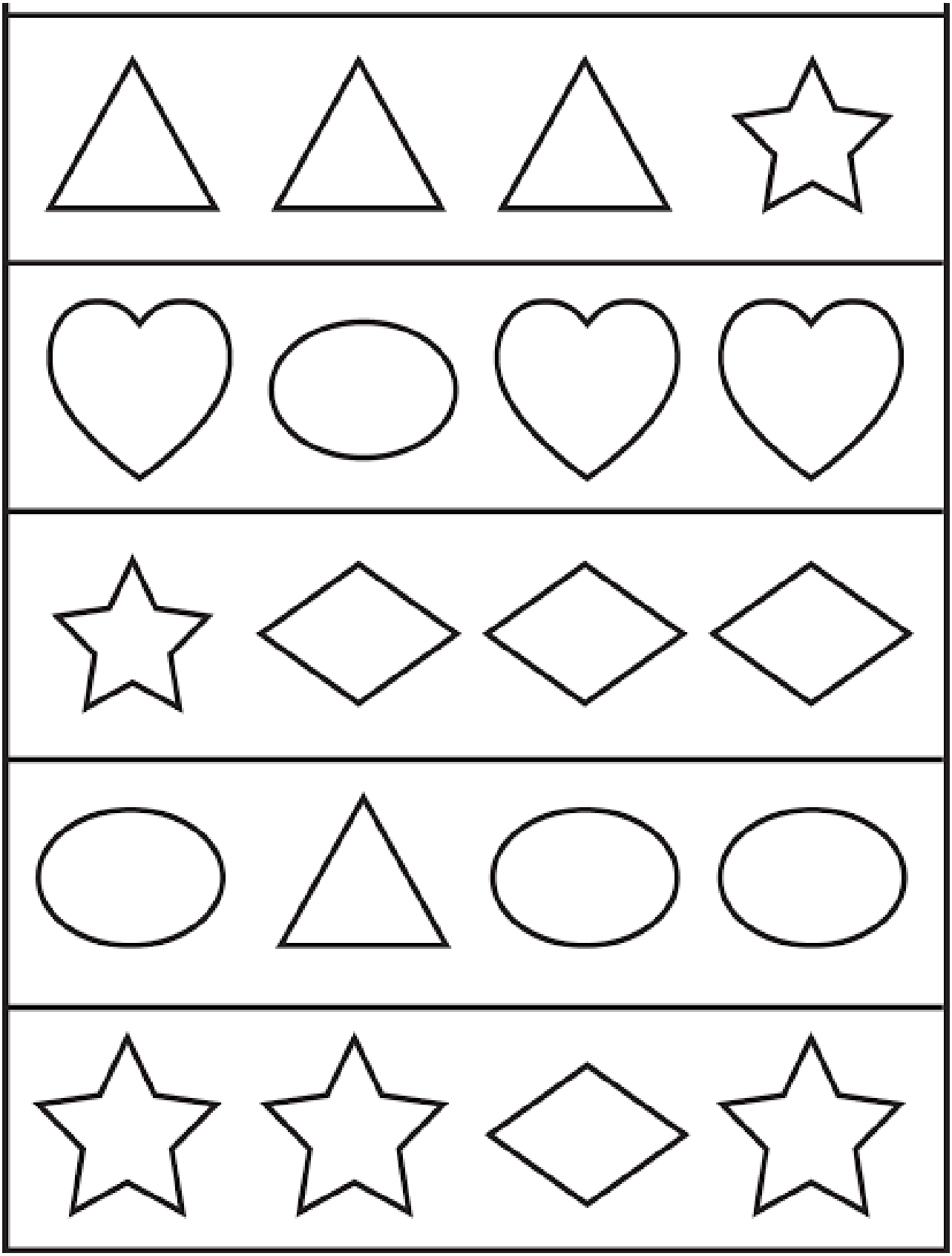

Circle the picture that is different