પુણા International School
Shree Swaminarayan Gurukul, Zundal

HALF YEARLY (2020 - 21)					
Student's Name:		**Grade**	**NURSERY**	**Roll No.**	
Date:	**08/09/2020 (Tuesday)**	**Time**	**3 hrs.**	**Subject**	**MATHS**
Teacher's Sign.				**Total Marks**	**60**

Q.1

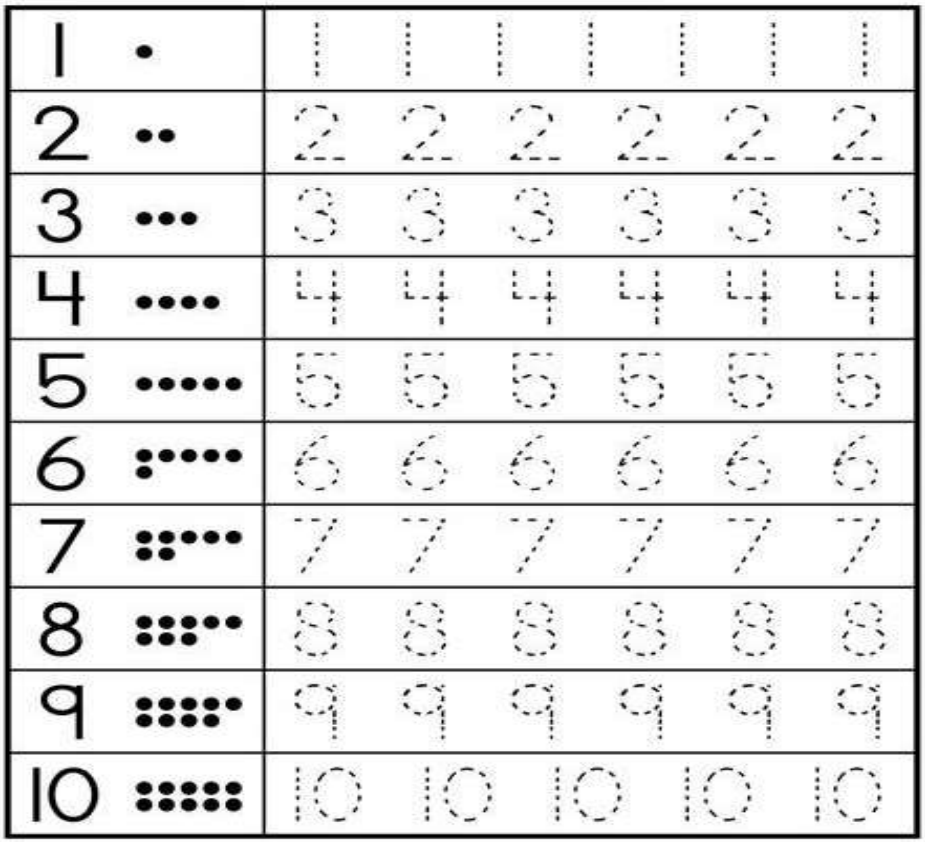

Trace the Number 0 to 10. [10 Marks]

Q.2

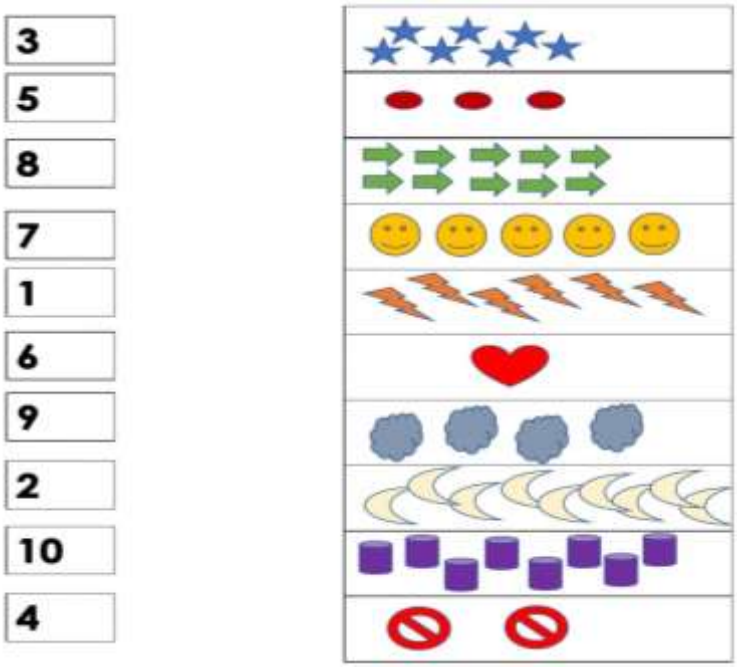

count and math the numbers with picture. [10 Marks]

Q.3

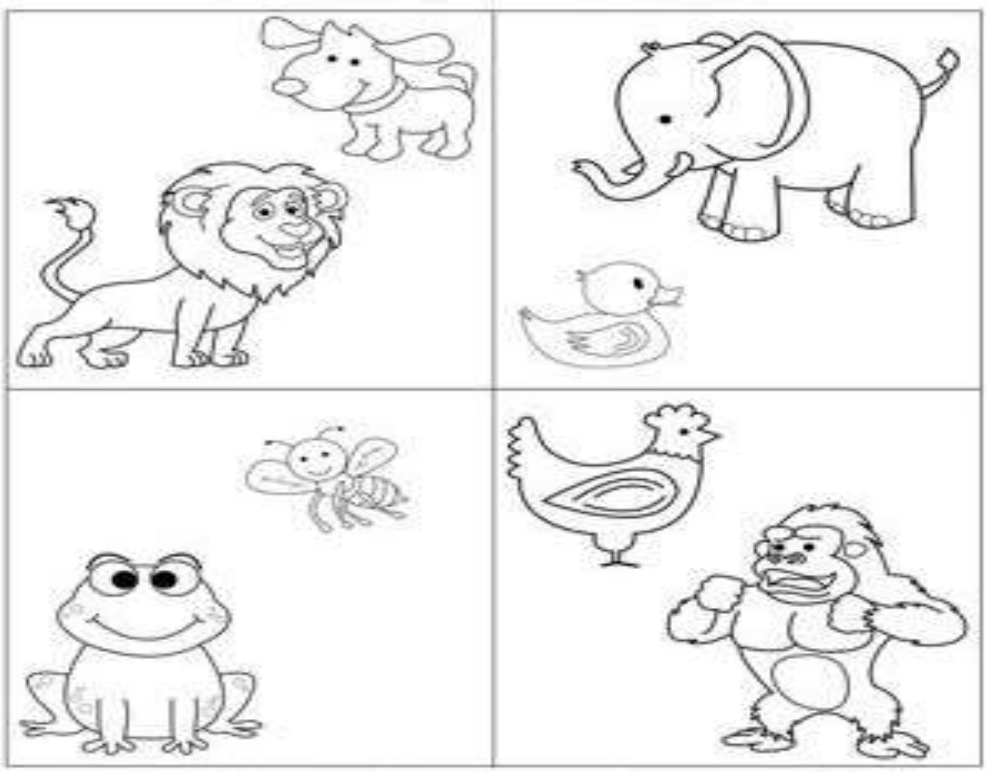

Colour the big picture. [10 Marks]

Q.4

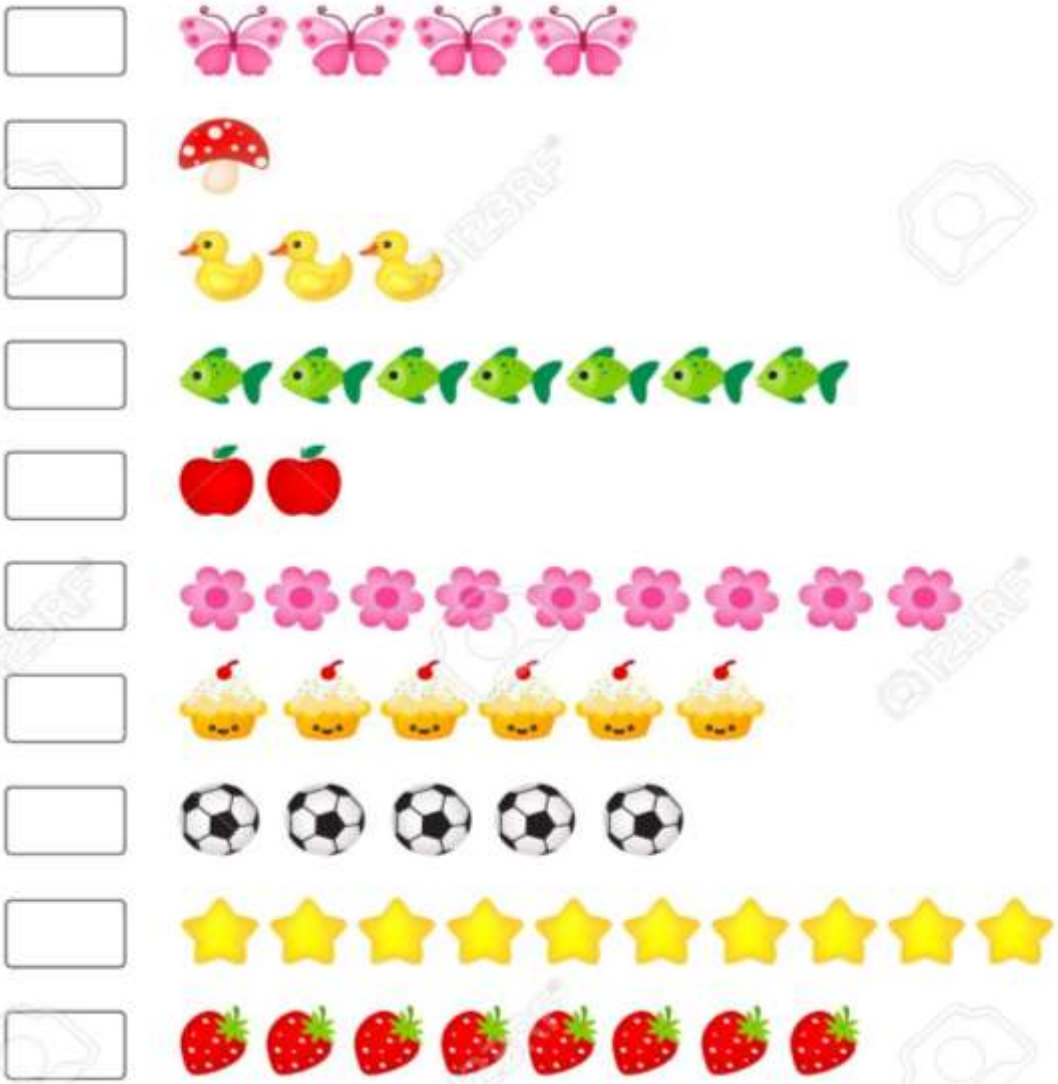

Count and write the number in box. [10 Marks]

Q.5

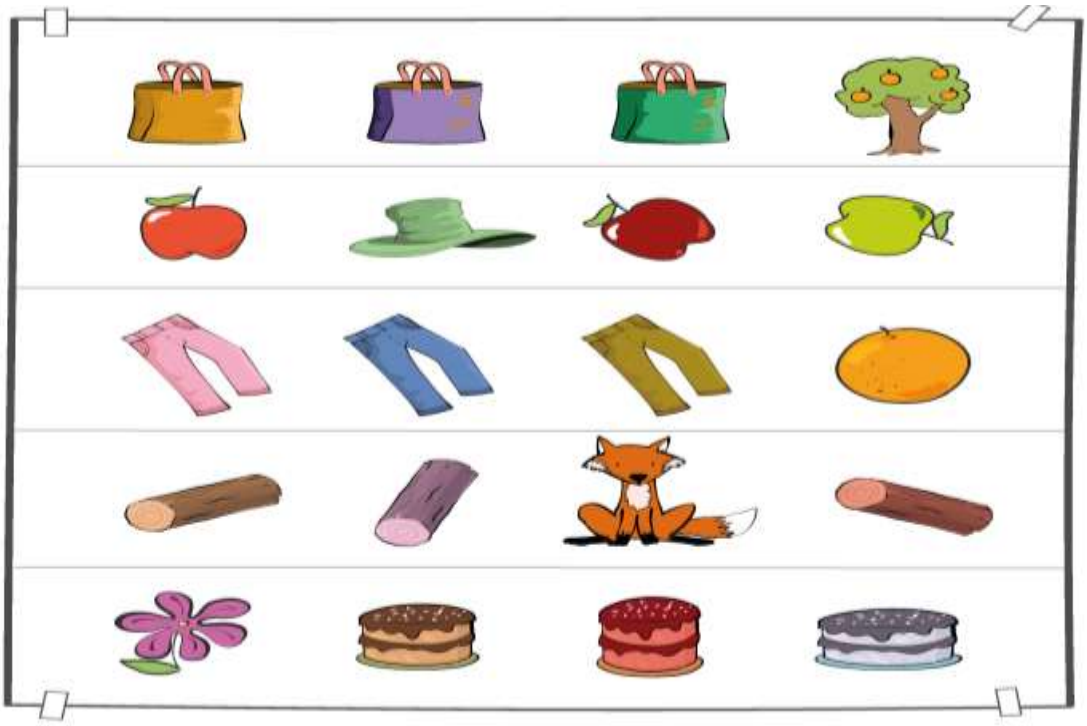

Circle the Different item each group. [10 Marks]

Q.6

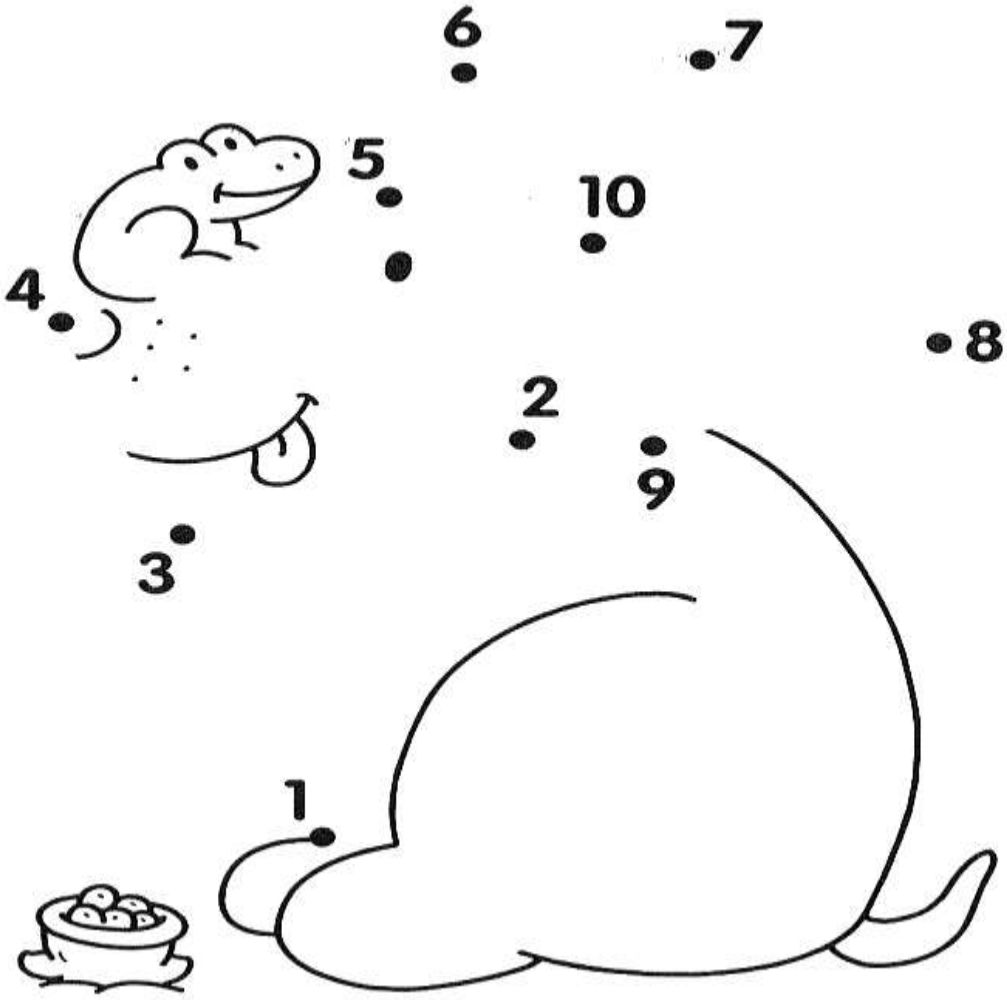

join the dot and colour the picture. [10 Marks]