पुणा International School
Shree Swaminarayan Gurukul, Zundal

Worksheet - Maths

Name - Ch -1What is long , what is round ? Grade II

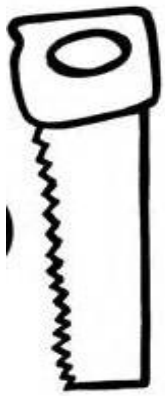

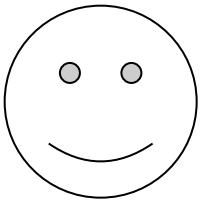

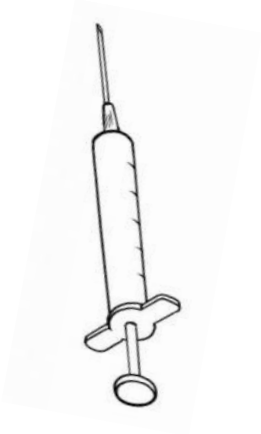

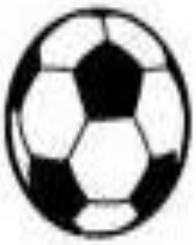

- Colour the long objects and circle the round objects.

- Draw any two objects that can be roll and slide both.

- Circle the correct option and draw a picture of an object .

Q1. Which type of objects can roll.

a) Circle shape

b) Round shape

c) Flat shape

d) Triangle shape

Q2 . Which type of objects can slide .

a) Oval shape

b) Round shape

c) Circle shape

d) Flat shape

ROLL, SLIDE, STACK!

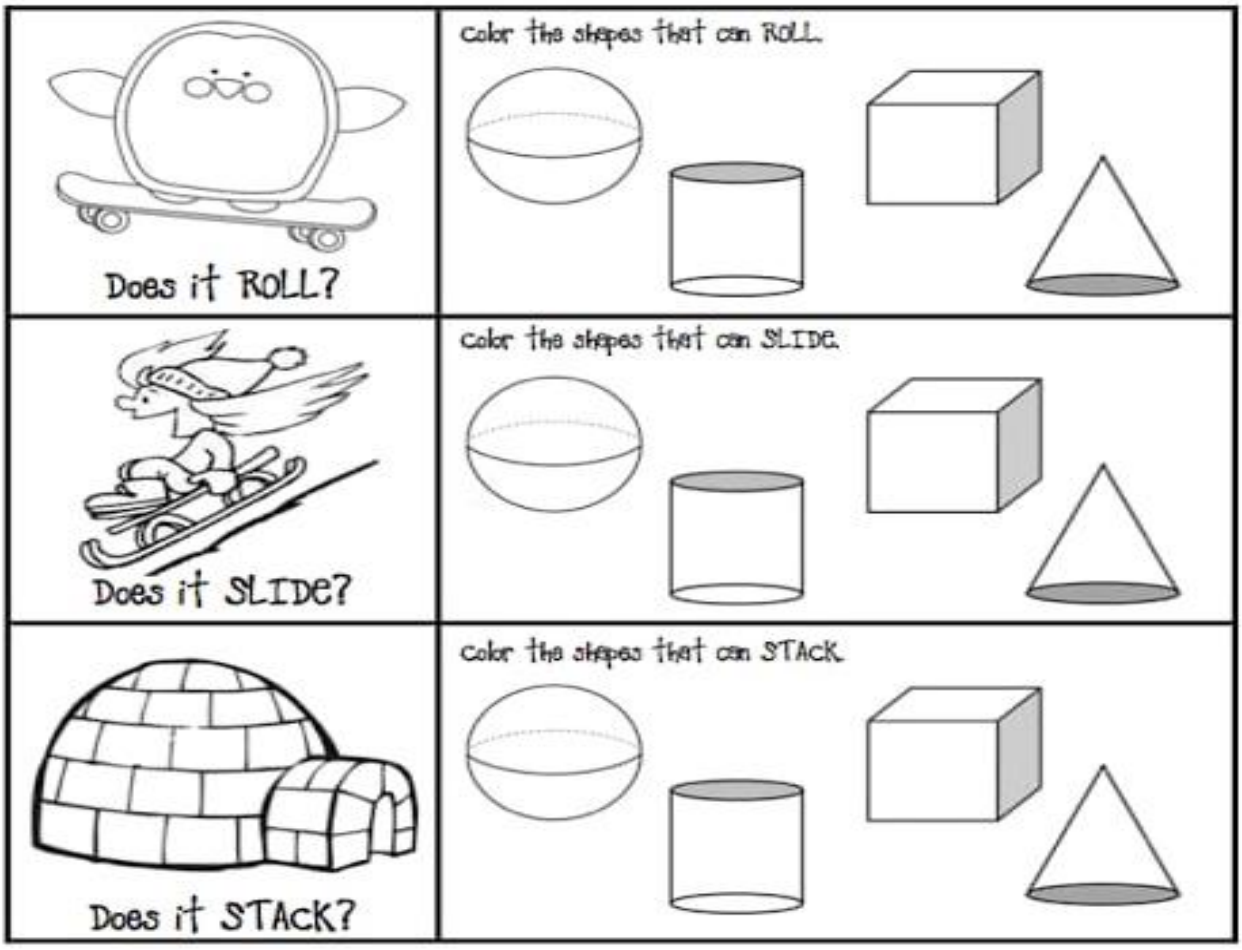