पुणा International School
Shree Swaminarayan Gurukul, Zundal

Sub- Maths **Grade -I**

1.

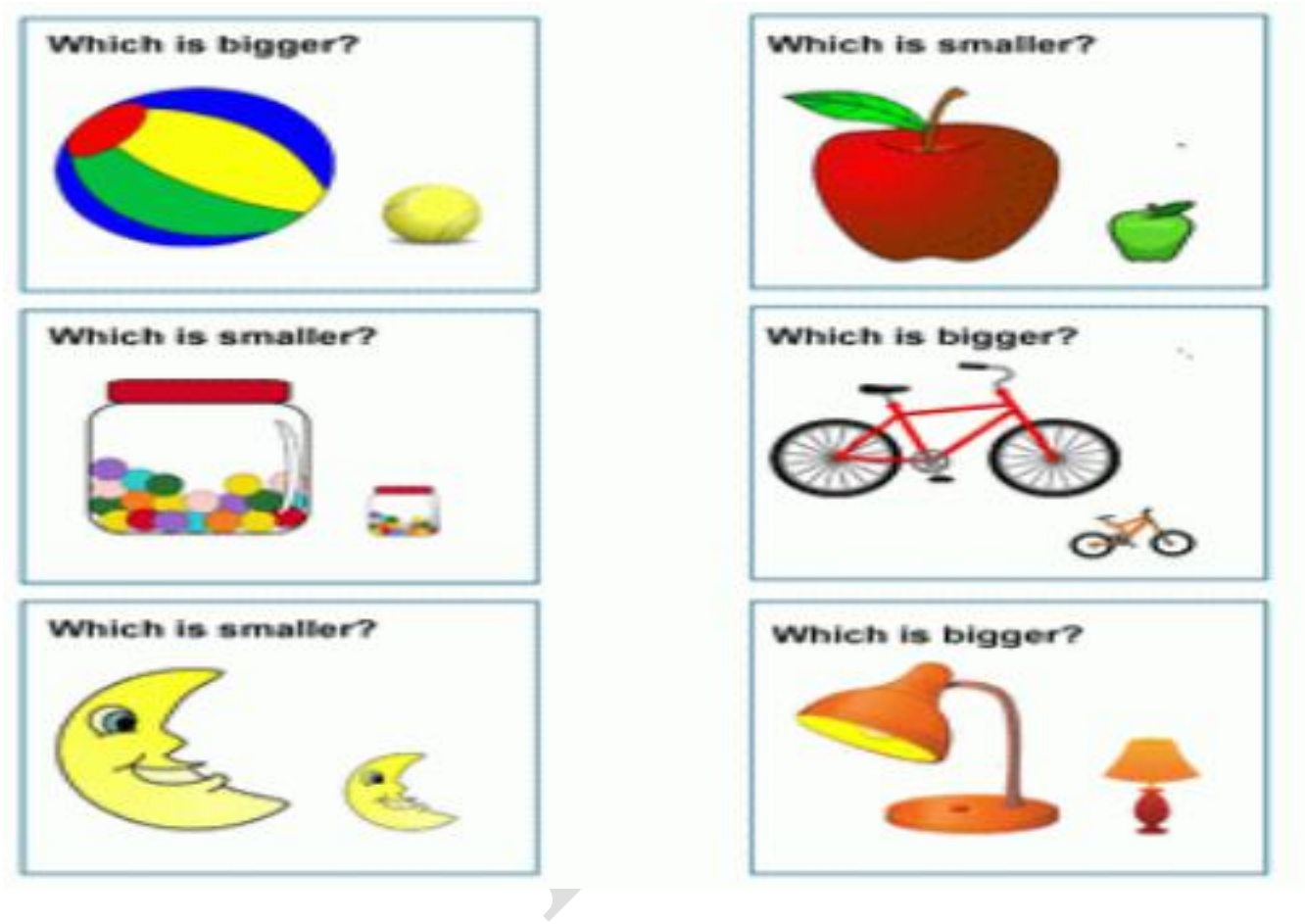

Look at the picture in the boxes . Answer the questions by circling the correct picture.

2- Smallest and Biggest

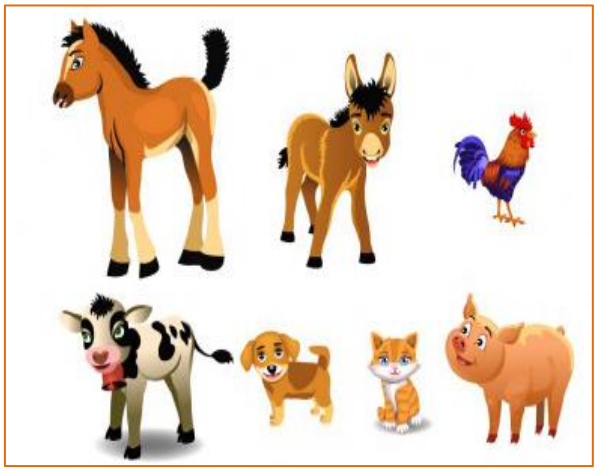

I- Circle the biggest picture you can see below:

II- Circle the smallest picture you can see below:

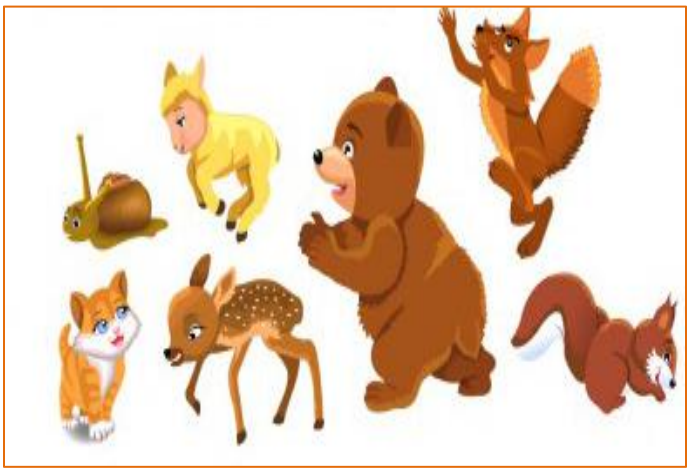

3-

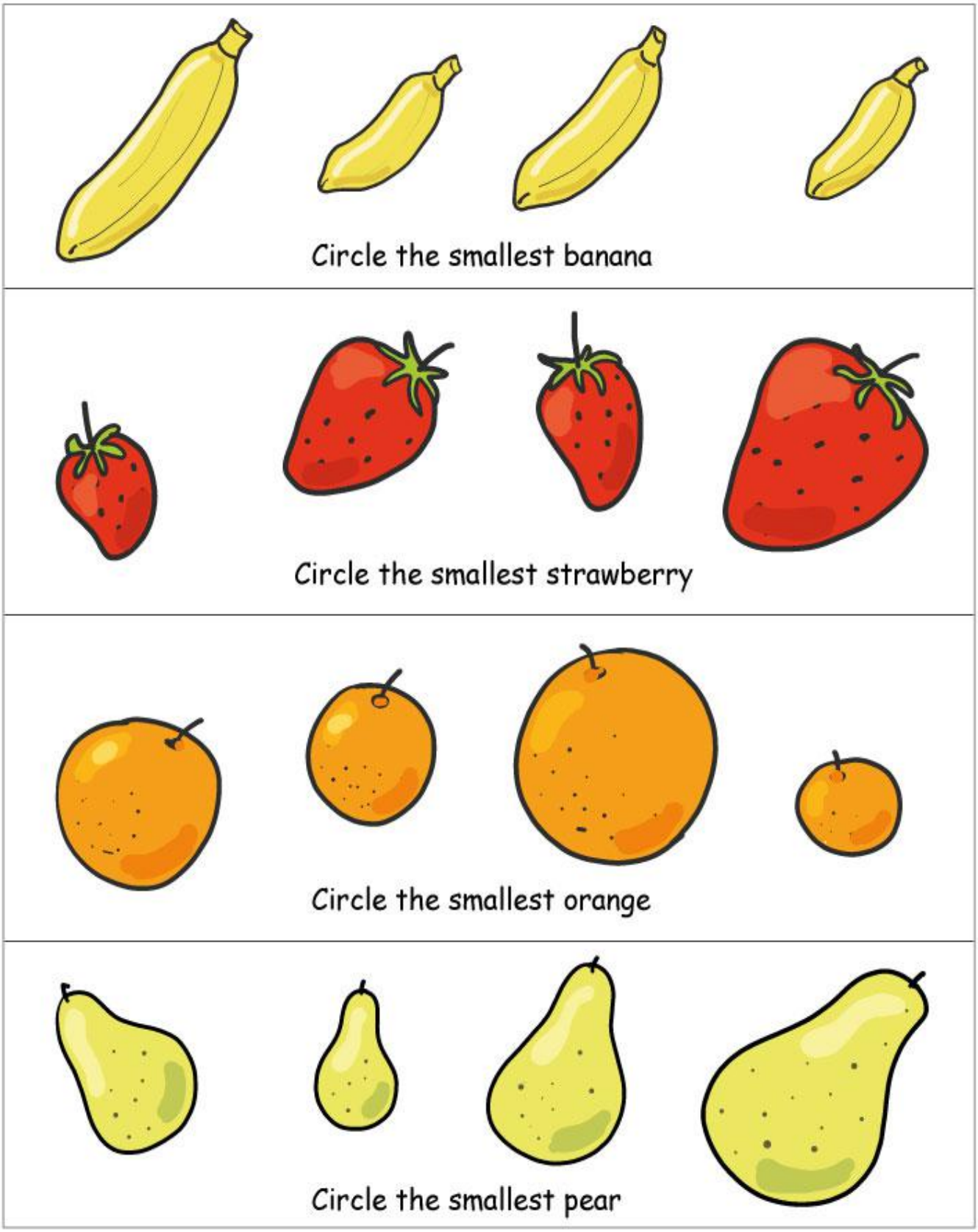

Which is smallest?

4-

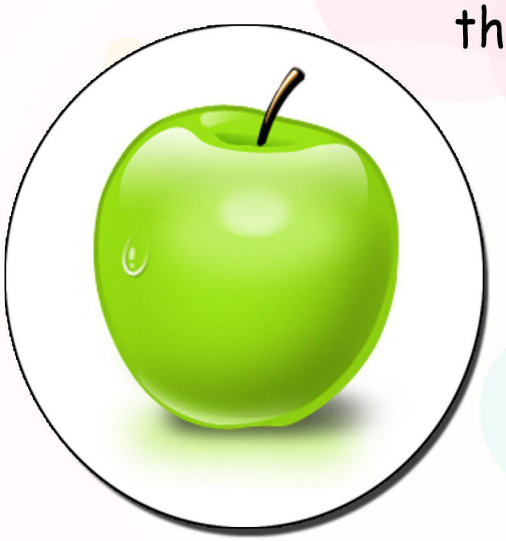

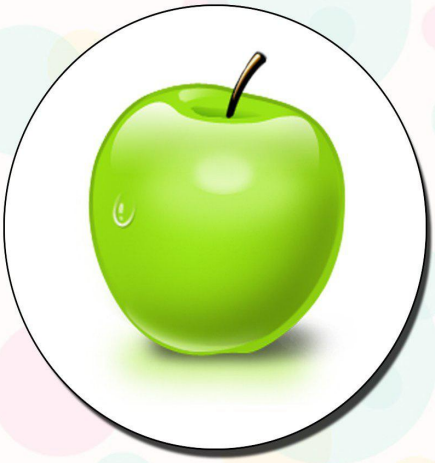

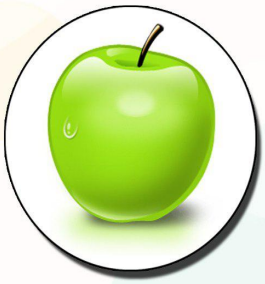

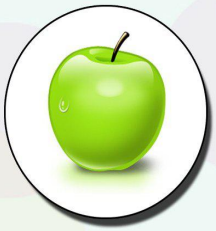

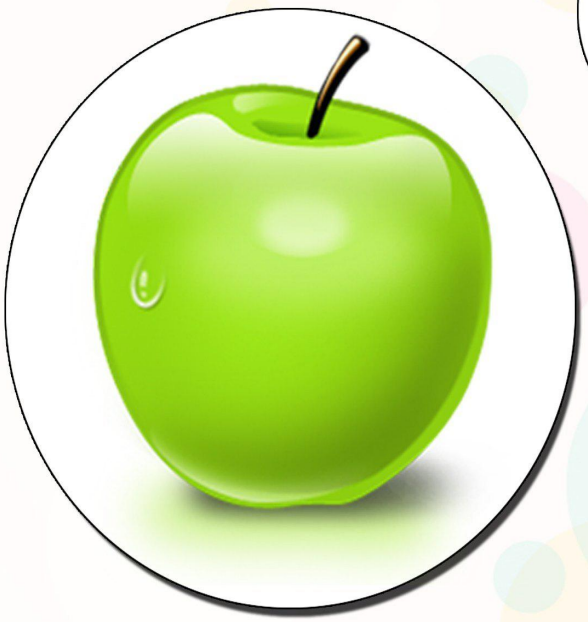

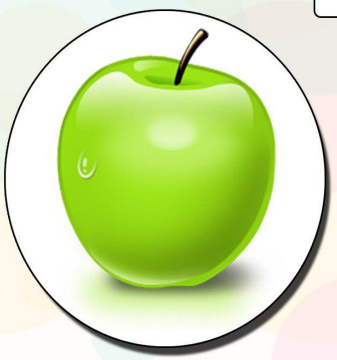

Smallest to Biggest

Number the pictures from the smallest to the biggest.

5-

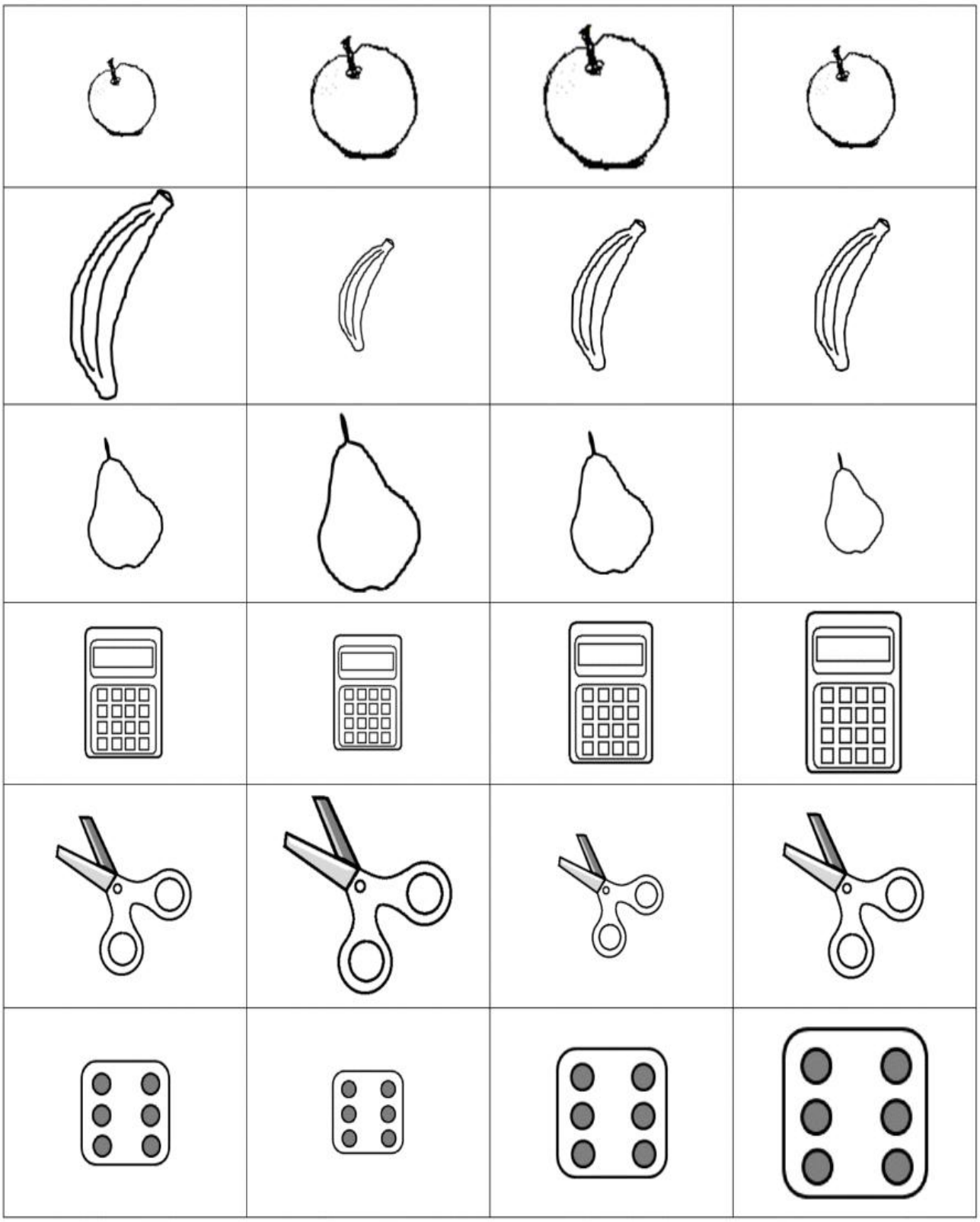

Colour the biggest object in each row.