पुणा International School

Shree Swaminarayan Gurukul, Zundal

Name:	Class: IV	Subject: Maths

Worksheet

CH-1 Building withbricks

Q1. A brick has_____faces.

Q2. One brick cost 15/- then,

20 bricks cost ☐

Q3.

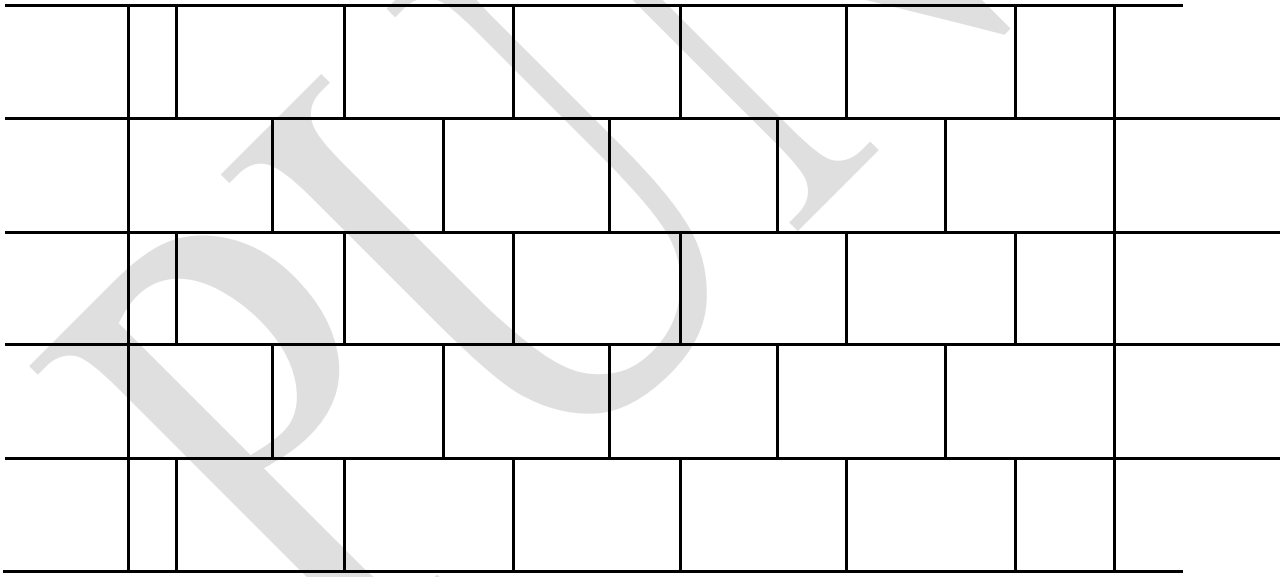

In the given wall how many bricks are used?

Q4. Bricks are made from? Tick the correct answer?

Stone	Soil	Wood	Glass
A	B	C	D

Q5. A brick has more than six corners. (Yes / No)

PUNA

Q6.

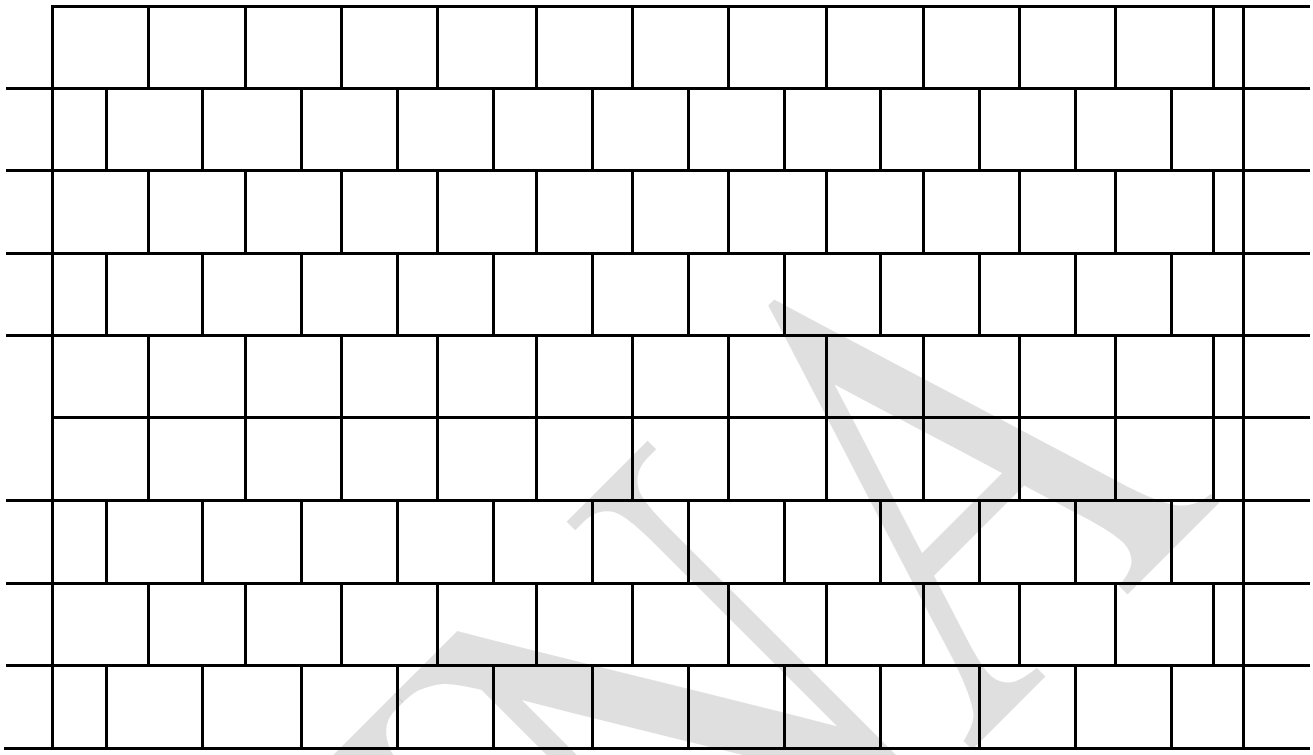

Make a Jaali pattern on the wall and colour it.

Q7.

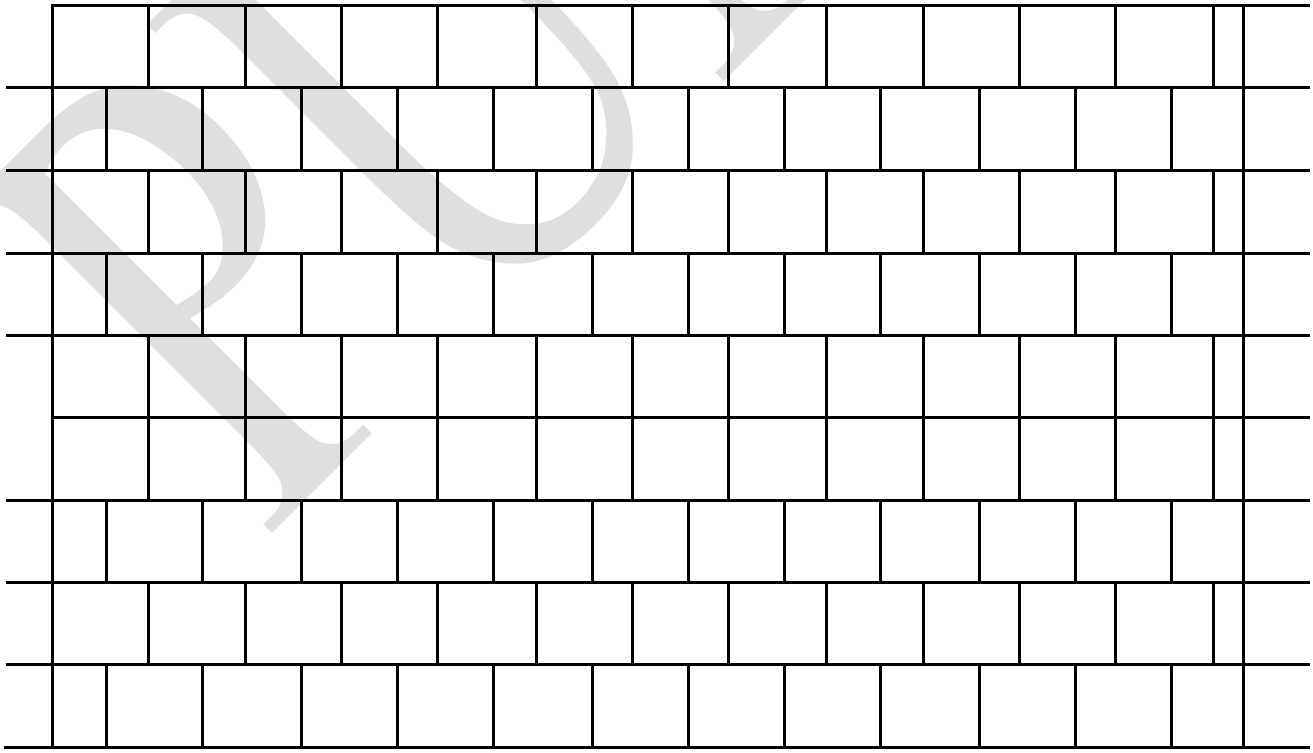

Make a Jharokha pattern on the wall and colour it.

PUNA

PUNA