पुणा International School

Shree Swaminarayan Gurukul, Zundal

Name _____ Subject : Math

Grade: Sr. KG **Worksheet : 2**

Pre- Math Concept.

1. Circle the big dog.

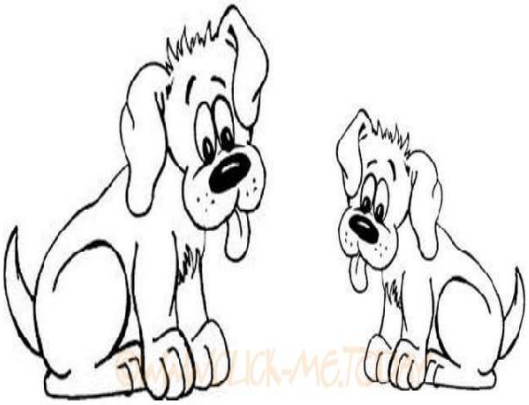

Circle the small fruit.

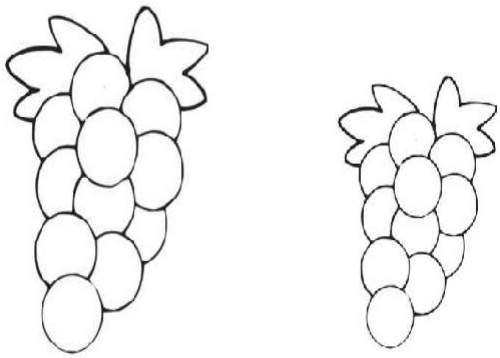

2. Circle the tall one.

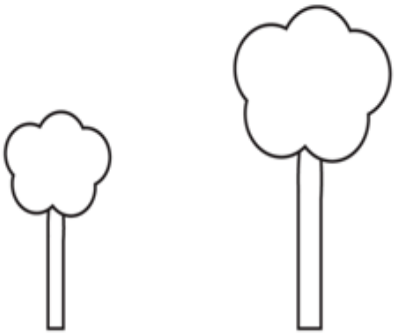

Circle the short one.

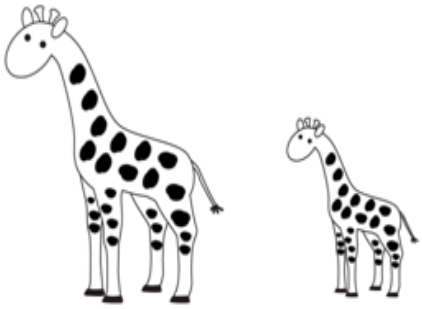

3. Circle the heavy one.

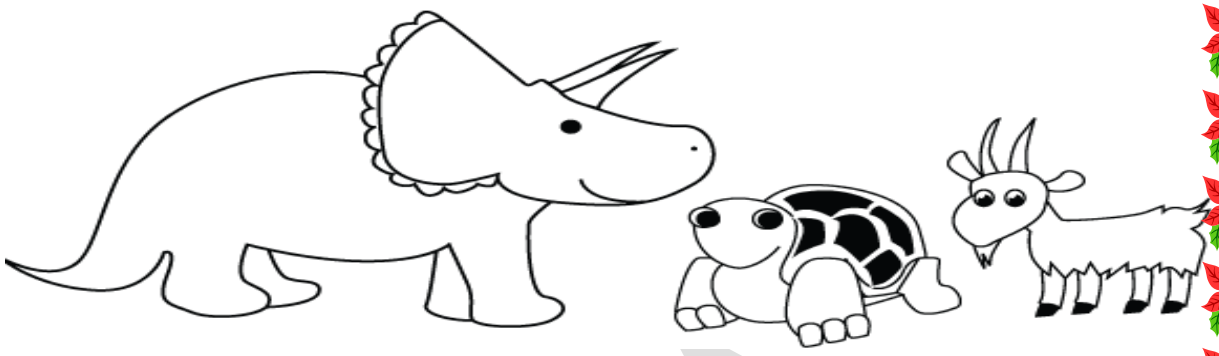

Count and colour the same number of box

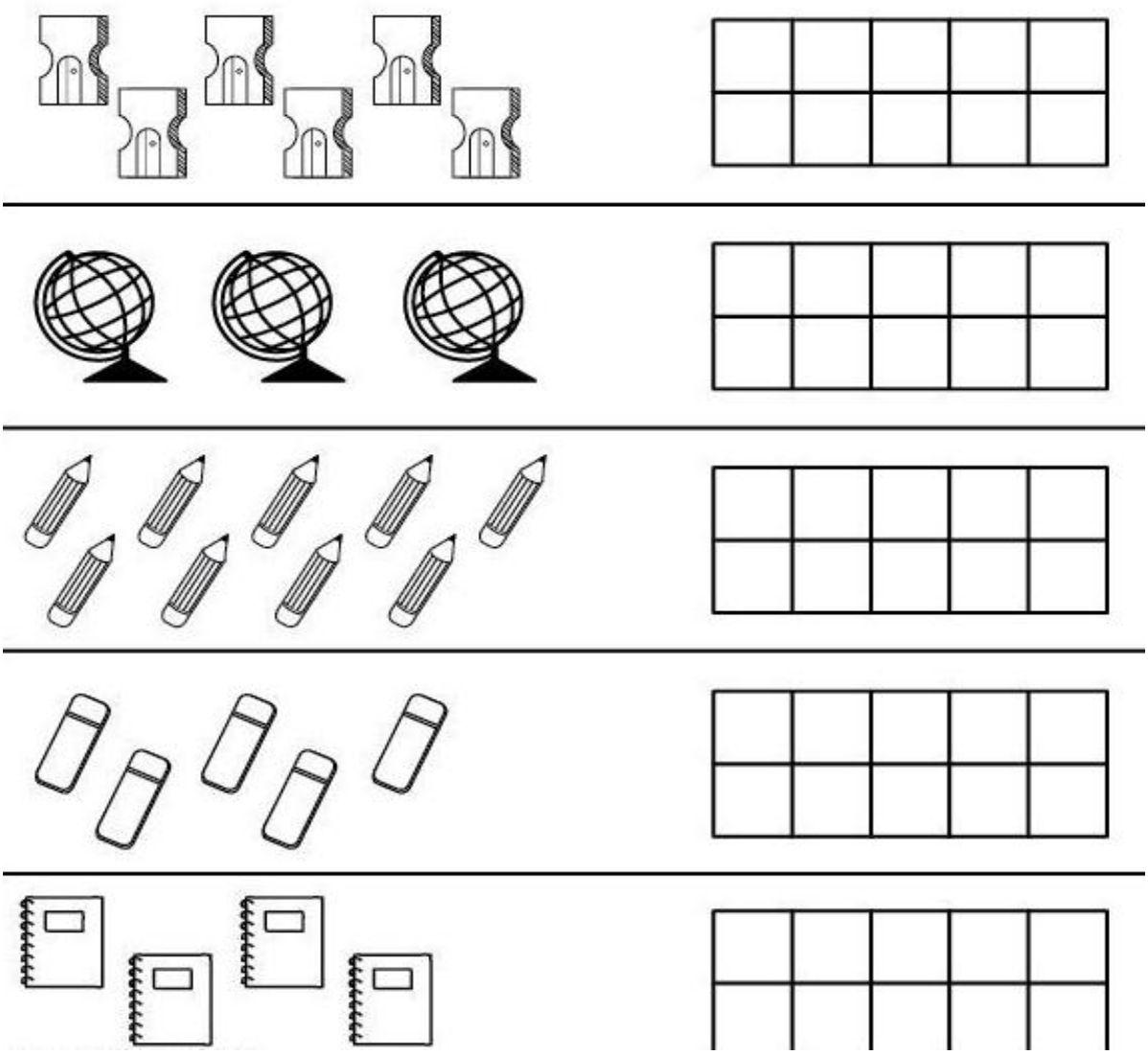

Indoor Activity.

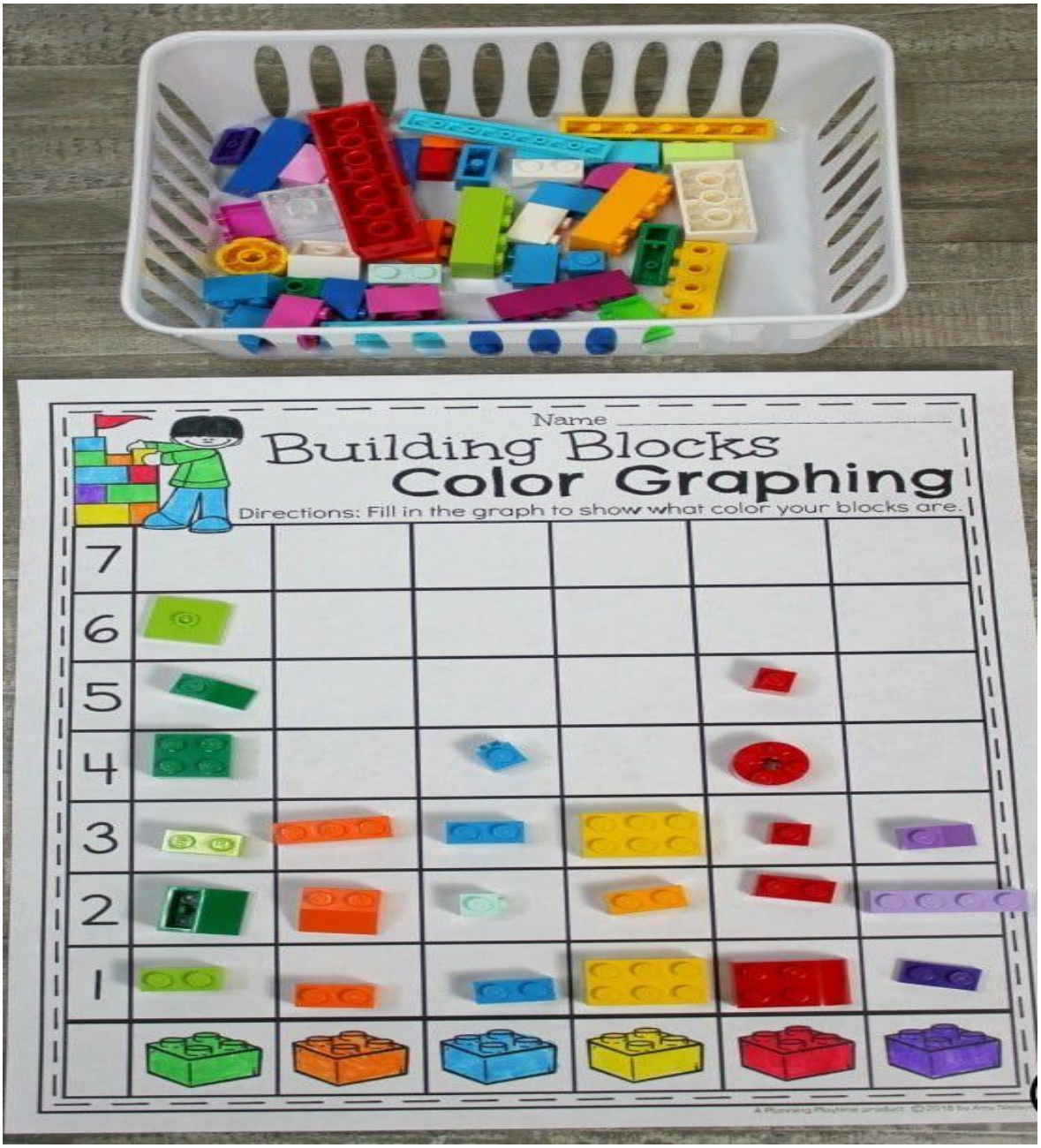

PUNA