पुणा International School

Shree Swaminarayan Gurukul, Zundal

Sub- Maths **Grade -I**

1. Draw the circle of the correct answer.

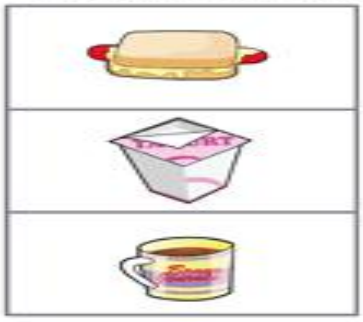

What is in the middle ?

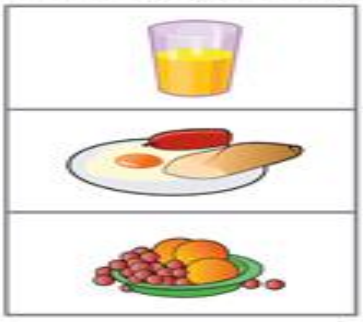

What is at the bottom ?

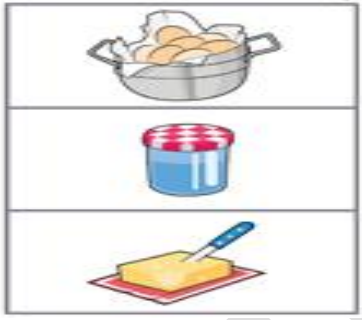

What is at the top ?

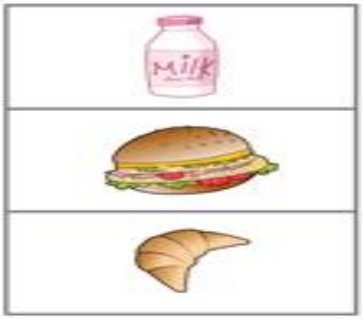

What is in the middle ?

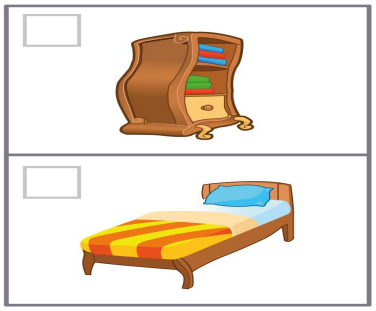

What is at the bottom ?

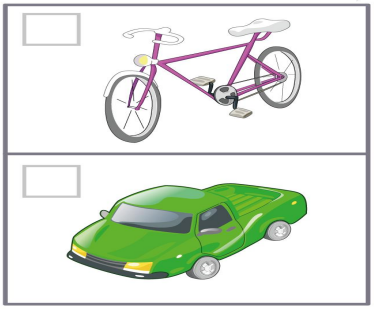

What is at the top ?

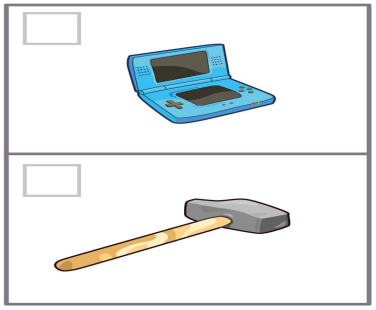

What is at the top ?

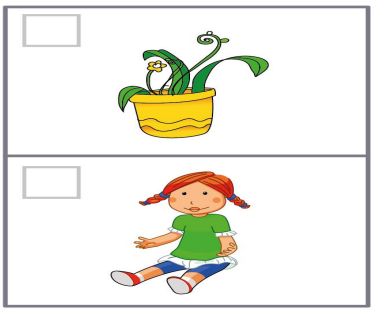

What is at the bottom ?

2. Colour the pictures as given instruction :- Top - Blue , Bottom - Red

I-

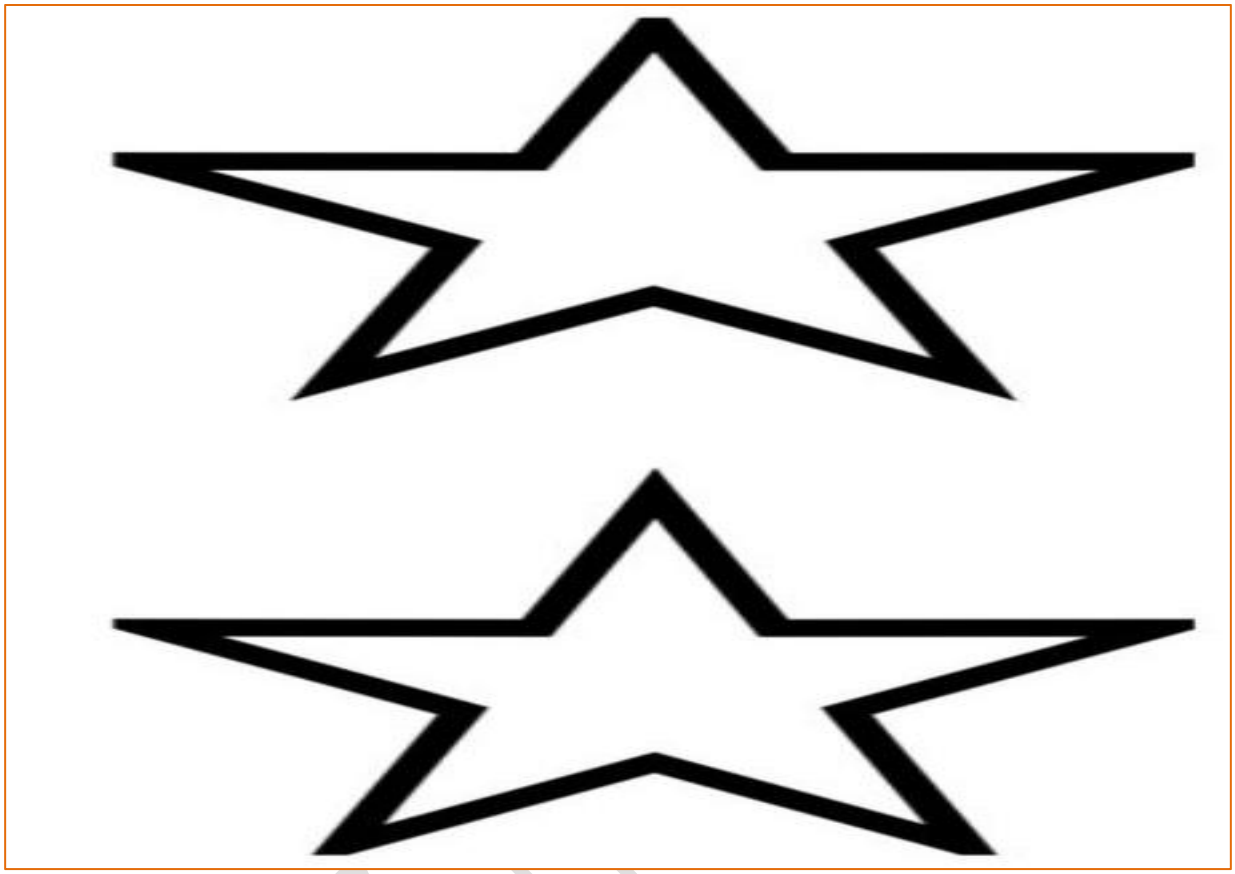

II-

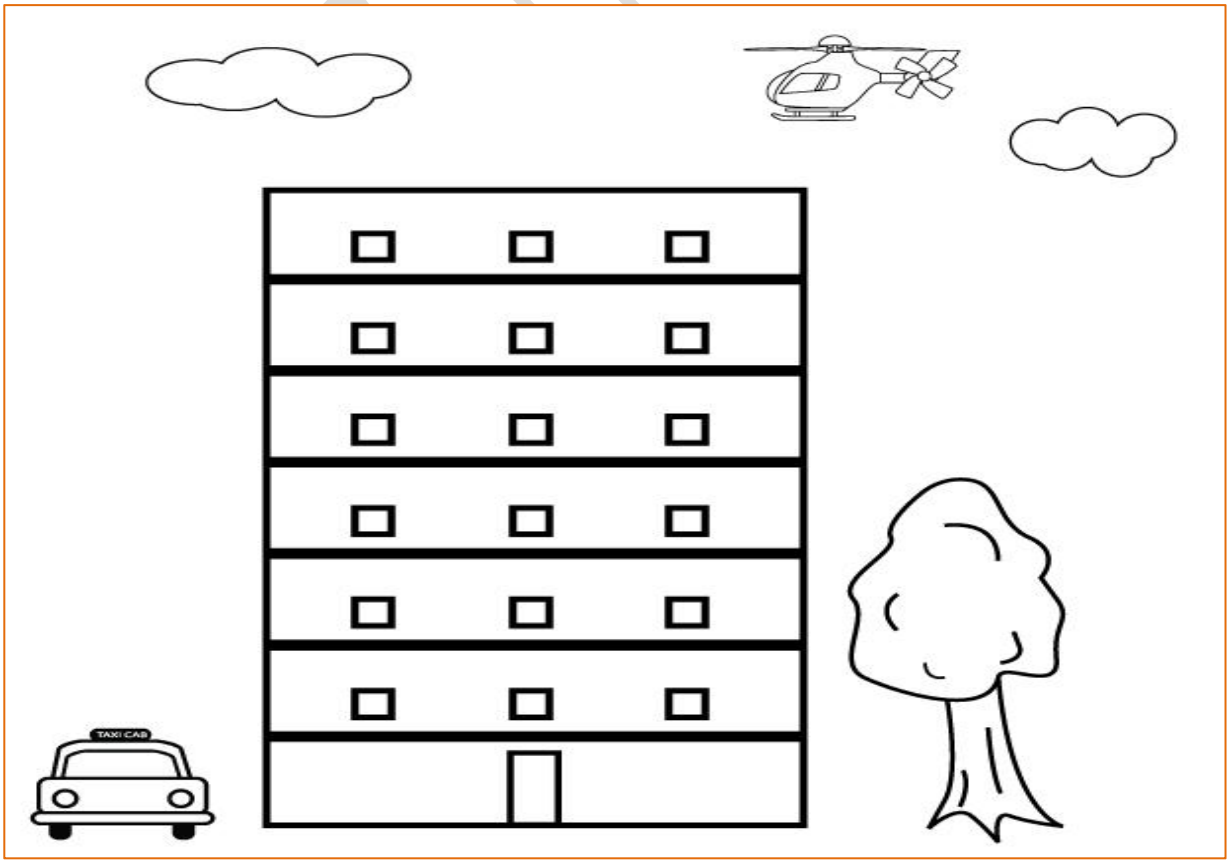