पुणा International School
Shree Swaminarayan Gurukul, Zundal

Class : Junior K.G

Math

Sample Book

2020 – 21

Prepared by
ShuchiChavda

Write Numbers 31 to 40.

41				
42				
43				
44				
45				
46				
47				
48				
49				
50				

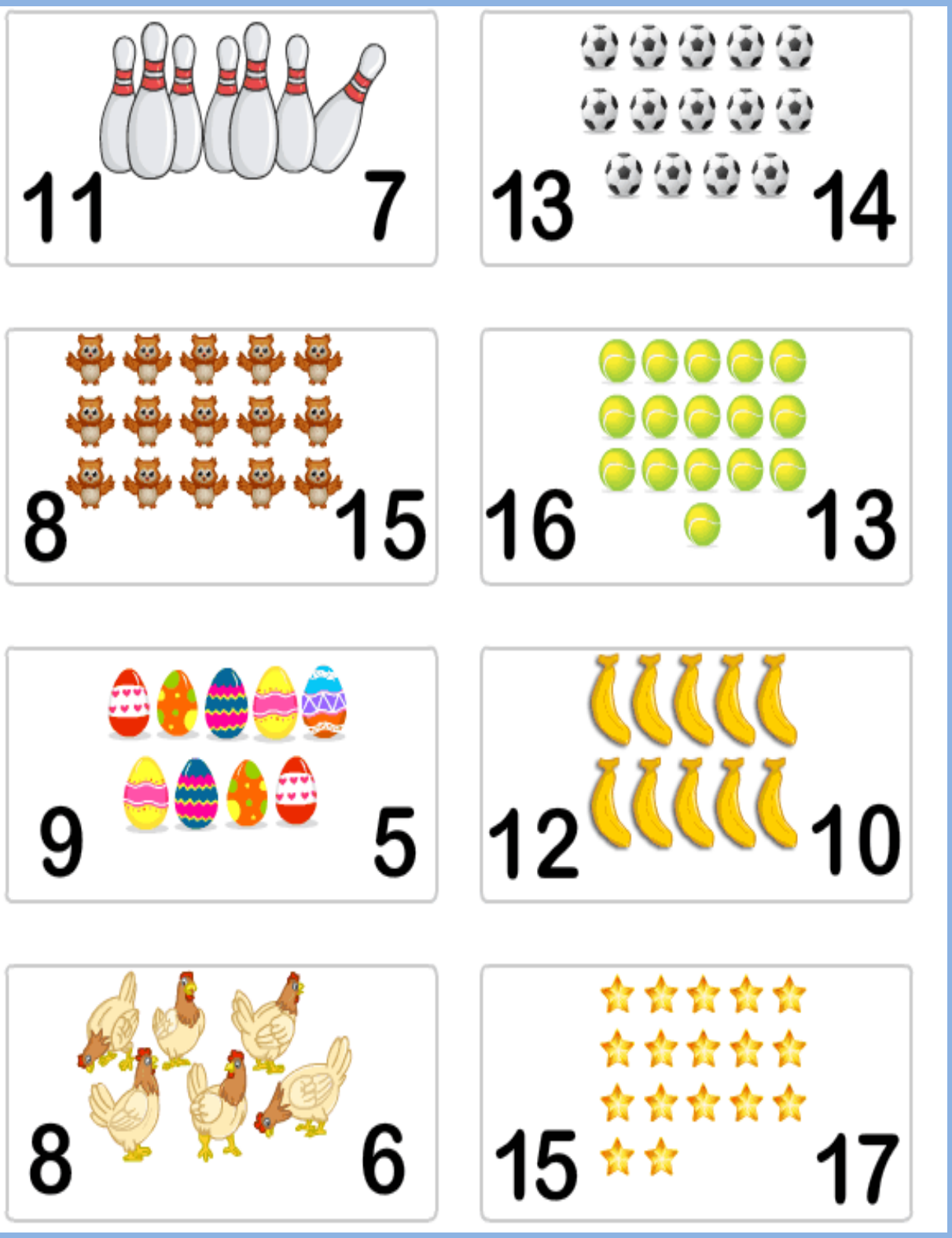

Count the objects and circle the correct number.

Write the missing numbers.

1	11	21	31	41
3	13	23	33	43
5	15	25	35	45
7	17	27	37	47
9		29		49
10	20	30	40	50

Count the object and match with the number name.

Two

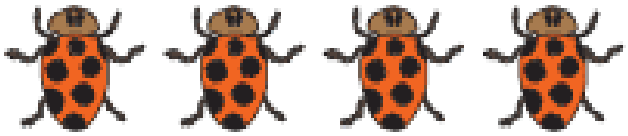

Five

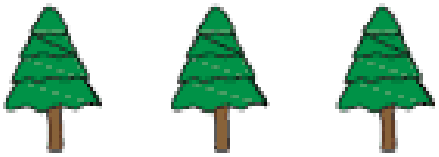

Three

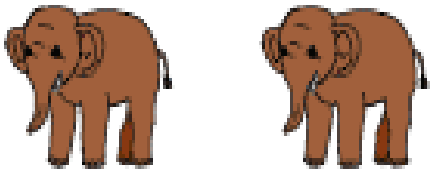

One

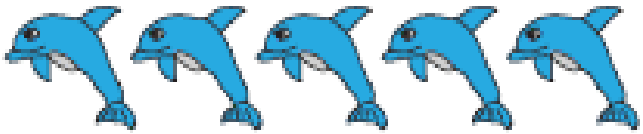

Four

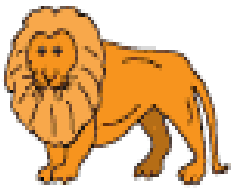

Fill in the missing letters.

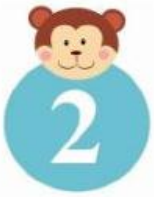

t__o

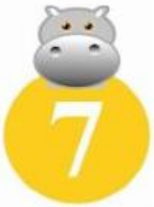

__even

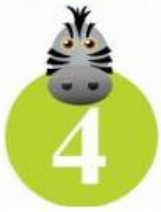

fou__

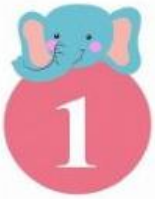

__ne

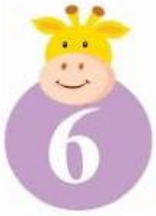

s__x

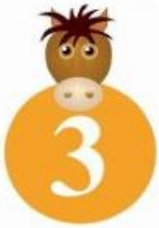

t__ree

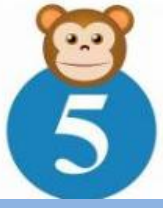

fi__e

Write the number names 1 to 10.

1	One		
2	Two		
3	Three		
4	Four		
5	Five		
6	Six		
7	Seven		
8	Eight		
9	Nine		
10	Ten		

Write the number names 11 to 20.

11	Eleven		
12	Twelve		
13	Thirteen		
14	Fourteen		
15	Fifteen		
16	Sixteen		
17	Seventeen		
18	Eighteen		
19	Nineteen		
20	Twenty		

Fill in the missing letters.

1- O N E

2- T _ _

3- T_ _ _E

4- F_ _R

5- _ _ _E

6- _ _ _

7- S_ _ _N

8- E_ _ _T

9- N_ _ _

10- _ _ _

11- E_ _ _ _N

12- TW_ _ _ _

13- T_ _ _TEEN

14- FOUR_ _ _ _

15- FIF_ _ _ _

16- SIX_ _ _ _

17- SE_ _ _ _ _EN

18- _ _ _ _ _EEN

19- _ _ _ _TEEN

20- TW_ _ _ _