पुणा International School

Shree Swaminarayan Gurukul, Zundal

SUB: MATHS

Write each missing number.

1		3		5			8
9		11		13			16
17		19		21			24
25		27		29			32
33		35		37			40
41		43		45			48
			49	50			

PUNA

पुणा International School

Shree Swaminarayan Gurukul, Zundal

SUB: MATHS

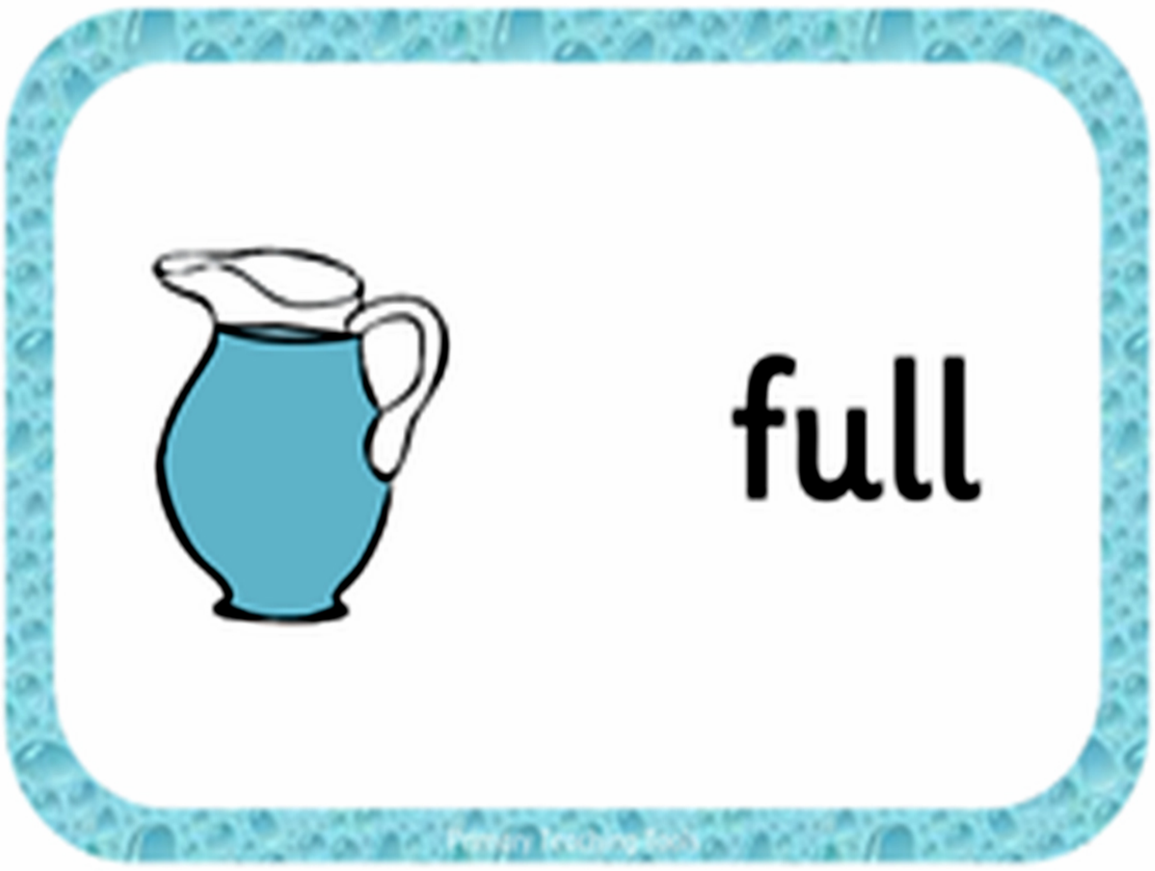

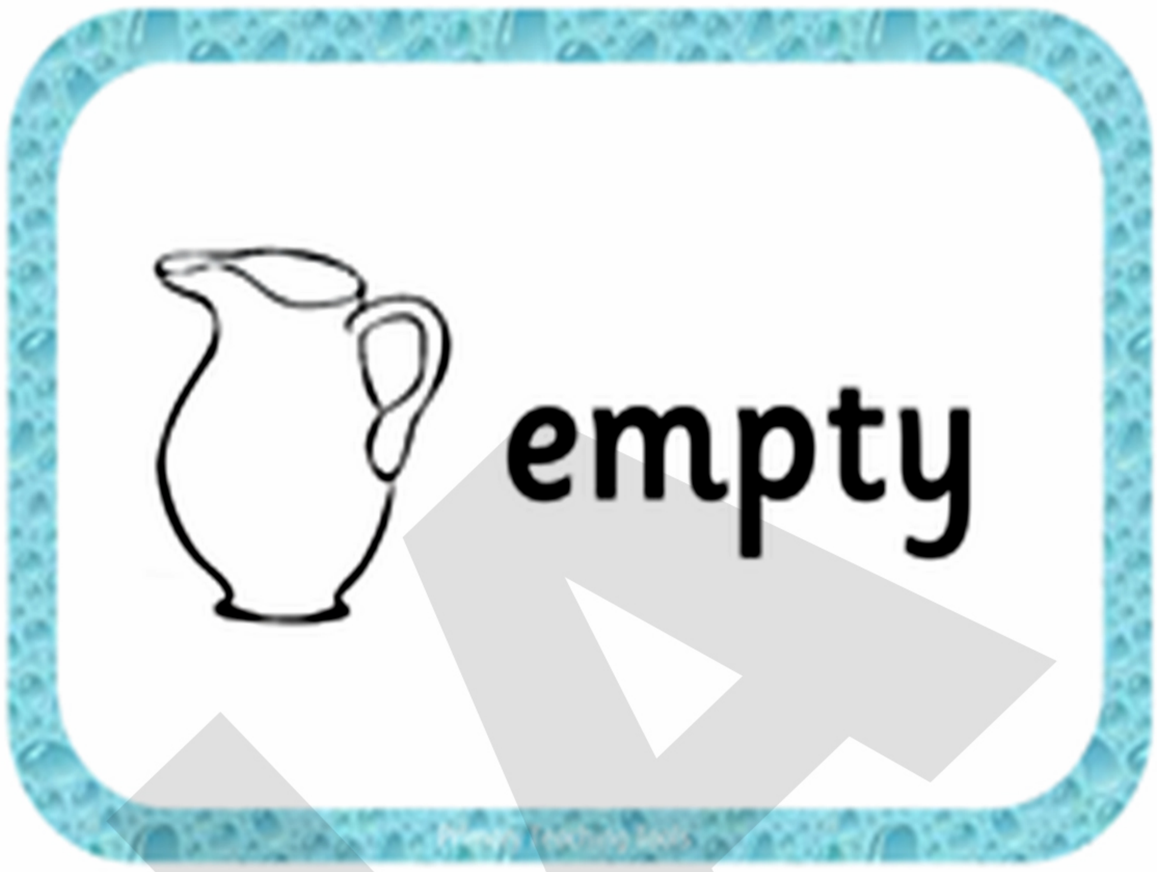

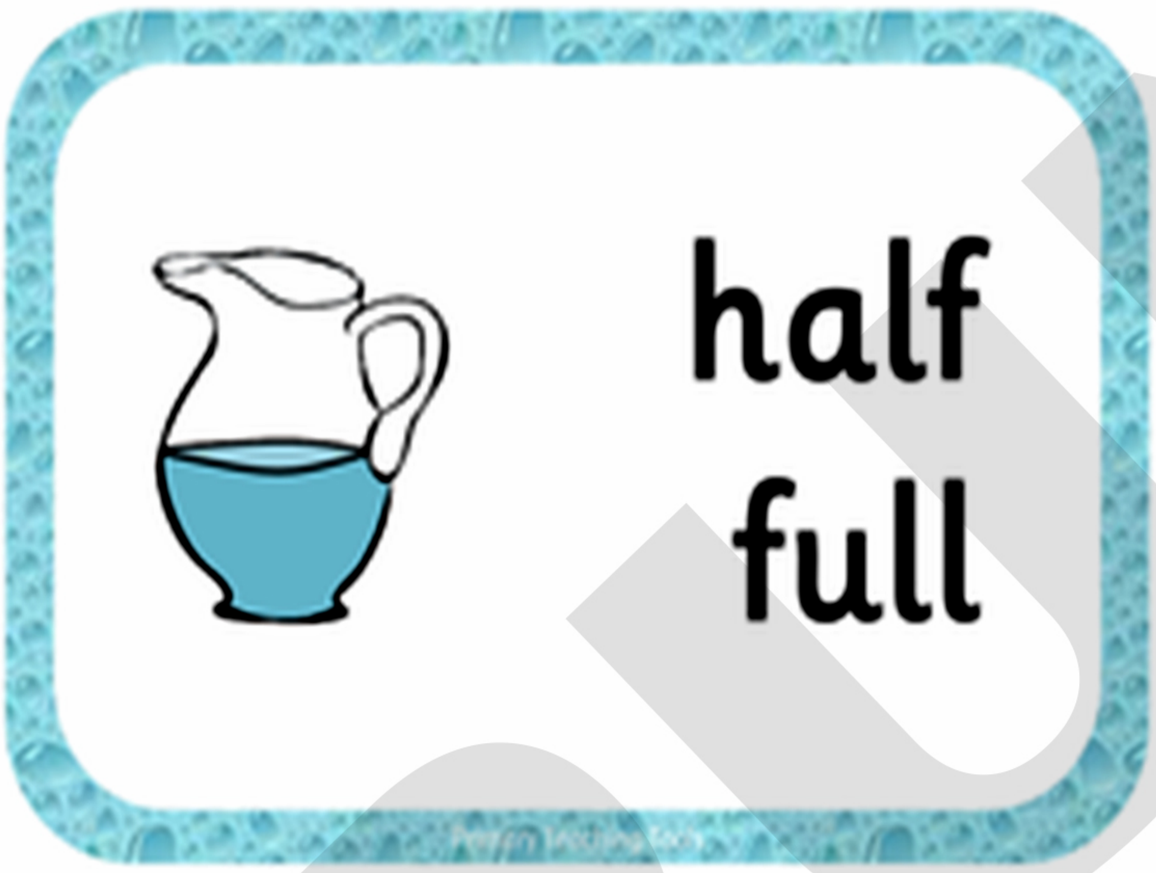

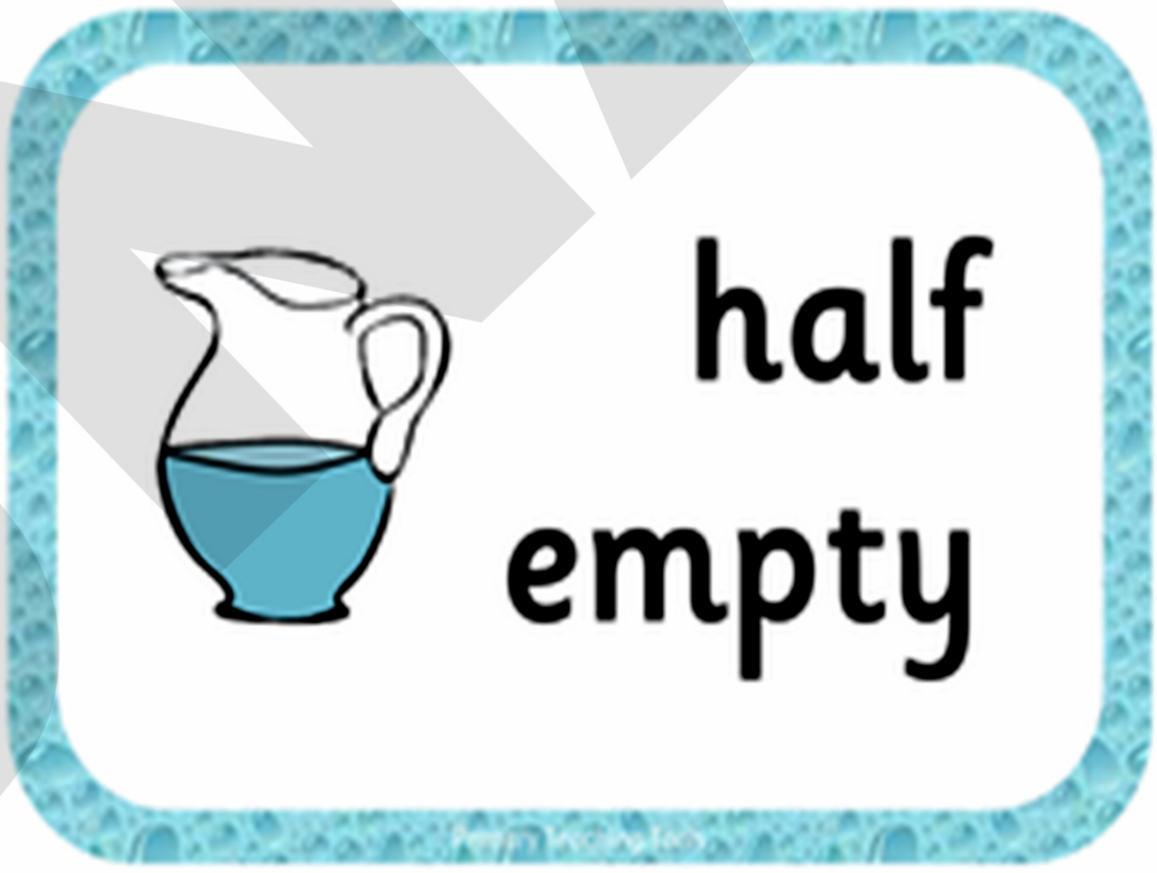

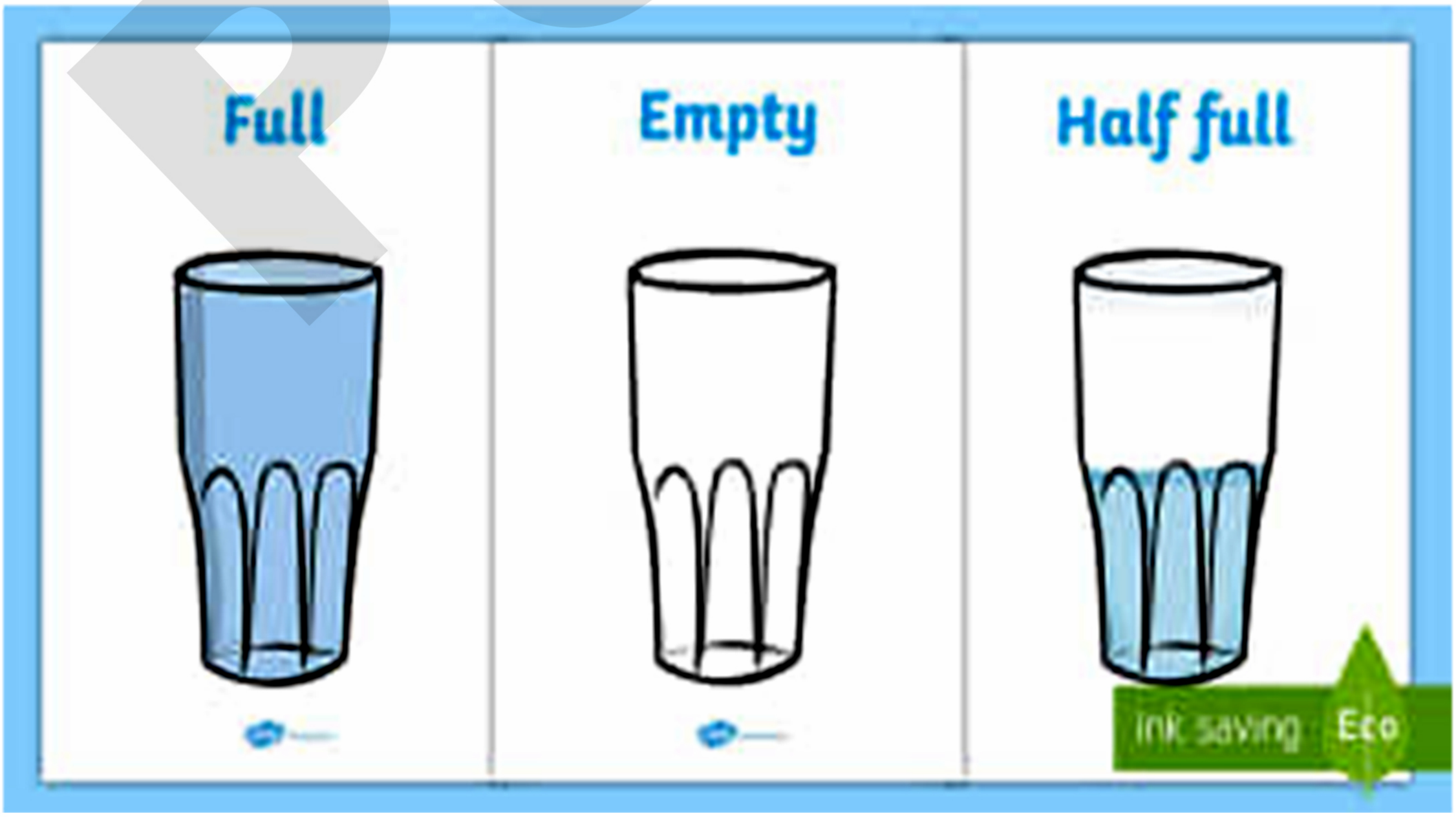

PUNA

પુષ્ના International School

Shree Swaminarayan Gurukul, Zundal

SUB: MATHS

Name:

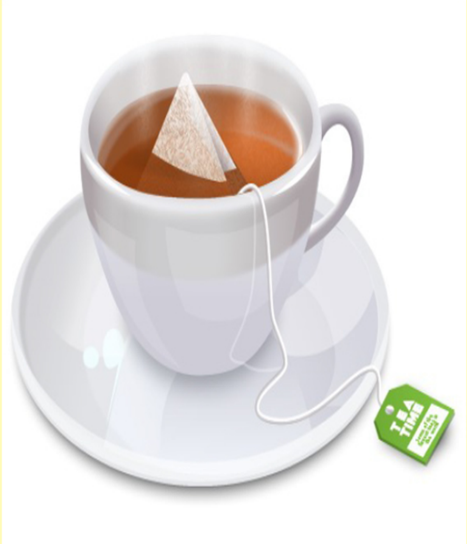

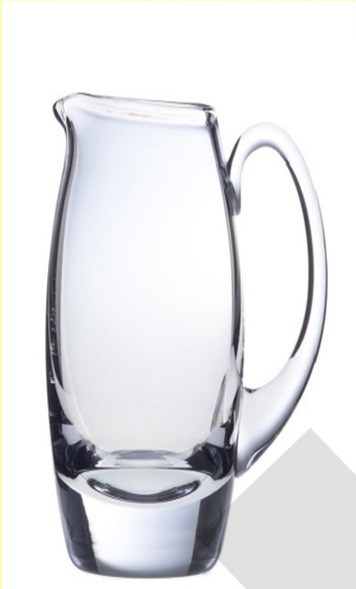

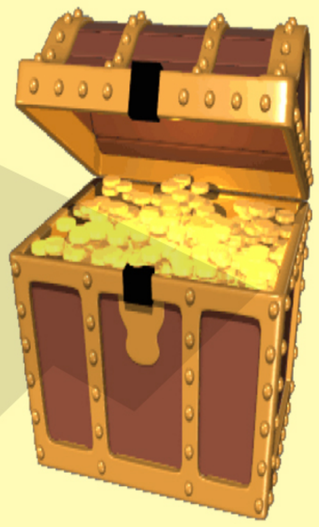

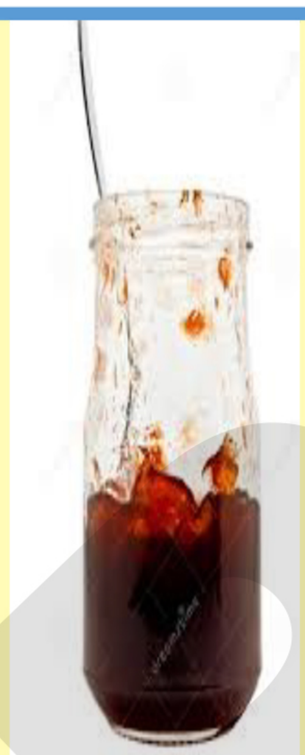

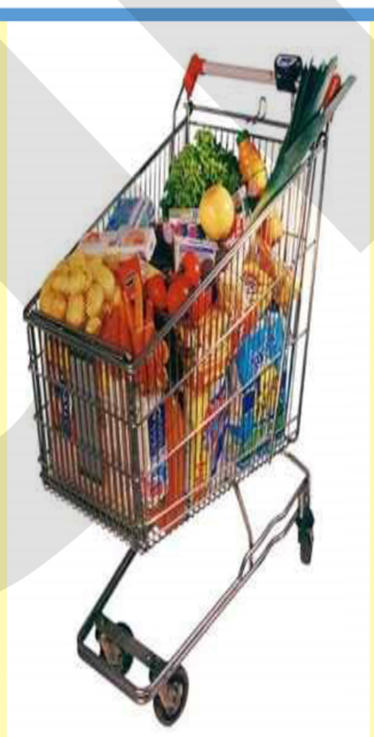

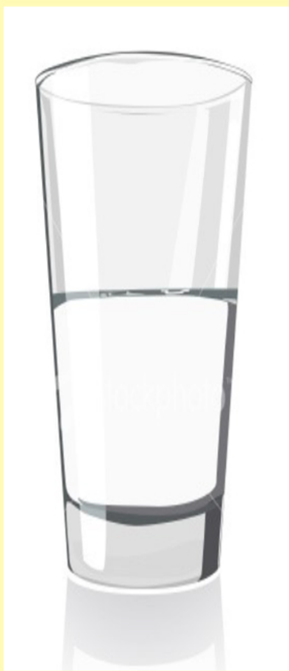

Cut and stick the right answer under the pictures.

✂ half full

half full

full

full

full

empty

पुणा International School

Shree Swaminarayan Gurukul, Zundal

SUB: MATHS

Name:

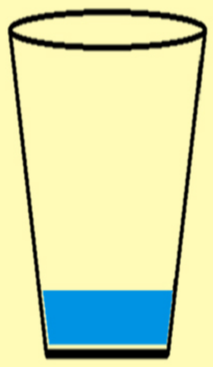

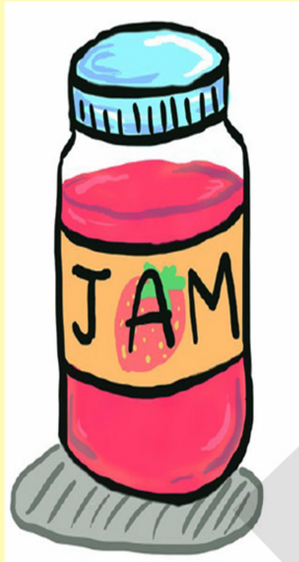

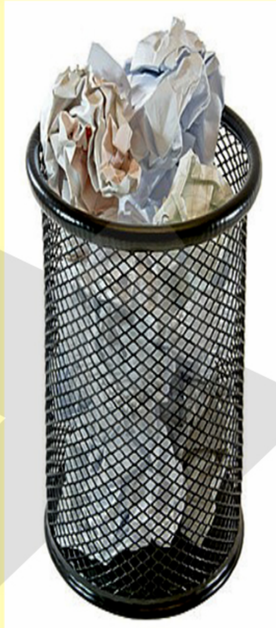

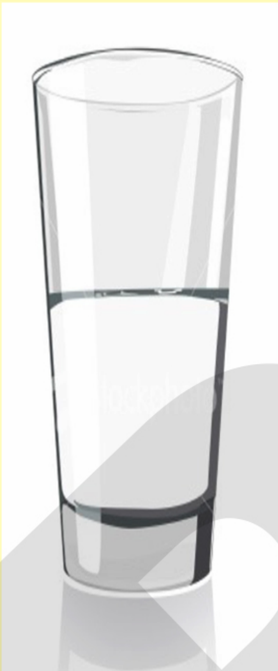

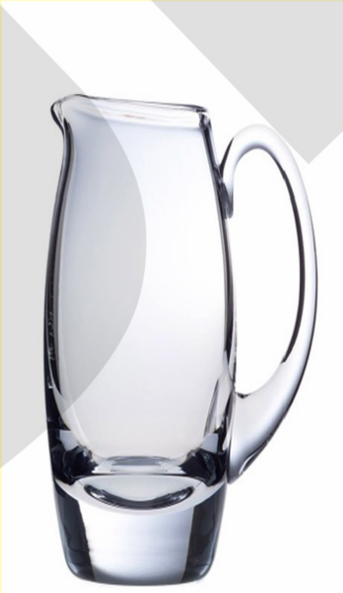

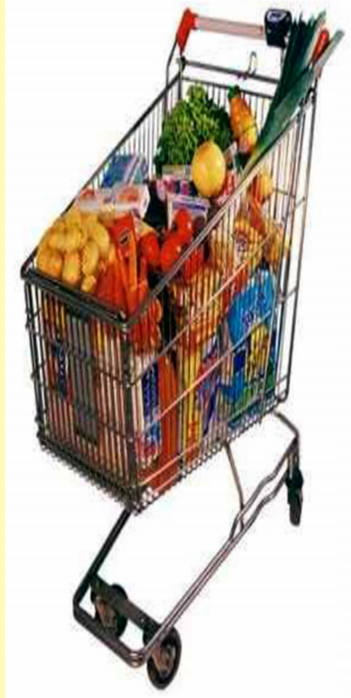

Cut and stick the right answer under the pictures.

half full | half full | full | full

nearly full | full | empty | nearly empty