पुना International School
Shree Swaminarayan Gurukul, Zundal

Name:	**Worksheet**	
Class : Jr.KG	**Time:**	**Subject : Maths**

1.Write numbers from 1 to 30

1	11	21

PUNA

2.

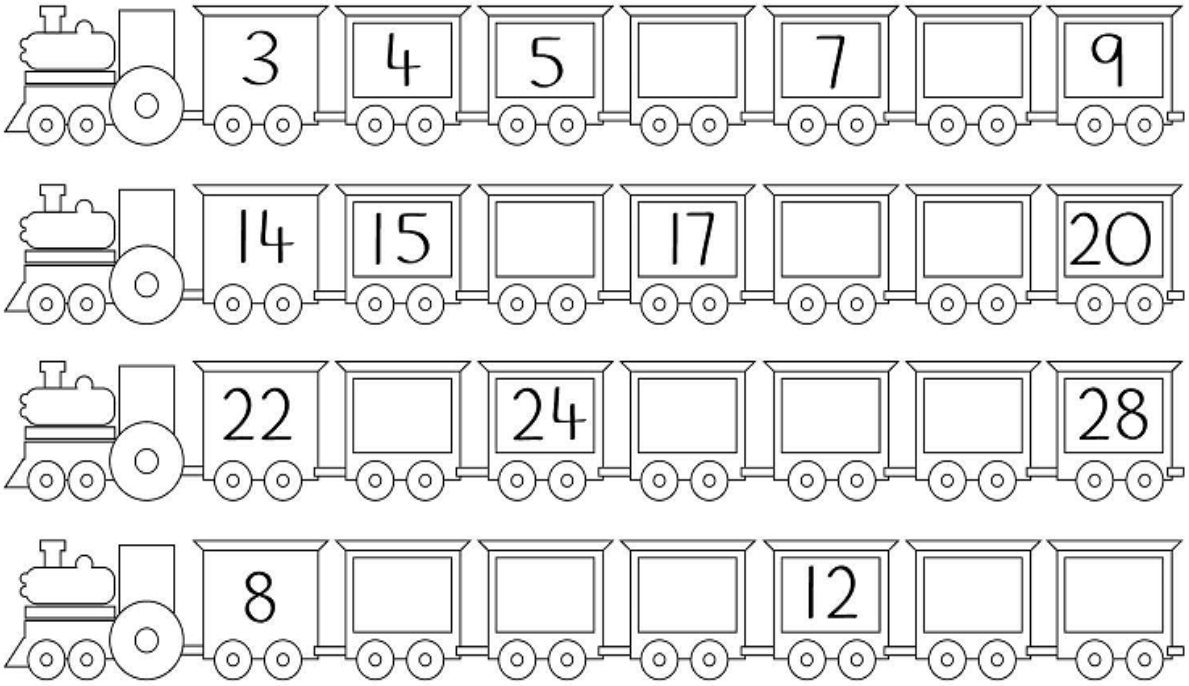

Write the missing number

3. Write the number names

1	
4	
6	
7	
8	
9	
10	
2	

4.

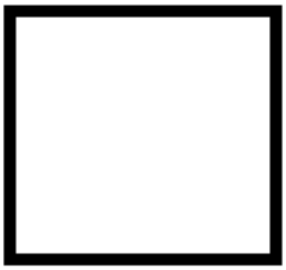

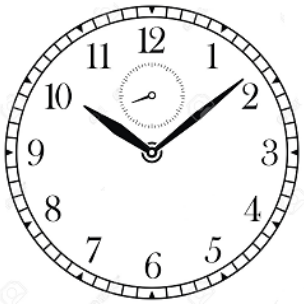

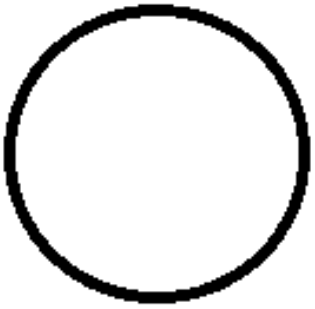

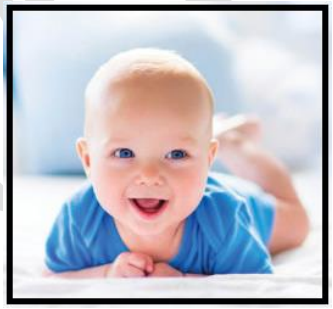

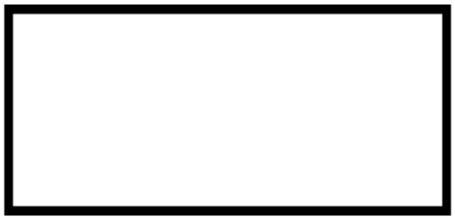

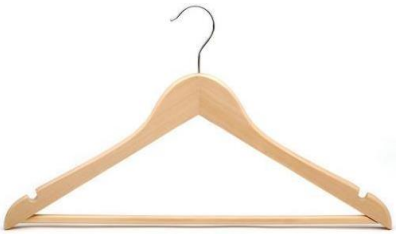

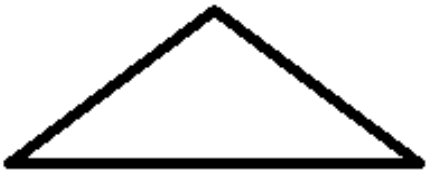

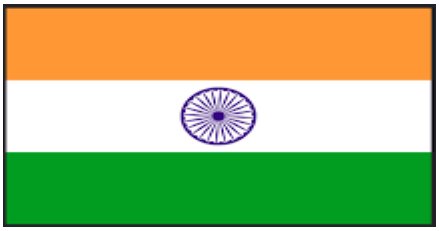

Match the Shapes

PUNA

5.

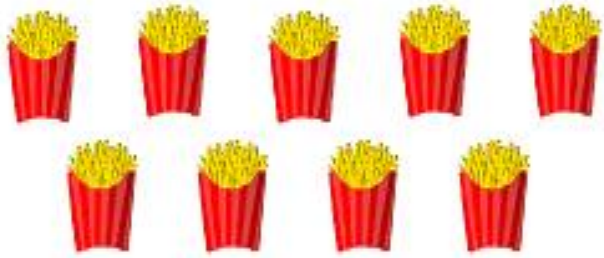

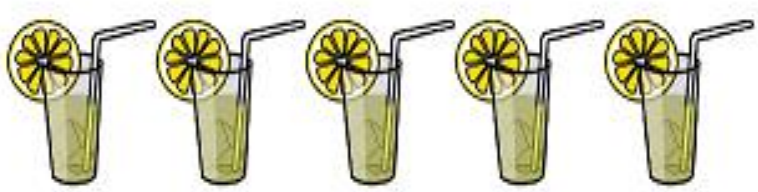

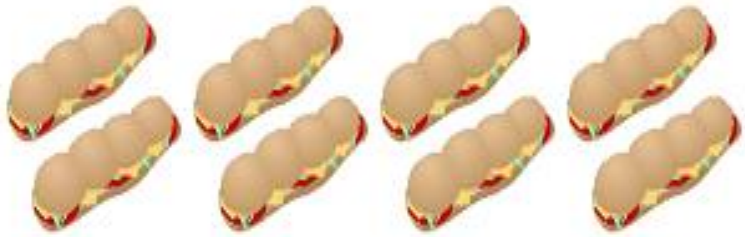

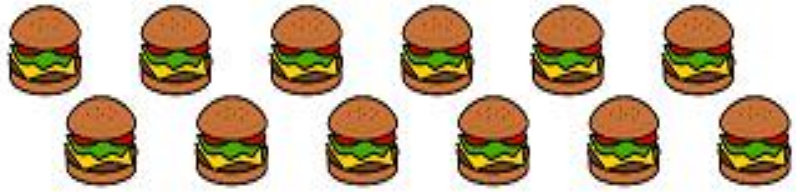

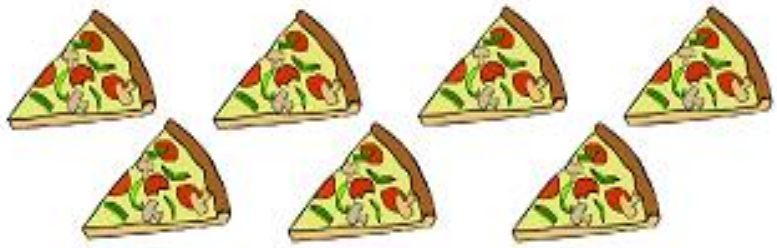

Count the items and write in the box:

6.Circle the incorrect number in the sequence (1-10)

2	3	8	4	5
5	6	7	9	8
1	2	3	4	6
4	8	5	6	7
6	7	10	8	9

7.

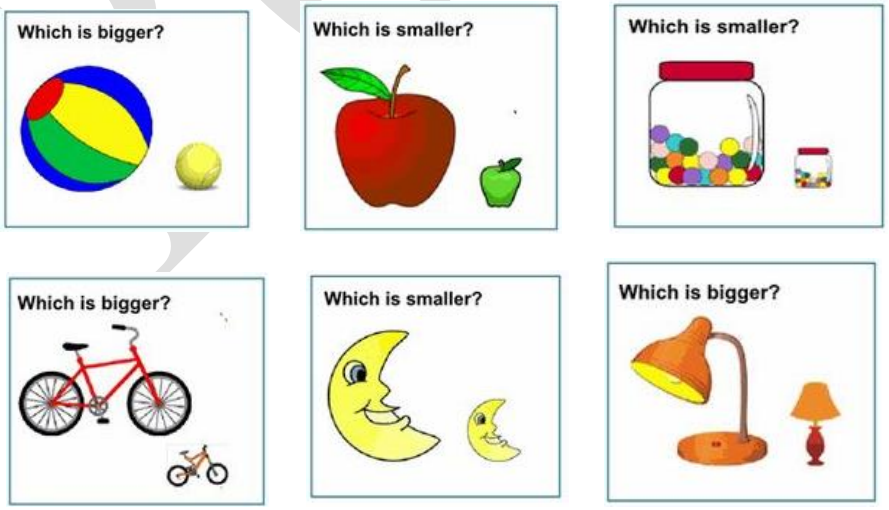

Look at the pictures in the boxes. Answer the questions by circling the correct picture.