पुणा International School
Shree Swaminarayan Gurukul, Zundal

PERIODIC ASSESSMENT – 3 2020 -21	
Name	Subject : Math
Class : Jr.KG	Marks: 25

Q . 1 Write numbers 1 to 40. **(10 marks)**

1	11	21	31

Q. 2 Write the before and after numbers. (5 marks)

	27	
	30	
	33	
	36	
	39	

Q. 3

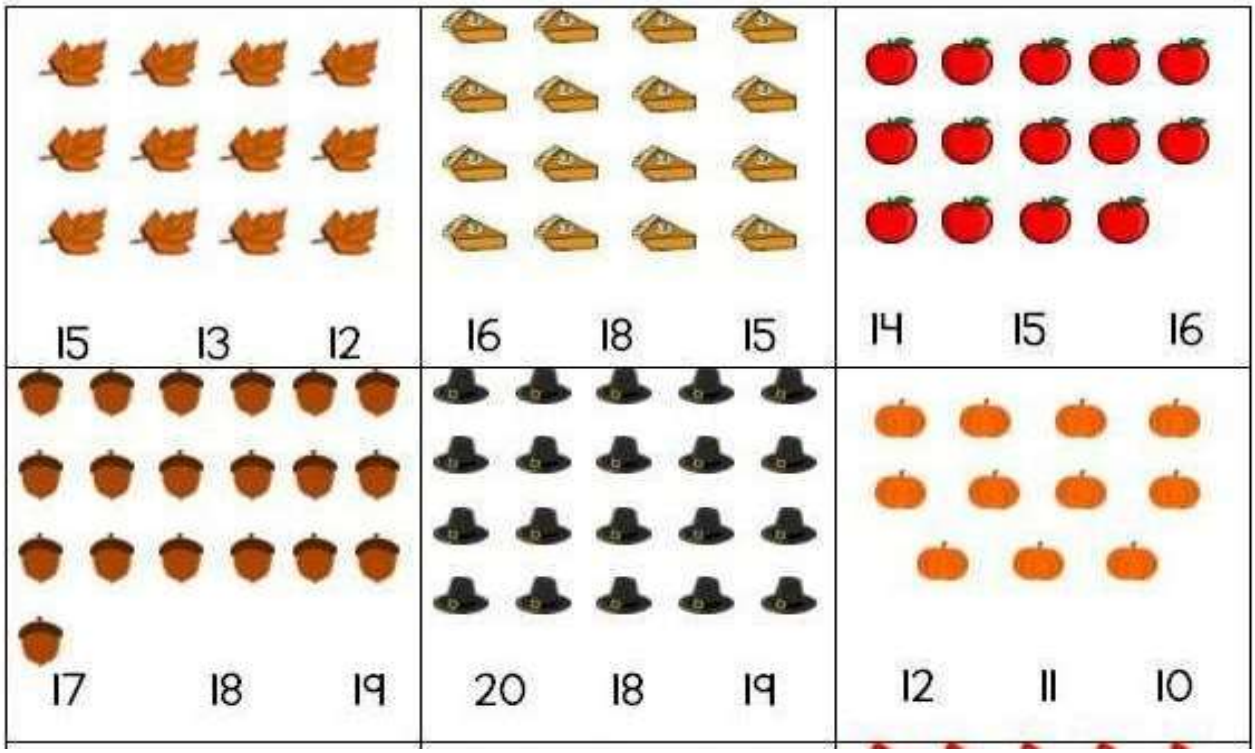

Count the objects in each box and circle the correct number. (5 marks)

Q. 4

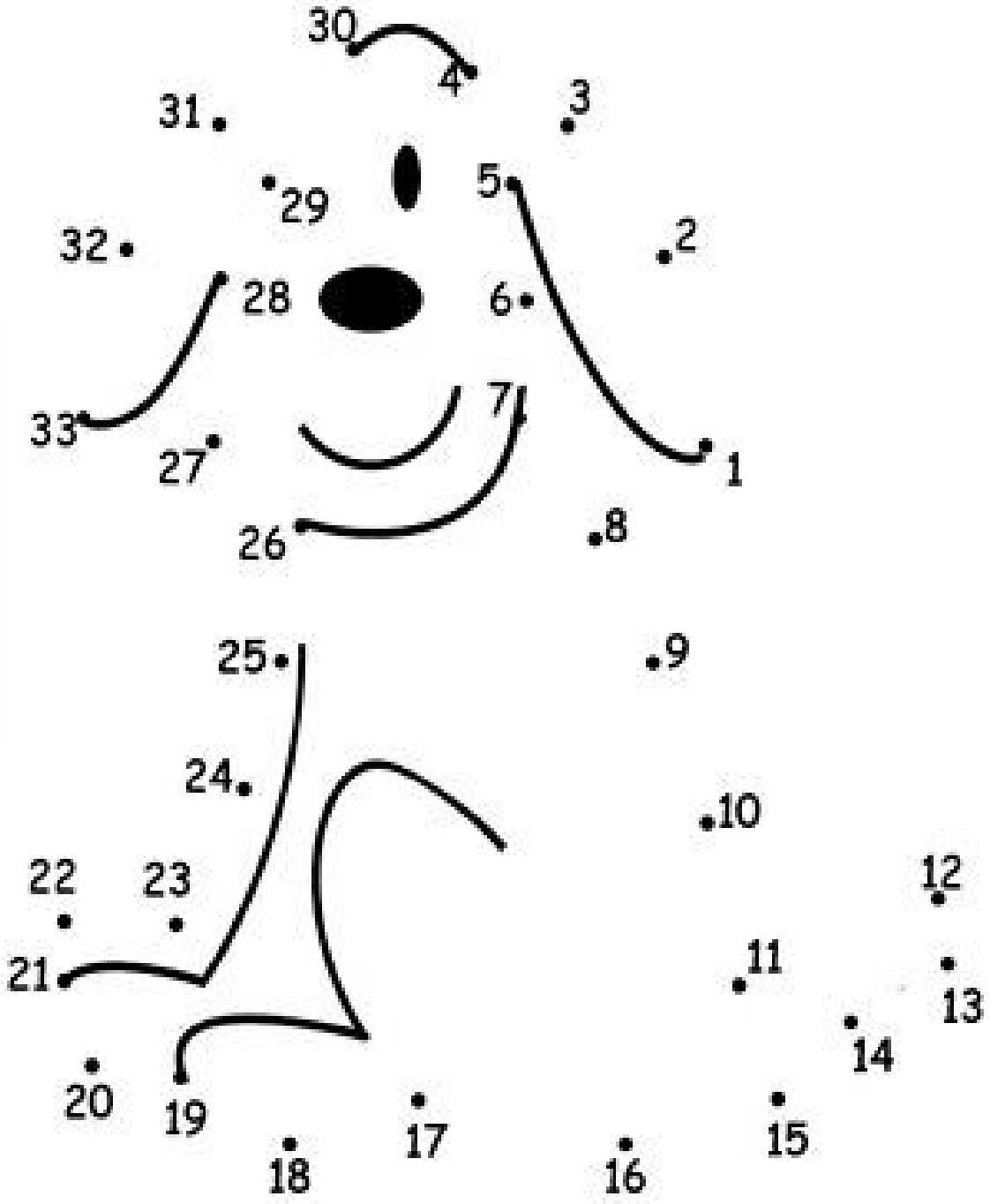

Join the dots and colour the picture. **(5 marks)**