पुणा International School
Shree Swaminarayan Gurukul, Zundal

| SUMMATIVE ASSIGNMENT -1 2023-24 | |
|---|---|
| Grade – Jr.KG | Subject- MATH |
| Syllabus - FROM TEXTBOOK | |

1. **Write number counting 1 -30**

| | | |
|---|---|---|
| 1 | 11 | 21 |
| 2 | 12 | 22 |
| 3 | 13 | 23 |
| 4 | 14 | 24 |
| 5 | 15 | 25 |
| 6 | 16 | 26 |
| 7 | 17 | 27 |
| 8 | 18 | 28 |
| 9 | 19 | 29 |
| 10 | 20 | 30 |

2. **Write after numbers.**

| | | | |
|---|---|---|---|
| 2 | 3 | 6 | 7 |
| 9 | 10 | 4 | 5 |
| 1 | 2 | 8 | 9 |
| 5 | 6 | 3 | 4 |

3. **Write before and after numbers.**

| | | |
|---|---|---|
| 21 | 22 | 23 |
| 14 | 15 | 16 |
| 19 | 20 | 21 |
| 16 | 17 | 18 |
| 22 | 23 | 24 |
| 17 | 18 | 19 |
| 11 | 12 | 13 |

| | | |
|---|---|---|
| 10 | 11 | 12 |
| 18 | 19 | 20 |
| 26 | 27 | 28 |
| 20 | 21 | 22 |
| 15 | 16 | 17 |
| 24 | 25 | 26 |
| 28 | 29 | 30 |

**4. Write the number names.**

| | | | |
|---|---|---|---|
| 1 | One | | |
| 2 | Two | | |
| 3 | Three | | |
| 4 | Four | | |
| 5 | Five | | |
| 6 | Six | | |
| 7 | Seven | | |
| 8 | Eight | | |
| 9 | Nine | | |
| 10 | Ten | | |

**5. Count and circle the correct number**

6. **Circle the objects as per the given number**

| circle 5 calculators | circle 9 sharpeners |
|---|---|
| | |
| circle 8 pencils | circle 7 erasers |
| | |
| circle 6 rulers | circle 10 books |
| | |

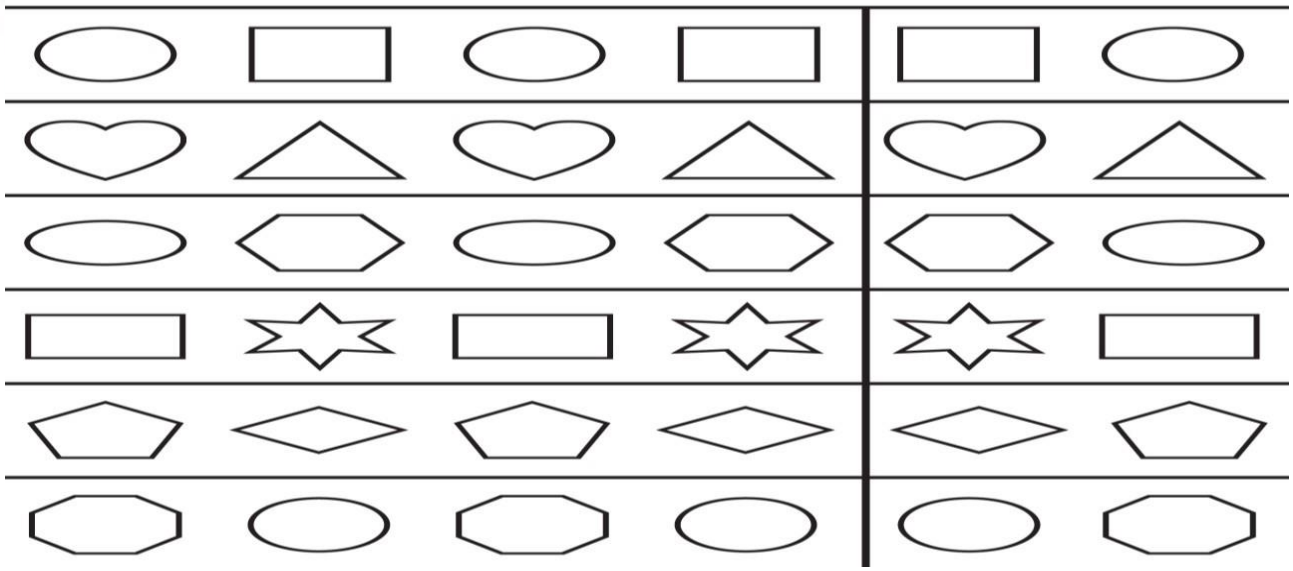

Q-7 **Continue the pattern.**

8. **Write the missing numbers.**

| | | |
|---|---|---|
| **1** | **11** | **21** |
| | | **22** |
| **3** | | |
| | | |
| | **15** | |
| | | **26** |
| | | |
| **8** | | |
| | | **29** |
| **10** | | |

9. **Write between numbers.**

| | | | | | |
|---|---|---|---|---|---|
| 5 | 6 | 7 | 9 | 10 | 11 |
| 12 | 13 | 14 | 13 | 14 | 15 |
| 8 | 9 | 10 | 2 | 3 | 4 |
| 1 | 2 | 3 | 18 | 19 | 20 |
| 15 | 16 | 17 | 5 | 6 | 7 |
| 3 | 4 | 5 | 0 | 1 | 2 |

**10.**

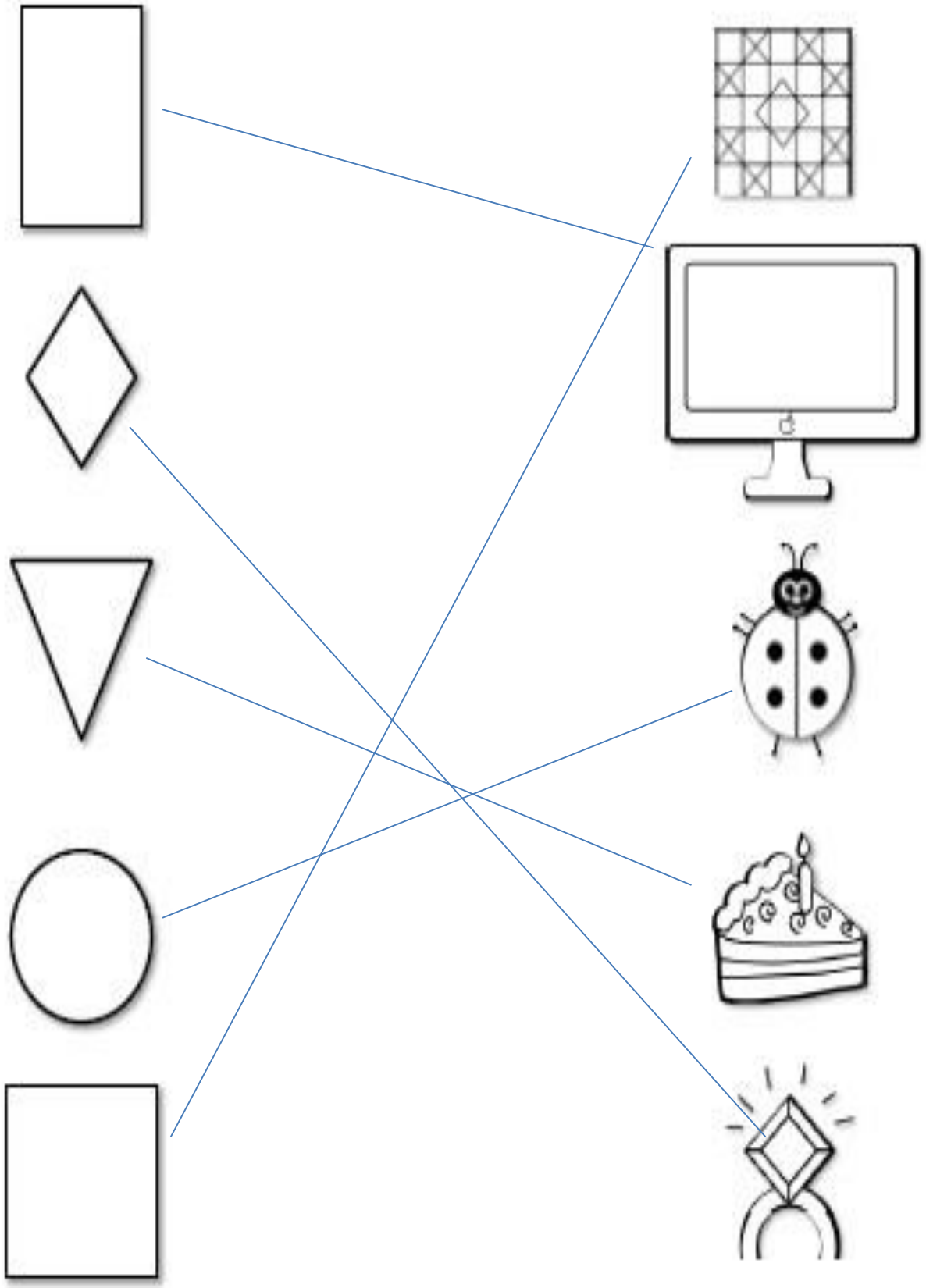

**Match the shapes with the given object.**

**11.**

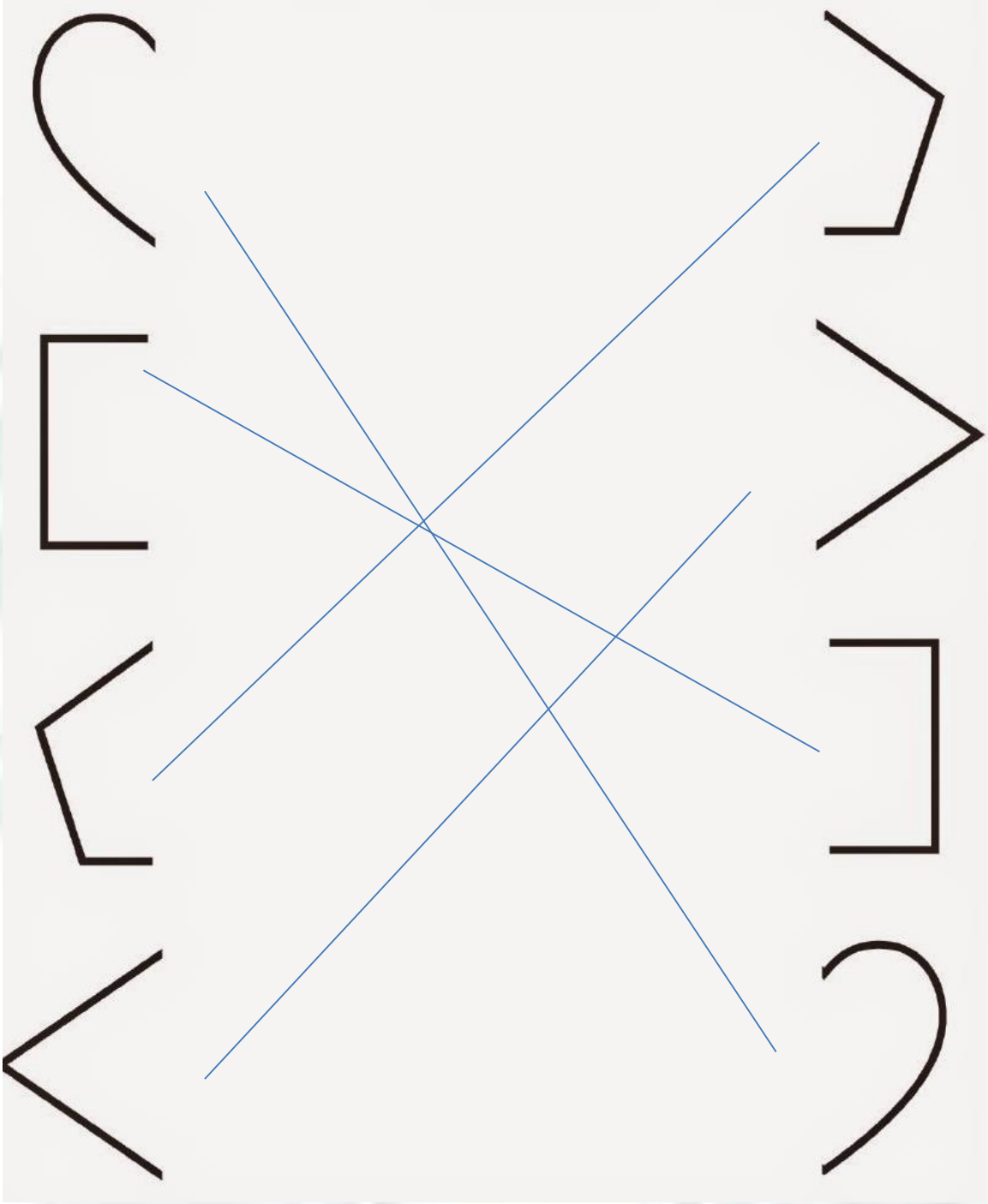

**Draw a line to connect each shape with its other half.**

**12.**

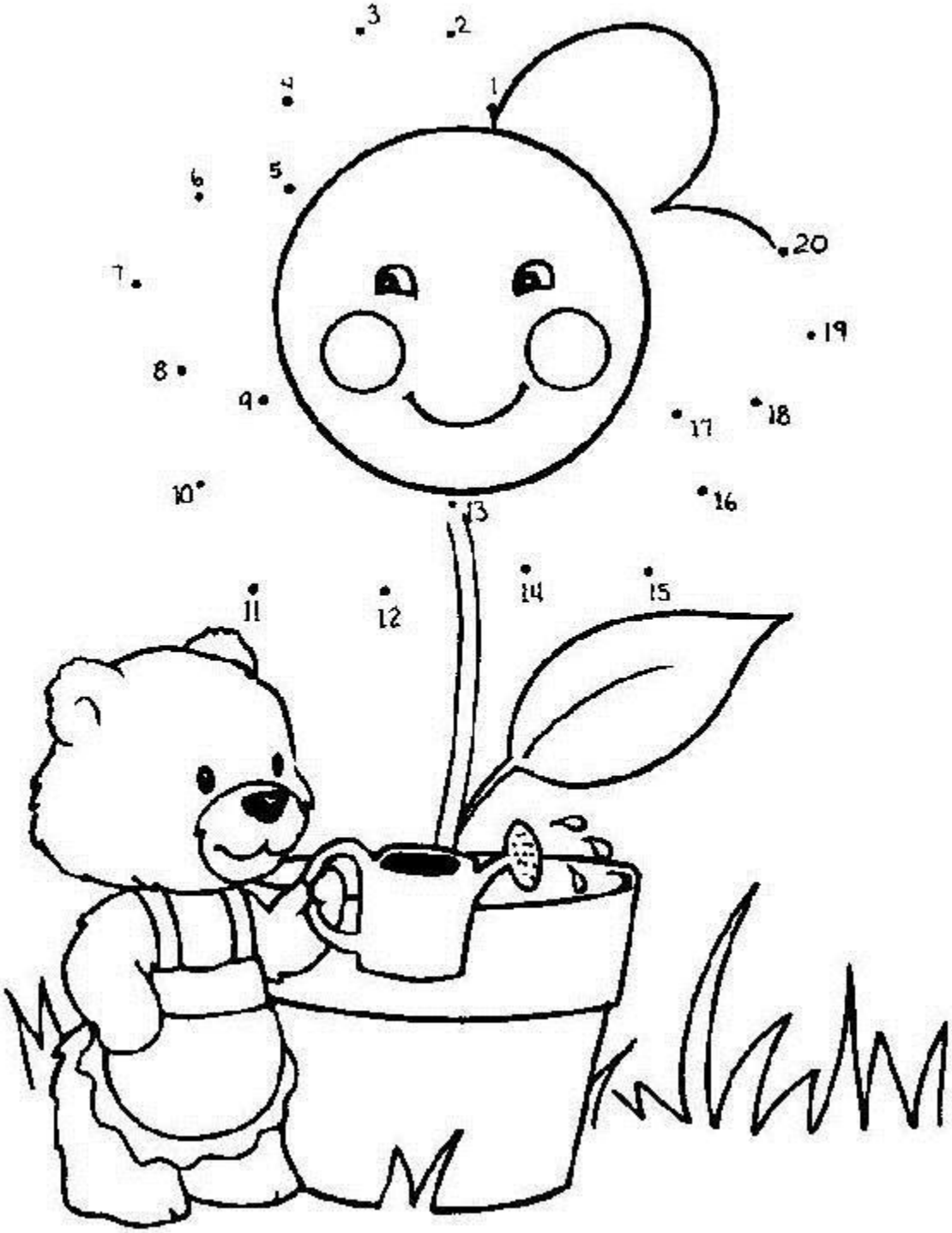

**Join the dots and colour the picture.**