पुणना International School
Shree Swaminarayan Gurukul, Zundal

Grade – Sr.KG

Math

Specimen copy

Year 22-23

INDEX

Sr. No.	Month	Topic	Sign
1	April - May	Pre Math Concept	
2		Number count (1 -50)	
3		Missing numbers (1 – 50)	
4		Before Numbers	
5		After Numbers	
6		Between numbers	
7		Number names (1 -10)	
8	June	Number count (51 -100)	
9		Missing numbers	
10		Number names (11 – 20)	
11		Before Numbers	
12	July	After numbers	
13		Between numbers	
14		Table of 2	

15		Number name 1 -20	
16		Number name 21 -40	
17	August	Number name 41 -60	
18		Ordinal numbers	
19		Number count 1 – 100	
20		Addition	
21		Greater than Less than Equal to	
22	September	Missing numbers 1 - 100	
23		Ascending and Descending numbers	
24		Before numbers	
25		After numbers	
26		Between numbers	

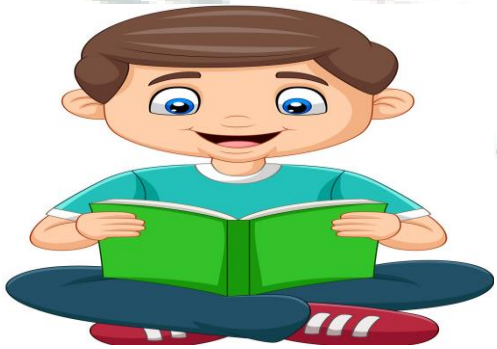

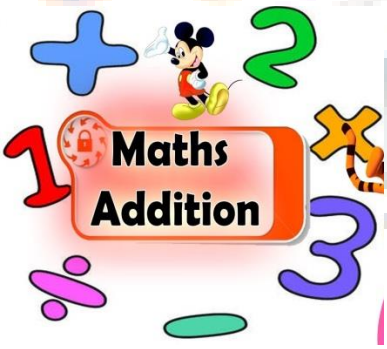

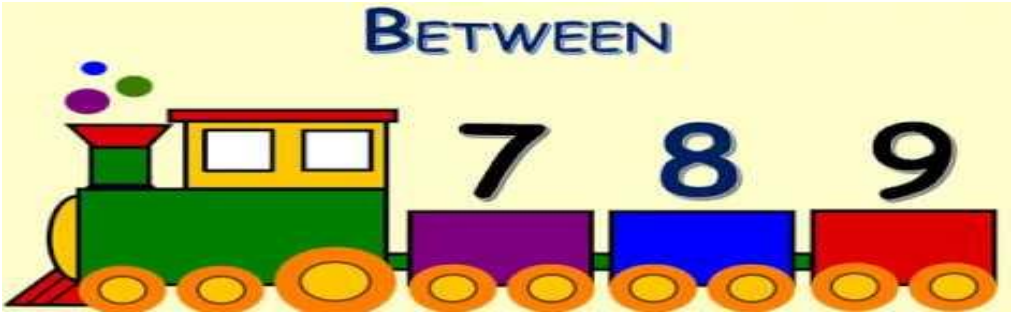

Match the big object with the small object.

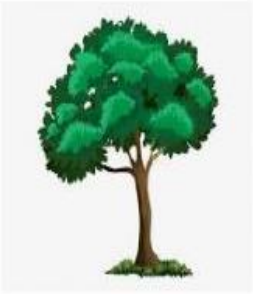	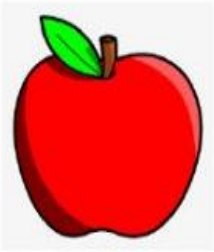
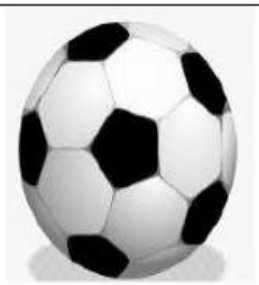	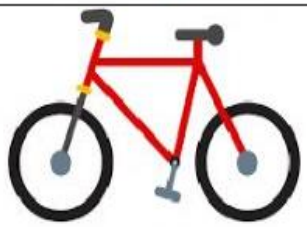
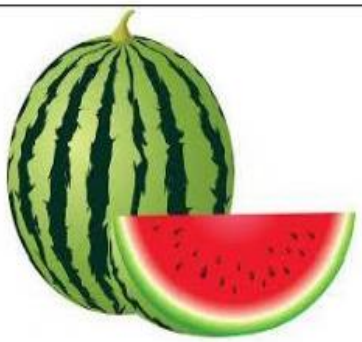	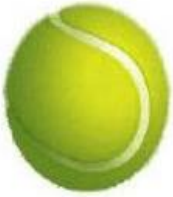
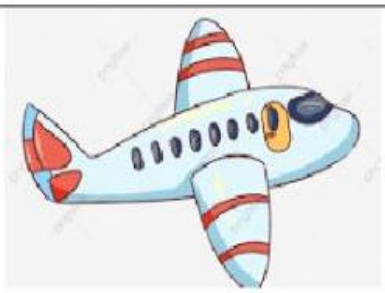	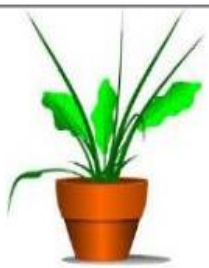

Circle the big object.

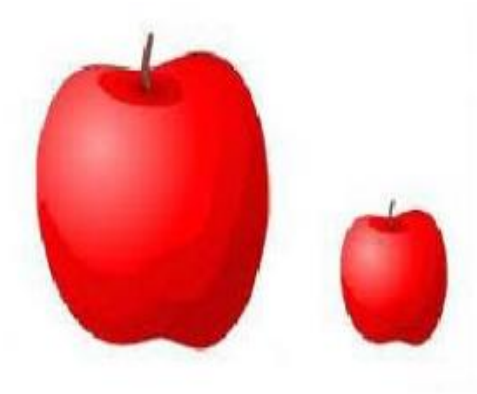

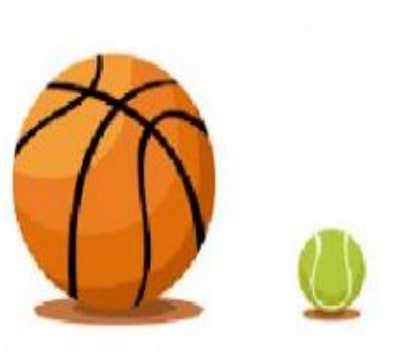

Circle the heavy object.

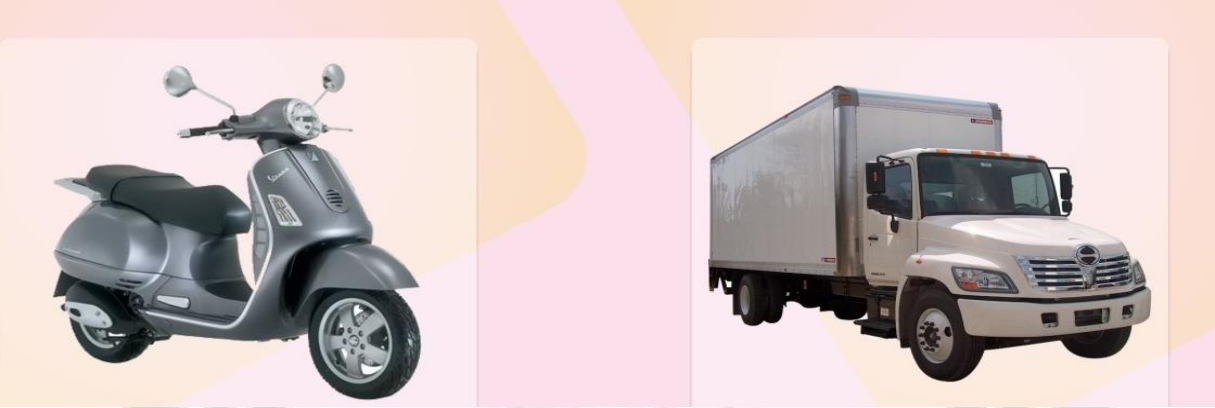

Circle the tall object.

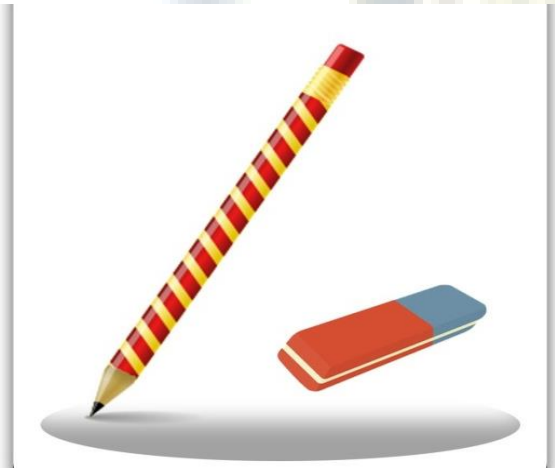

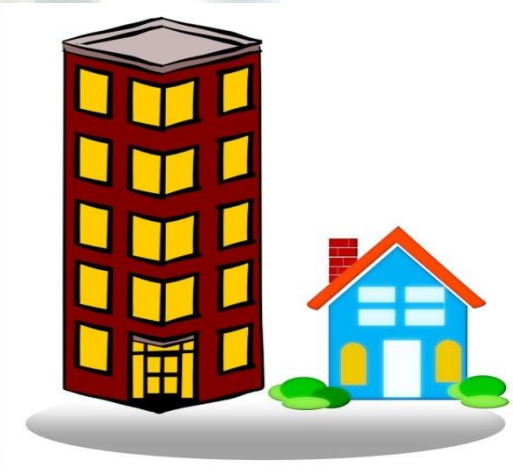

Count and write the correct number in the circle.

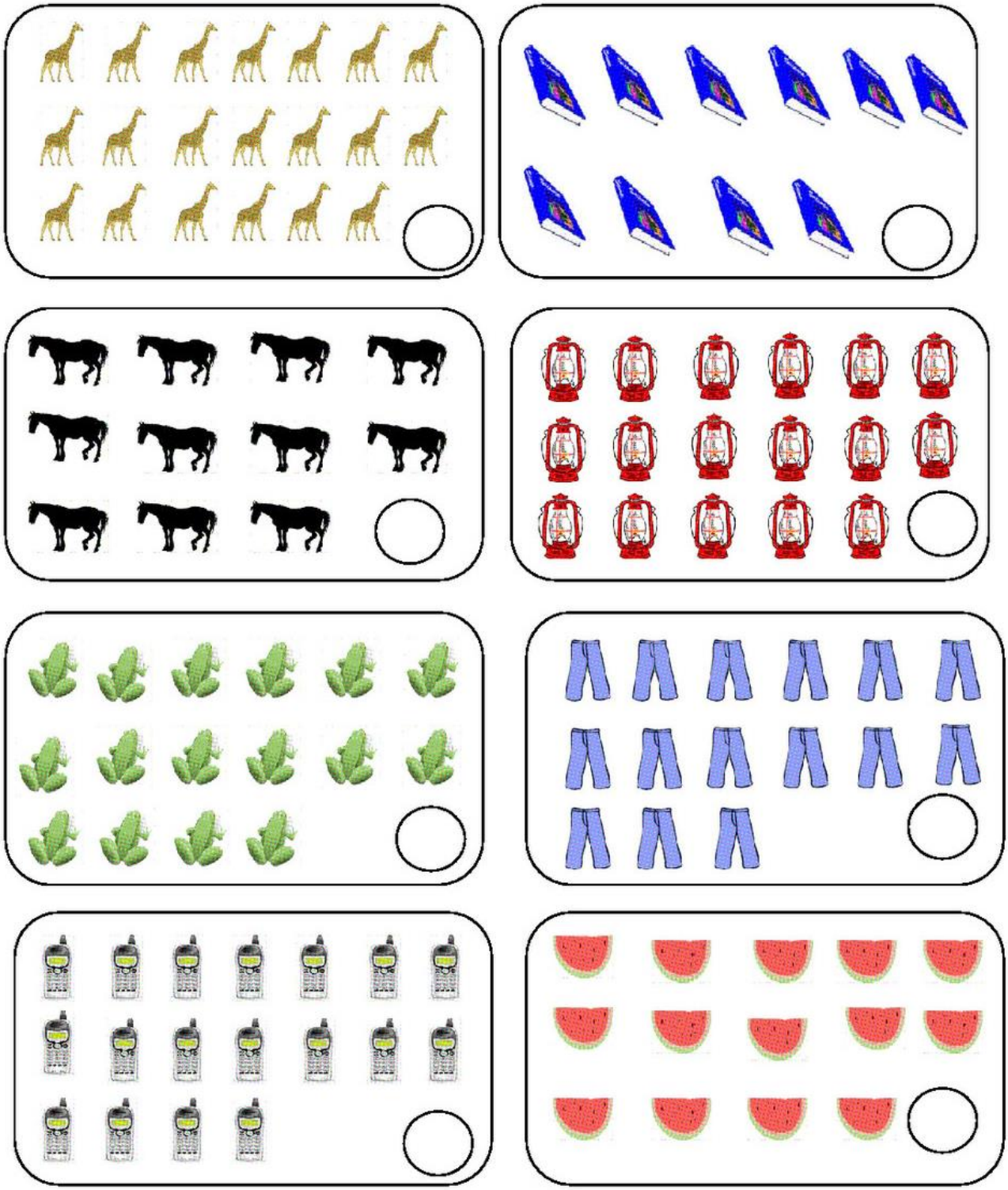

Activity :Colour the big elephant.

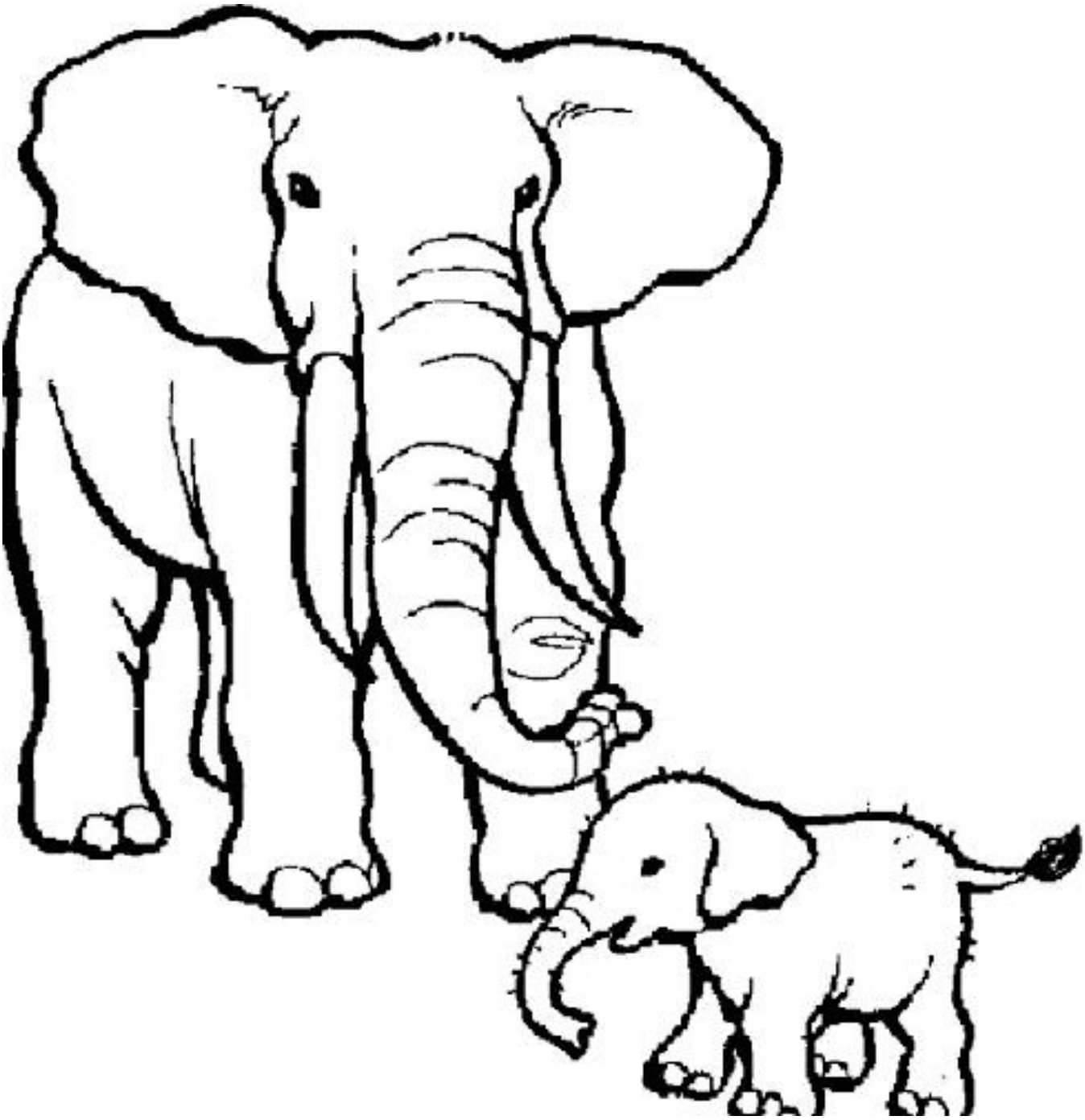

Write the number count 1 to 50.

1	11	21	31	41

Write the missing numbers 1 to 50.

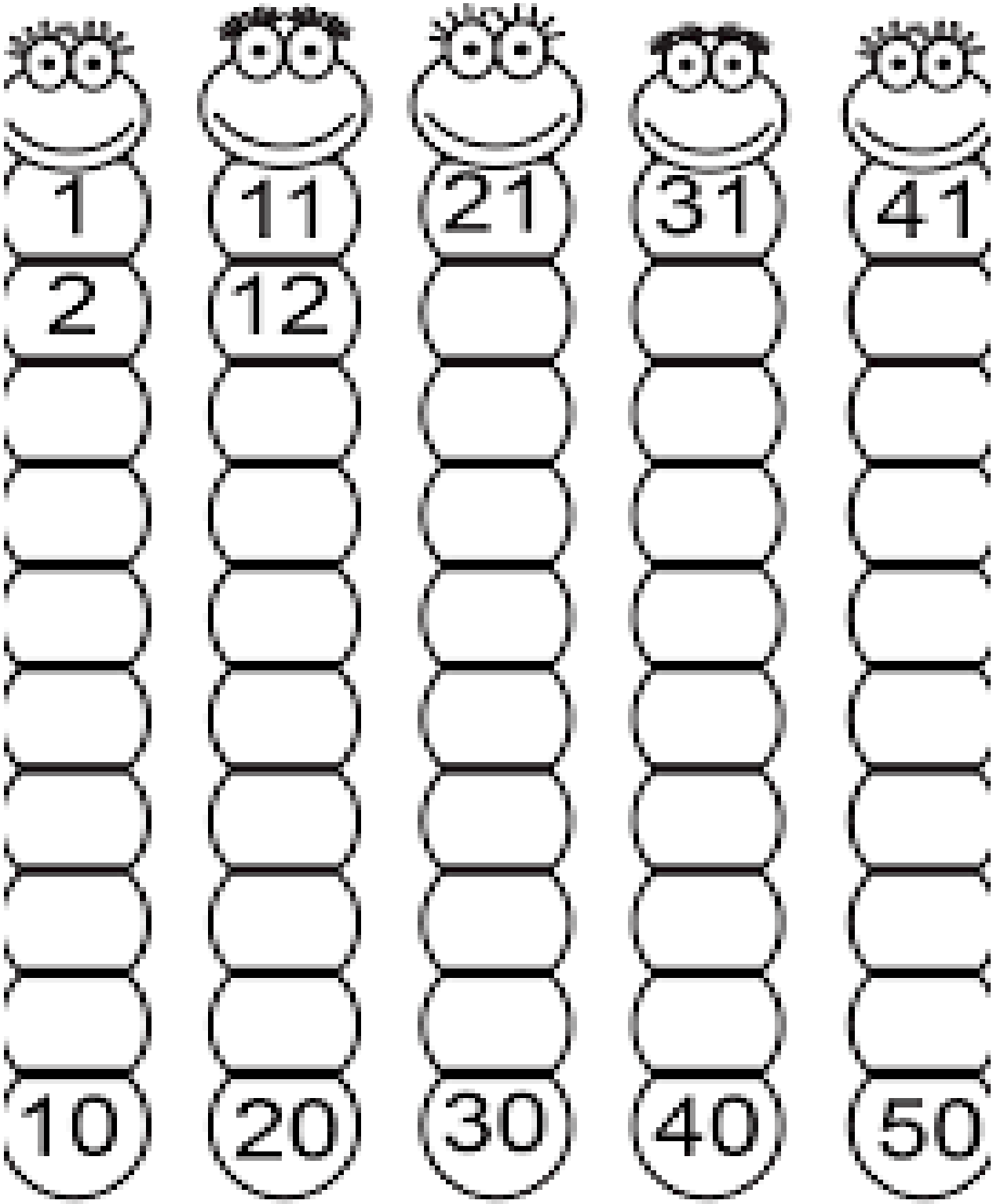

Activity : Join the dots and colour the picture.

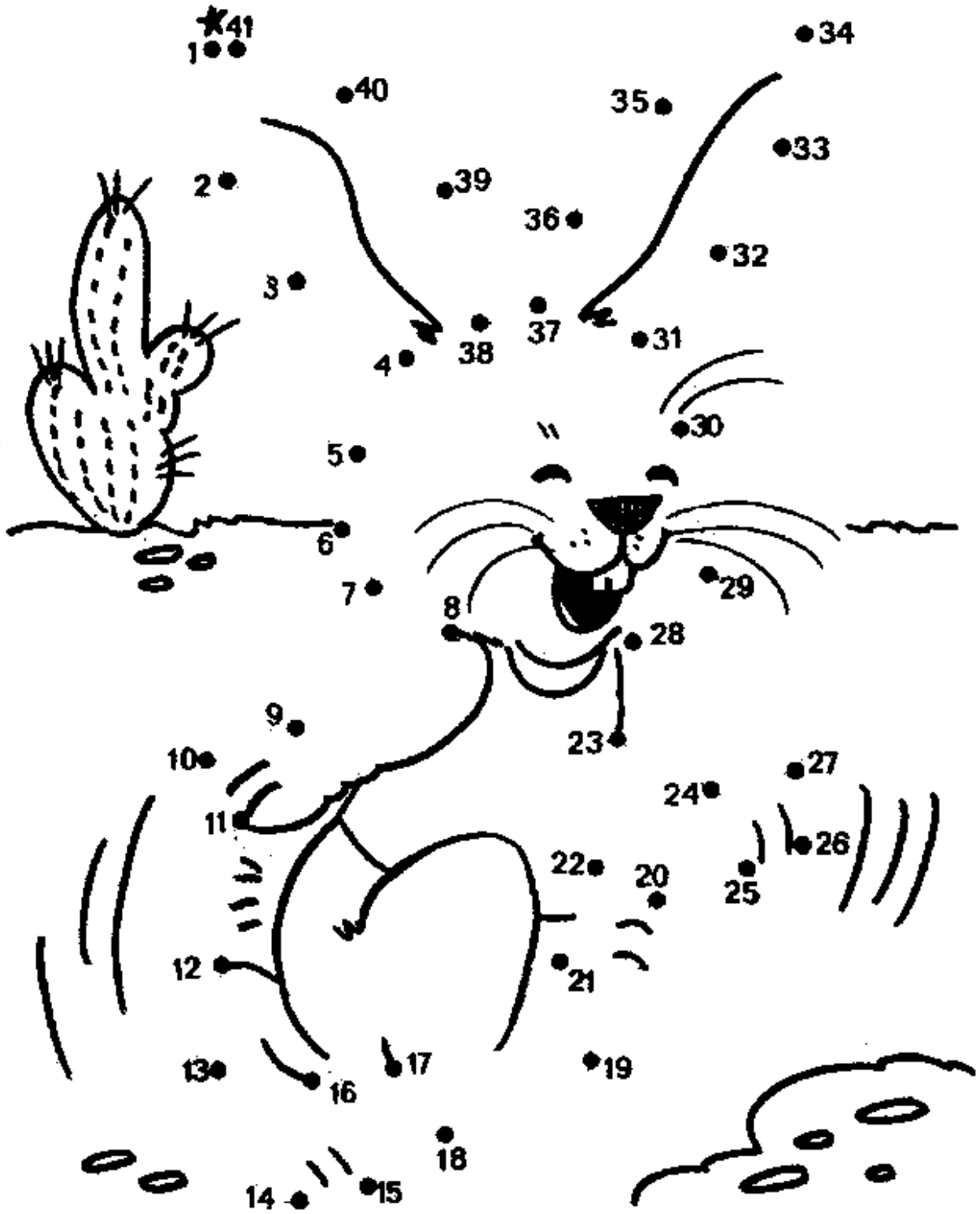

Write the before numbers.

___	12	___	22
___	34	___	45
___	19	___	38
___	27	___	15
___	8	___	24
___	36	___	47
___	42	___	39

https://worksheetswithfun.com

Write the after numbers.

12	___	22	___
34	___	45	___
19	___	38	___
27	___	15	___
8	___	24	___
36	___	47	___
42	___	39	___

https://worksheetswithfun.com

Write the between numbers.

11	___	13
33	___	35
18	___	20
26	___	28
7	___	9
35	___	37
41	___	43

21	___	23
43	___	45
37	___	39
14	___	16
23	___	25
46	___	48
38	___	40

https://worksheetswithfun.com

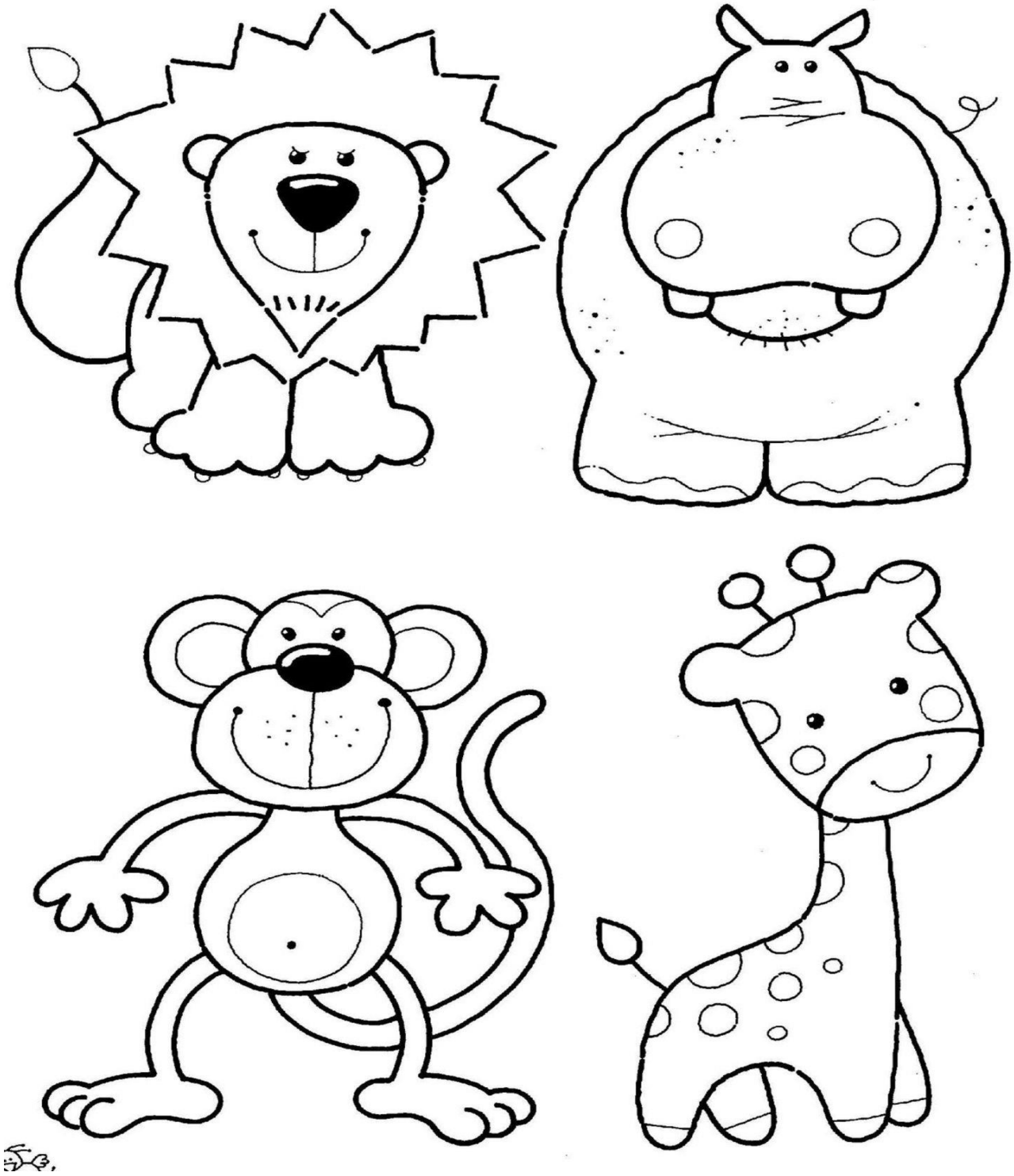

Activity: - Colour the animal which comes after lion and colour the animal which before giraffe.

Write the number names 1 to 10.

Number	Name		
1	One		
2	Two		
3	Three		
4	Four		
5	Five		
6	Six		
7	Seven		
8	Eight		
9	Nine		
10	Ten		

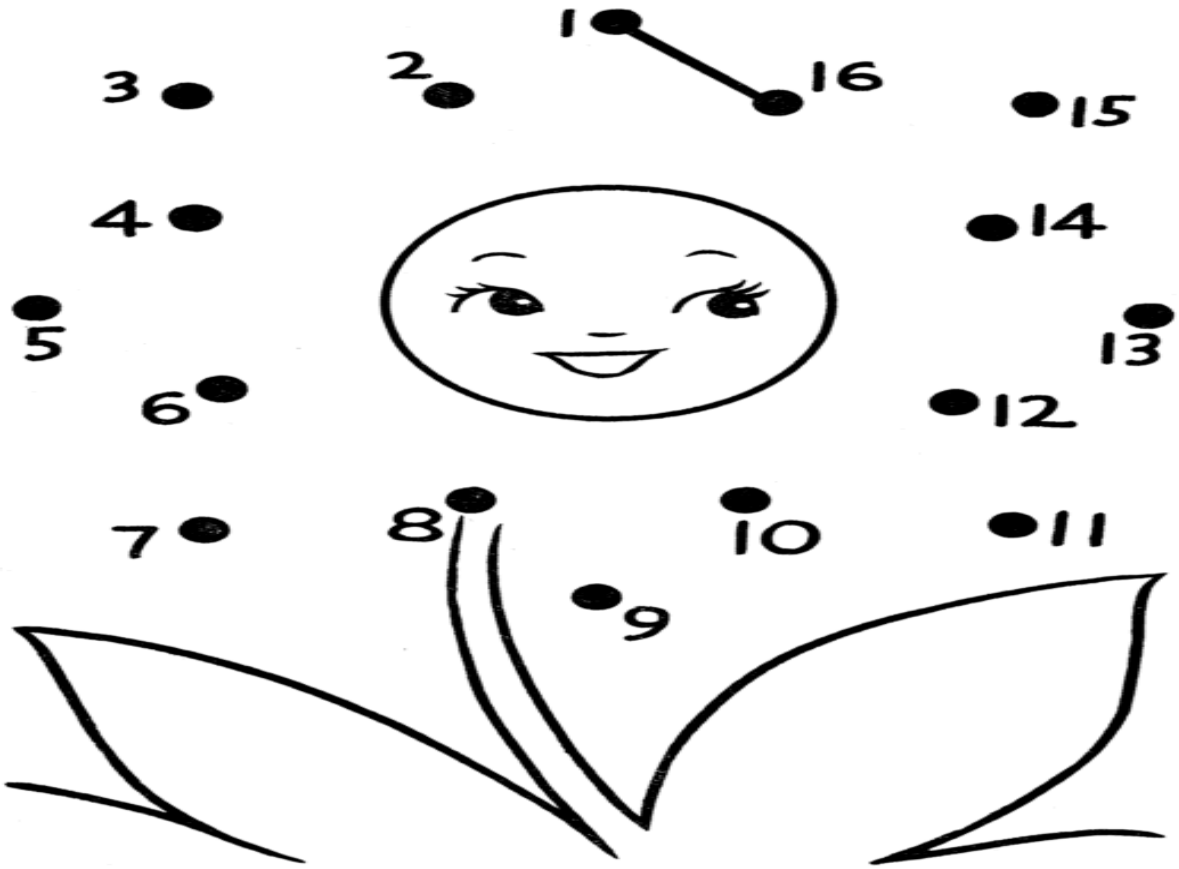

Activity : - Join the dots and colour the picture.

Video of number counting.

https://www.youtube.com/watch?v=s8r-9StIoq0

Number counting

Write the number 51 to 100.

51	61	71	81	91

Write the missing numbers 51 to 100.

51	61	71	81	91
	63			
		74		
55			85	
	66			
				97
58				
60				100

Video Link

https://www.youtube.com/watch?v=_OYn3bokZok

Write the missing numbers 1 to 100.

1			4		6	7	8		10
	12	13		15		17		19	20
21		23	24		26		28		
31	32		34			37		39	40
		43			46		48		50
	52		54		56			59	60
61		63		65		67			70
	72		74		76		78	79	
81		83		85		87		89	90
91	92		94			97	98		100

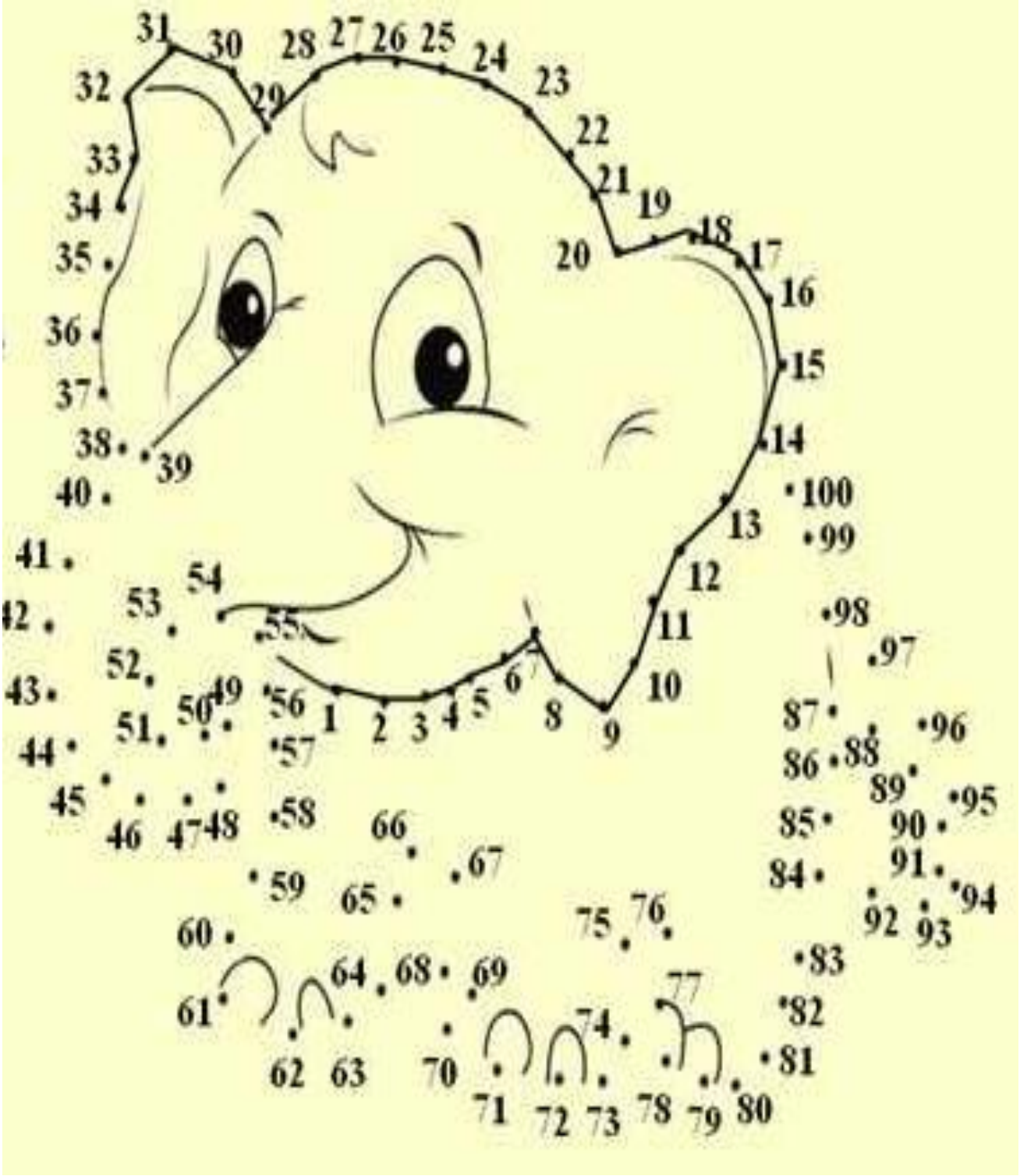

Activity

Join the dots and colour the picture.

Write the number names 11 to 20.

Number	Name		
11	Eleven		
12	Twelve		
13	Thirteen		
14	Fourteen		
15	Fifiteen		
16	Sixteen		
17	Seventeen		
18	Eighteen		
19	Nineteen		
20	Twenty		

Video Link

https://www.youtube.com/watch?v=t2CIlCyzBIs

Write the before numbers.

	2		**15**		**19**
	26		**27**		**31**
	44		**82**		**56**
	60		**90**		**3**

Video Link

https://www.youtube.com/watch?v=4fOe7ZL-xUQ

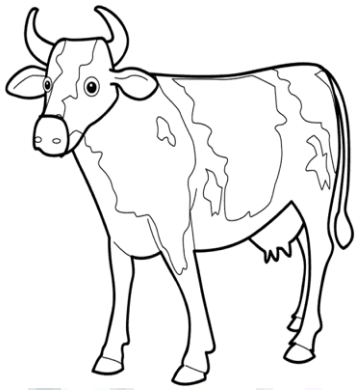

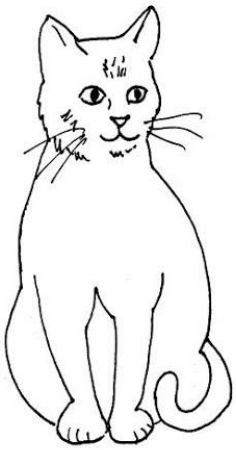

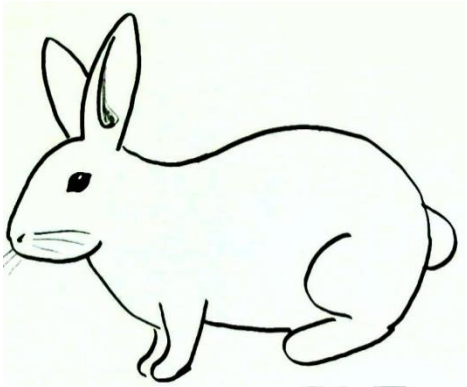

Activity: - Colour the animal which comes before cat.

Write the after numbers.

5	6	34	35	15	16
19	20	46	47	18	19
28	29	44	45	49	50
22	23	5	6	29	30

Write the between numbers.

3	4	5	16	17	18
16	17	18	21	22	23
26	27	28	30	31	32
44	45	46	16	17	18
10	11	12	36	37	38

Write the table of 2.

2 x 1 = 2	**2 x 1 = 2**
2 x 2 = 4	
2 x 3 = 6	
2 x 4 = 8	
2 x 5 = 10	
2 x 6 = 12	
2 x 7 = 14	
2 x 8 = 16	
2 x 9 = 18	
2 x 10 = 20	

Write the number names from 1 to 20.

1	One	11	Eleven
2	Two	12	Twelve
3	Three	13	Thirteen
4	Four	14	Fourteen
5	Five	15	Fifteen
6	Six	16	Sixteen
7	Seven	17	Seventeen
8	Eight	18	Eighteen
9	Nine	19	Nineteen
10	Ten	20	Twenty

Write the number names from 21 to 40.

21 – Twenty – one	31 – Thirty – one
22 – Twenty – two	32 – Thirty – two
23 – Twenty – three	33 – Thirty – three
24 – Twenty – four	34 – Thirty – four
25 – Twenty – five	35 – Thirty – five
26 – Twenty – six	36 – Thirty – six
27 – Twenty – seven	37 – Thirty – seven
28 – Twenty – eight	31 – Thirty – eight
29 – Twenty – nine	39 – Thirty – nine
30 – Thirty	40 – Forty

Write the number names from 41 to 60.

41 – Forty – one	51 – Fifty – one
42 – Forty – two	52 – Fifty – two
43 – Forty – three	53 – Fifty – three
44 – Forty – four	54 – Fifty – four
45 – Forty – five	55 – Fifty – five
46 – Forty – six	56 – Fifty – six
47 – Forty – seven	57 – Fifty – seven
48 – Forty – eight	58 – Fifty – eight
49 – Forty – nine	59 – Fifty – nine
50 – Fifty	60 – Sixty

Video Link

https://www.youtube.com/watch?v=X89qzEr08_0

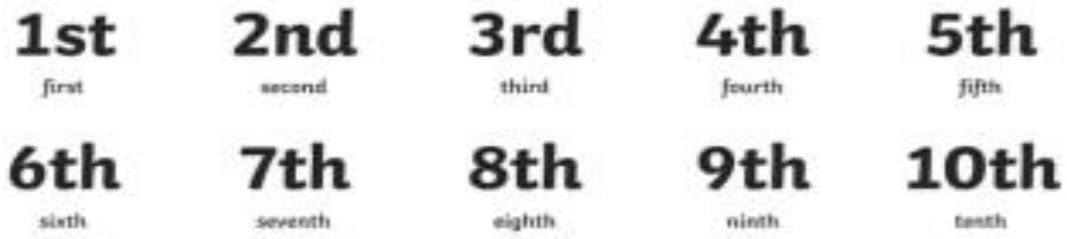

Ordinal Numbers

Write the ordinal number names.

1st	First	**6th**	Sixth
2nd	Second	**7th**	Seventh
3rd	Third	**8th**	Eighth
4th	Fourth	**9th**	Ninth
5th	Fifth	**10th**	Tenth

Video Link

https://www.youtube.com/watch?v=BaO1E21SpkI

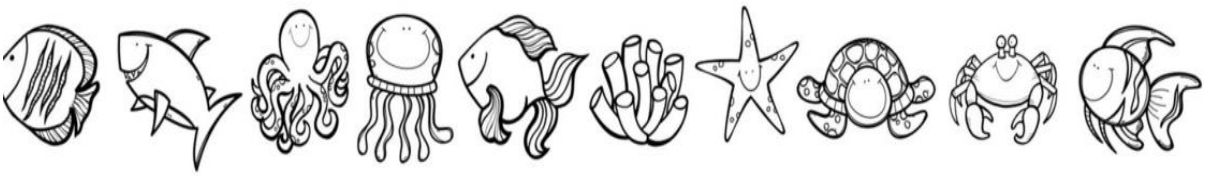

Activity : Look at the picture and write the correct ordinal number in the box

	7th		
	1st		
			4th

Write number 1 – 100.

1	11	21	31	41	51	61	71	81	91

Addition

1 + 2 = 3

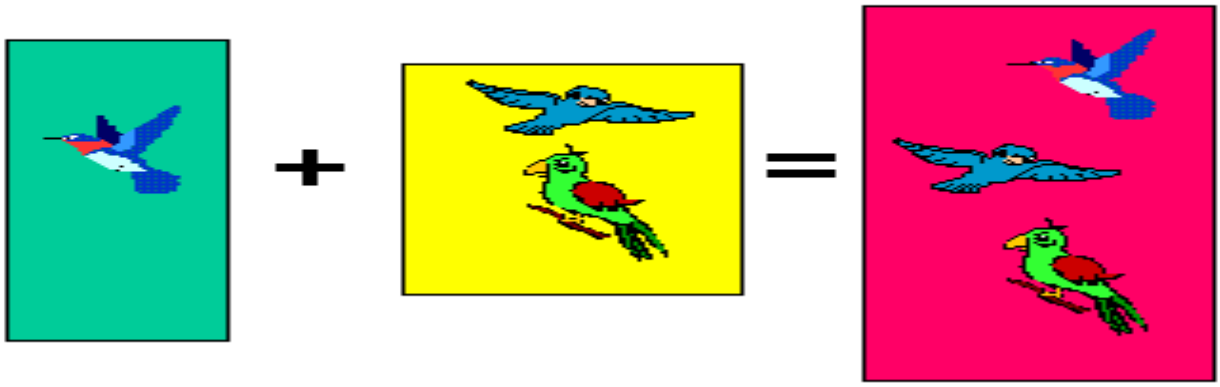

Count and write the totalnumber of objects in a given box.

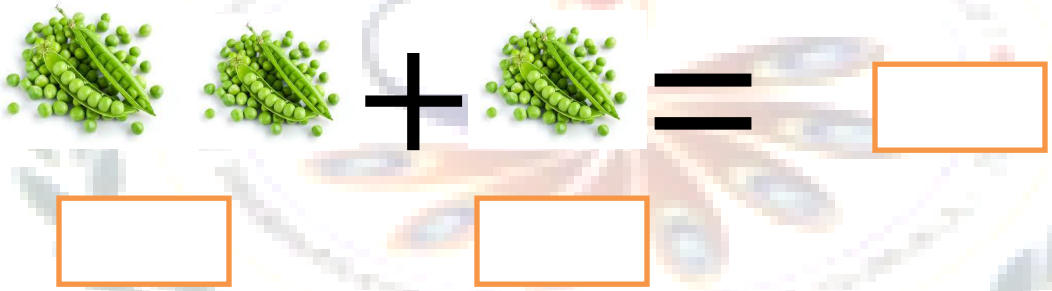

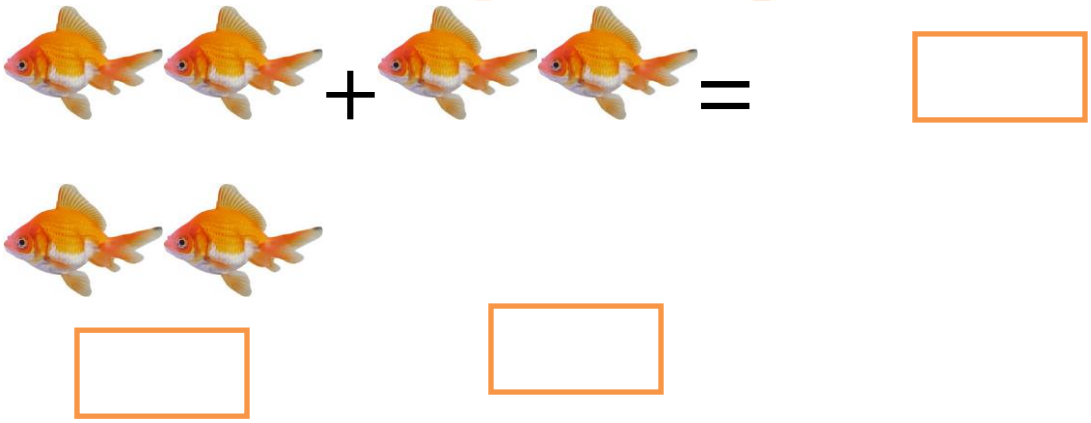

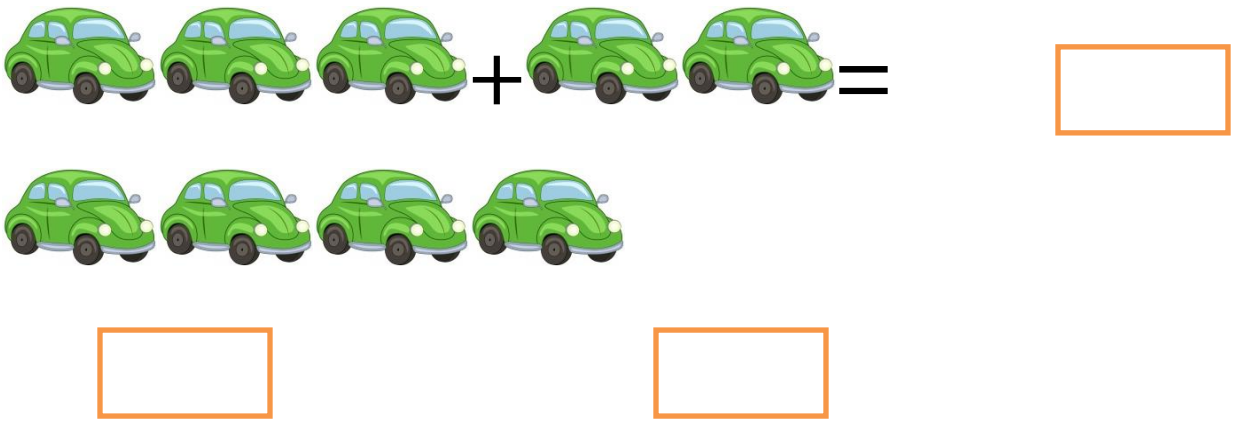

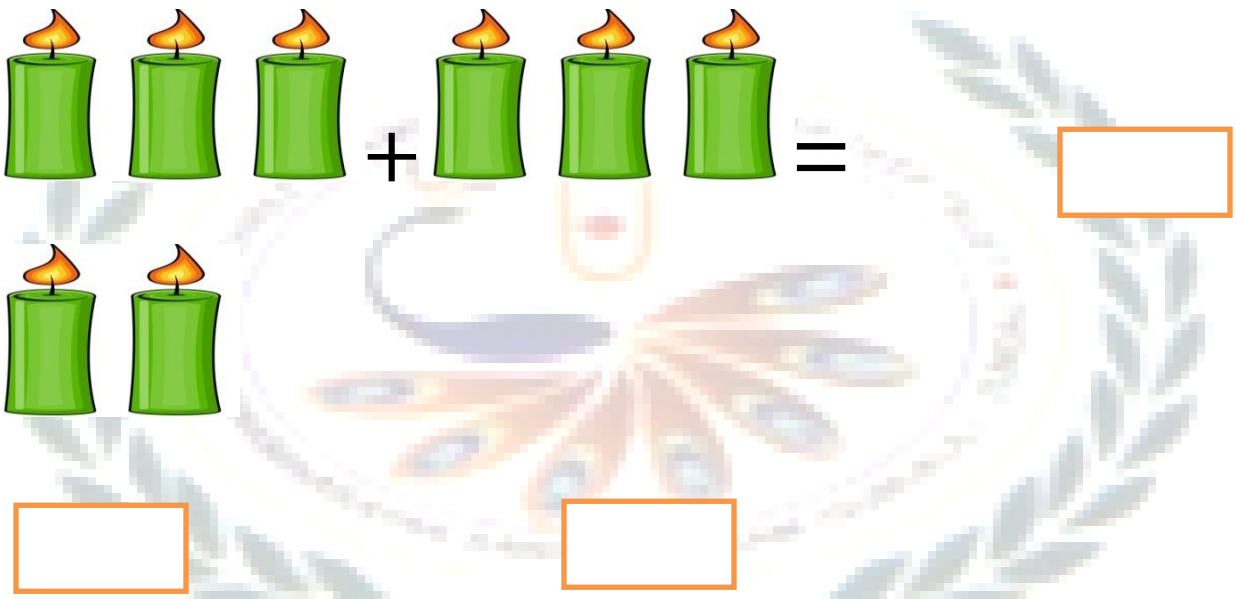

Video Link.

https://www.youtube.com/watch?v=mjlsSYLLOSE

Addition

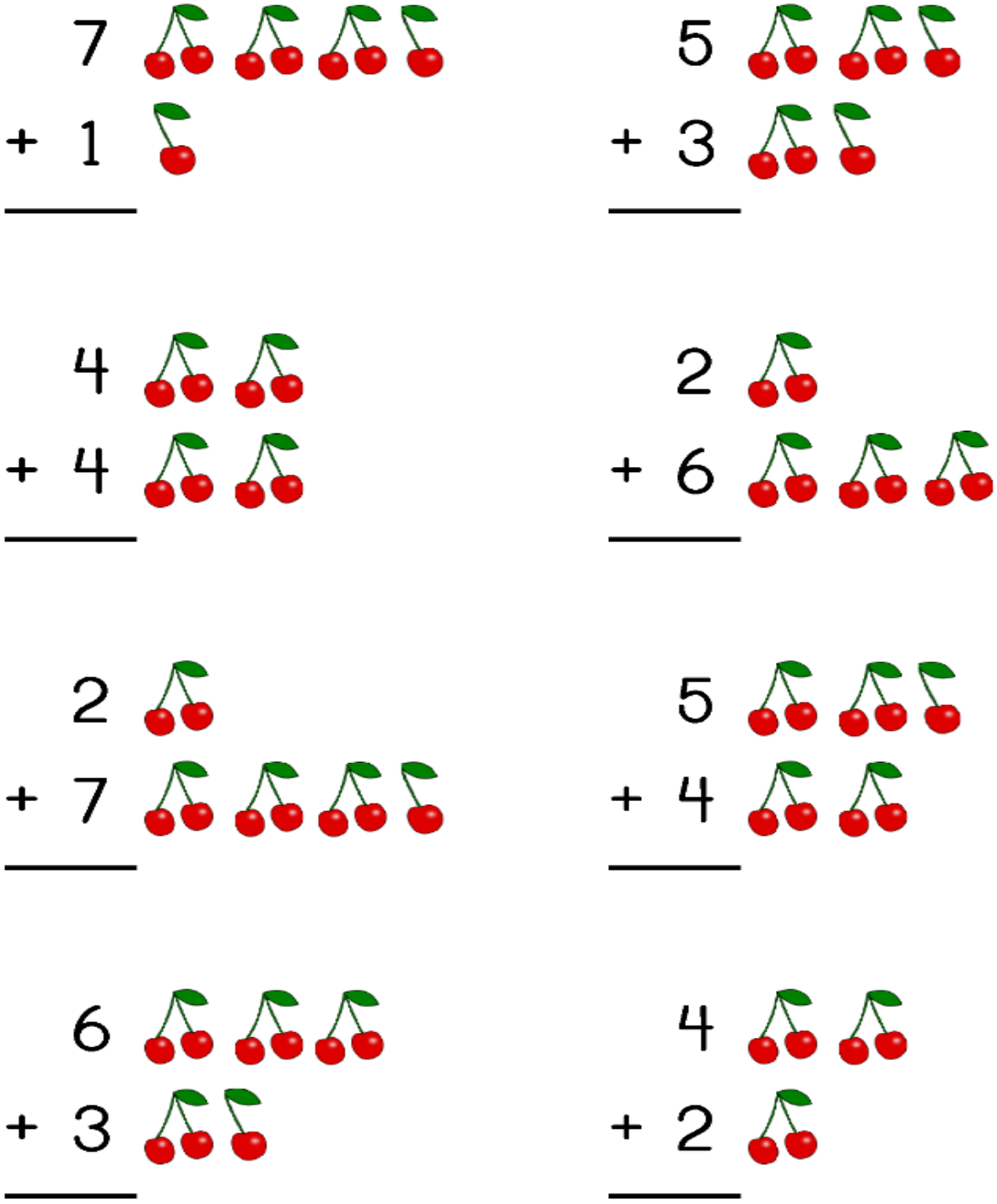

Activity: Colour the picture as per the instruction given.

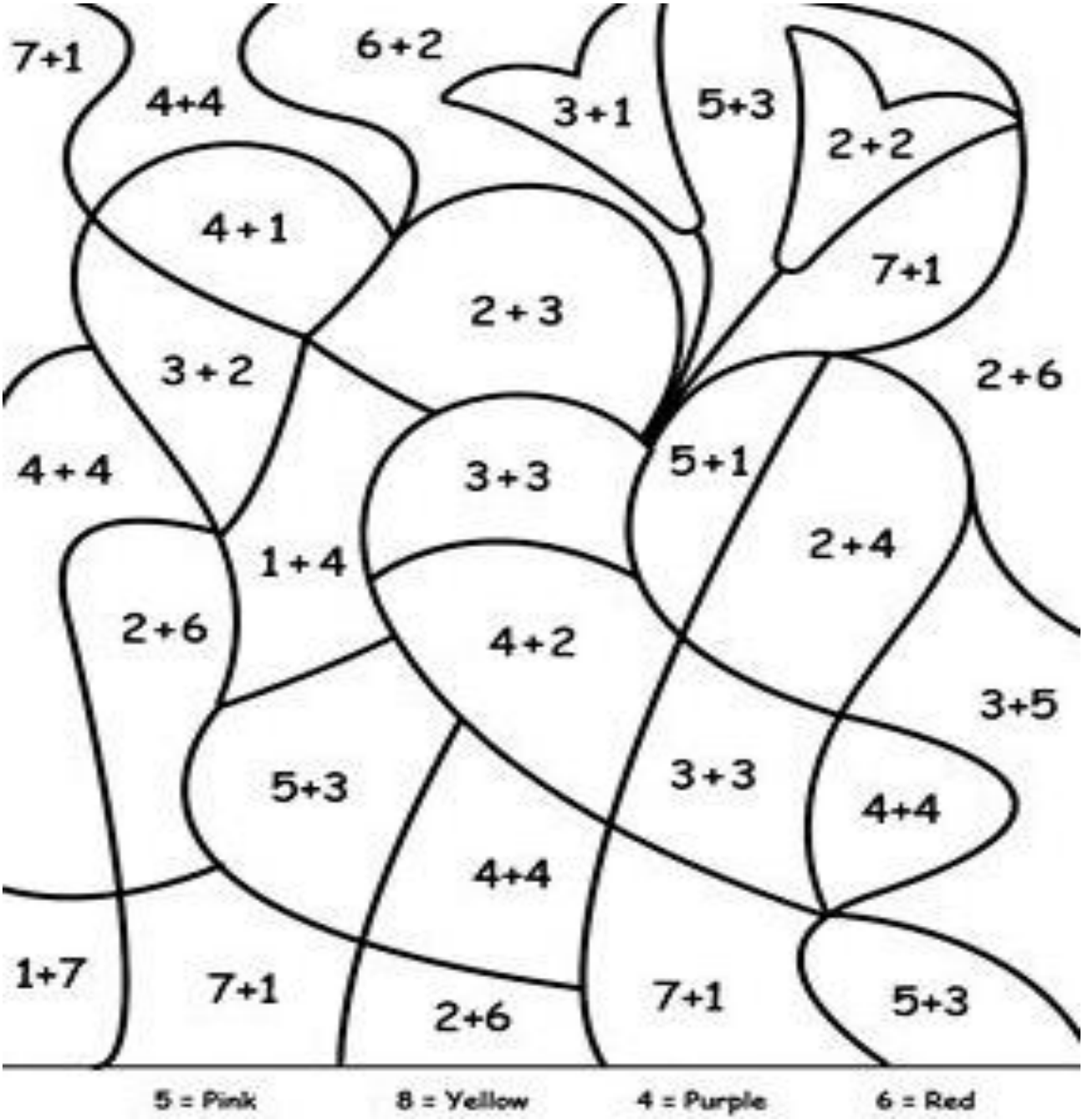

Greater than, Less than. Equal to.

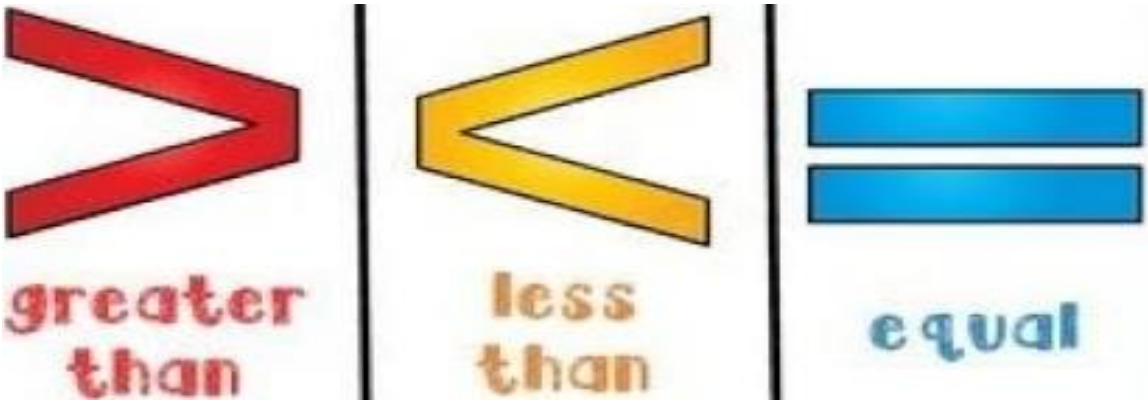

Fill in each Write <, >, or = to compare the numbers.

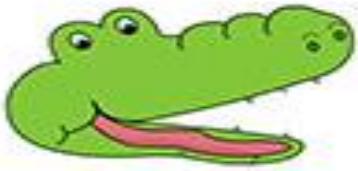

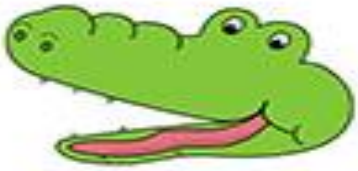

8	<	10	15	<	16
7	>	3	16	>	14
9	>	8	11	=	11
4	<	7	19	>	17
2	=	2	12	<	13

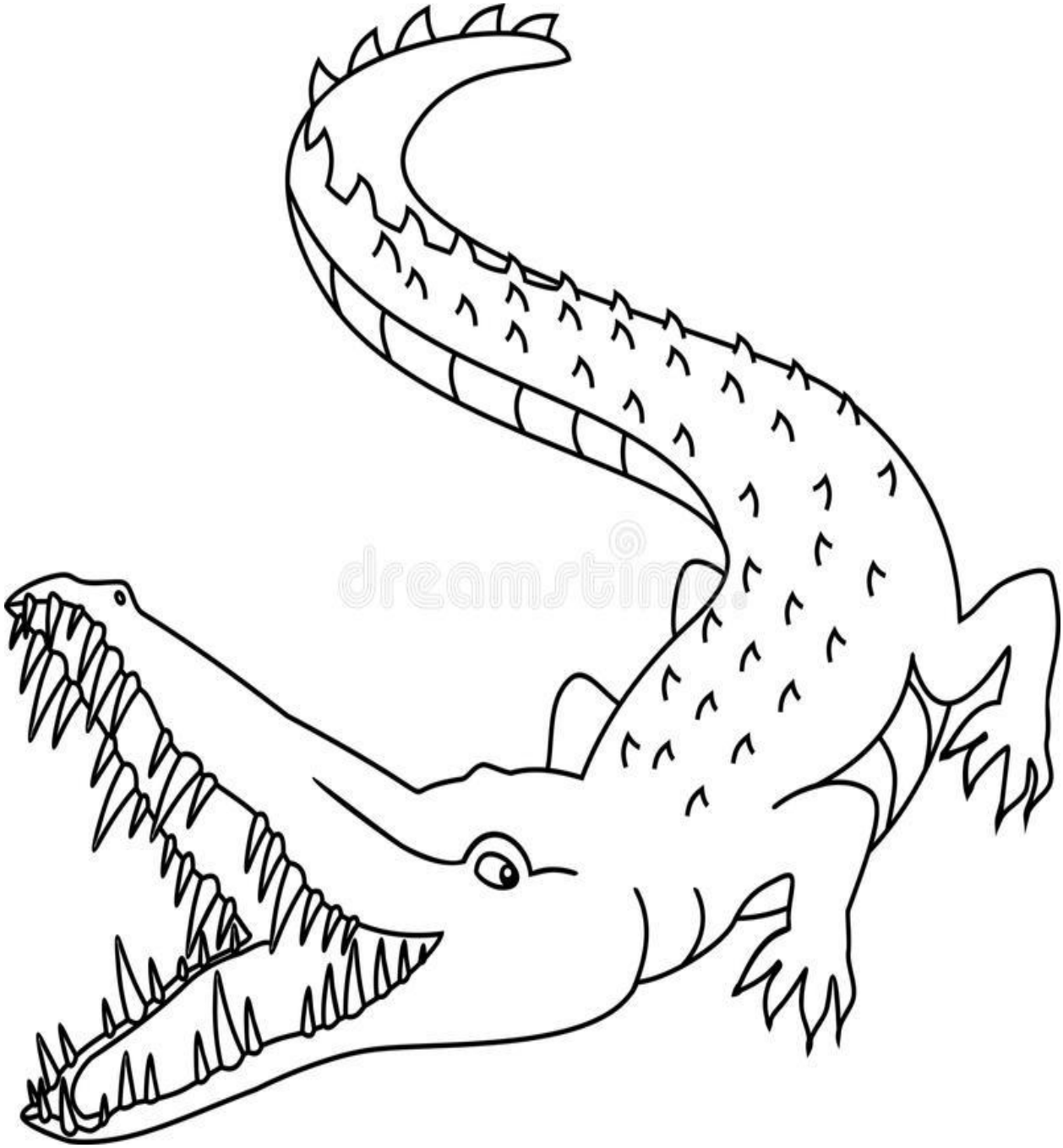

Activity: Fork painting.

Write the missing numbers.

1			31					81	
	12				52				
		23							93
			34			64			
	15			45				85	
					56				
			37			67			97
8							78		
		29				69		89	
				50			80		100

Video Link

https://www.youtube.com/watch?v=6G3WQAgx34k

Ascending and descending numbers.

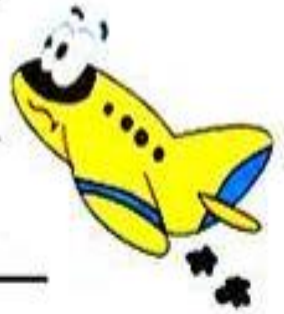

Arrange the numbers in ascending order.

22 to 26 : 22, 23, 24, 25, 26.

38 to 43 : _____

20 to 28 : _____

16 to 26 : _____

44 to 50 : _____

Arrange the numbers in descending order.

25 to 21 : 25, 24, 23, 22, 21.

48 to 42 : _____

36 to 31 : _____

20 to 16 : _____

33 to 28 : _____

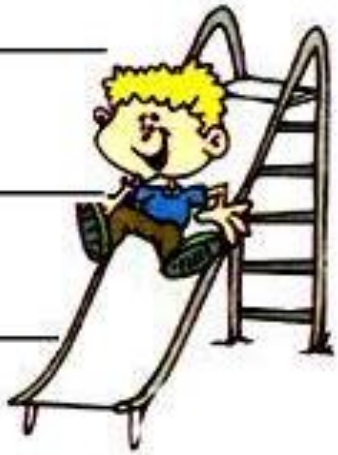

Activity: - Cut the strips and arrange in ascending and descending order.

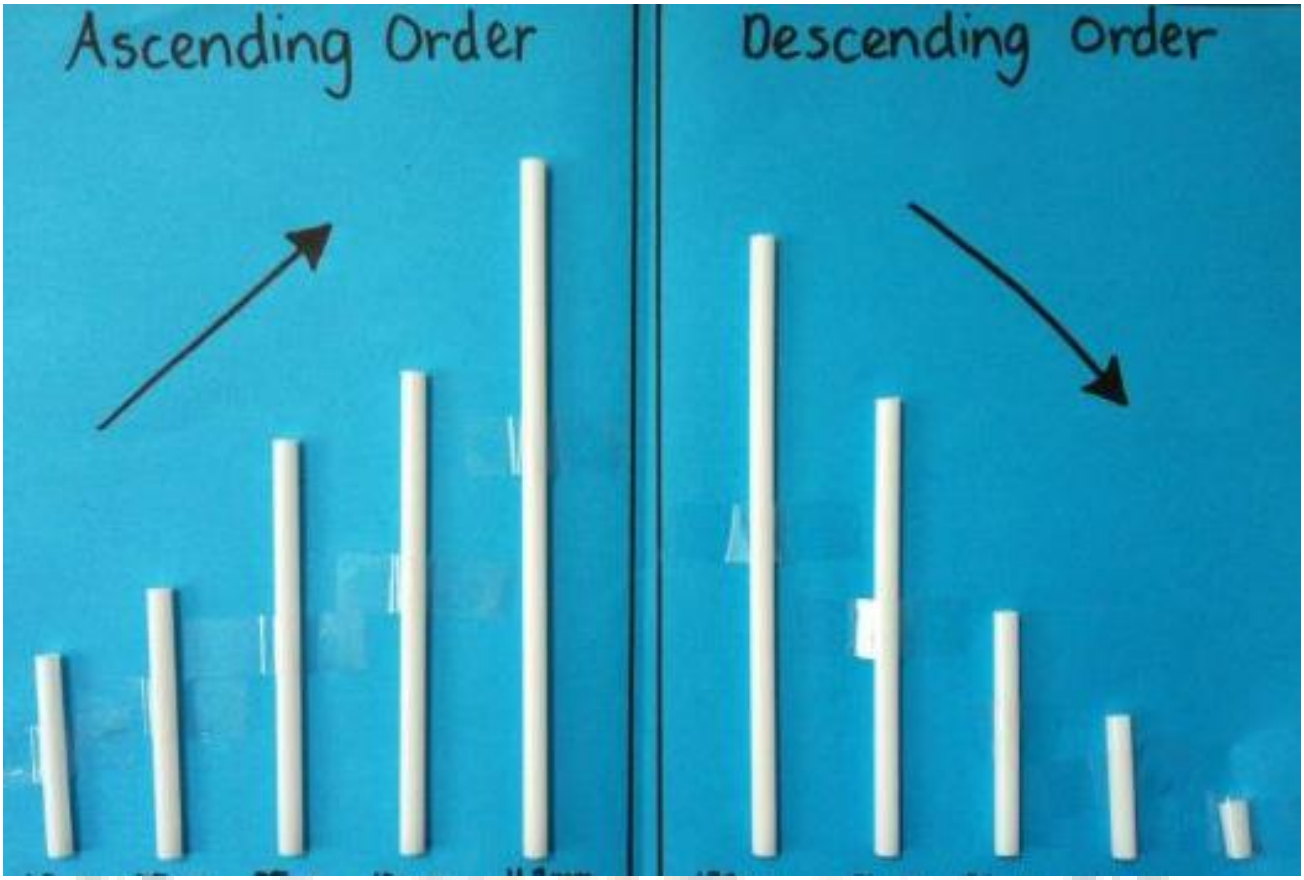

Video Link

https://www.youtube.com/watch?v=CpcCyq9aBQQ

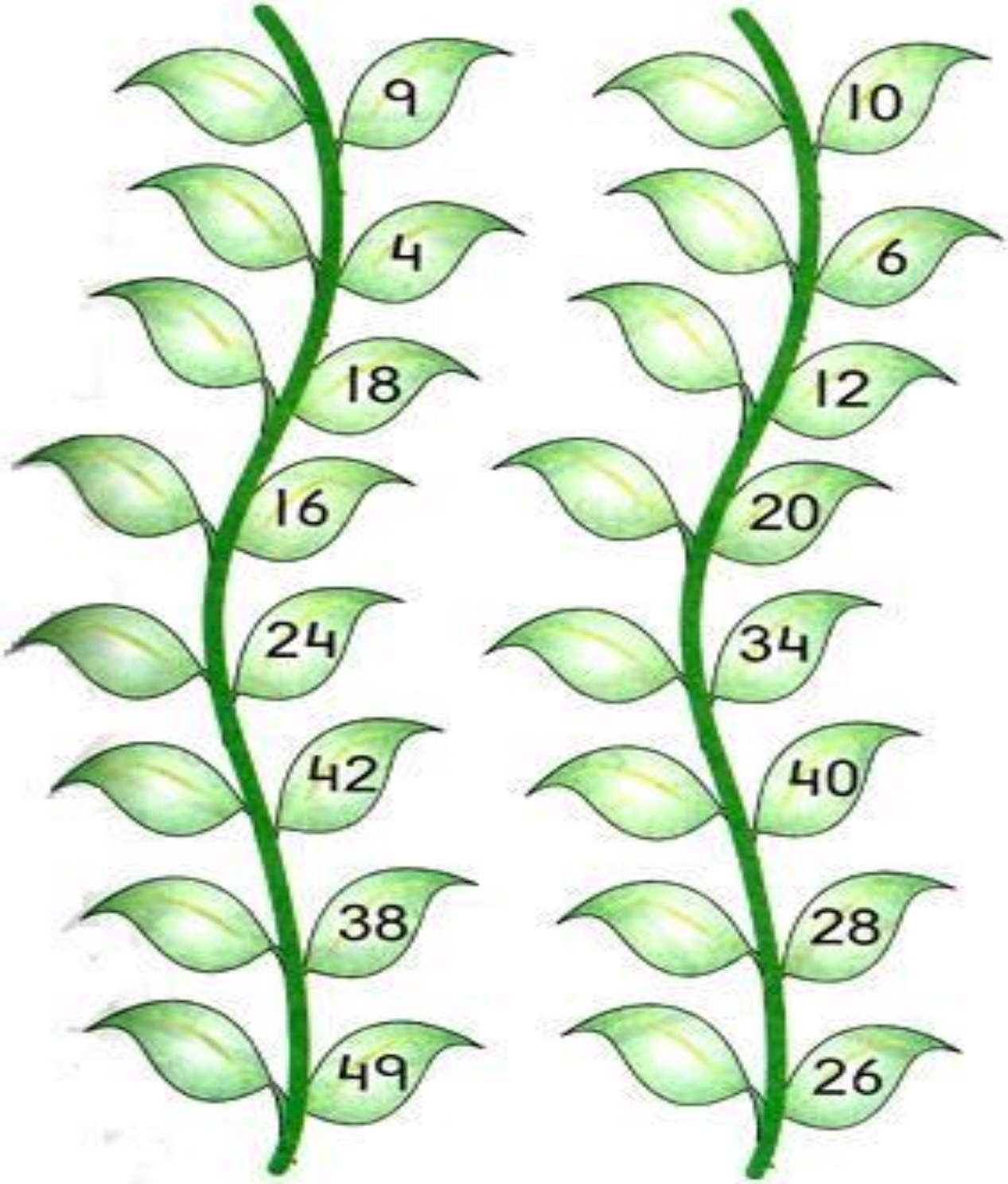

Before Numbers.

After Numbers.

12	___	22	___
34	___	45	___
19	___	38	___
27	___	15	___
8	___	24	___
36	___	47	___
42	___	39	___

https://worksheetswithfun.com

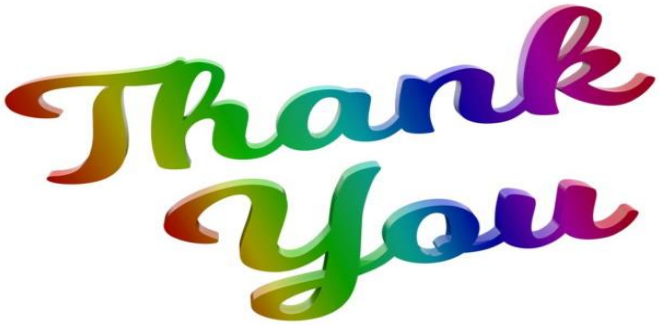

Between Numbers.

51	____	53
45	____	47
79	____	81
94	____	96
49	____	51
61	____	63
14	____	16

27	____	29
36	____	38
63	____	65
10	____	12
68	____	70
19	____	21
81	____	83

https://worksheetswithfun.com