पुणा International School
Shree Swaminarayan Gurukul, Zundal

Grade – Sr.KG

Math

Specimen copy

Year 22-23

INDEX

Sr. No.	Month	Topic	Sign
1	April - May	Number count (1 -50)	
2		Missing numbers (1 – 50)	
3		Before Numbers	
4		After Numbers	
5		Between numbers	
6		Number names (1 -10)	
7	June	Number count (51 -100)	
8		Missing numbers	
9		Number names (11 – 20)	
10		Before Numbers	

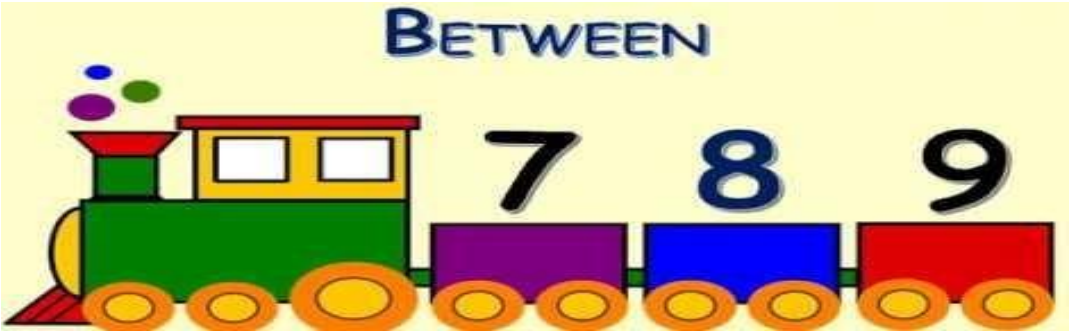

Write number counting 1 -50.

1	11	21	31	41

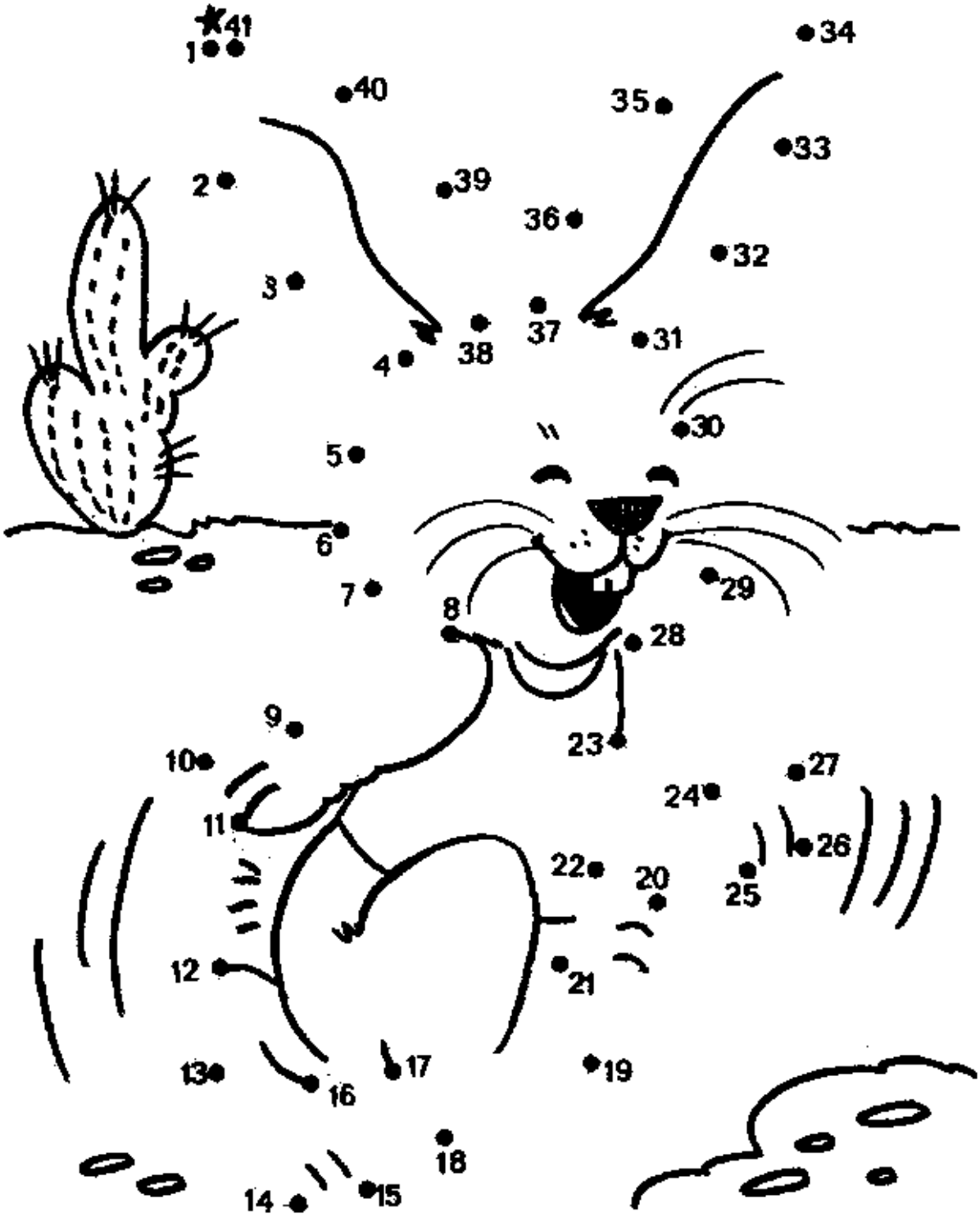

Activity : Join the dots and colour the picture.

Write Before numbers.

___	12	___	22
___	34	___	45
___	19	___	38
___	27	___	15
___	8	___	24
___	36	___	47
___	42	___	39

https://worksheetswithfun.com

Write after numbers.

12	___	22	___
34	___	45	___
19	___	38	___
27	___	15	___
8	___	24	___
36	___	47	___
42	___	39	___

https://worksheetswithfun.com

Write between numbers.

11	___	13
33	___	35
18	___	20
26	___	28
7	___	9
35	___	37
41	___	43

21	___	23
43	___	45
37	___	39
14	___	16
23	___	25
46	___	48
38	___	40

https://worksheetswithfun.com

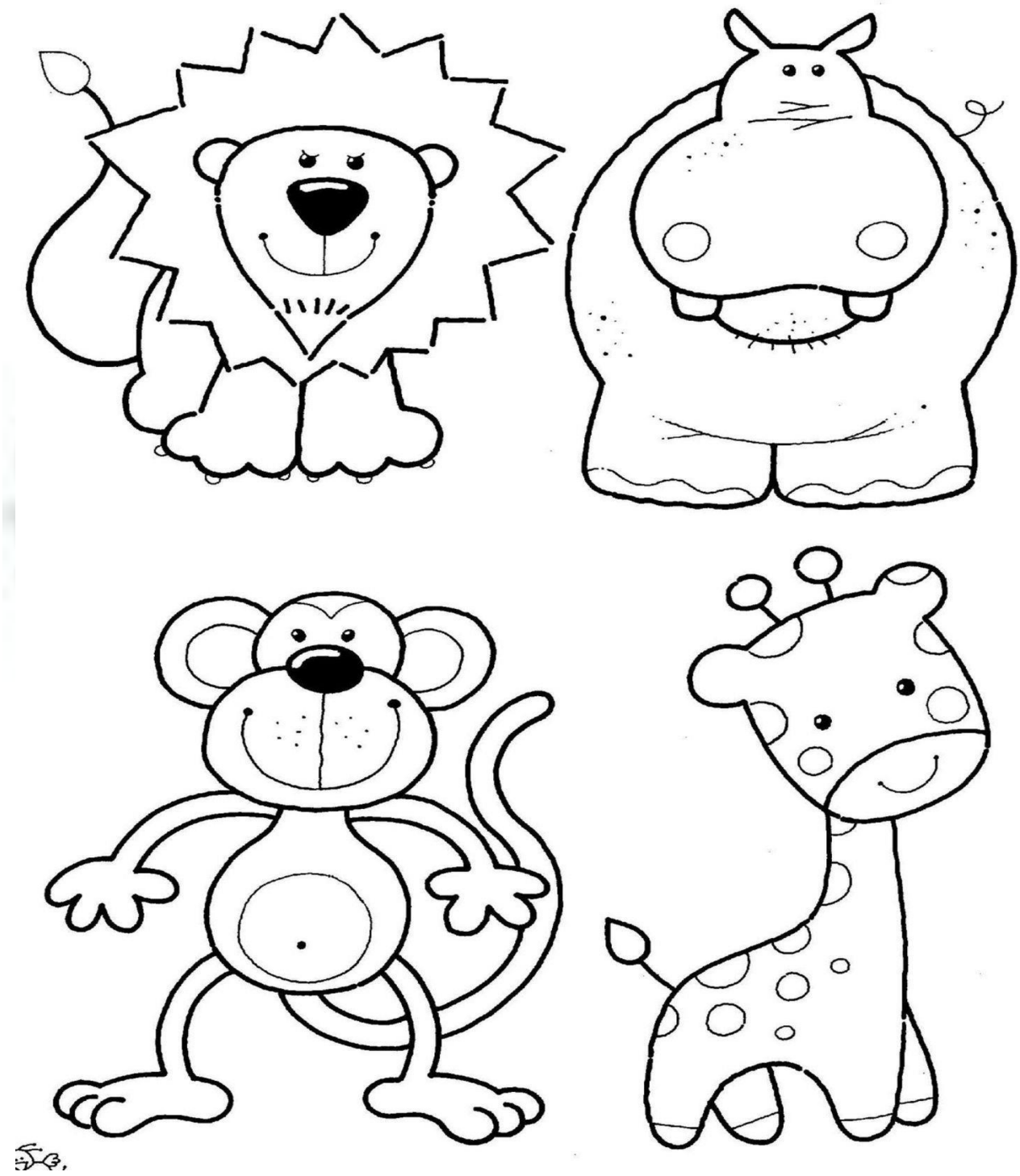

Activity

Colour the animal which comes after lion and before giraffe.

Write number names 1 to 10.

Number	Name	
1	One	
2	Two	
3	Three	
4	Four	
5	Five	
6	Six	
7	Seven	
8	Eight	
9	Nine	
10	Ten	

Write the number 51 to 100.

51	61	71	81	91

Write the missing numbers 51 -100.

51	61	71	81	91
	63			
		74		
55			85	
	66			
				97
58				
60				100

Video Link

https://www.youtube.com/watch?v=_OYn3bokZok

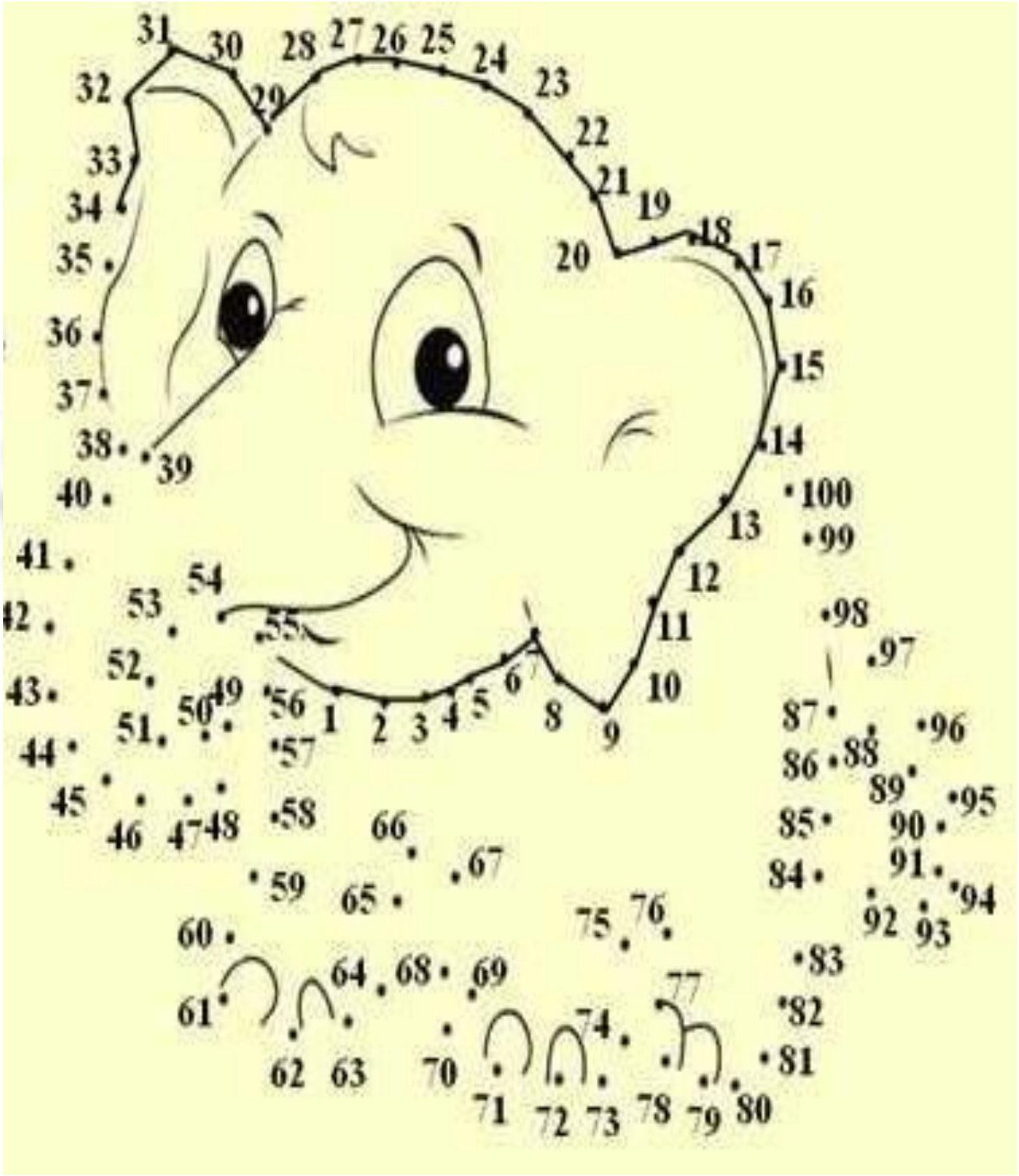

Activity.
Join the dots and colour the picture.

Write number names 11 -20.

Number	Name		
11	Eleven		
12	Twelve		
13	Thirteen		
14	Fourteen		
15	Fifiteen		
16	Sixteen		
17	Seventeen		
18	Eighteen		
19	Nineteen		
20	Twenty		

Video Link

https://www.youtube.com/watch?v=t2CIlCyzBIs

Write before numbers.

	2		**15**		**19**
	26		**27**		**31**
	44		**82**		**56**
	60		**90**		**3**

Write the table of 2.

2 x 1 = 2	**2 x 1 = 2**
2 x 2 = 4	
2 x 3 = 6	
2 x 4 = 8	
2 x 5 = 10	
2 x 6 = 12	
2 x 7 = 14	
2 x 8 = 16	
2 x 9 = 18	
2 x 10 = 20	