पुणा International School
Shree Swaminarayan Gurukul, Zundal

PERIODIC ASSESSMENT – I 2021-22					
Student's Name					
Date		Class	Nursery	Roll No.	
Subject	Math	Grade	A-D	Teacher's Sign	

1.

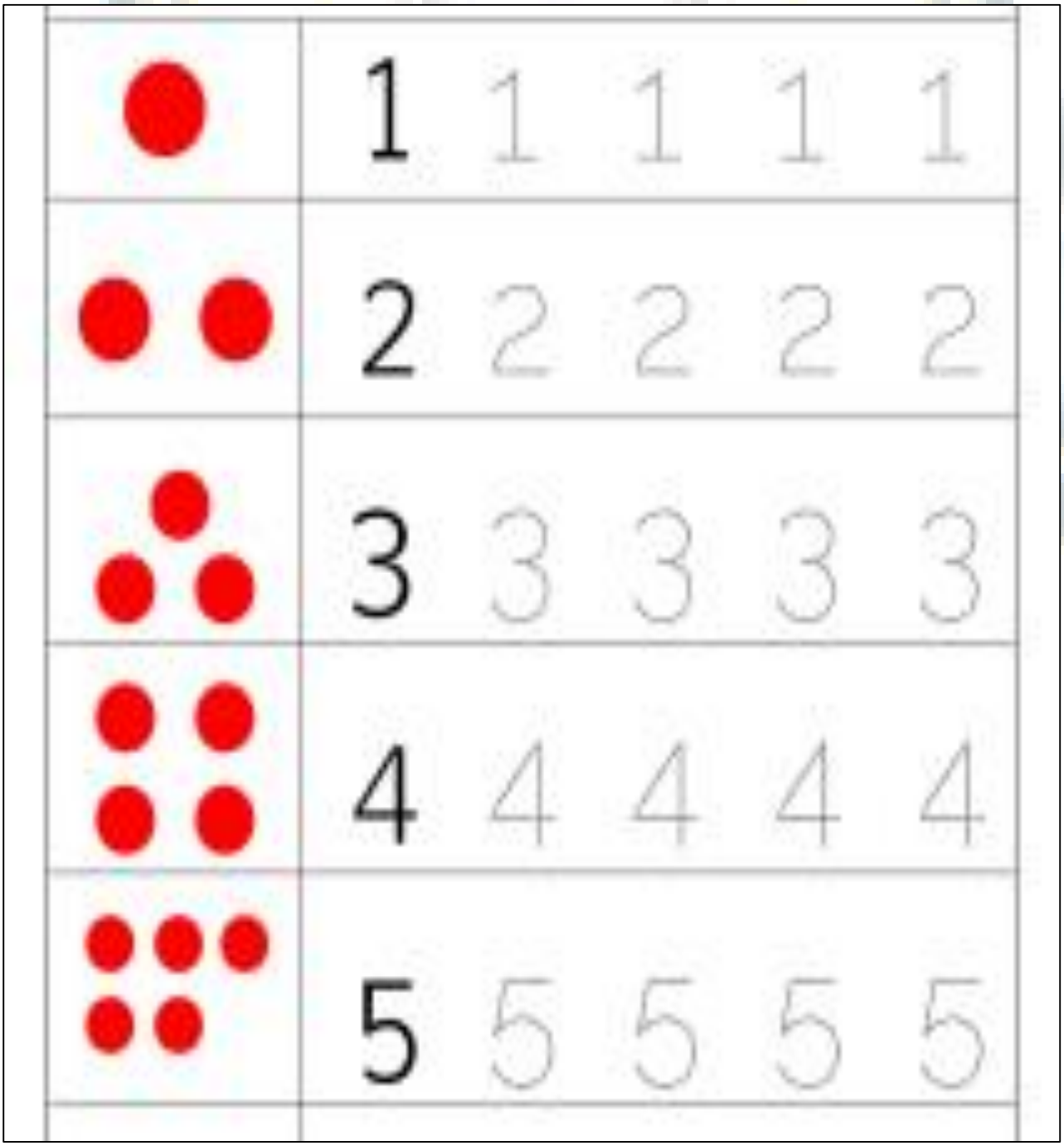

Trace the Number 1 to 5.

2.

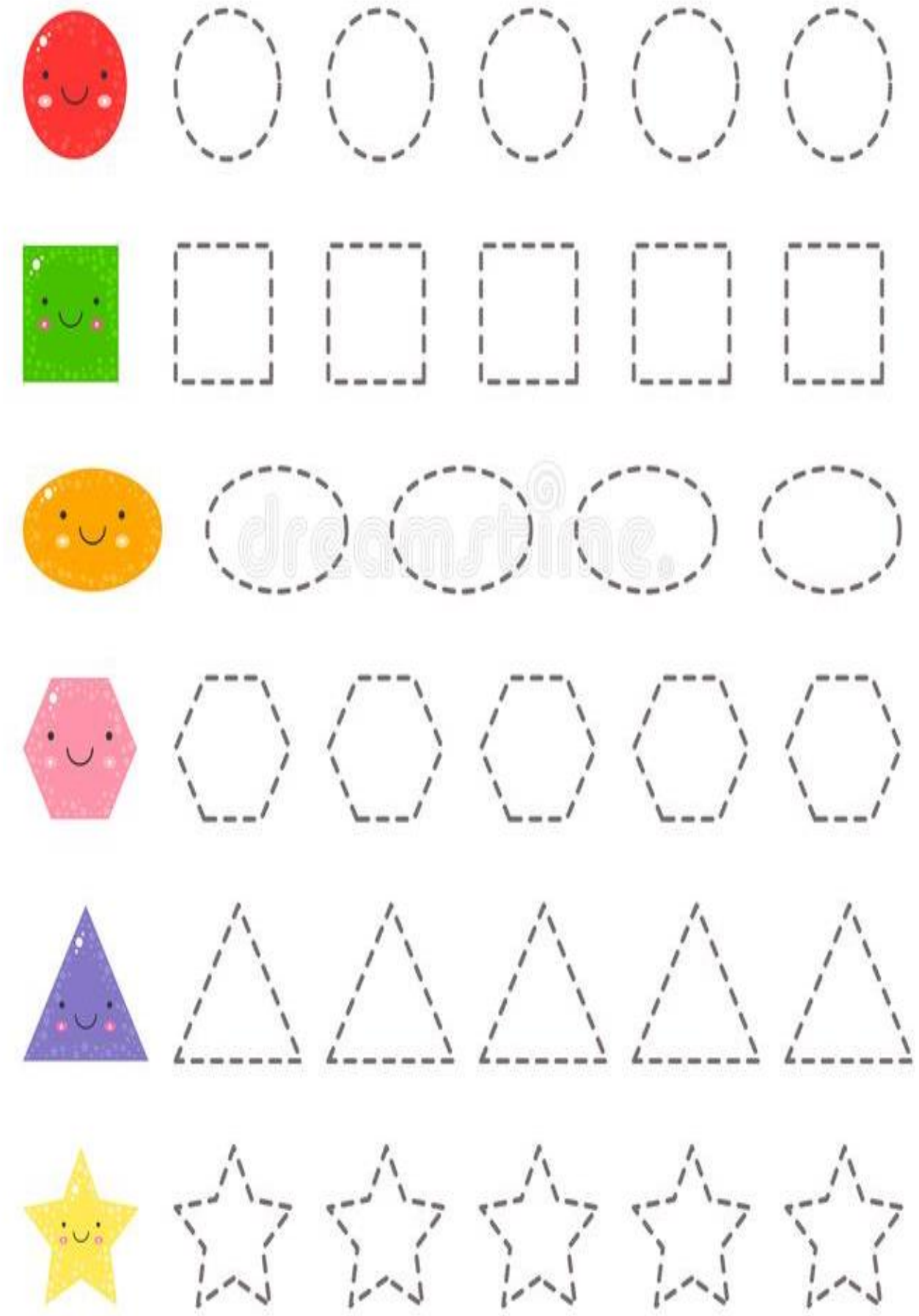

Fun with Trace the shapes & colour it.

3.

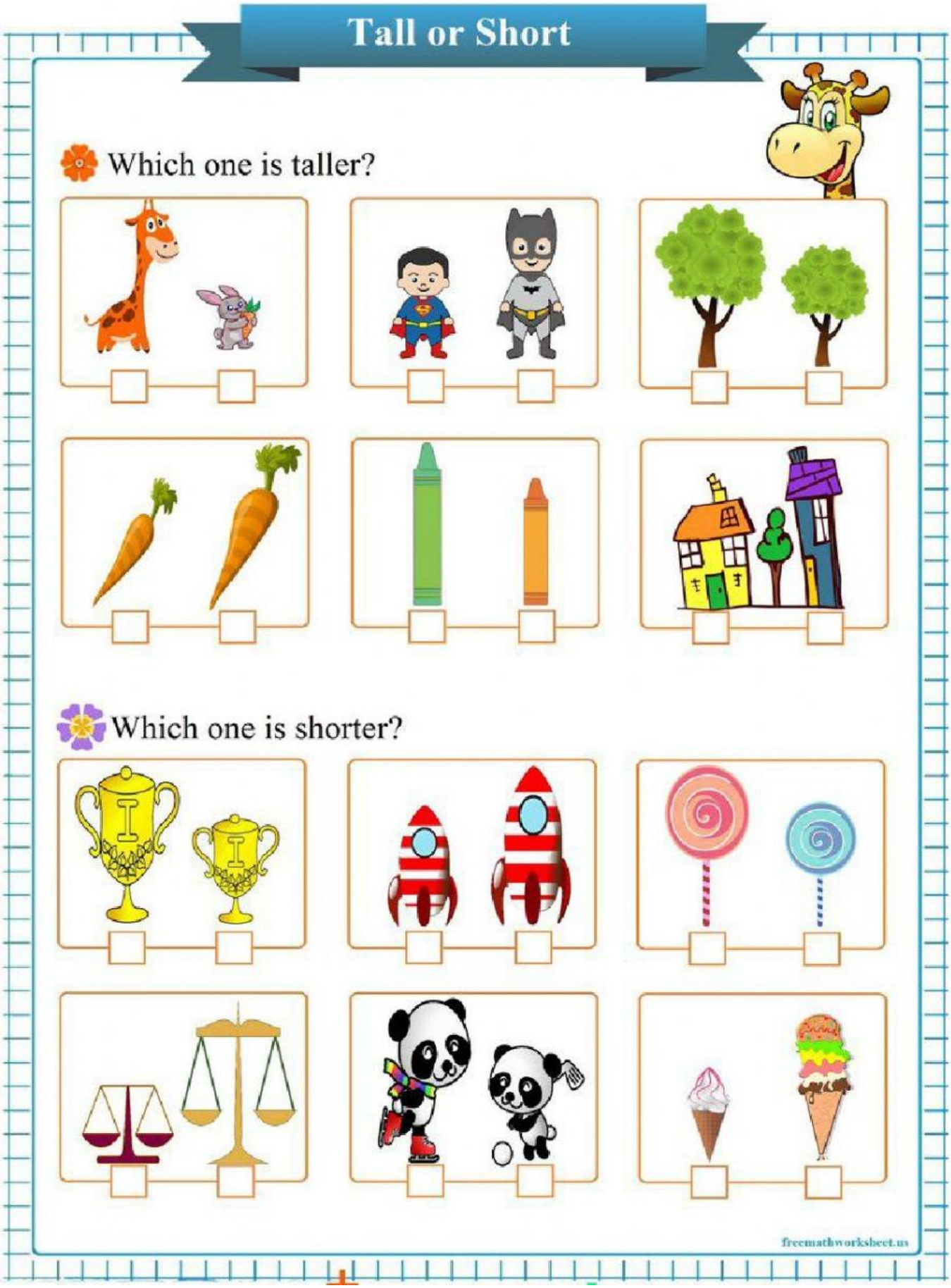

TICK THE PICTURE AS PER GIVEN INTROCTION

5.

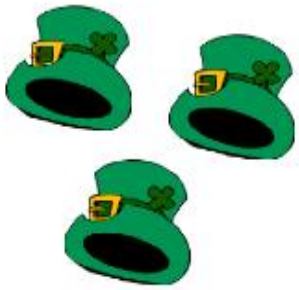

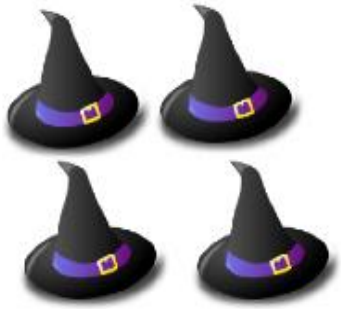

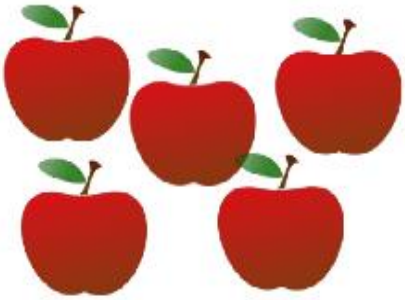

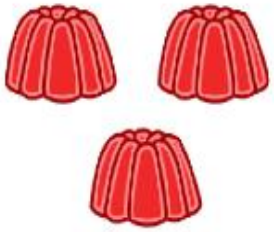

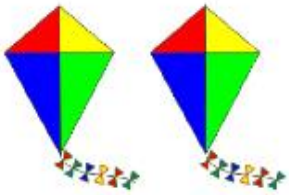

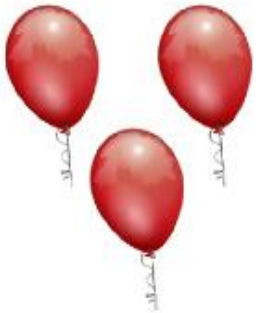

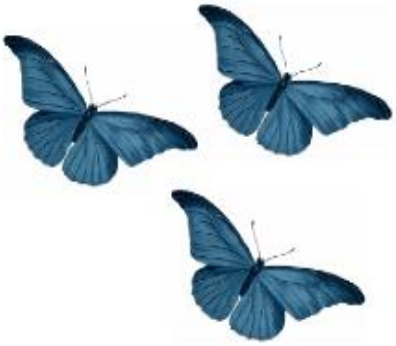

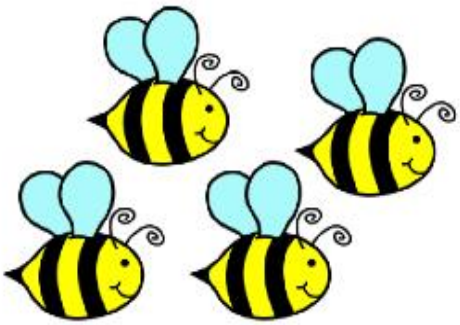

CIRCLE THE WHICH HAVE LESS OBJECTS.

6.

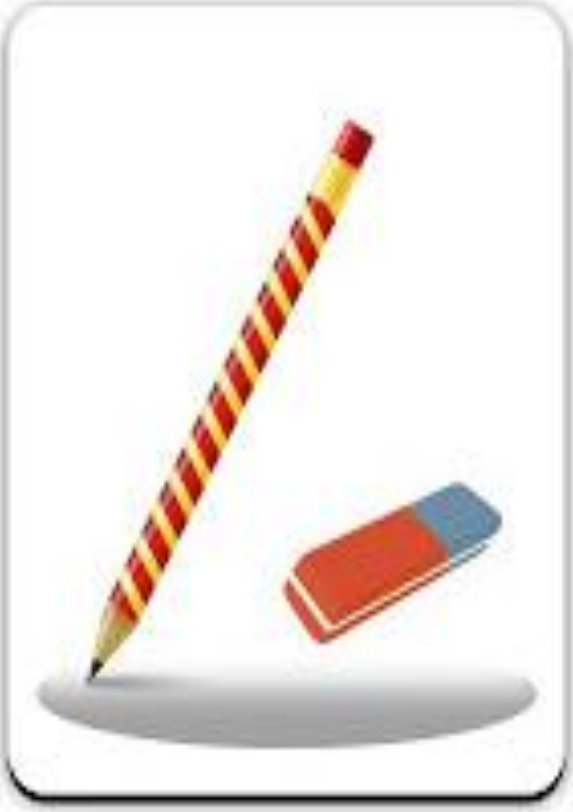

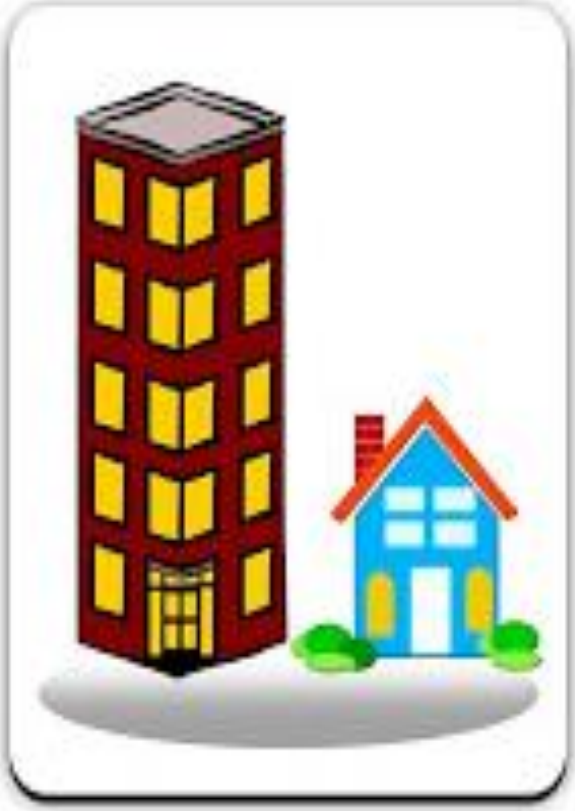

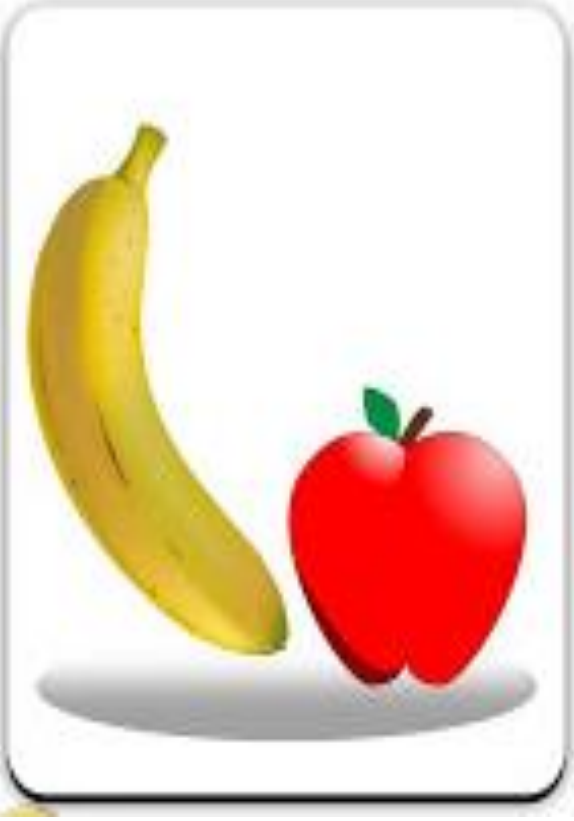

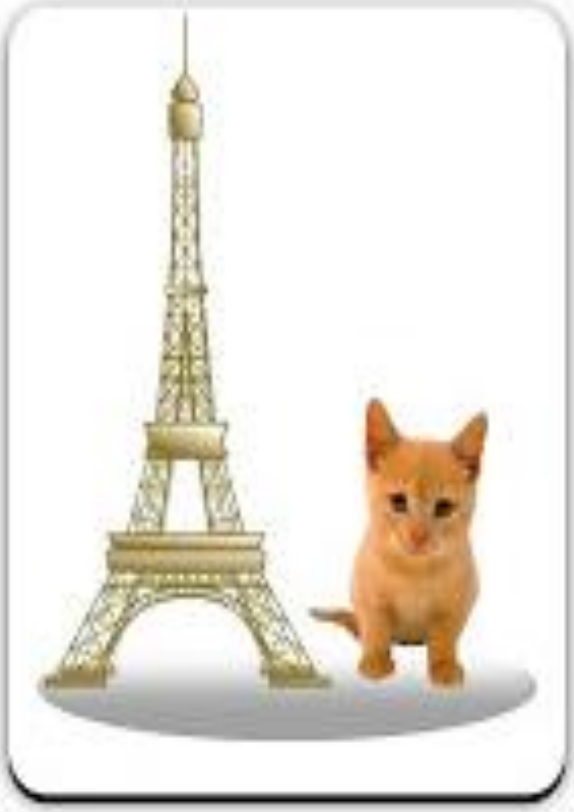

CIRCLE THE SMALL OBJECTS.

7 .

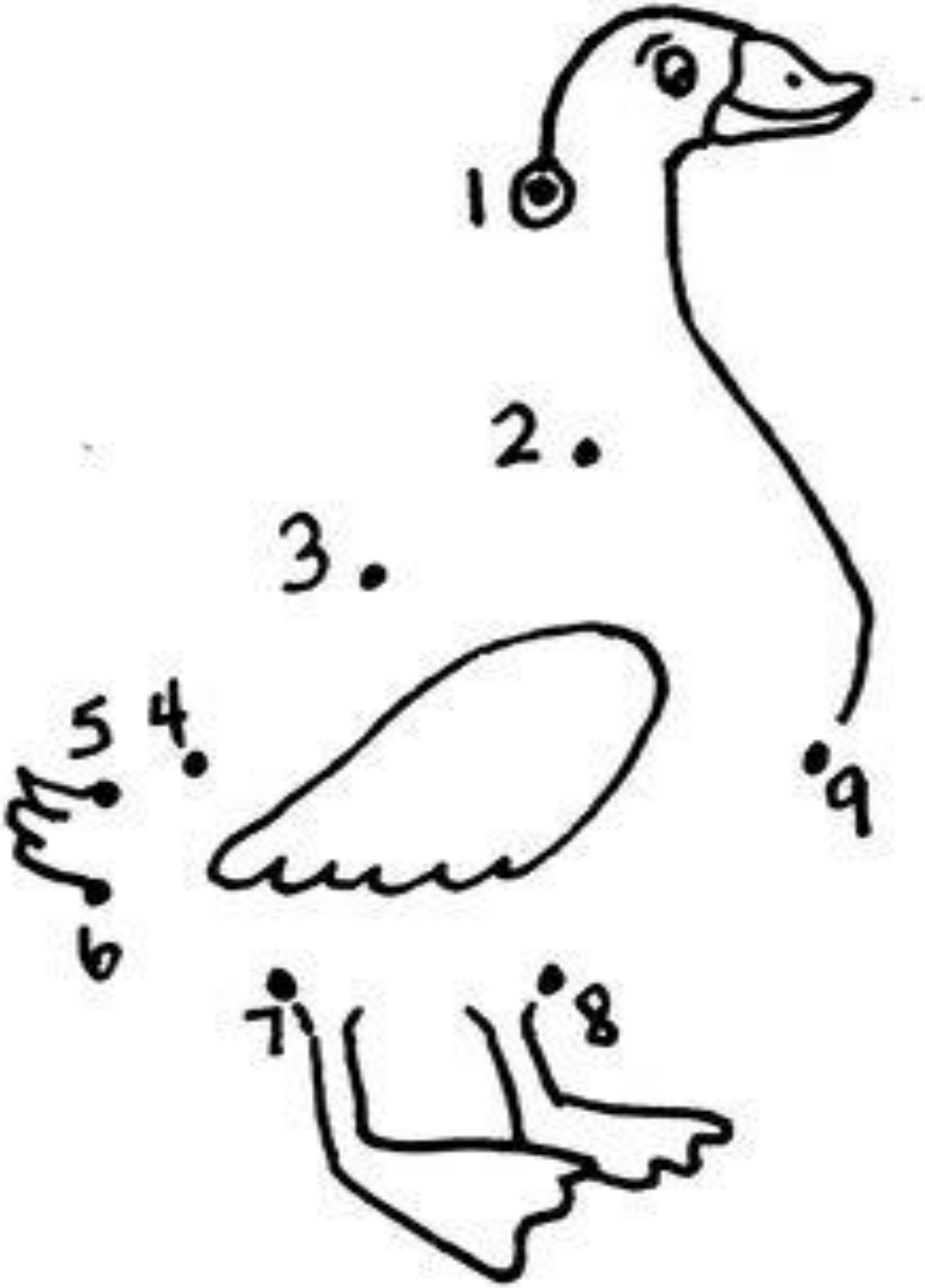

Join the dots and colour the picture.