पुणा International School

Shree Swaminarayan Gurukul, Zundal

PERIODIC ASSIGNMENT -1 2021-22	
Grade – Nursery	Subject-Maths
Syllabus – FROM TEXTBOOK	

1.

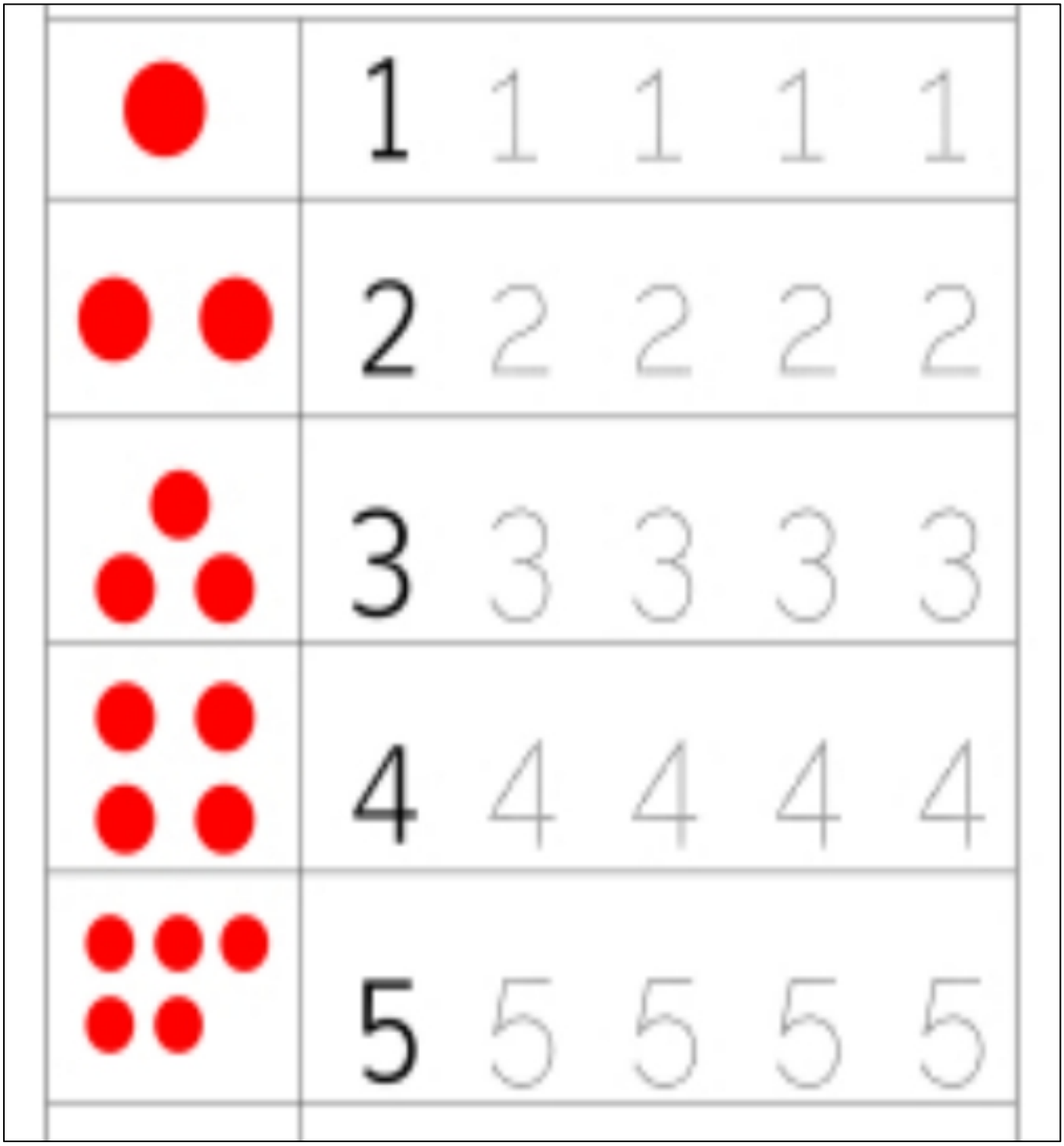

Trace the Number 1 to 5.

2. **Circle the Numbers that match the first Number in each Row.**

1	1	1	3	4
2	3	2	3	2
3	6	3	3	3
4	4	7	4	7
5	5	5	3	5

3.

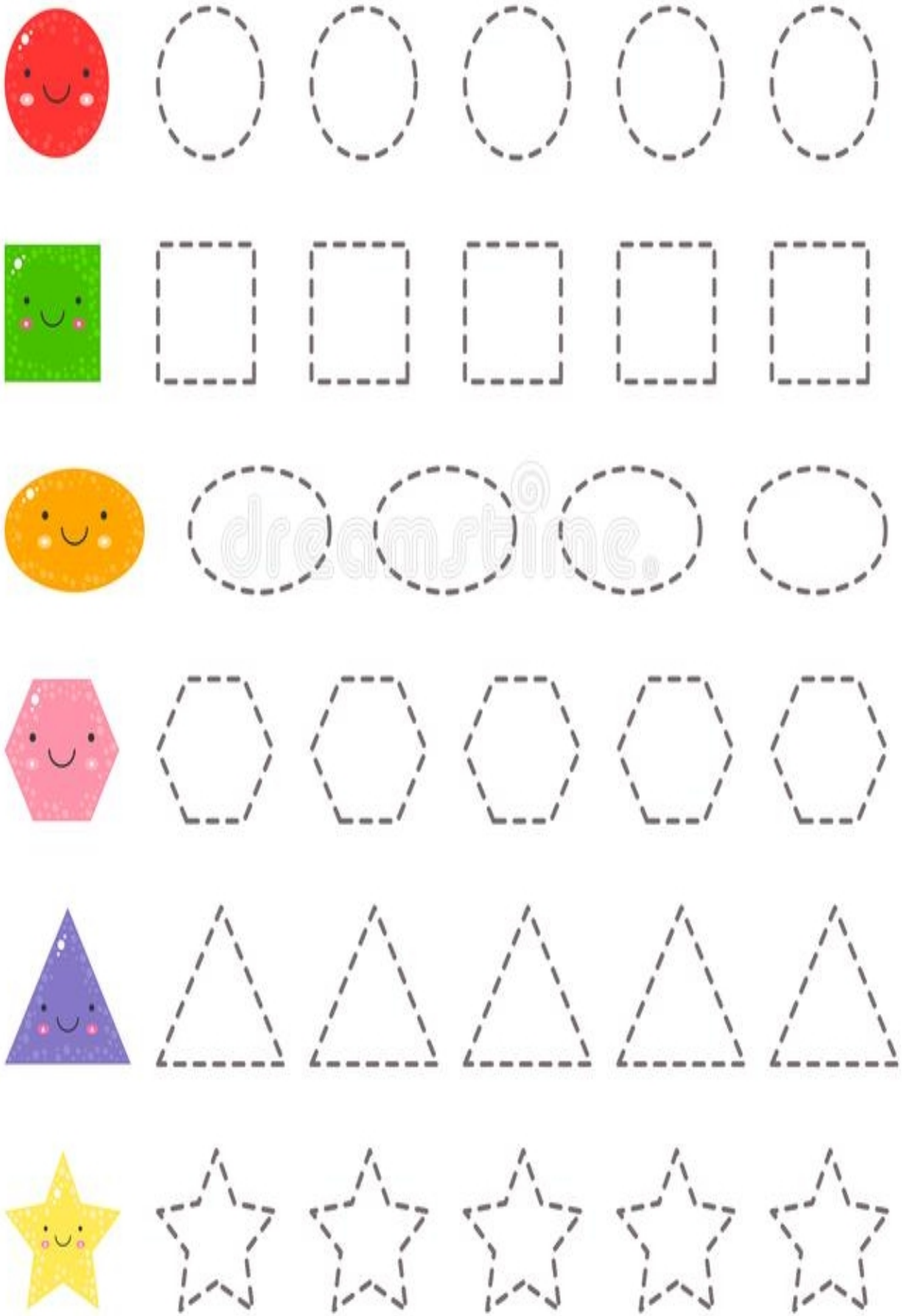

Fun with Trace the shapes. & colour it.

4.

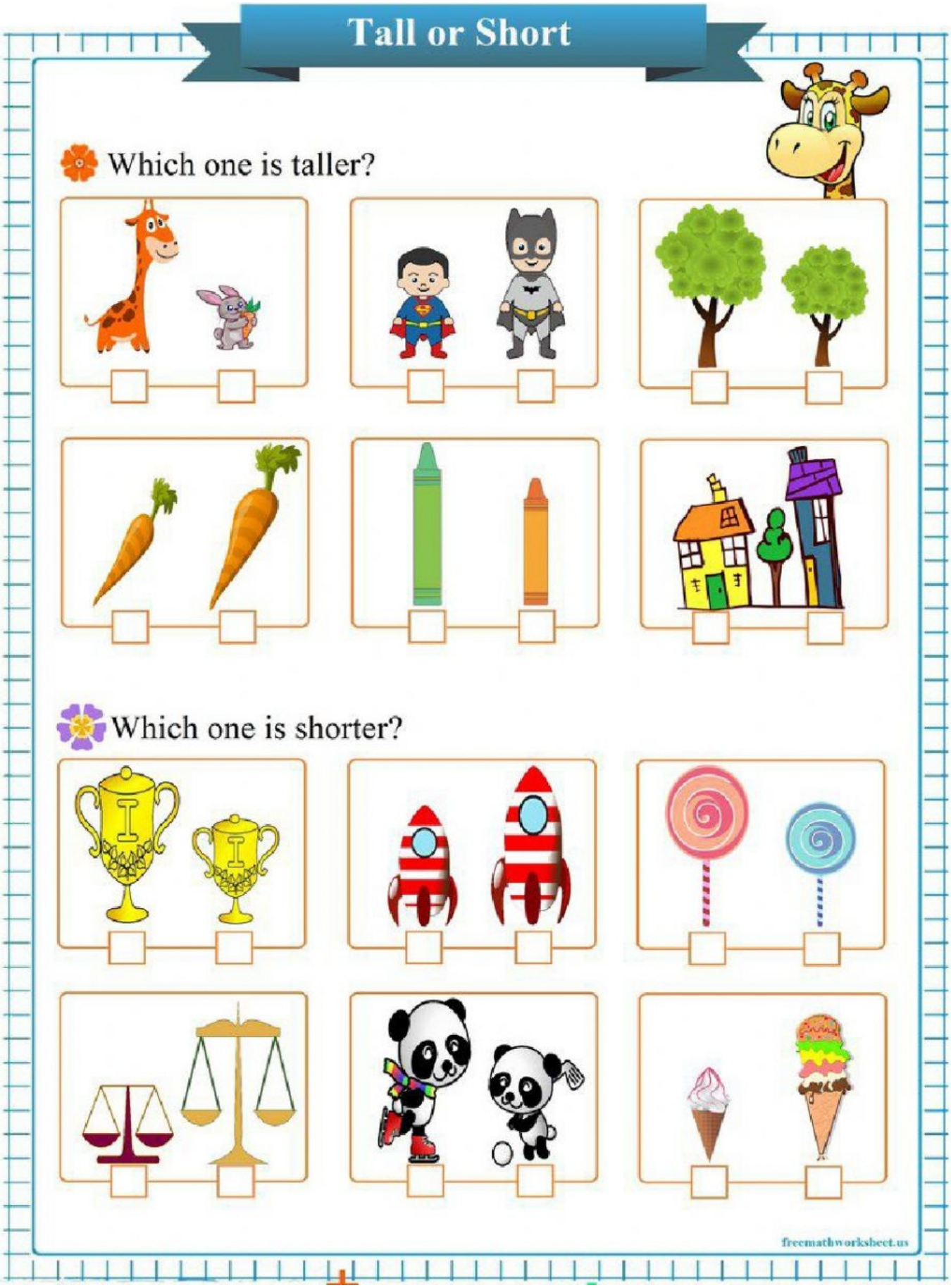

TICK THE PICTURE AS PER GIVEN INTROCTION

5.

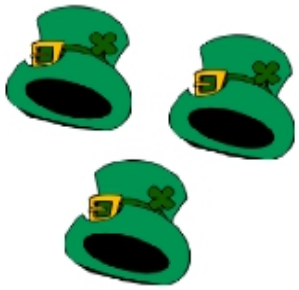

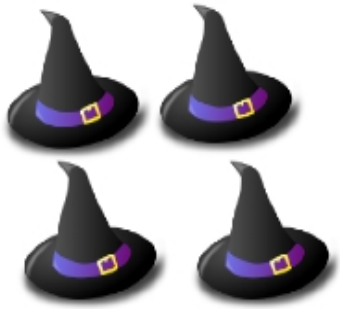

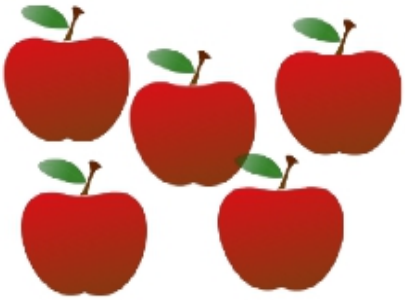

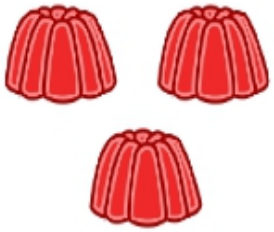

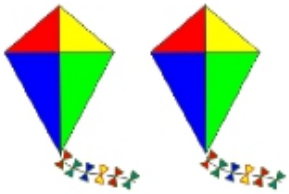

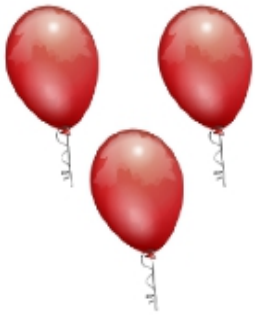

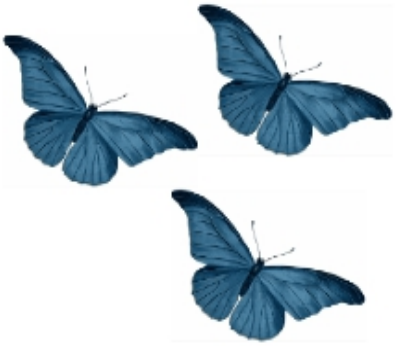

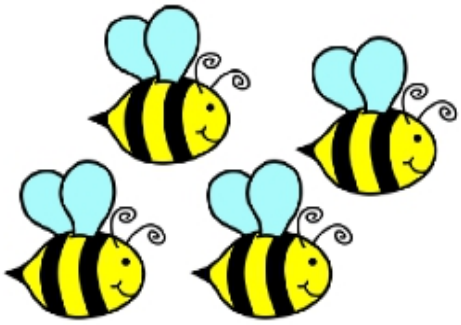

CIRCLE THE WHICH HAVE LESS OBJECTS.

6.

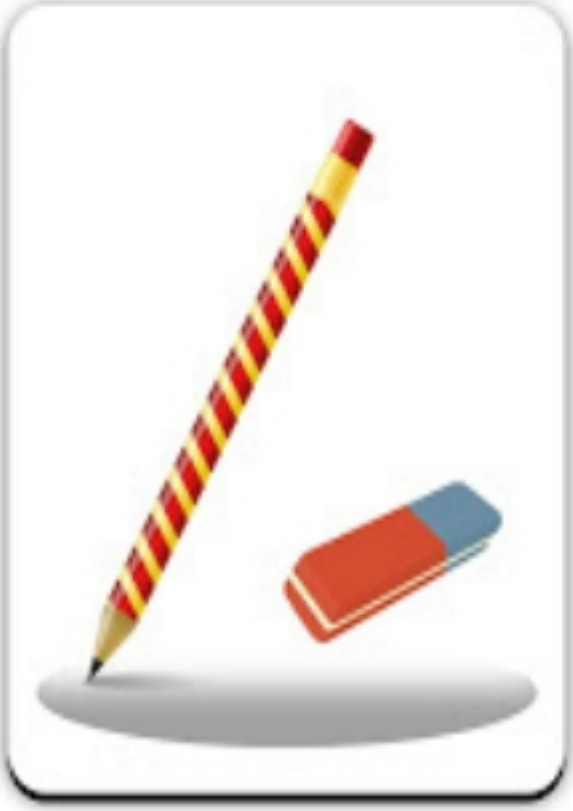

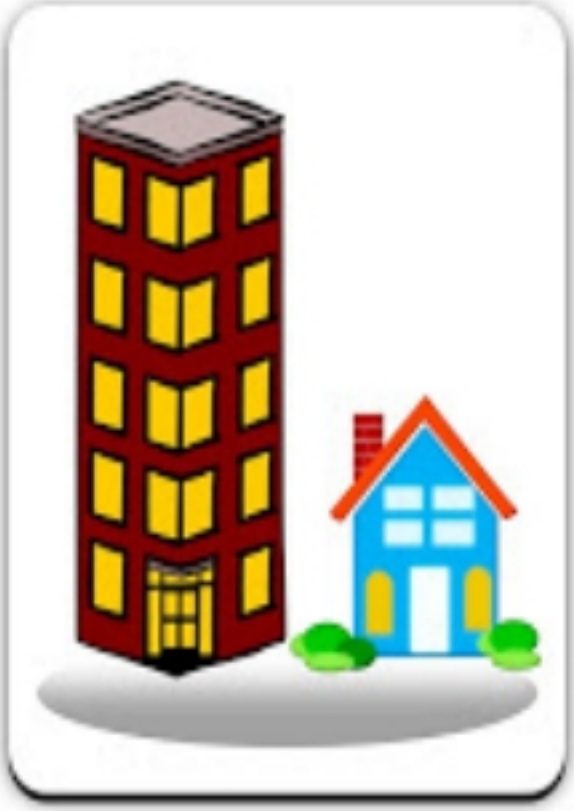

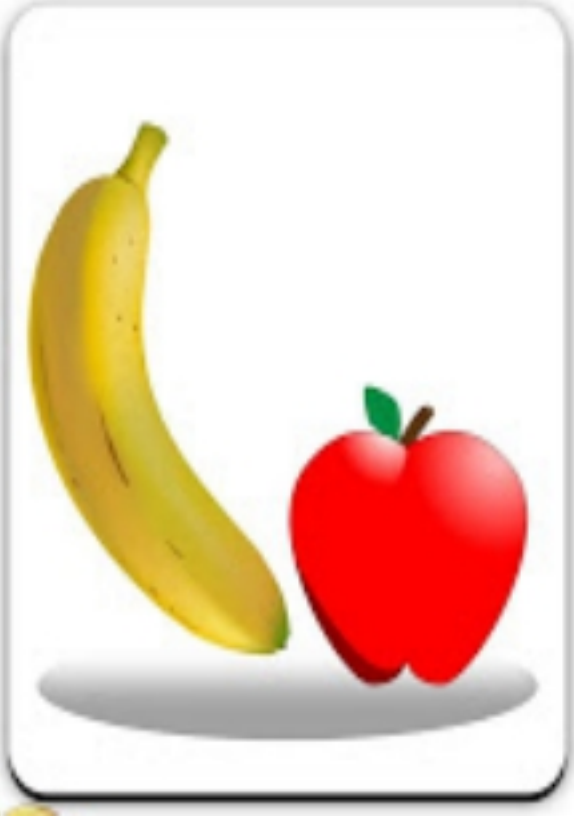

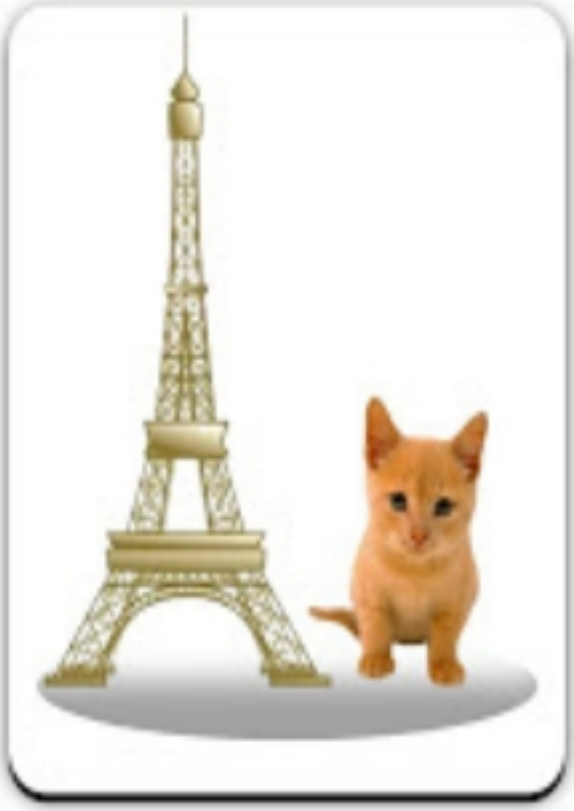

CIRCLE THE SMALL OBJECTS.

7 .

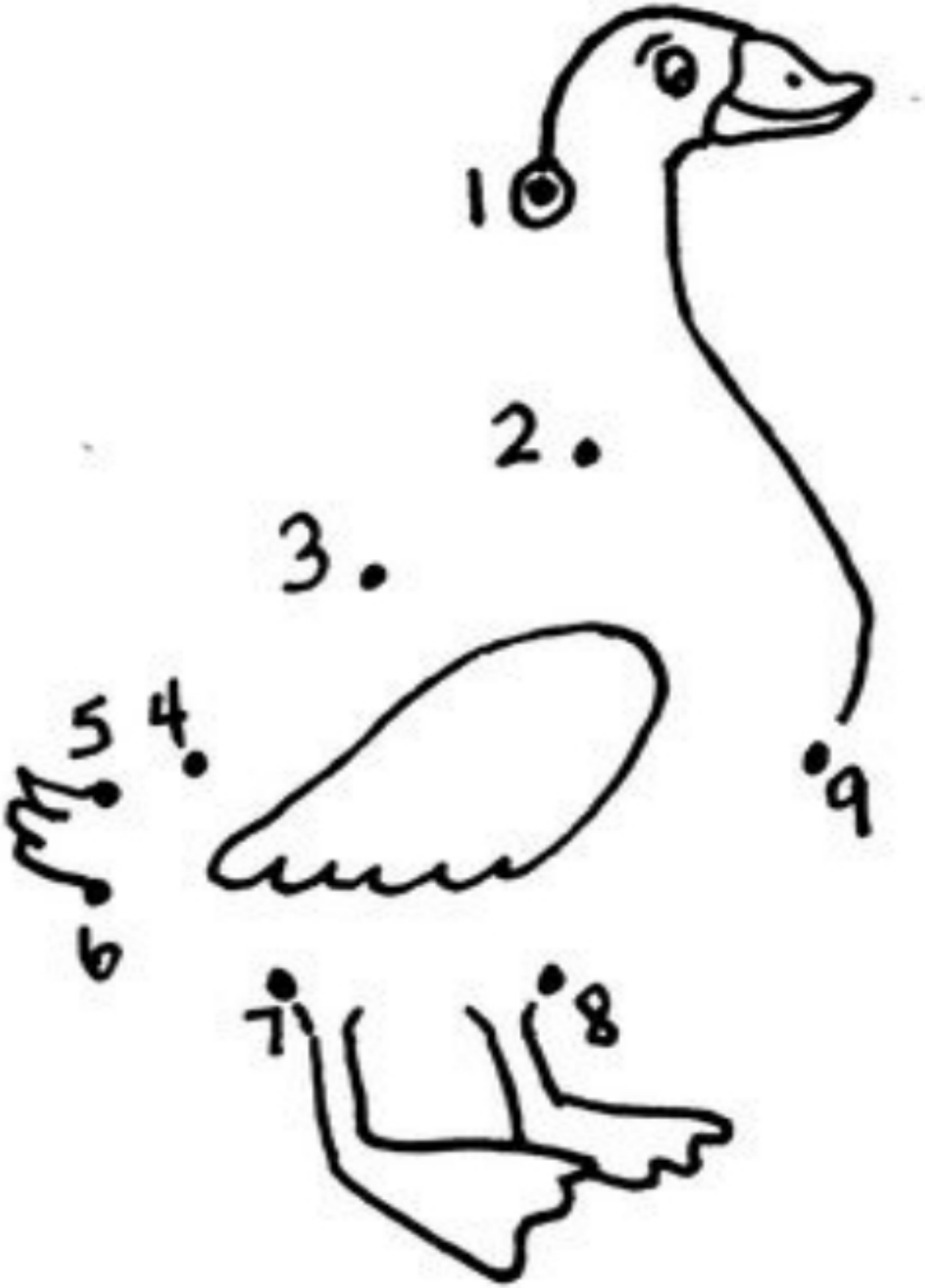

Join the dots and colour the picture.