पुणा International School
Shree Swaminarayan Gurukul, Zundal

PERIODIC ASSIGNMENT -1 2021 - 22	
Grade – Jr.KG	Subject- MATH
Syllabus - FROM TEXTBOOK	

Q. 1

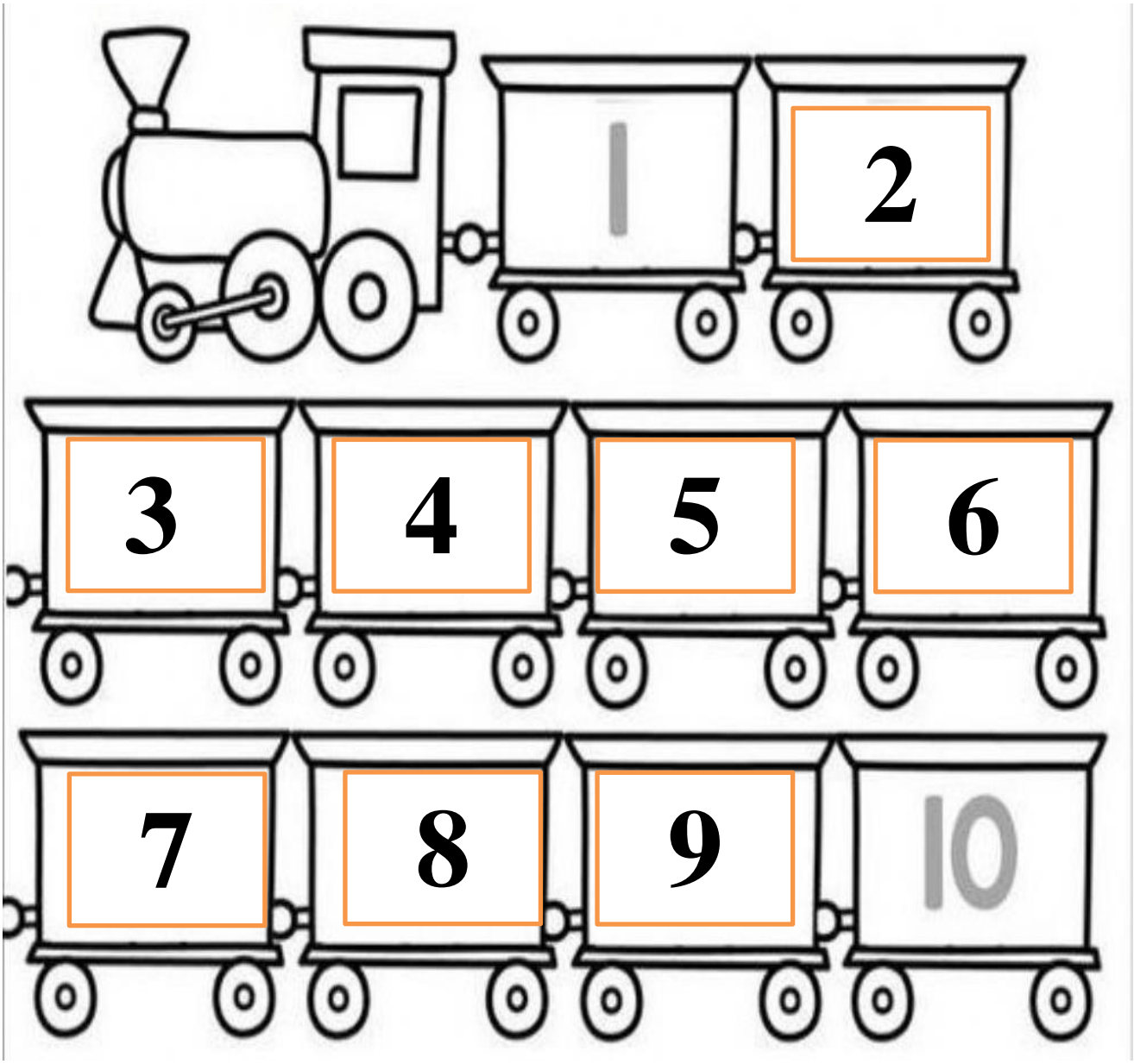

Write the missing numbers 1 to 10.

Q. 2

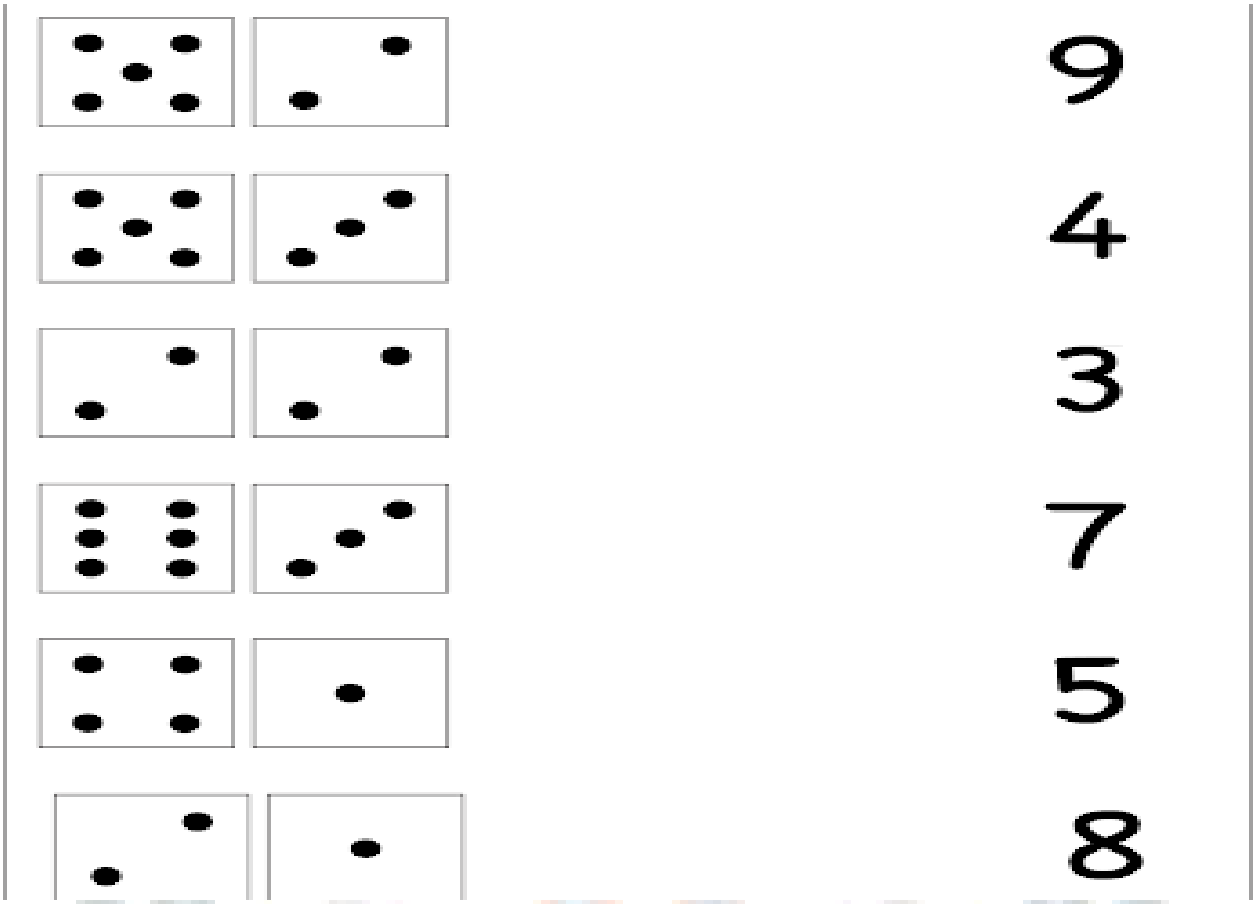

Count the dots and match with the correct number.

Q. 3 Write the number names 1 to 5.

1 – One			
2 – Two			
3 – Three			
4 – Four			
5 – Five			

Q. 4 Count and circle the correct number.

•	3	1	4	5
• • •	1	5	2	3
• • • •	4	0	1	5
• •	5	2	4	3
• • • • •	0	5	2	4
	1	3	2	0

Q. 5 Write the after number.

2	____	6	7
9	____	4	5
1	____	8	9
5	6	3	4

Q. 6

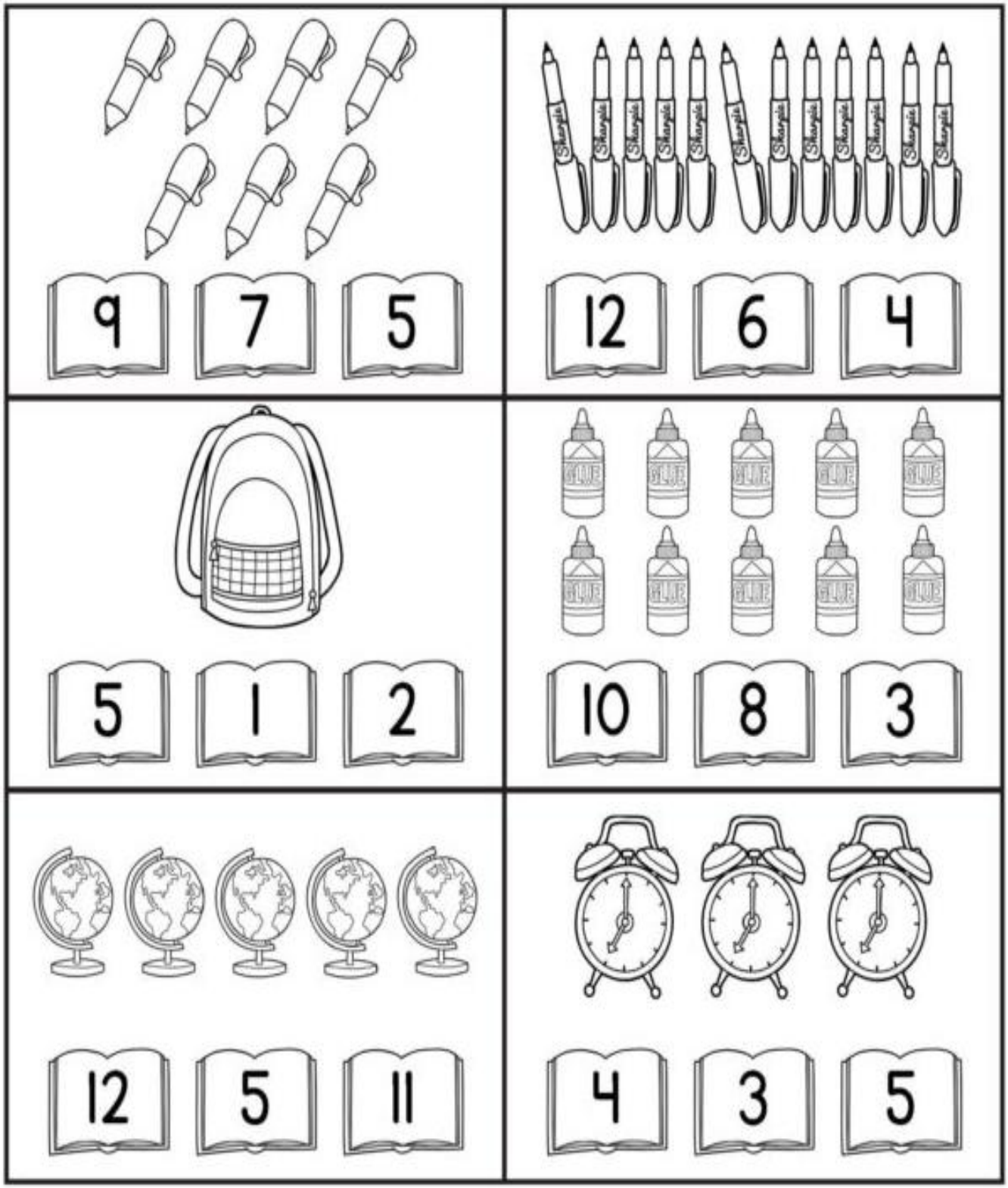

Count and circle the correct number.

Q. 7 Write the number counting 1 to 20.

1	11
2	12
3	13
4	14
5	15
6	16
7	17
8	18
9	19
10	20

1	
	20

Q. 8 Write the before and after numbers.

11	12	13
4	5	6
16	17	18
9	10	11
7	8	9

18	19	20
13	14	15
1	2	3
6	7	8
14	15	16

Q. 9 Write the between numbers.

11	12	13
2	3	4
4	5	6
14	15	16
16	17	18
5	6	7
9	10	11
12	13	14
8	9	10
6	7	8
18	19	20
15	16	17

https://worksheetswithfun.com

Q. 10

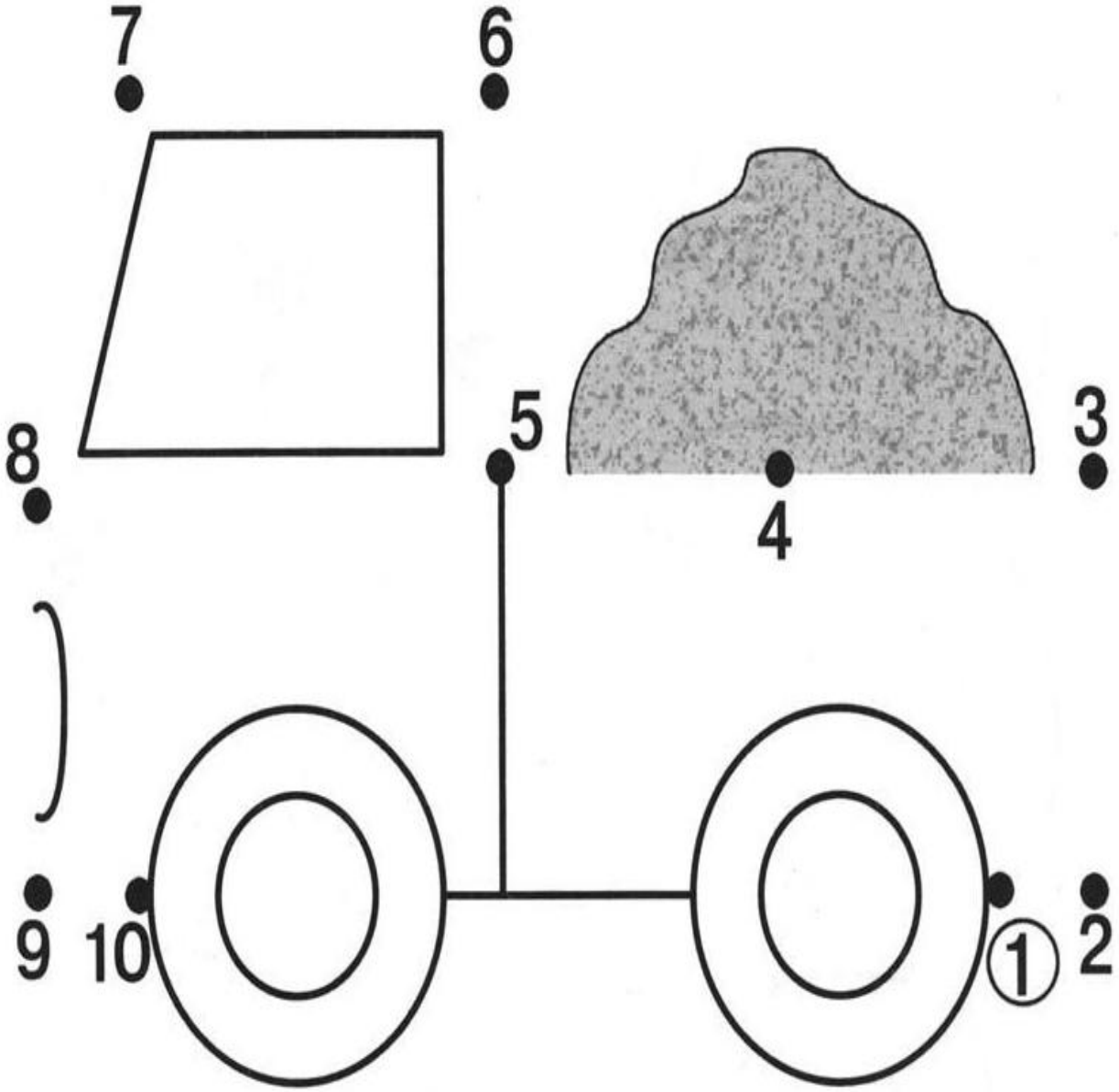

Join the dots and colour the picture.