पुणा International School
Shree Swaminarayan Gurukul, Zundal

PERIODIC ASSIGNMENT- I 2021-22	
GRADE – 1	SUB - MATH
SYLLABUS – Ch-1 ch-2 ch-3 From textbook	

Q1

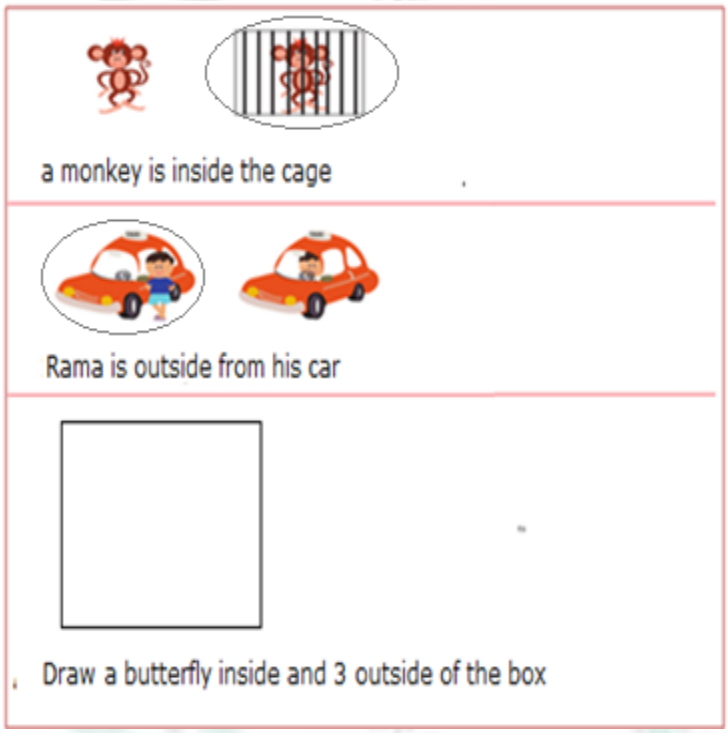

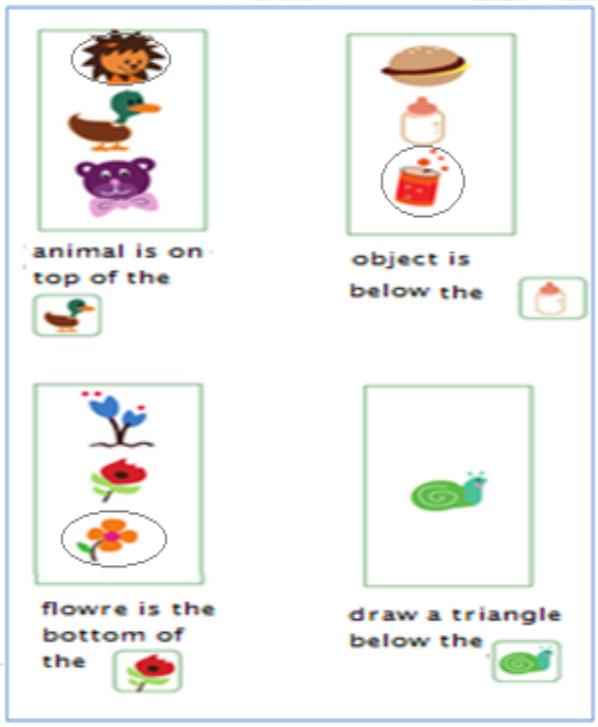

- Look at the below picture and circle around the correct answer.

Q.2 Identify the given shapes and write their name?

Shape	*Name*	*No. of sides*	*No. of corners*	*Draw the shape again*
	Circle	0	0	
	Oval	0	0	

	Rectangle	4	4	
	Square	4	4	
	Triangle	3	3	

Q.3

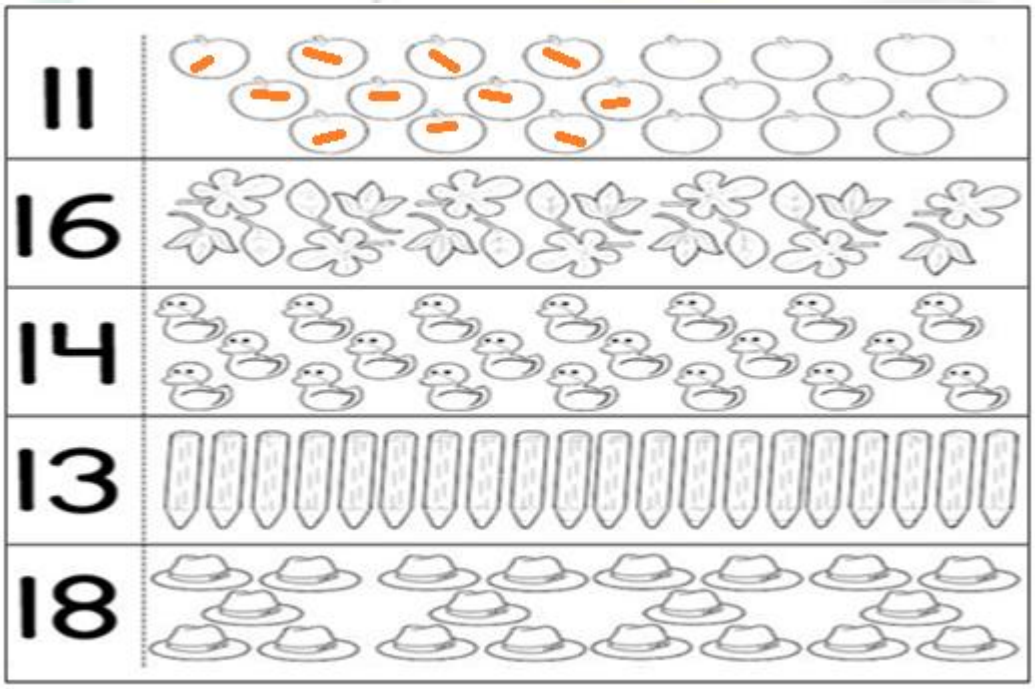

Count and colour the correct number of objects.

Q.4 Write the number in word .

a) 13 = __Thirteen_____

b) 30 = __Thirty_____

c) 20 = _____

d) 55 = _____

e) 68 = _____

f) 19 = _____

g) 97 = _____

h) 06 = _____

i) 48 = _____

Q .7

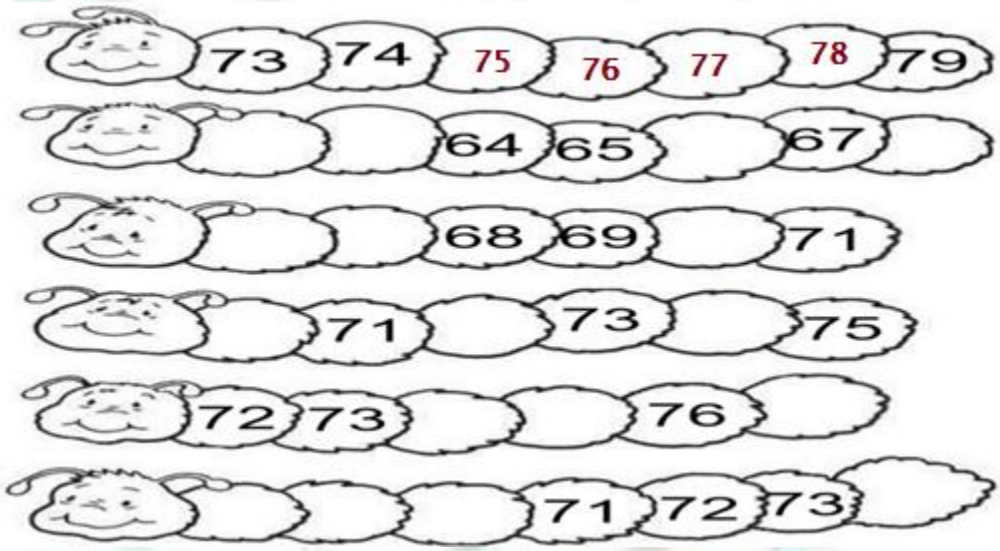

Find out the missing numbers .

Q.6 Find the before numbers .

17 18	28 29	23 24
____ 15	____ 25	____ 20
____ 26	____ 31	____ 13
____ 14	____ 12	____ 16
____ 28	____ 17	____ 19

Q.7

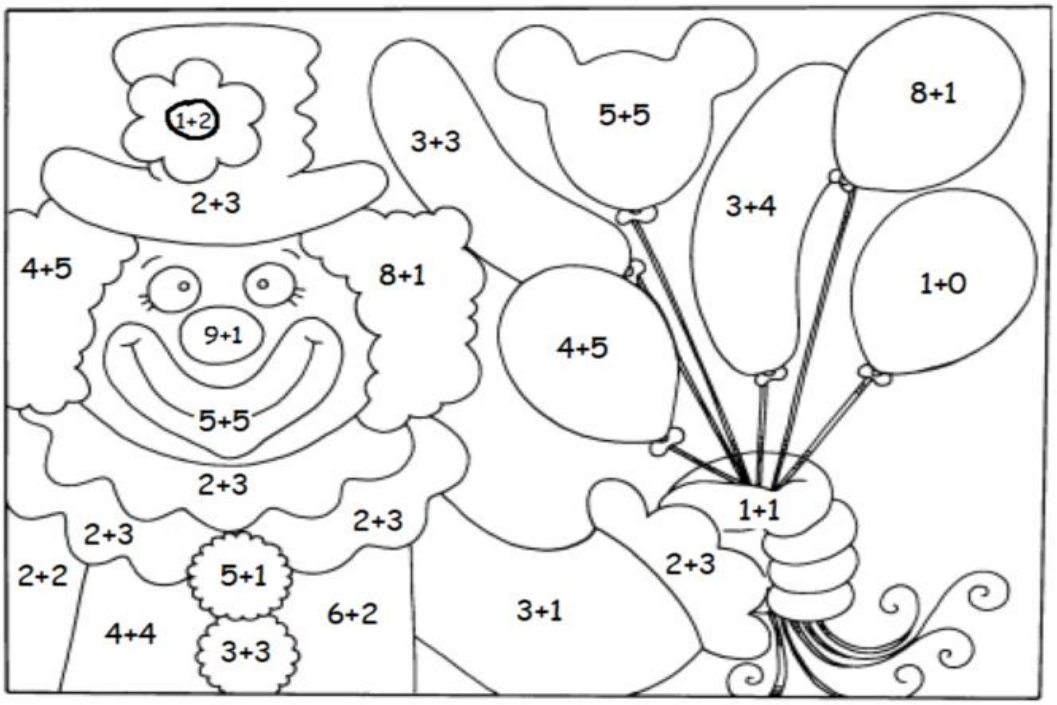

Add the numbers and colour the picture as given instuction.

Color Code

1	2	3	4	5	6	7	8	9	10
pink	white	black	brown	purple	green	blue	orange	yellow	red

Q.8

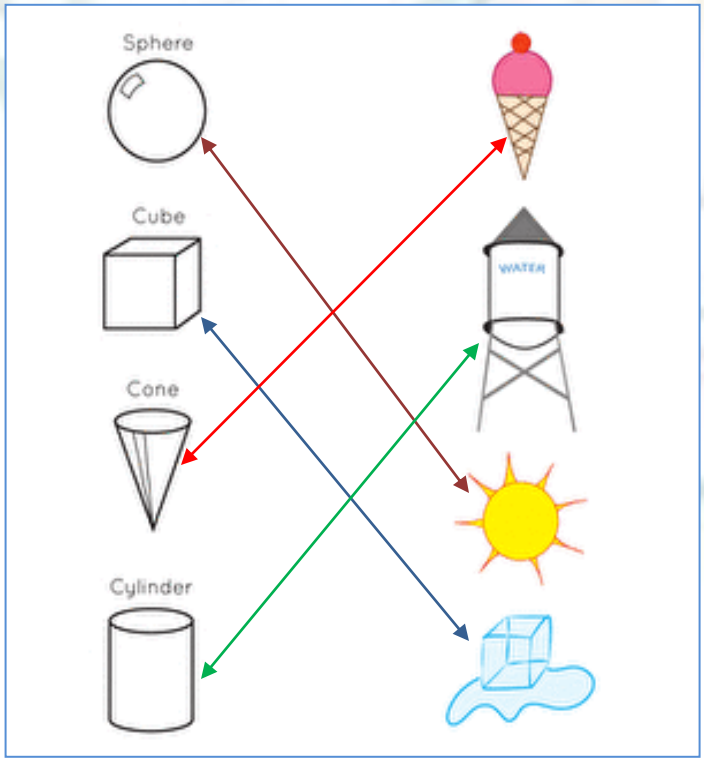

Identify the 3d shapes and match the followings.