पुणा International School

Shree Swaminarayan Gurukul, Zundal

PERIODIC ASSESSMENT - 3 2021-22					
Student's Name					
Date		**Grade**	**Sr.KG**	**Roll No.**	
Subject	**MATH**	**Marks**	**25**	**Teacher's Sign**	

General Instruction –

Read the paper carefully and attempt all the questions

Q . 1

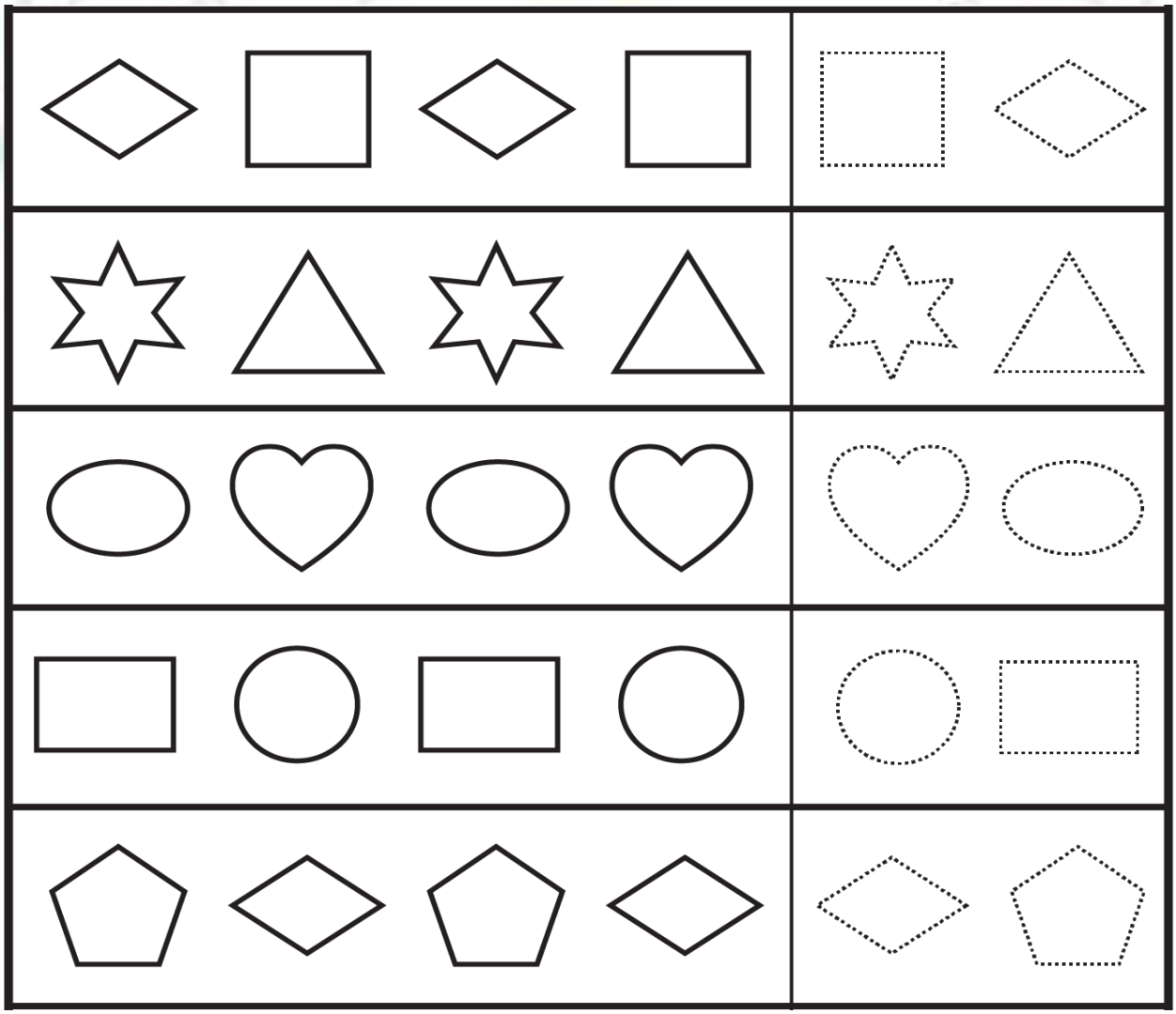

Complete the given pattern. (5 marks)

Q. 2

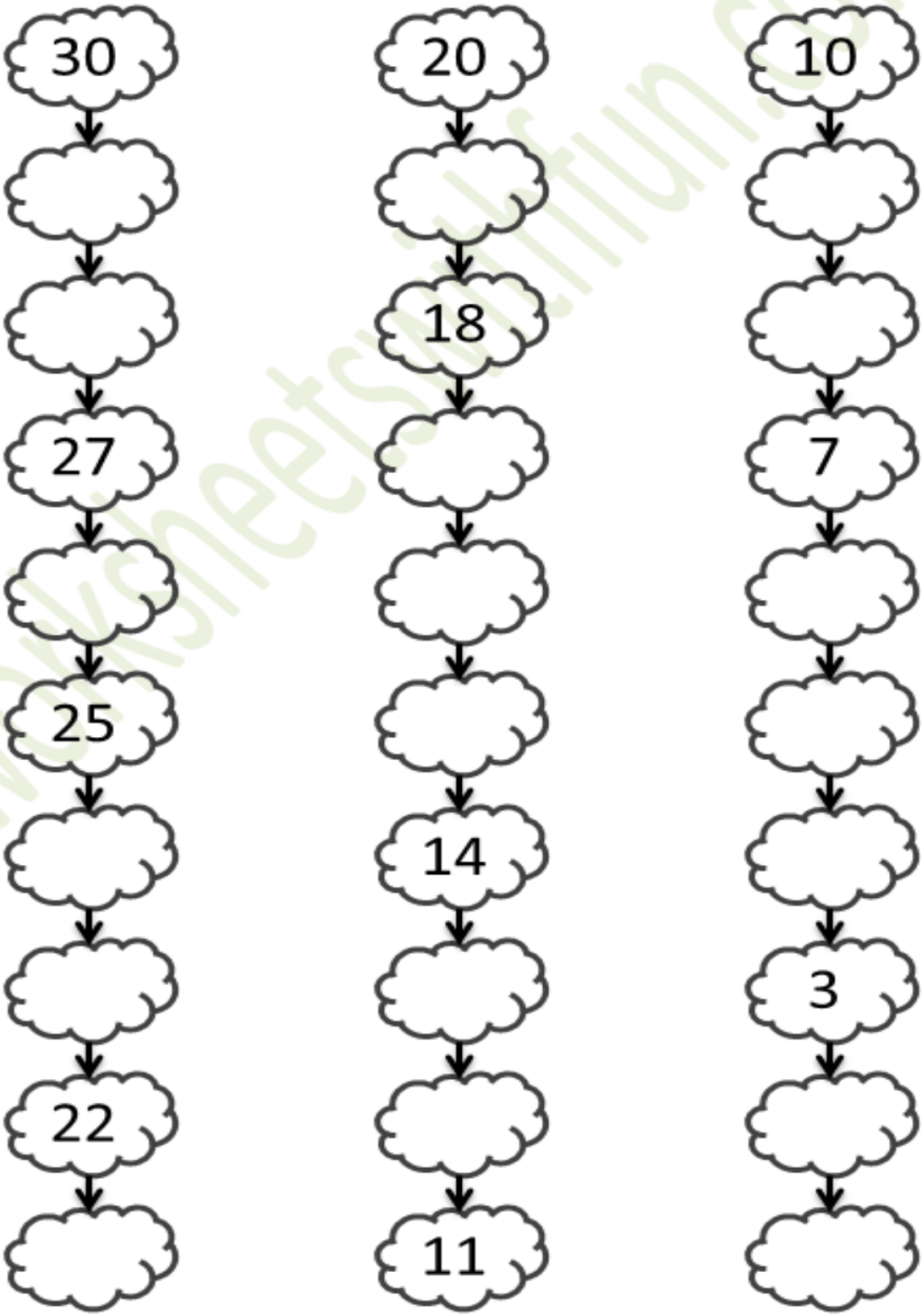

Backward counting 30 to 1 **(10 marks)**

Q .3 Write the shapes name and colour it. **(10 marks)**

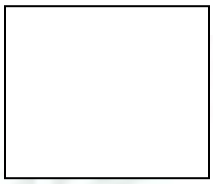

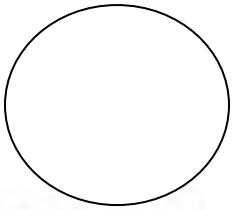

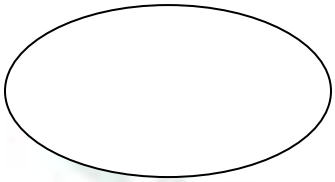

_____ _____ _____

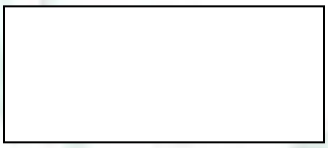

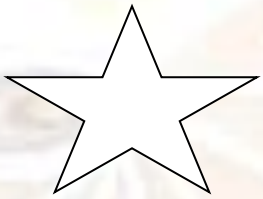

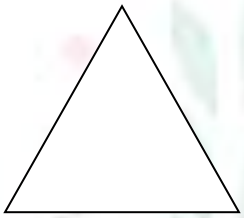

_____ _____ _____