पुणा International School

Shree Swaminarayan Gurukul, Zundal

SUMMATIVE ASSESSMENT – 1 2021 -22					
Student's Name					
Date		**Grade**	**Nursery**	**Roll No.**	
Subject	**Maths**	**Marks**	**60**	**Teacher's Sign**	

Q.1

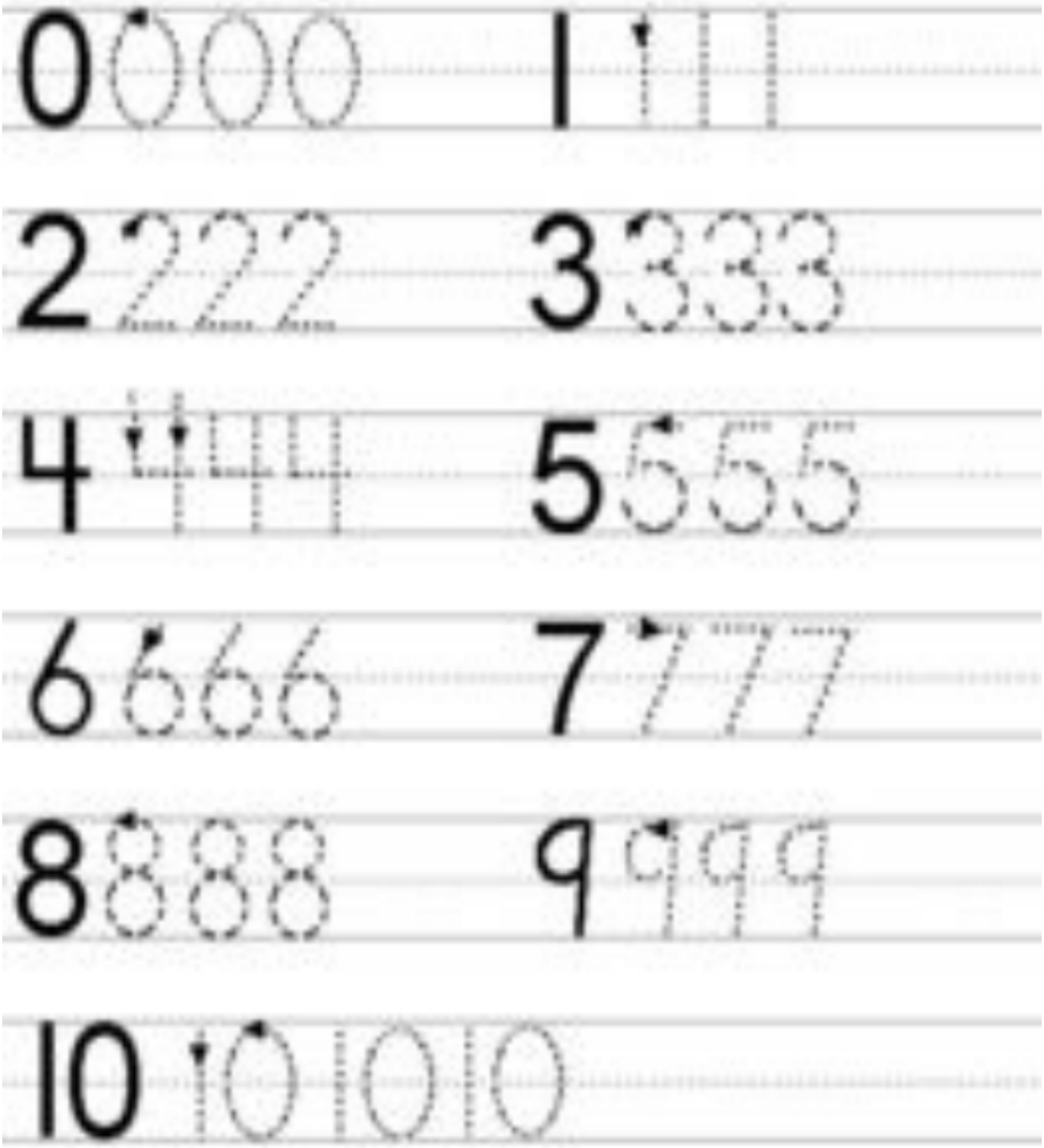

Trace the Number 0 to 10. [10 Marks]

Q.2 count and math the numbers with picture. [10 Marks]

3	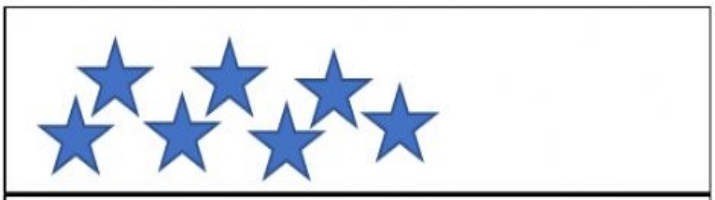
5	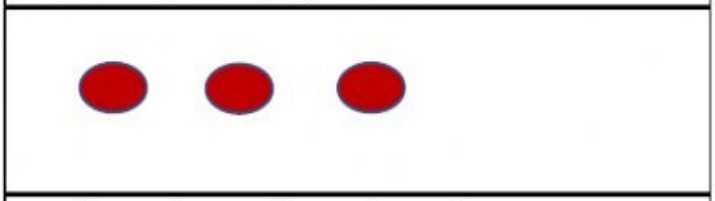
8	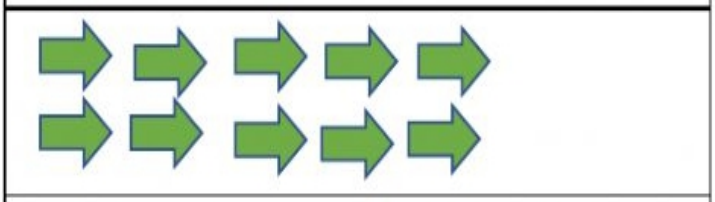
7	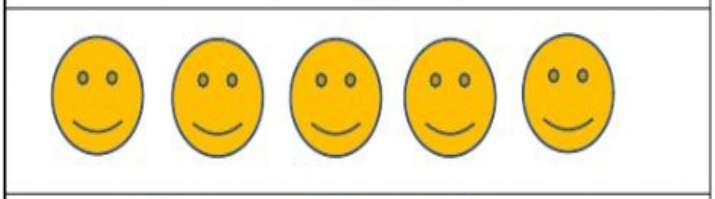
1	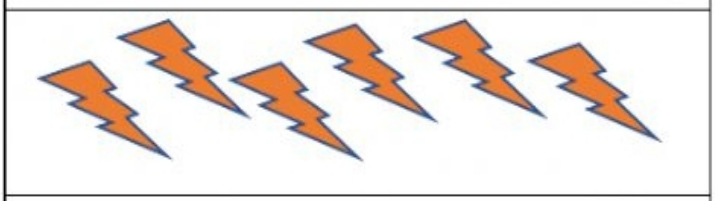
6	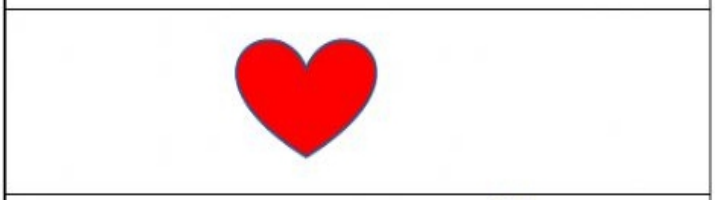
9	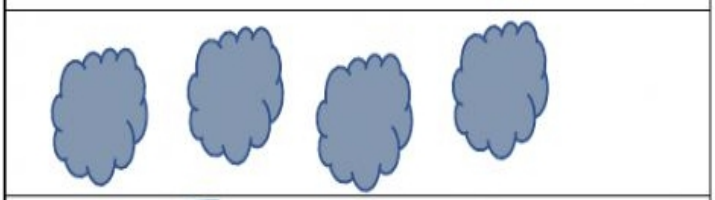
2	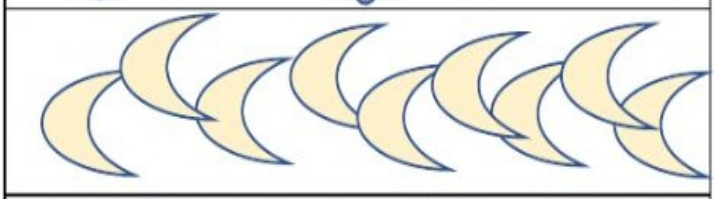
10	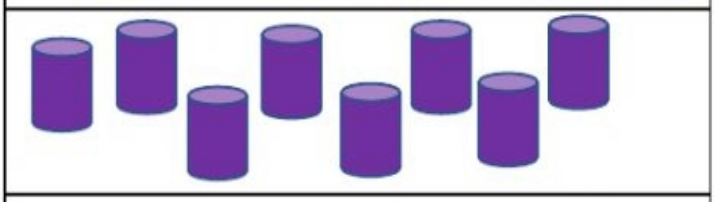
4	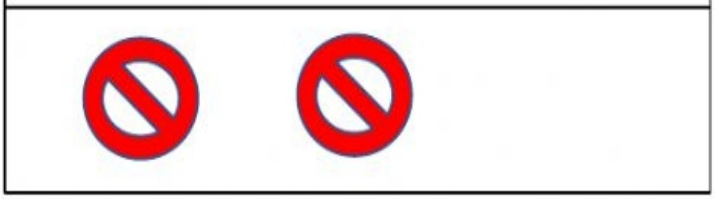

Q.3

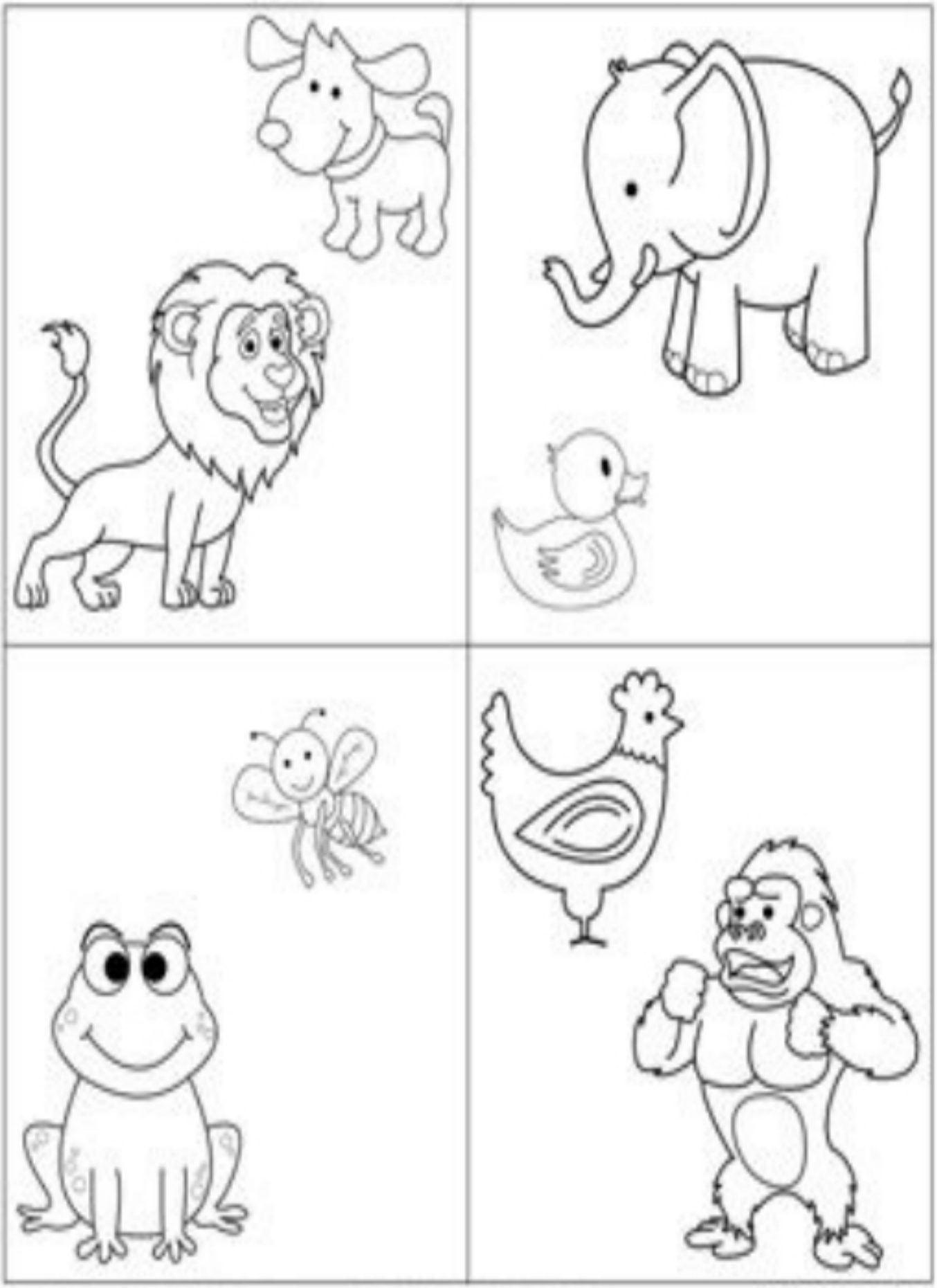

Colour the big picture. [10 Marks]

Q.4

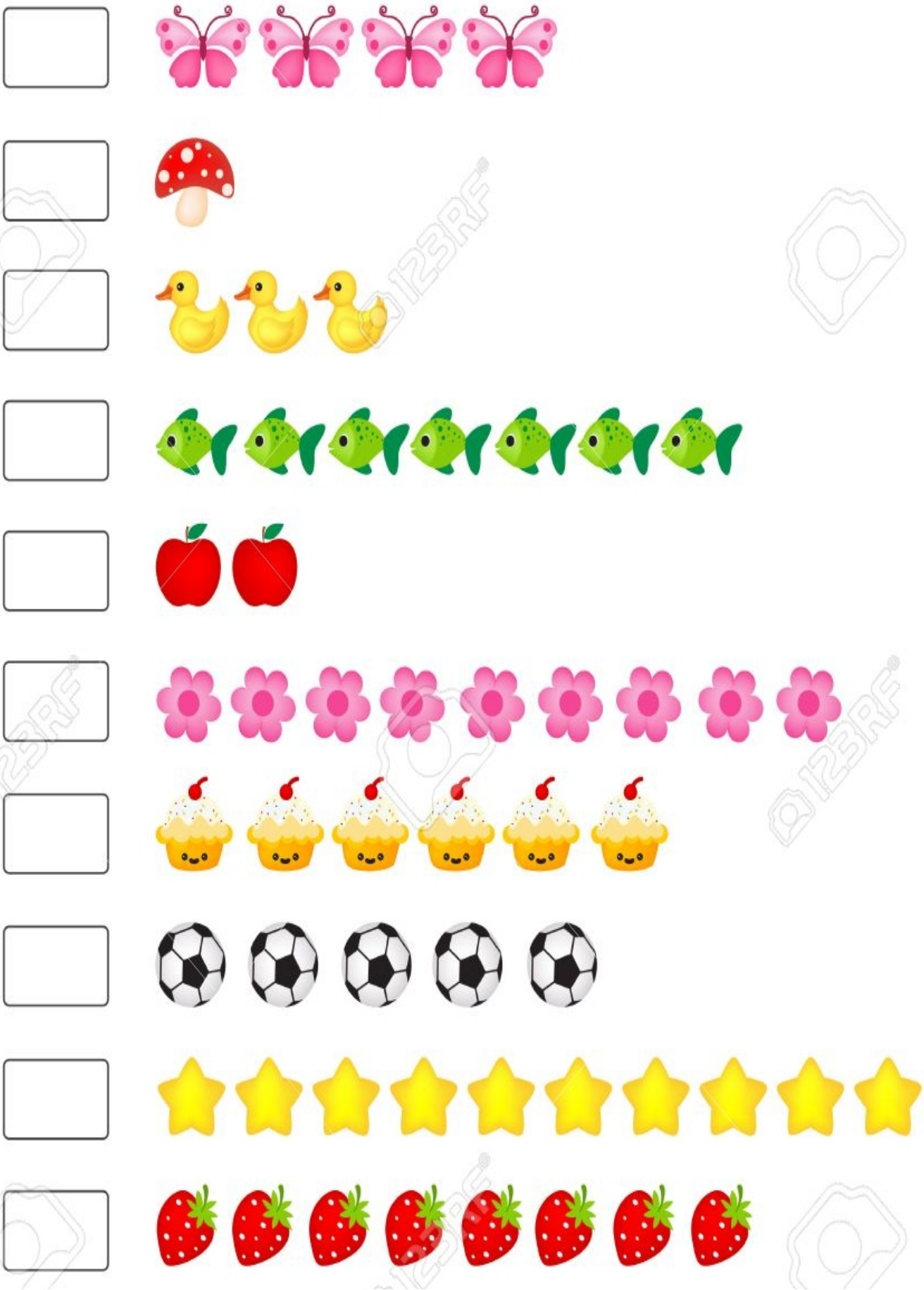

Count and write the number in box. [10 Marks]

Q.5

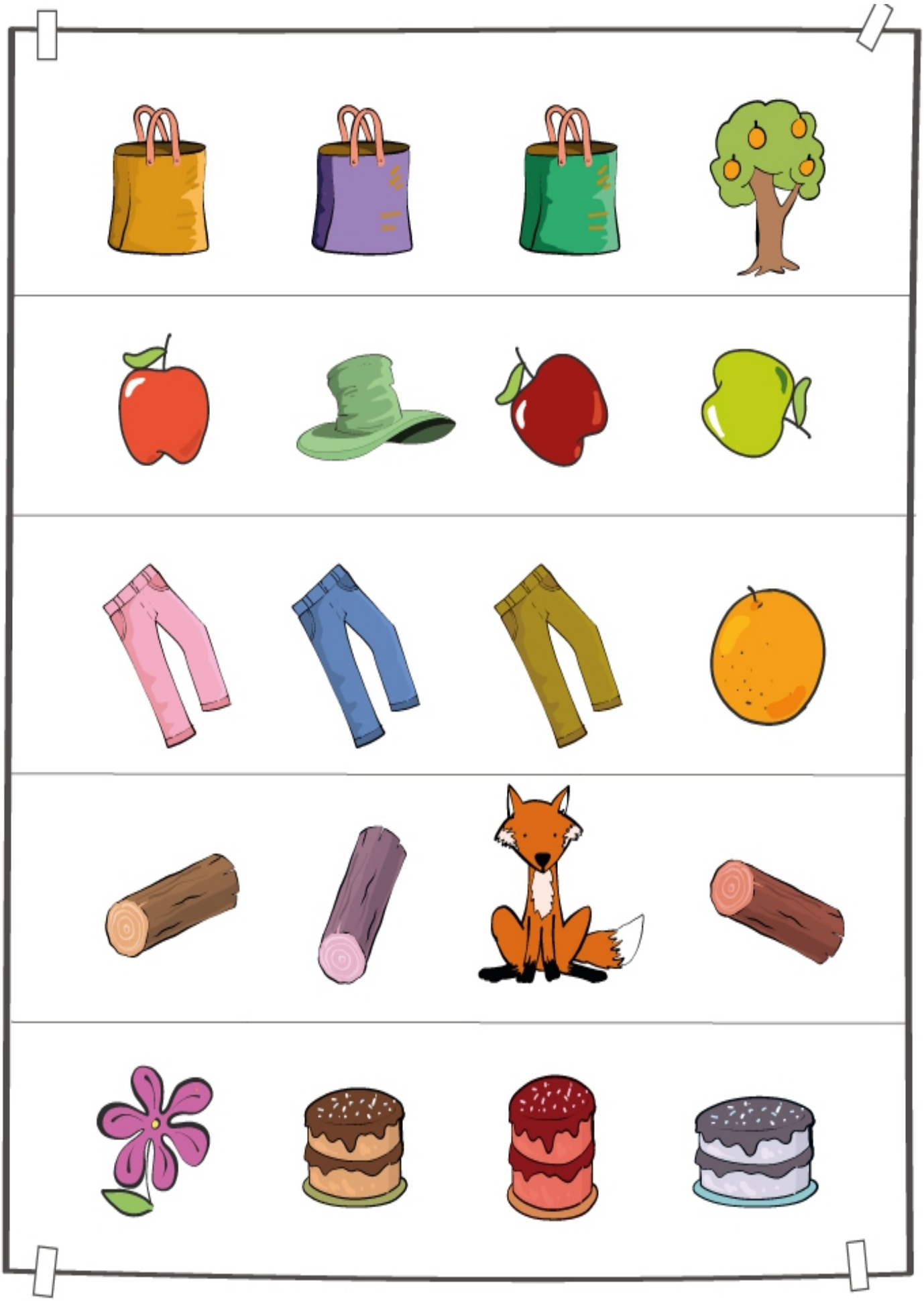

Circle the Different item each group. [10 Marks]

Q.6

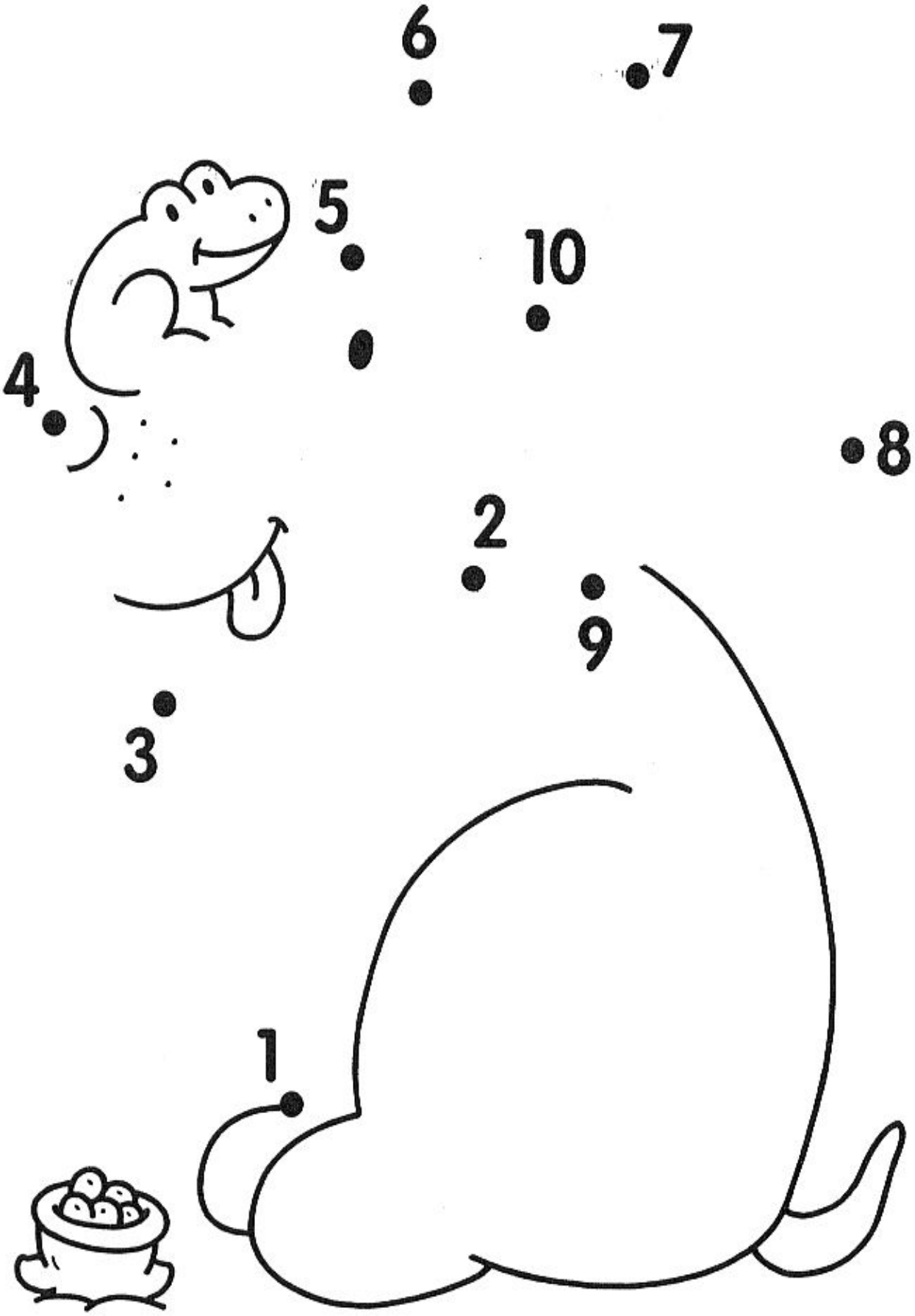

join the dot and colour the picture. [10 Marks]