पुणा International School
Shree Swaminarayan Gurukul, Zundal

SUMMATIVE ASSIGNMENT -2 2021 22	
Grade – NURSERY	Subject- MATHS

1. Write numbers from 1 to 20

1	2	3	4	5	6	7	8	9	10
11	12	13	14	15	16	17	18	19	20

1	2	3	4	5	6	7	8	9	10
11	12	13	14	15	16	17	18	19	20

1	2	3	4	5	6	7	8	9	10
11	12	13	14	15	16	17	18	19	20

2.

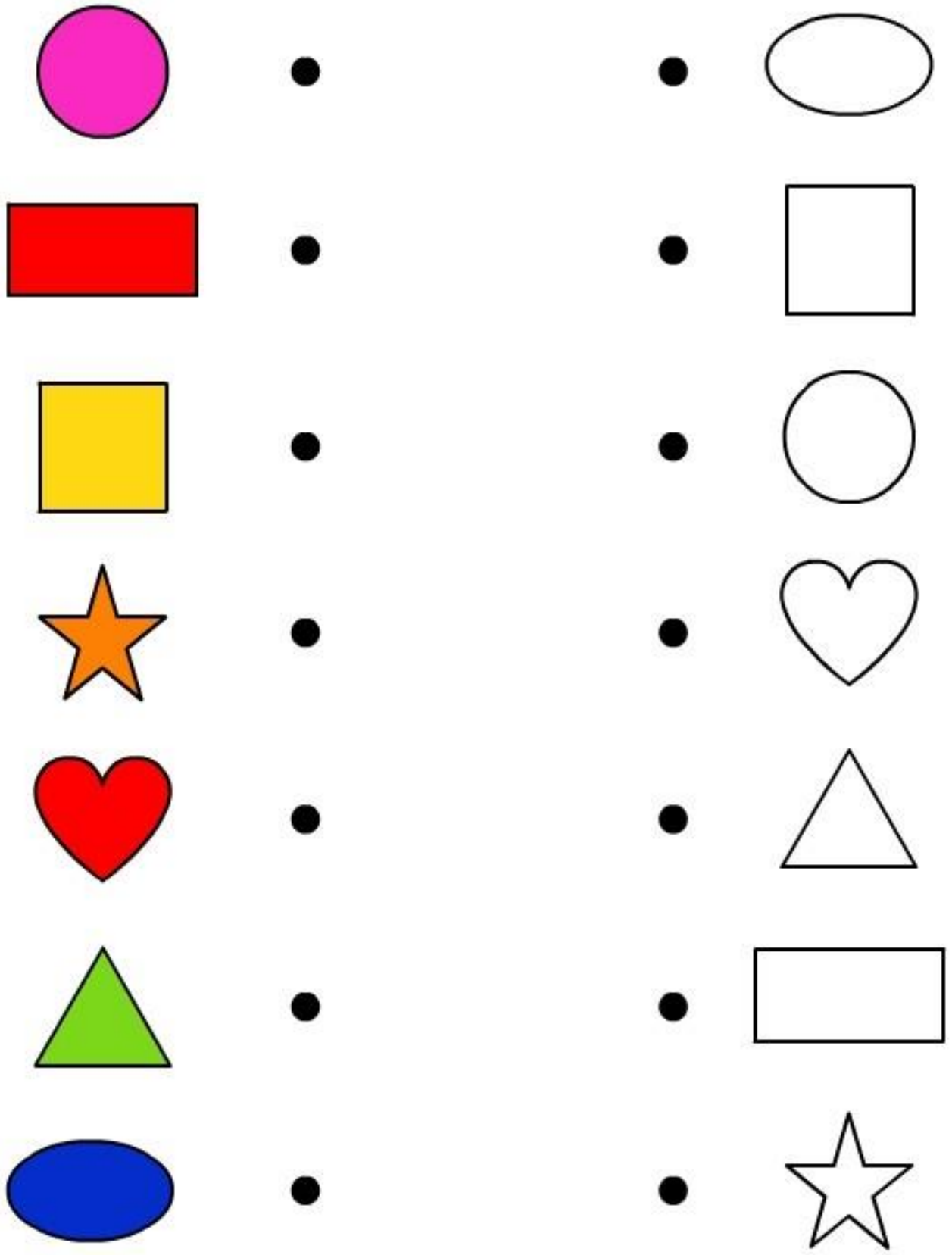

Draw a line from each shape on the left to the matching shape on the right side of the page.

3. Count the number of animals in each box and write the total number inside the square box.

4. Write before, after and between.

Before	Between	After
◯ ← 3	1 ◯ 3	5 → ◯
◯ ← 6	6 ◯ 8	9 → ◯
◯ ← 2	8 ◯ 10	7 → ◯
◯ ← 8	3 ◯ 5	2 → ◯
◯ ← 10	7 ◯ 9	8 → ◯
◯ ← 5	4 ◯ 6	1 → ◯

5.

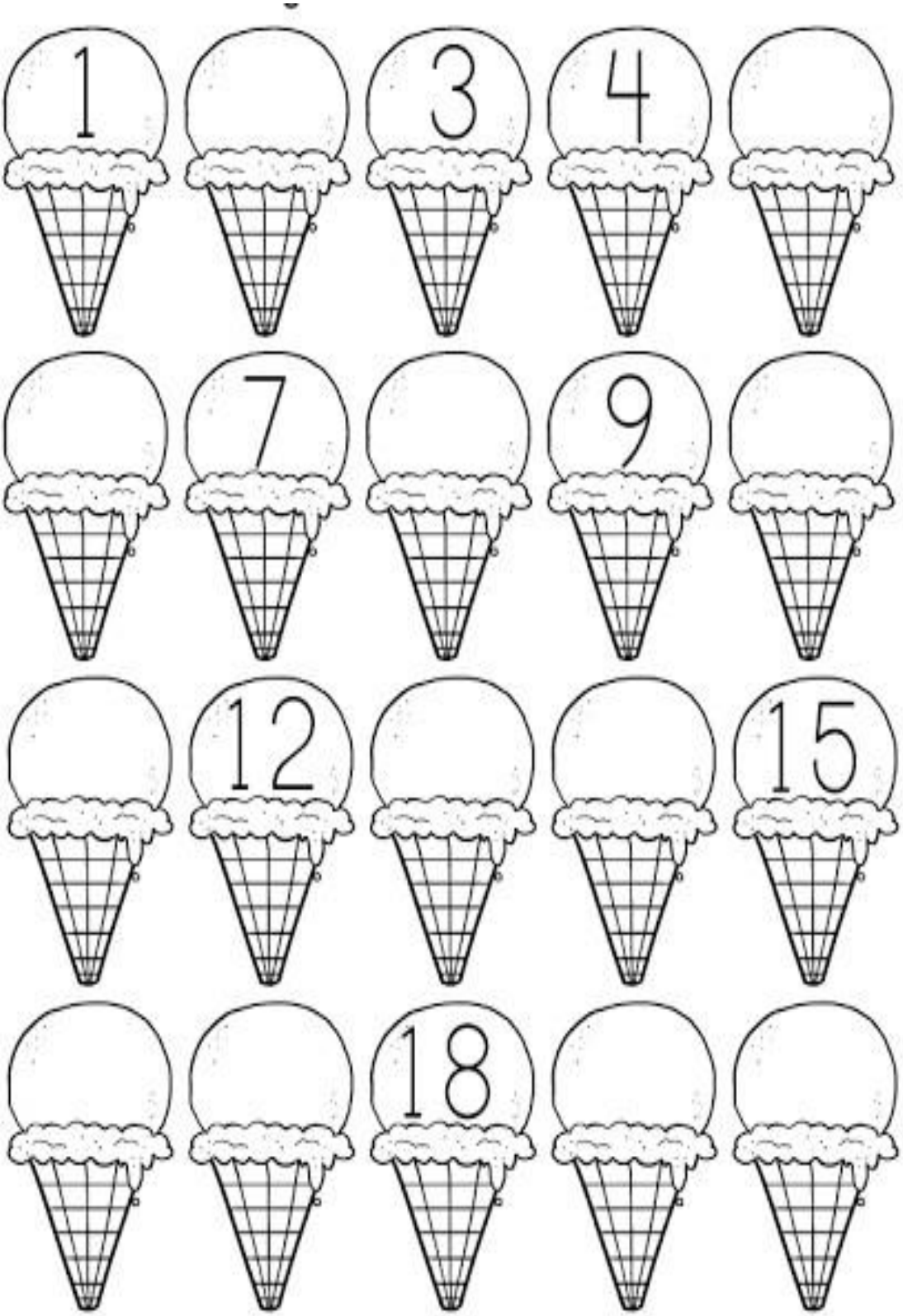

Write the missing numbers