पुणा International School
Shree Swaminarayan Gurukul, Zundal

S.A-1 ASSESSMENT ASSIGNMENT -I 2021-22	
Grade – II	**Subject- Computer**
Syllabus – CH-1,2 and 3 From TEXTBOOK	

Q1. Choose the correct answer.

1. Doctors use computers to carry out tests

   a. in banks b. **in hospitals** c. in the office

2. We use computers to

   a**. watch movies** b. eat food c. walk in a park

3. We can use computers to book tickets

   a. in hospitals b. **at airports** c. at bank

4. This is a circular device.

   a. keyboard b. mouse c. **CD**

5. This supplies electricity to a computer.

   a. CD b. microphone c. **UPS**

6. This is not a part of a computer.

   a. mouse b. **piano** c. monitor

7. How many parts make up a computer.

   a. two b. three c**. four**

8. This device is used to record sound.

   a. speaker b. CPU c. **microphone**

9. We use _____ to give input to a computer.

   a**. keyboard** b. cpu c. monitor

10. The output of 20 +20 will be

   a.30 b. **40** c. 50

Q2. Write true or false.

1. We can do homework with the help of a computer. [T]

2. A computer can bake a cake. [F]

3. We can use a computer to watch movies. [T]

4. The sound produced by speakers can be heard by everyone. [T]

5. A DVD can hold more contents than a CD. [T]

6. A monitor gives input to a computer. [F]

7. In I-P-O cycle, p stands for process. [T]

8. The CPU processes the input. [T]

9. A monitor shows the output. [T]

10. We can store games and music in CDs [T]

Q3. Fill in the blanks.

[CD, input, icons, round, monitor, CPU, microphone, pictures, headphones, computer,]

1. We can draw **picture** on a computer.
2. We use speakers and **headphone** to listen to sound from a computer.
3. A **headphone** can hold more contents than a CD.
4. The **monitor** shows the output.
5. We can play games on a **computer**.
6. The **CPU** works like brain.
7. CDs and DVDs are **round** disks.
8. We use a **microphone** to record sound.
9. The CPU processes the **input**.
10. The small pictures on the desktop are called **icons**.

4.

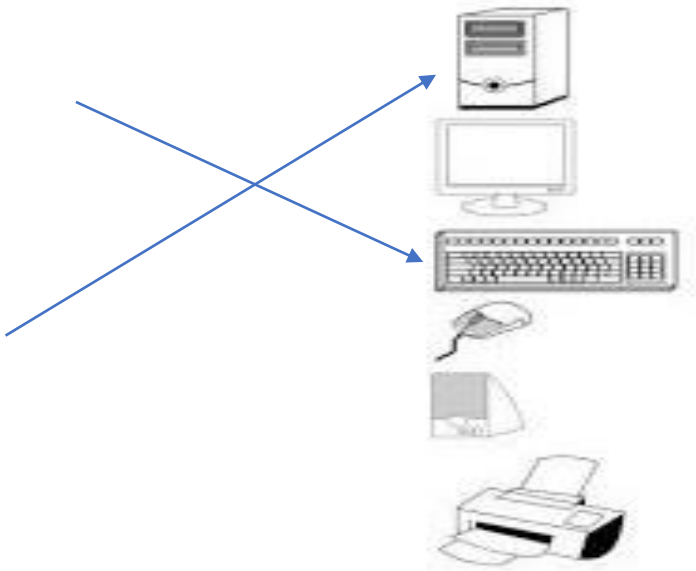

Match the following.

Keyboard

Printer

Speakers

CPU

Mouse

Monitor

Q5. Match the following.

1. a round device	a. keyboard
2.to give input	b. speaker
3. to listen to sound	c. DVD
4.that shows output	d. microphone
5. to record sound	e. CPU
6. process the input	f. monitor

Q.6 Write the missing letter.

1.

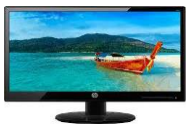

M **O** N **I** T **O** R

2.

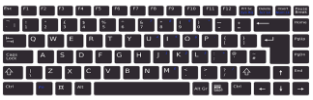

K **E** Y **B** O **A** R **D**

3.

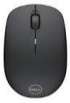

M **O** U **S** E

4.

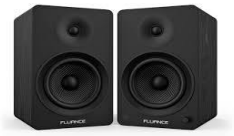

S **P** E **A** K **E** R

5.

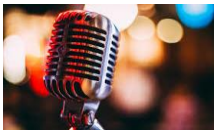

M **I** C **R** O **P** H **O** N **E**

Q.6 **Name the device Simran should use for each task. Choose words from the box.**

monitor	**CD**	**microphone**	**headphones**

1.

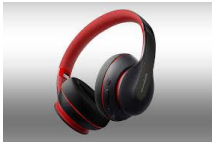

Listen to songs **headphones**

2.

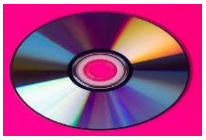

Store photographs **C.D.**

3.

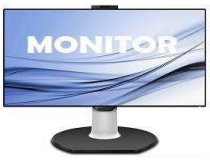

Watch movies **Monitor**

4.

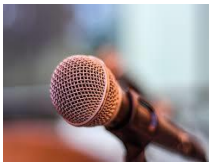

Record a poem **Microphone**

Q6. Write the steps to start a computer.

Step 1 _____

Step 2 _____

Step 3 _____

Step 4 _____

Step 5

_____

Q7.

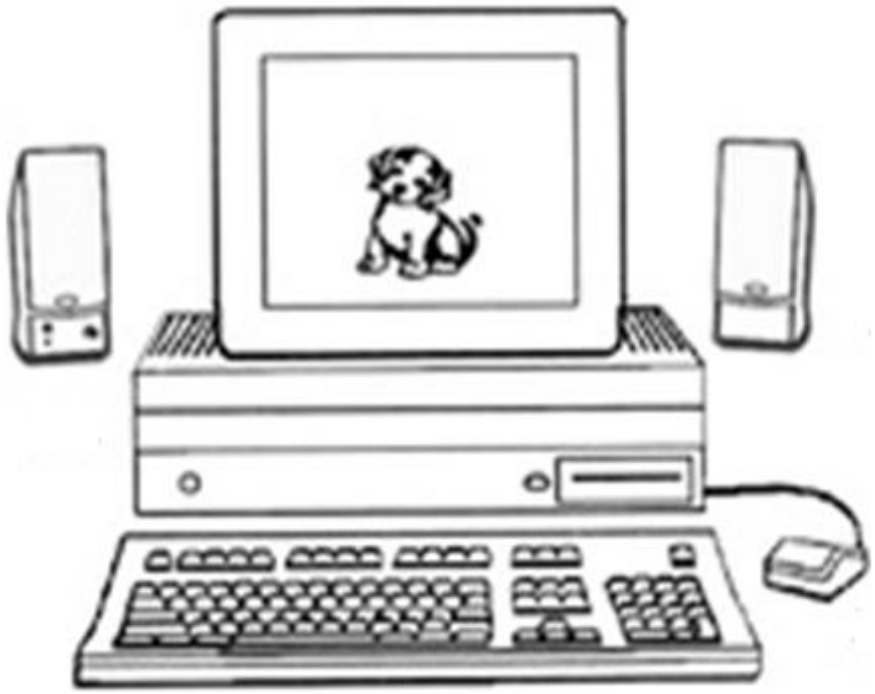

Colour picture as follows.

[monitor - green, CPU – red, Key board – yellow, mouse – orange, speakers – blue]

Q8. Answer the following questions.

1. Name the device used to store games and music ?

A:_____

2. What is UPS used for ?

A:_____

3. In an I-P-O cycle, what do I,P and O stand for?

A:_____

4. What will be the output of 20 +10 ?

A:_____

Q.8

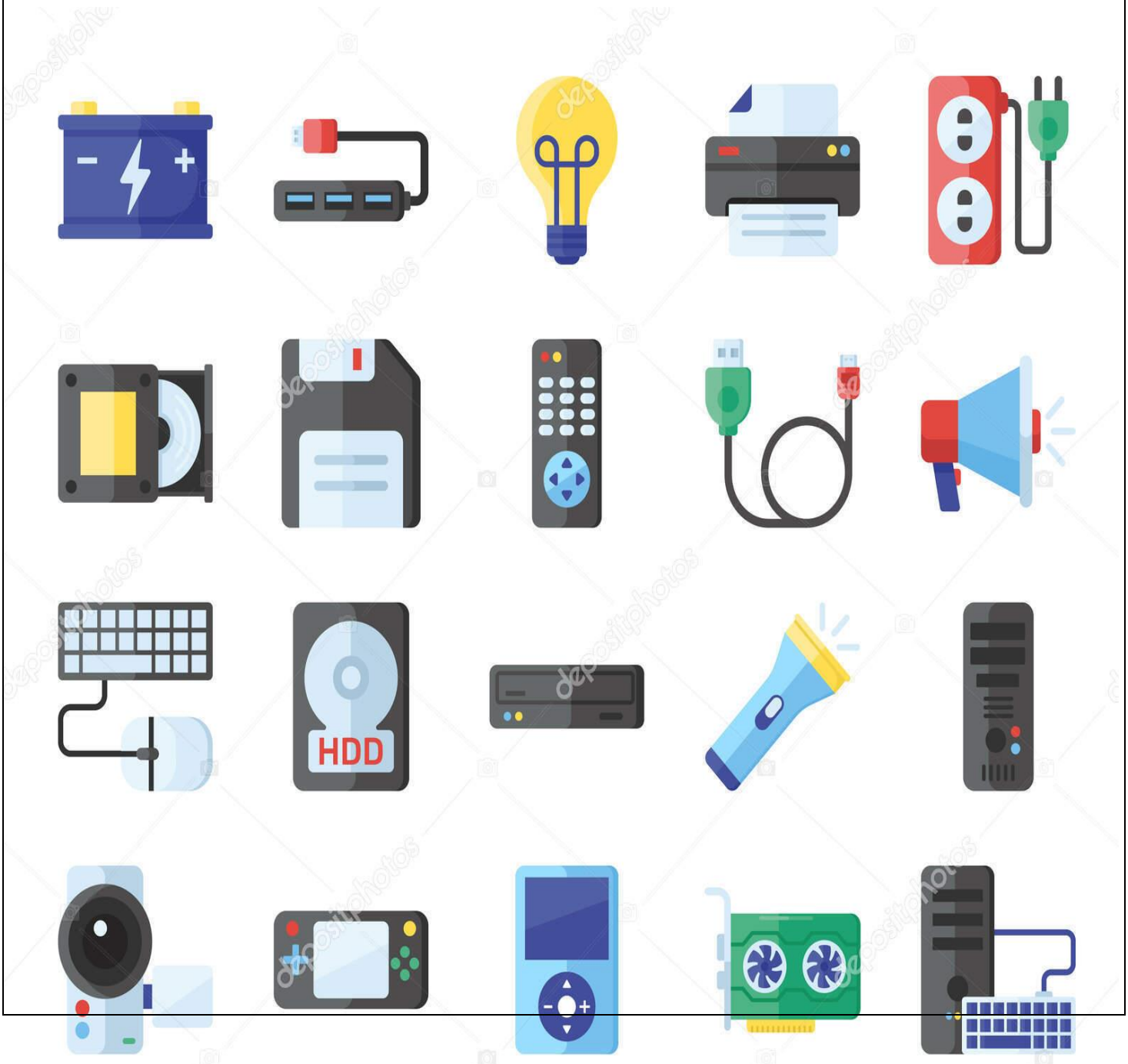

Find and circle different computer parts of devices.