पुणना International School
Shree Swaminarayan Gurukul, Zundal

Grade – Sr.KG Math Specimen copy Year 22-23

INDEX

Sr. No.	Month	Topic	Sign
1	September	Number name 1 -50	
2		Ascending and Descending numbers	
3	October	Pattern	
4		Number name 61 -80	
5	November	Shapes	
6		Backward count 50 -1	
7		Table of 3 and 4	
8		Number name 81 -100	
9	December	Skip count by 2	
10		Skip count by 5	
11	January	Tens and Ones	
12		Subtraction	
13		Time	
14	February	Money	

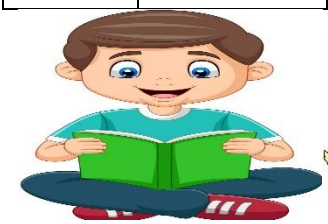

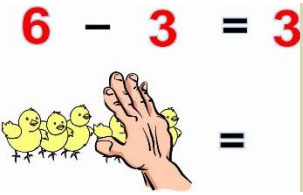

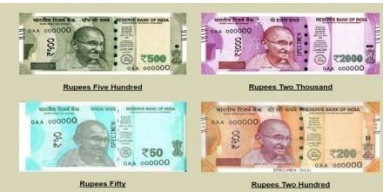

Write the number names (1 – 50)

1		26	
2		27	
3		28	
4		29	
5		30	
6		31	
7		32	
8		33	
9		34	
10		35	
11		36	
12		37	
13		38	
14		39	
15		40	
16		41	
17		42	
18		43	
19		44	
20		45	
21		46	
22		47	
23		48	
24		49	
25		50	

Ascending and Descending Order

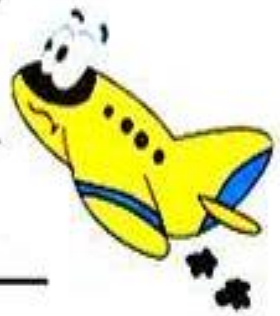

Arrange the numbers in ascending order.

22 to 26 : 22, 23, 24, 25, 26.

38 to 43 : _____

20 to 28 : _____

16 to 26 : _____

44 to 50 : _____

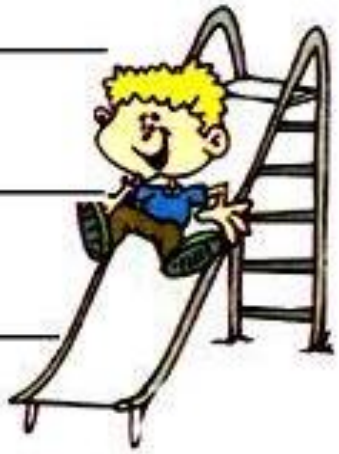

Arrange the numbers in descending order.

25 to 21 : 25, 24, 23, 22, 21.

48 to 42 : _____

36 to 31 : _____

20 to 16 : _____

33 to 28 : _____

Patterns

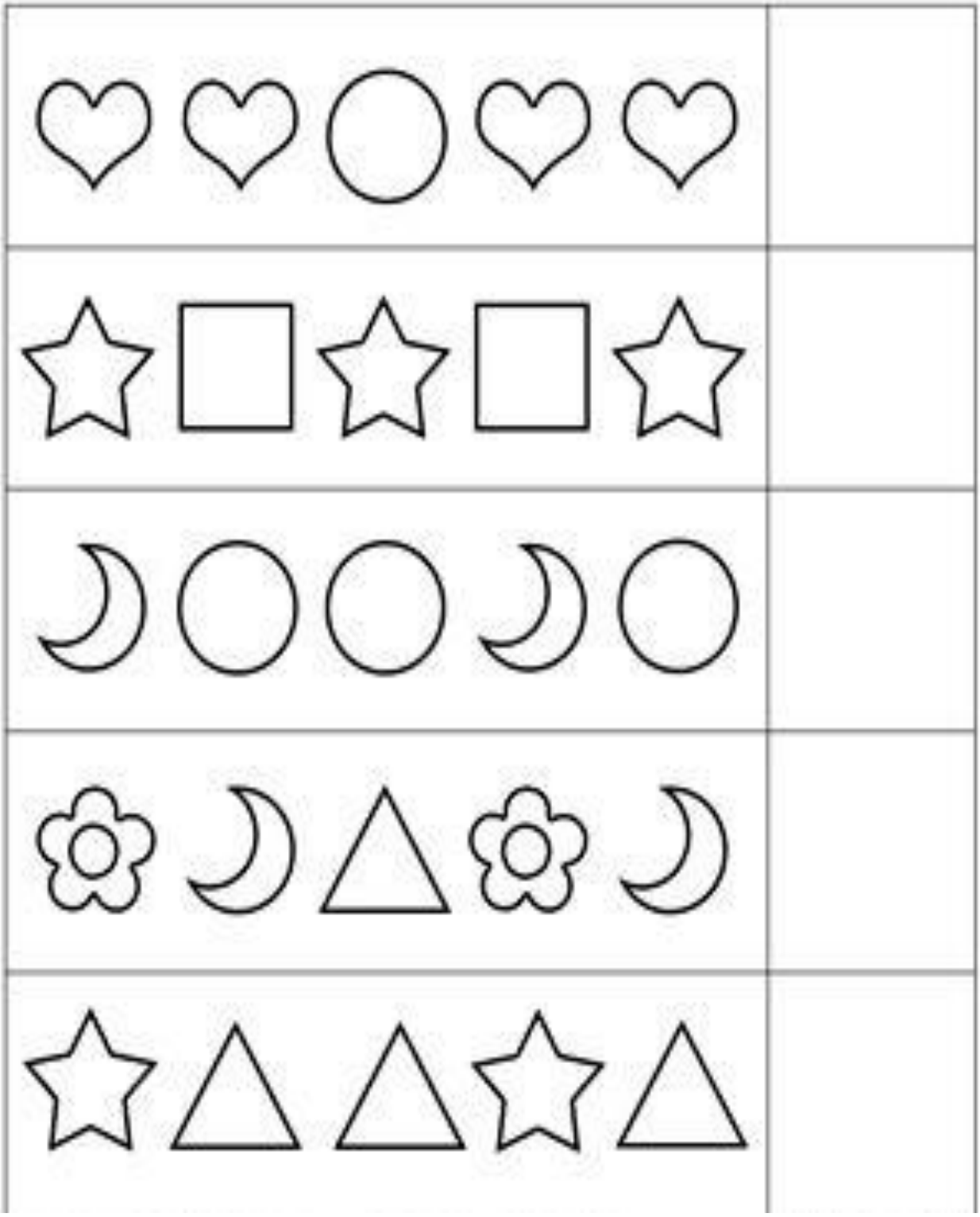

Complete the pattern.

Number names

Write the number name from 61 to 80.

61		71	
62		72	
63		73	
64		74	
65		75	
66		76	
67		77	
68		78	
69		79	
60		80	

Write the table of 4.

4 x 1 = 4	4 x 1 = 4

Shapes

Write the shape name and colour it.

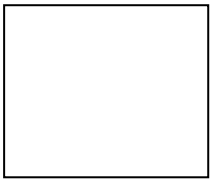

_____

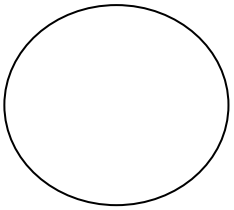

_____

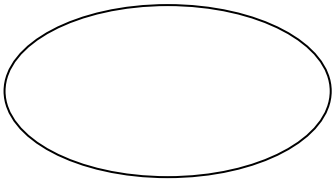

_____

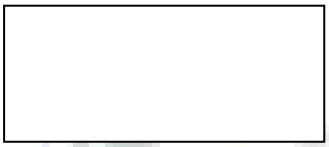

_____

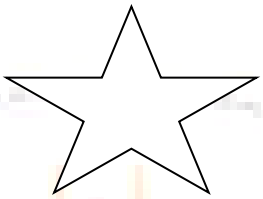

_____

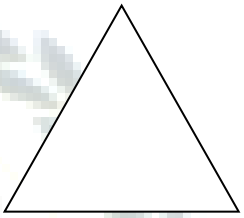

_____

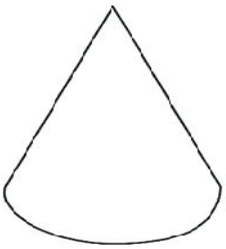

_____

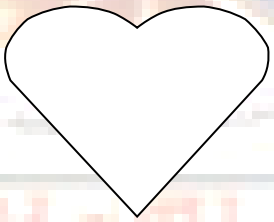

_____

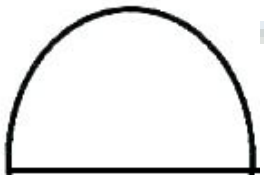

_____

Backward Counting

Write the backward count from 50 -1.

50				
				1

Write the table of 3 and 4.

3 x 1 = 3	4 x 1 = 4

Number Names

Write the number name from 81 to 100.

81		91	
82		92	
83		93	
84		94	
85		95	
86		96	
87		97	
88		98	
89		99	
90		100	

Skip count by 2

2		6		10
12		16		20
22		26		30
32		36		40
42		46		50

Skip count by 5

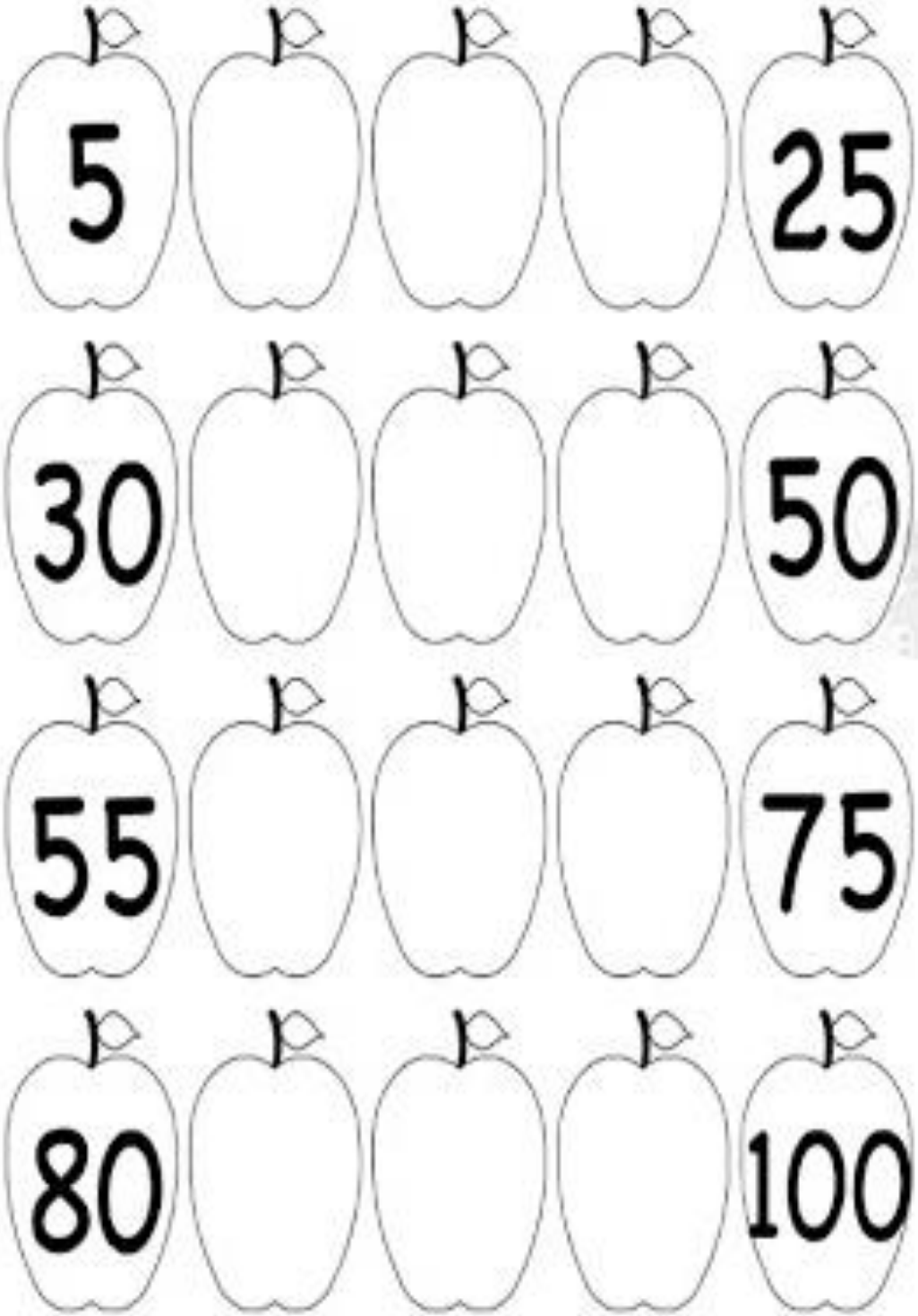

Tens and Ones

Write in tens and ones

21 = ☐ tens + ☐ ones

49 = ☐ tens + ☐ ones

72 = ☐ tens + ☐ ones

86 = ☐ tens + ☐ ones

50 = ☐ tens + ☐ ones

Subtraction

Do the subtraction.

9	7	9	9	6	5
- 2	- 2	- 3	- 2	- 2	- 2
8	7	6	7	6	9
- 2	- 4	- 1	- 4	- 3	- 4
8	9	8	9	6	8
- 1	- 3	- 2	- 1	- 2	- 2
8	5	7	7	7	6
- 2	- 2	- 2	- 1	- 1	- 4

Time

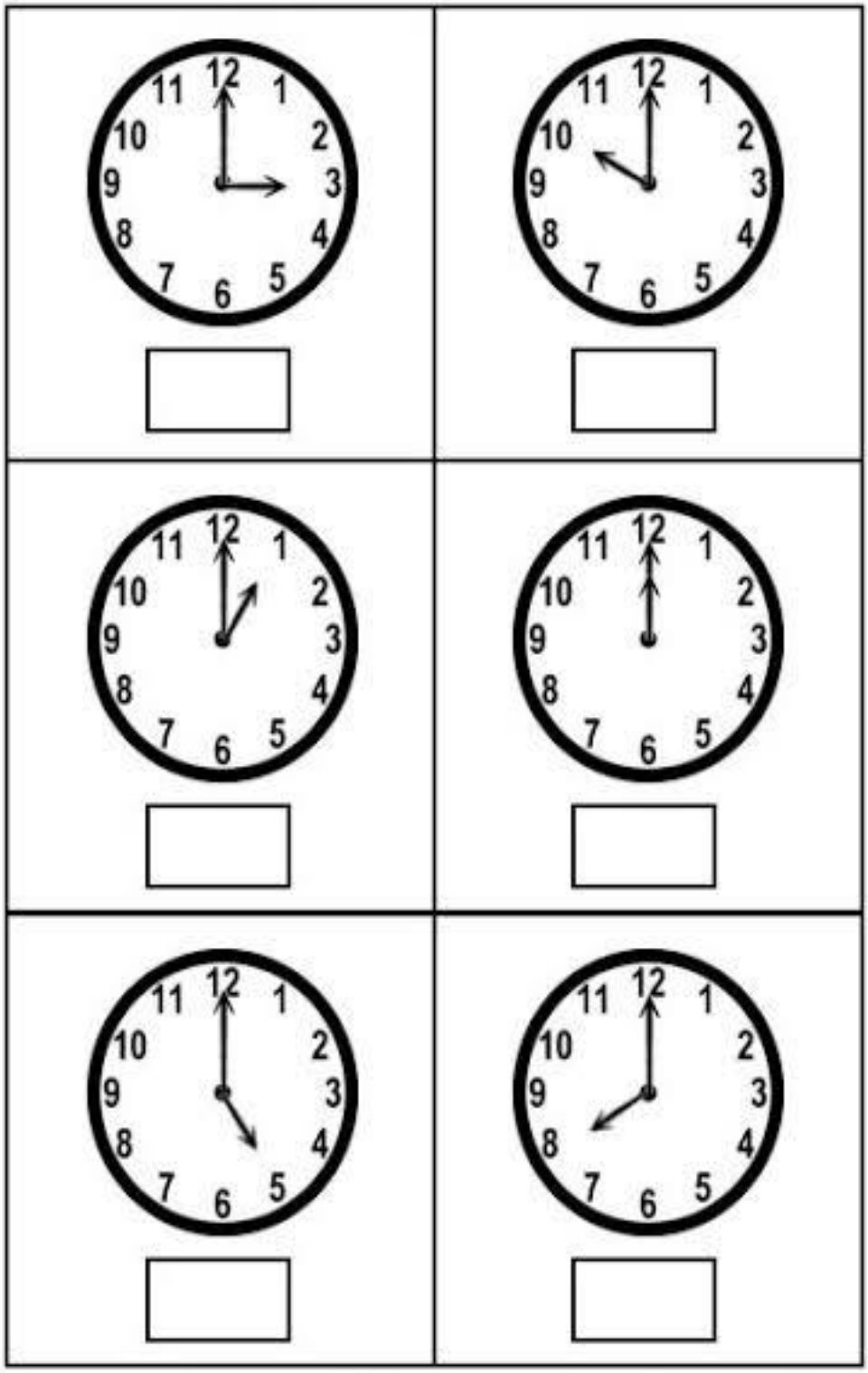

What is the time.

Write the table of 5.

5 x 1 = 5	5 x 1 = 5

Money

Identify the Indian currency notes.

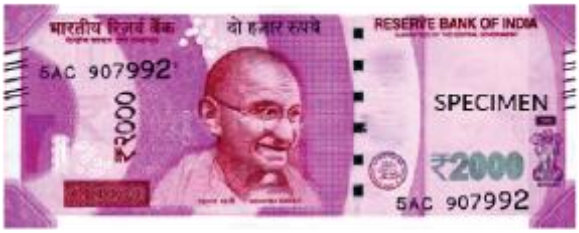

₹2000 : Two Thousand rupees

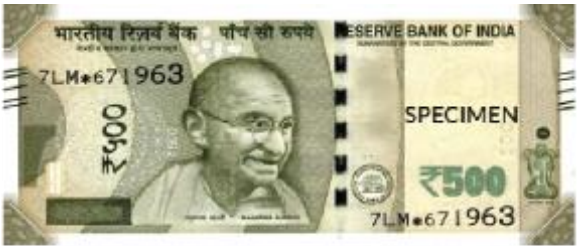

₹500 : Five Hundred rupees

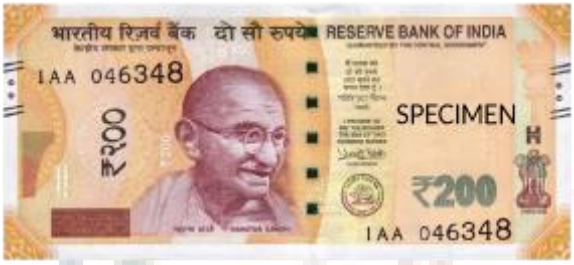

₹200 : Two Hundred rupees

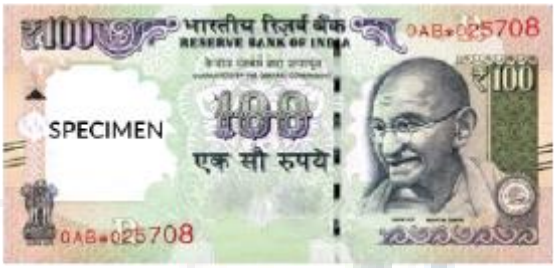

₹100 : One Hundred rupees

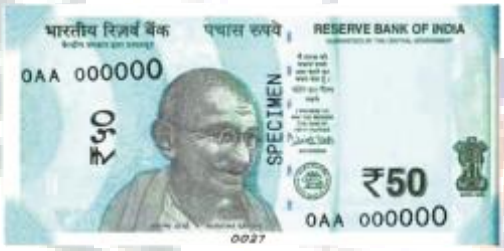

₹50 : Fifty rupees

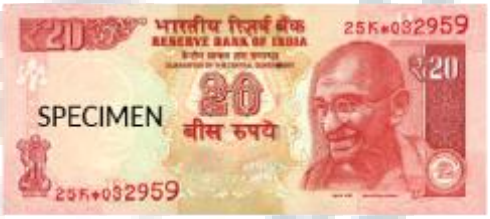

₹20 : Twenty rupees

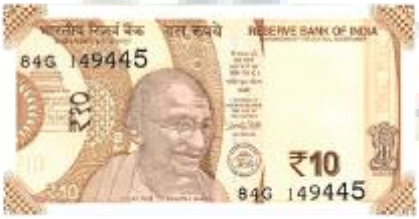

₹10 : Ten rupees

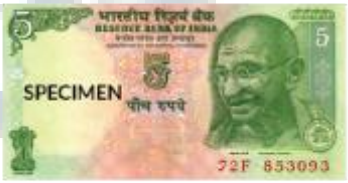

₹5 : Five rupees

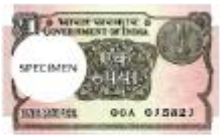

₹1 : One rupee

Write the tables of 2 , 3 , 4 and 5.

2 x 1 = 2	3 x 1 = 3	4 x 1 = 4	5 x 1 = 5