पुणा International School
Shree Swaminarayan Gurukul, Zundal

WORKSHEET-STD. I- MATH [2020-21]

CHAPTER- 1, Topic- Shapes and Space

1. Look at the pictures and give correct answer.

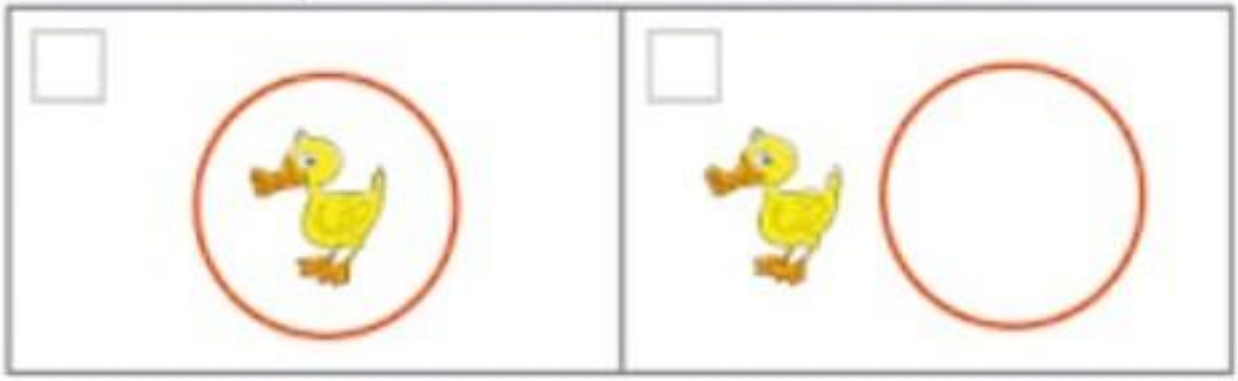

Which picture shows the duck inside the circle ?

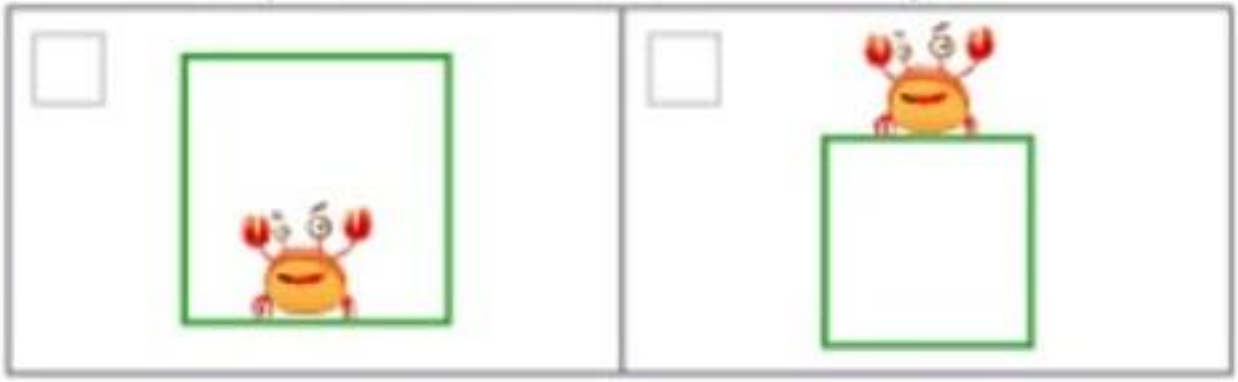

Which picture shows the crab outside the square ?

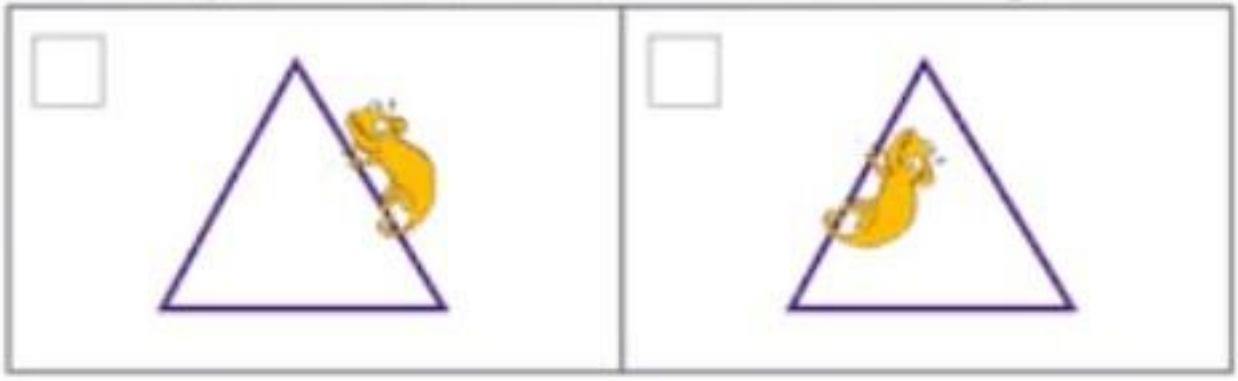

Which picture shows the chameleon outside the triangle ?

2.

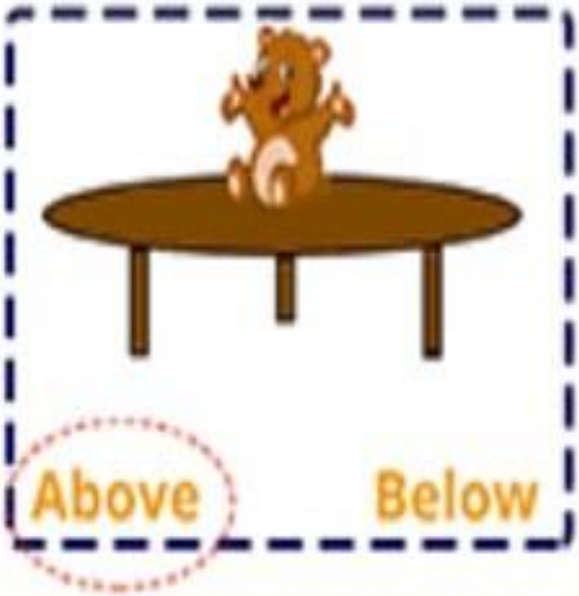

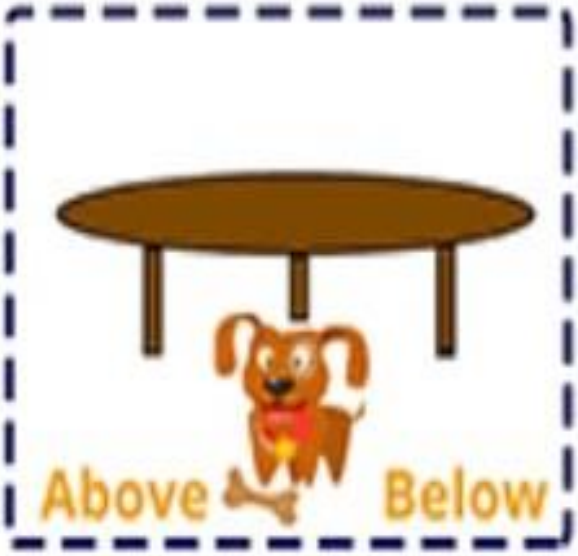

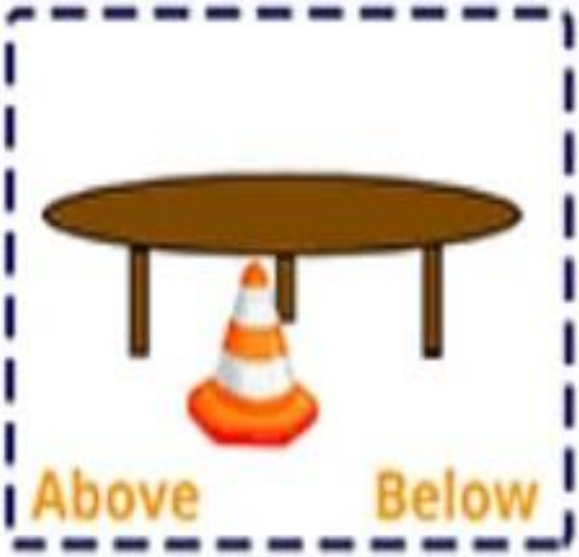

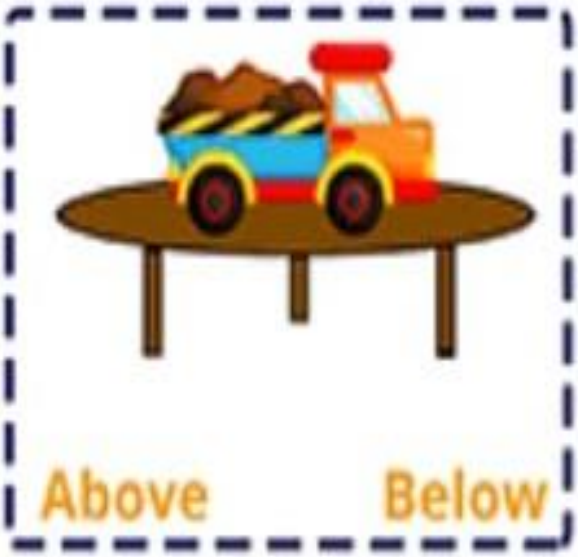

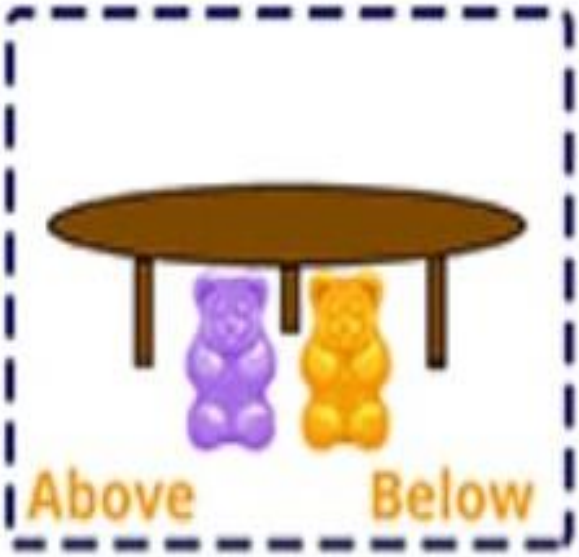

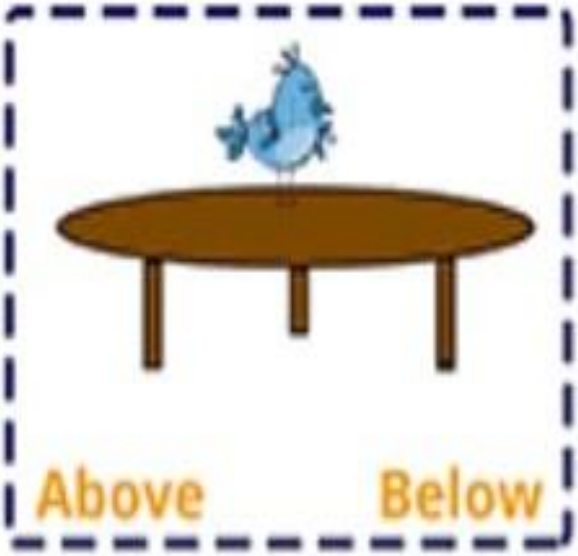

Identify the position of the objects and circle the correct one.

3.

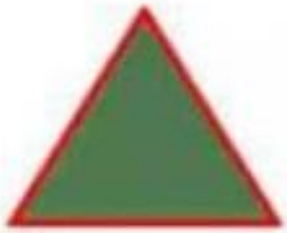

Write the number of sides and corners for the below given shapes.

	number of sides	number of corners
triangle	3	
rectangle		
square		
circle		
oval		

4. Circle the correct word to describe each shape.

	sphere	cube	pyramid	cylinder
	sphere	cube	cylinder	cone
	cuboid	cylinder	pyramid	prism
	sphere	pyramid	cuboid	cylinder
	cube	sphere	cylinder	cone

5. Match the following with correct shapes.

(*a*)	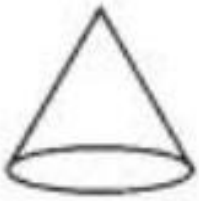	(*i*) Sphere
(*b*)	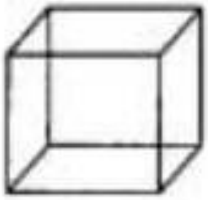	(*ii*) Cylinder
(*c*)	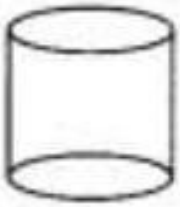	(*iii*) Rectangle
(*d*)	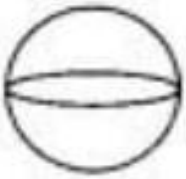	(*iv*) Circle
(*e*)	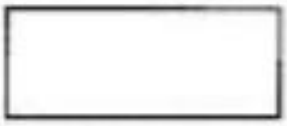	(*v*) Cube
(*f*)	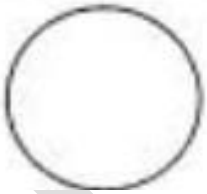	(*vi*) Cone

6.

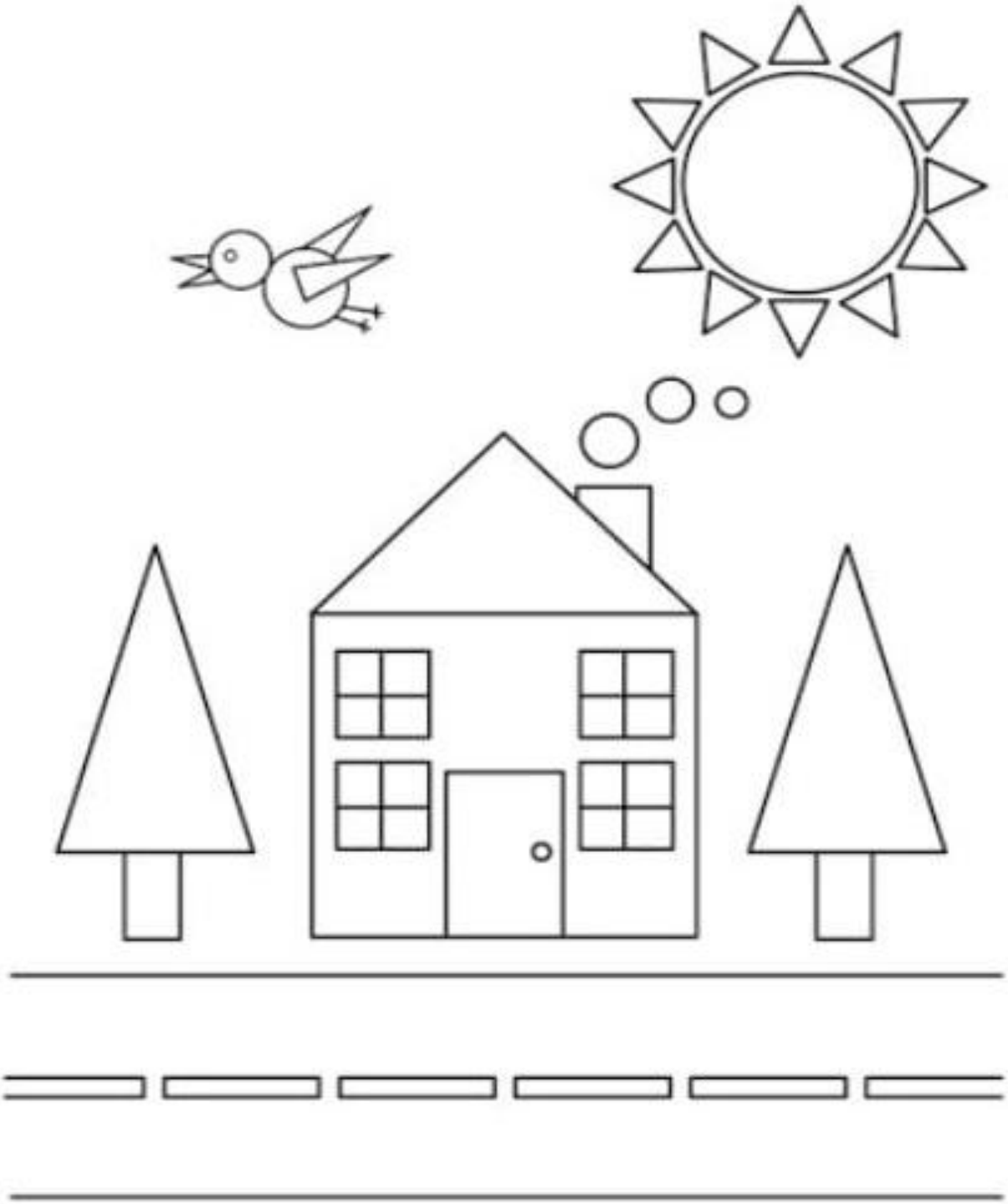

Activity- Find the following shapes in the picture below: squares, triangles, rectangles, circles. Color the squares red, the triangles green, the rectangles blue and the circles yellow.