पुणा International School
Shree Swaminarayan Gurukul, Zundal

Periodic – Assessment - III 2021-22

Name -:	**Grade -: I**
Date -:	**SUB -: Maths**
Tr.sign-:	**Marks -: 25**

Q1

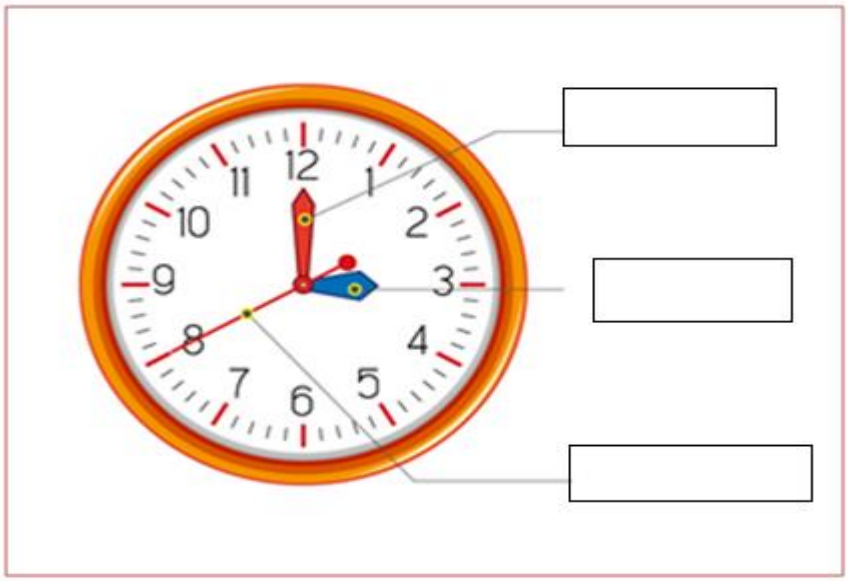

. Identify second's minute's and hour's hand. 3marks

Q2 **Add the following numbers.** 5 Marks

35 + 14	42 + 44	76 + 23	50 + 33	24 + 65

Q7 Write the correct time. 5 Marks

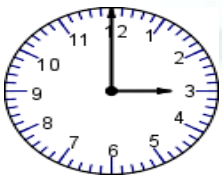	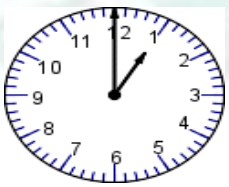	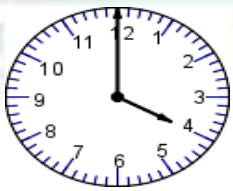	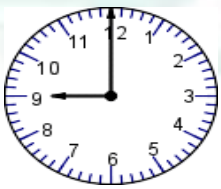	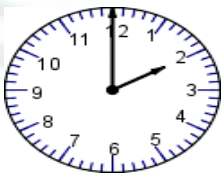

Q 8 **Match the following with drawing line.** 5marks

a) Days in a week	365 days
b) Month in a year	07 days
c) Days in a year	60 minutes
d) Hours in a day	12 months
e) Minutes in a hours	24 hours

Q9 Fill in the blanks and complete the name of the month. 4marks

a) S __ p t __ m b __ r

b) M__ __ c h

c) S u __ d __ y

d) F__ i d _ y

Q 10 Identify as given and colour them . 3marks

a)

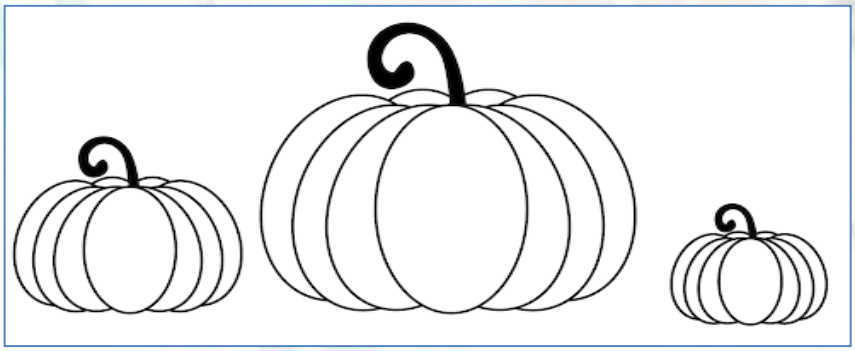

Colour the shortest pumpkin .

b)

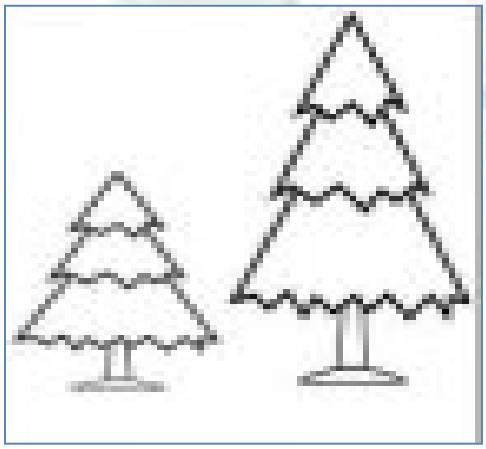

Colour the tallest tree in green

c)

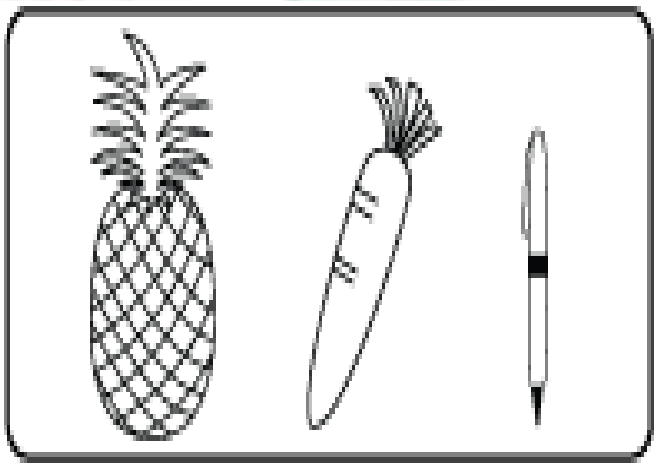

Colour the picture that is thinnest.