QUESTION BANK BASED ON LEARNING OUTCOMES

GENERAL SCIENCE
CLASS 3

Q-1 Choose the correct option.

1. Which of the following is kept in a first aid box?
   a) Hammer b) Mirror c) Thermometer d) Knife

2. Identify the force that stops the rolling ball on the floor-
   a)Gravitational force b) Friction c) Electrical force d) Chemical force

3. Which of the following bird has a long and slender beak?
   a) Sparrow b) Vulture c) Parrot d) Hoopoe

4. ___is a flightless bird.
   a) Hen b) Sunbird c) Woodpecker d) Penguin

5. ___is an organ of circulatory system.
   a) Heart b) Stomach c) Kidney d) Lungs

6. Our_____helps us to feel.
   a) Brain b) Skin c) Hair d) Intestine

7. Which of the following animals live in the soil?
   a) Earthworm b) Tiger c) Elephant d) Monkey

8. ___makes the soil fertile.
   a) Rain b) Humus c) Pebble d) Air

9. Which of the following is the largest planet?
   a) Mercury b) Venus c) Earth d) Jupiter

10. The Earth is_____times larger than the Moon.
    a) Five b) Six c) Seven d) Eight

Q-2 Identify the given organs.

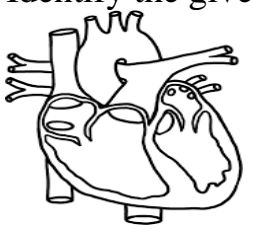

_____

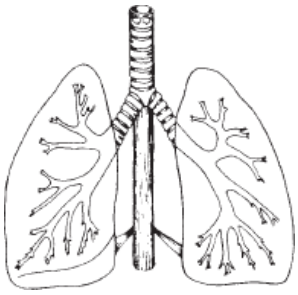

_____

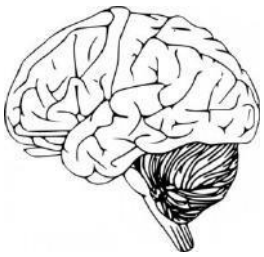

_____

Q-3 write the names of any two things with.

1. Sweet in taste _____ _____

2. Bitter in taste _____ _____

3. Sour in taste _____ _____